Area and Circumference of Circles (C)

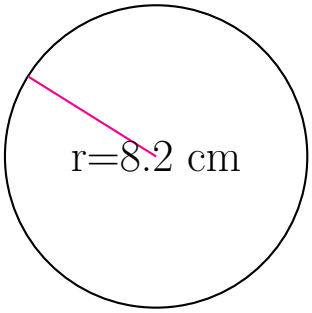

Calculate the area and circumference of each circle.

circumference = _____

area = _____

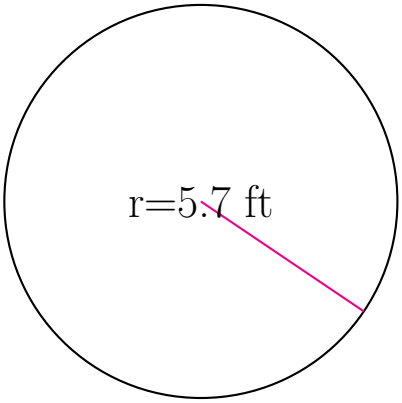

circumference = _____

area = _____

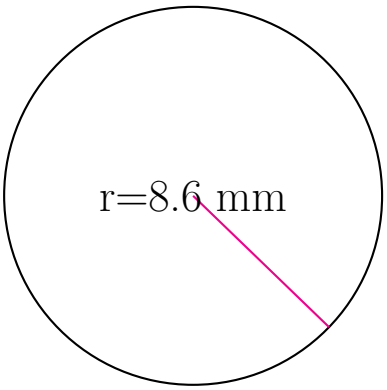

circumference = _____

area = _____

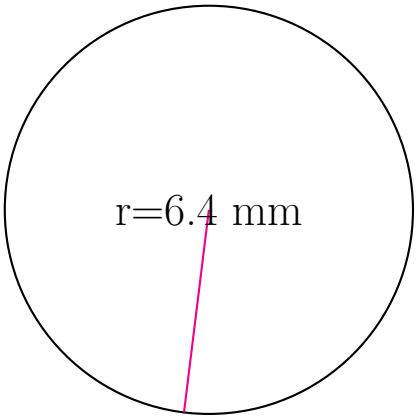

circumference = _____

area = _____