Measuring Angles (B)

Estimate and measure each angle.

1.

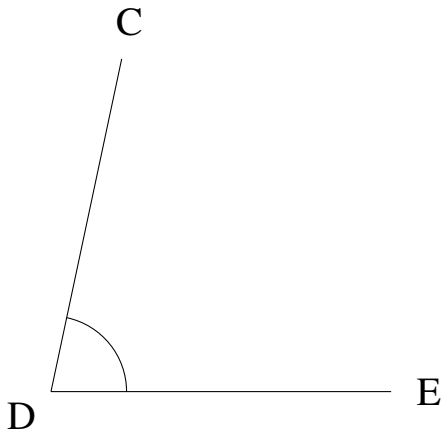

$m\angle CDE =$

2.

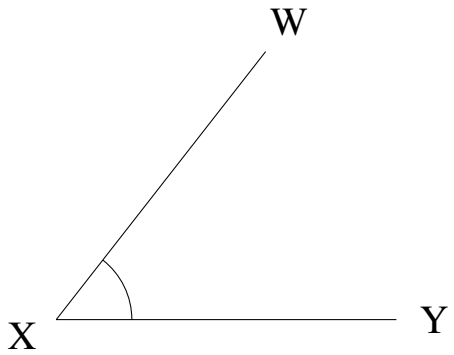

$m\angle WXY =$

3.

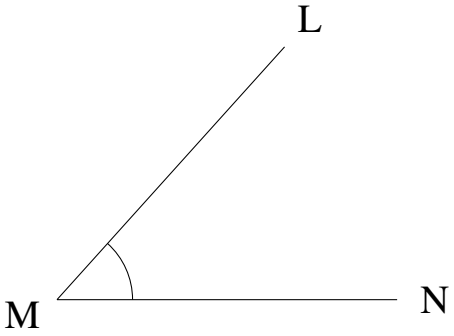

$m\angle LMN =$

4.

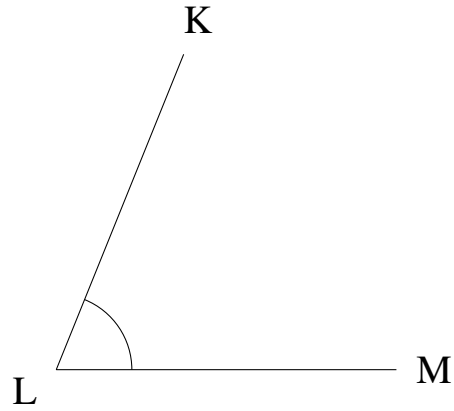

$m\angle KLM =$

5.

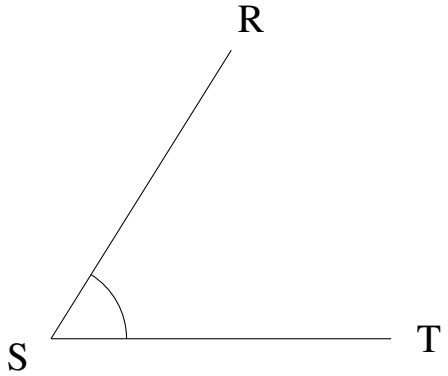

$m\angle RST =$

6.

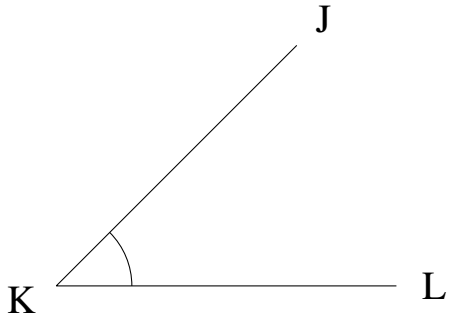

$m\angle JKL =$