# Measuring Angles (F)

Estimate and measure each angle.

1.

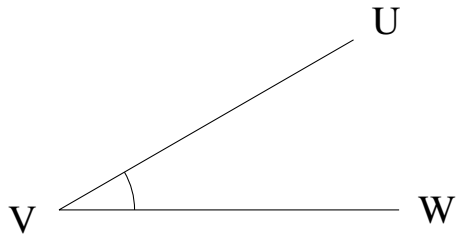


$m\angle UVW =$

2.

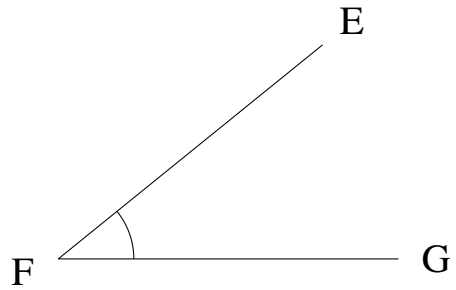


$m\angle EFG =$

3.

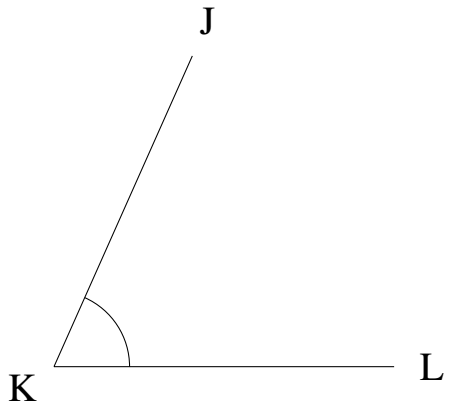


$m\angle JKL =$

4.

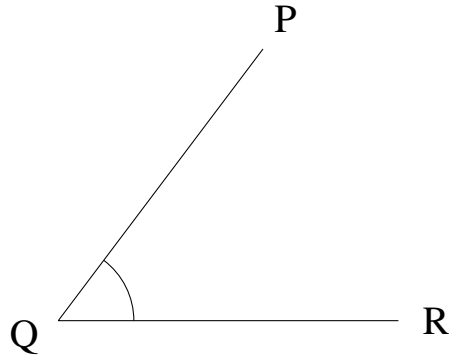


$m\angle PQR =$

5.

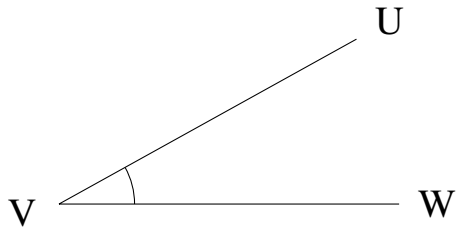


$m\angle UVW =$

6.

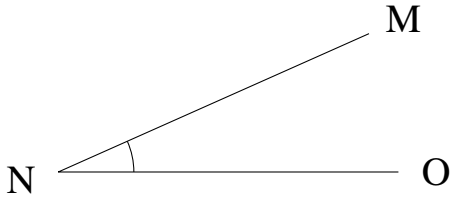


$m\angle MNO =$