Area and Perimeter of Rectangles (E)

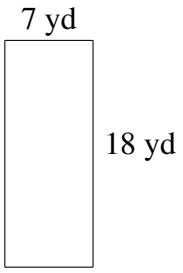

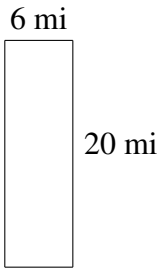

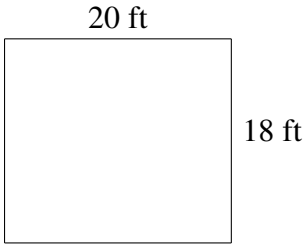

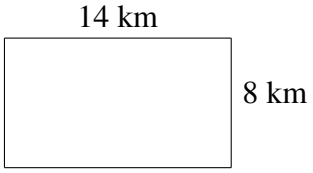

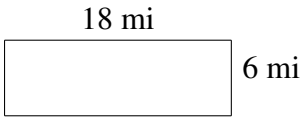

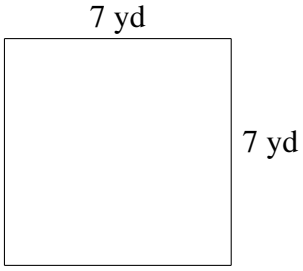

Find the area and perimeter of each rectangle.

Area and Perimeter of Rectangles (E) Answers

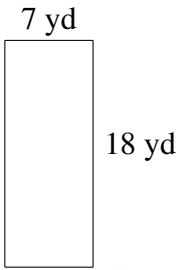

Find the area and perimeter of each rectangle.

A = 126 yd^2
P = 50 yd

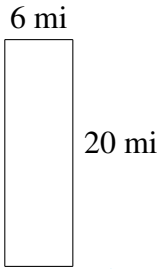

A = 120 mi^2
P = 52 mi

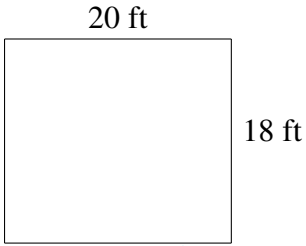

A = 360 ft^2
P = 76 ft

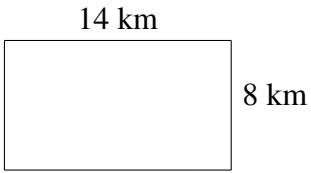

A = 112 km^2
P = 44 km

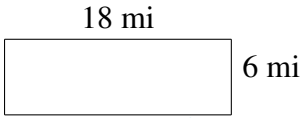

A = 108 mi^2
P = 48 mi

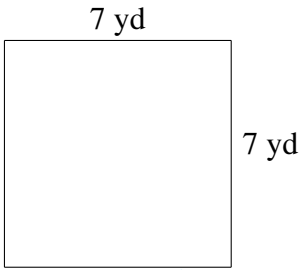

A = 49 yd^2
P = 28 yd