Reading Circular Thermometers (J)

Name: _____ Date: _____

Read each thermometer to the nearest degree.

1.

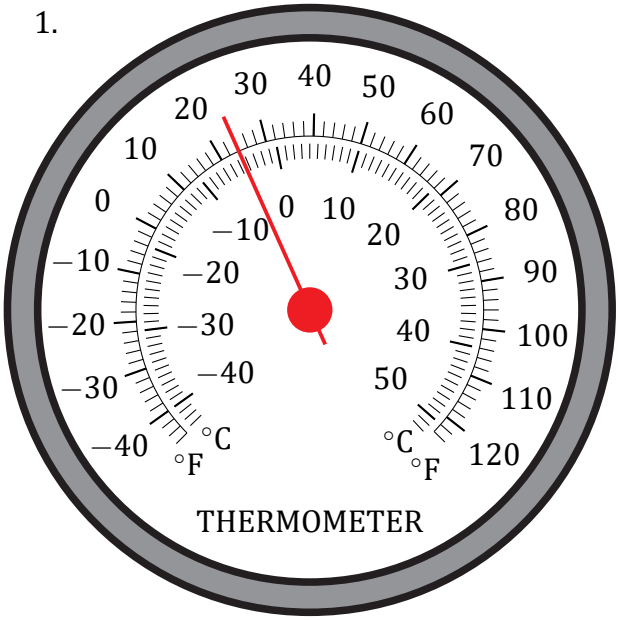

_____ °F _____ °C

2.

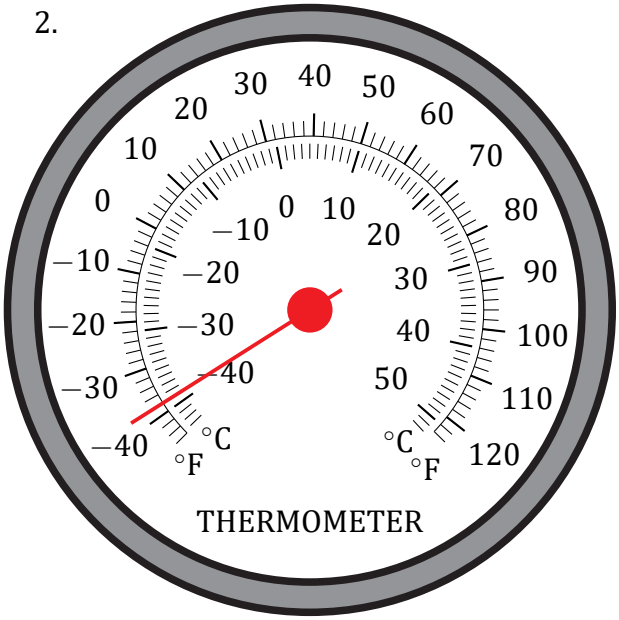

_____ °F _____ °C

3.

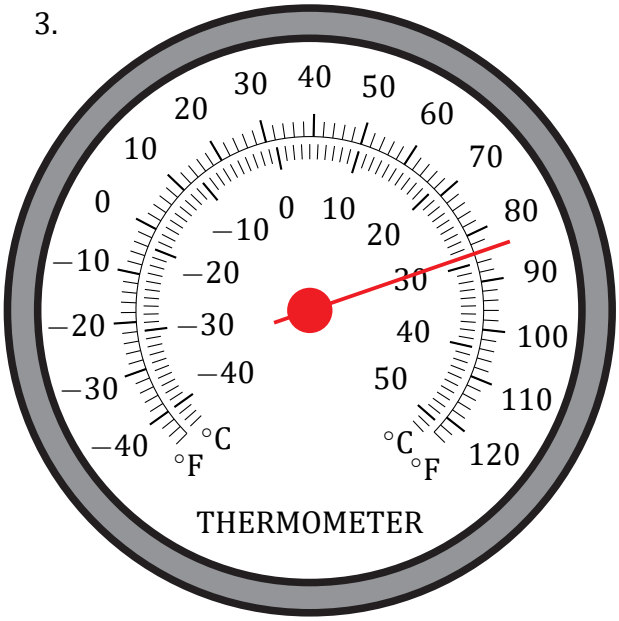

_____ °F _____ °C

4.

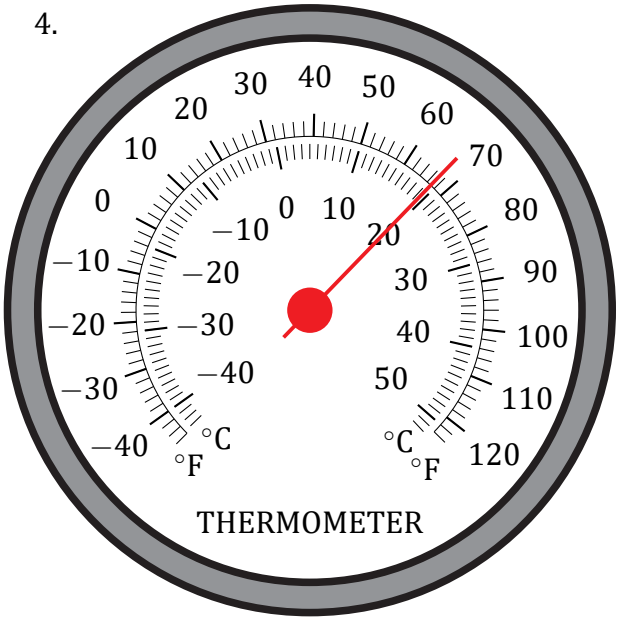

_____ °F _____ °C