Perimeter and Area of Triangles (E)

Calculate the perimeter and area for each triangle.

1.

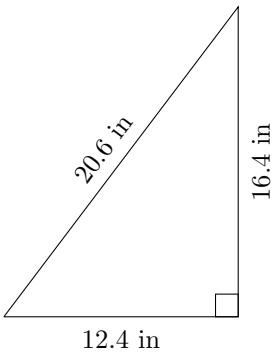

P = ? in
A = ? in^2

2.

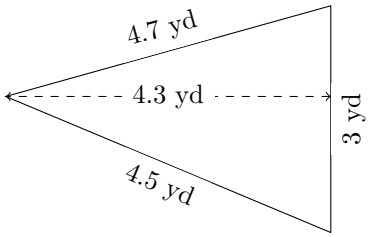

P = ? yd
A = ? yd^2

3.

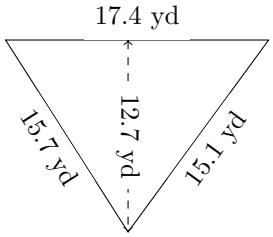

P = ? yd
A = ? yd^2

4.

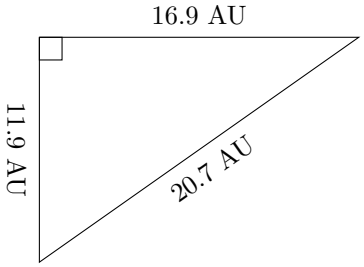

P = ? AU
A = ? AU^2

5.

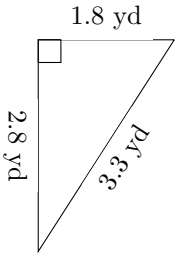

P = ? yd
A = ? yd^2

6.

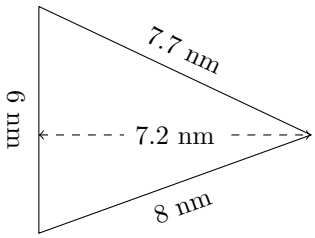

P = ? nm
A = ? nm^2