Counting Australian Coins (A)

What is the value of each set of coins?

1.

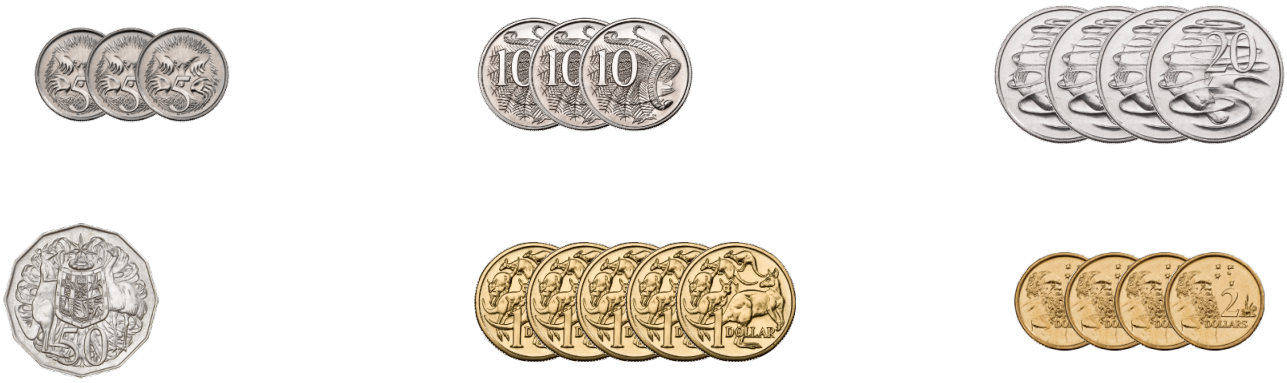

_____

2.

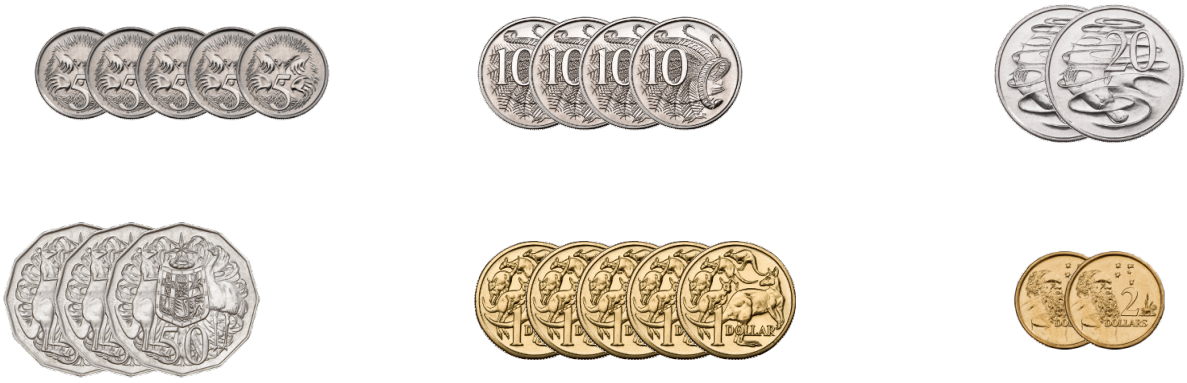

_____

Permission to use Australian currency coin designs was obtained from the Royal Australian Mint.

Counting Australian Coins (A) Answers

What is the value of each set of coins?

1.

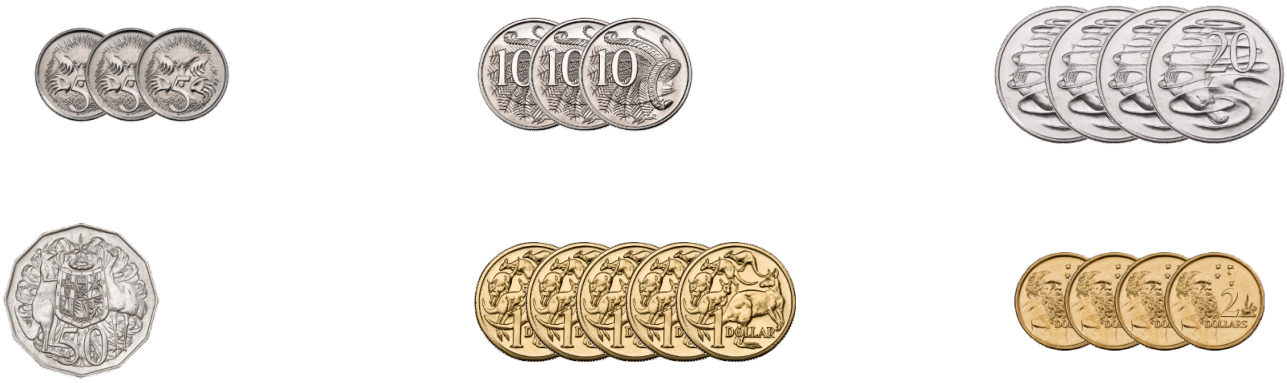

$14.75

2.

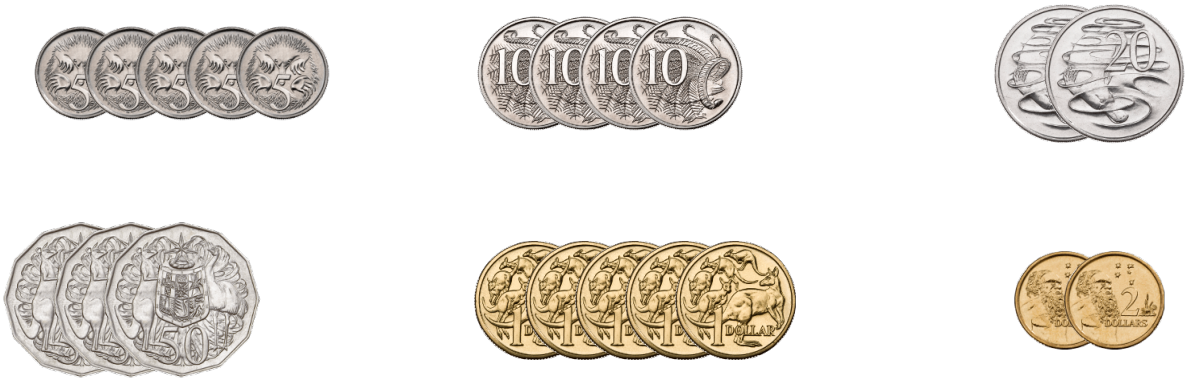

$11.55

Permission to use Australian currency coin designs was obtained from the Royal Australian Mint.

Counting Australian Coins (B)

What is the value of each set of coins?

1.

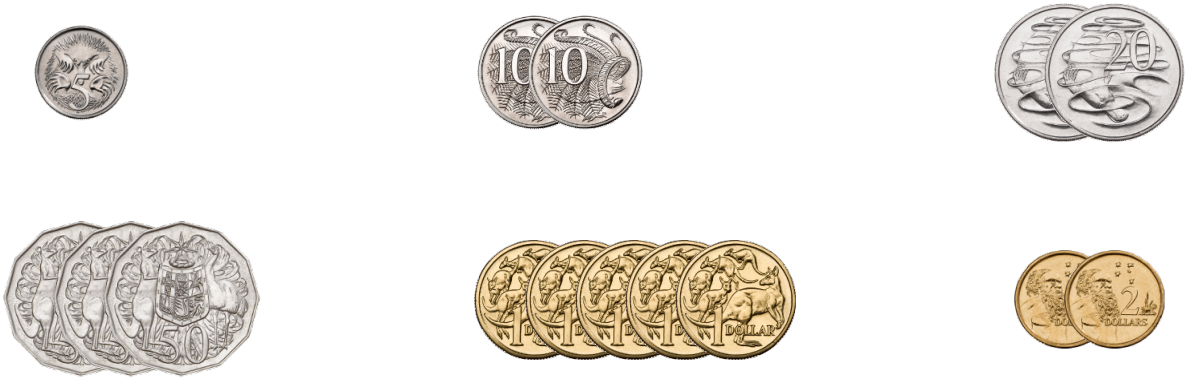

_____

2.

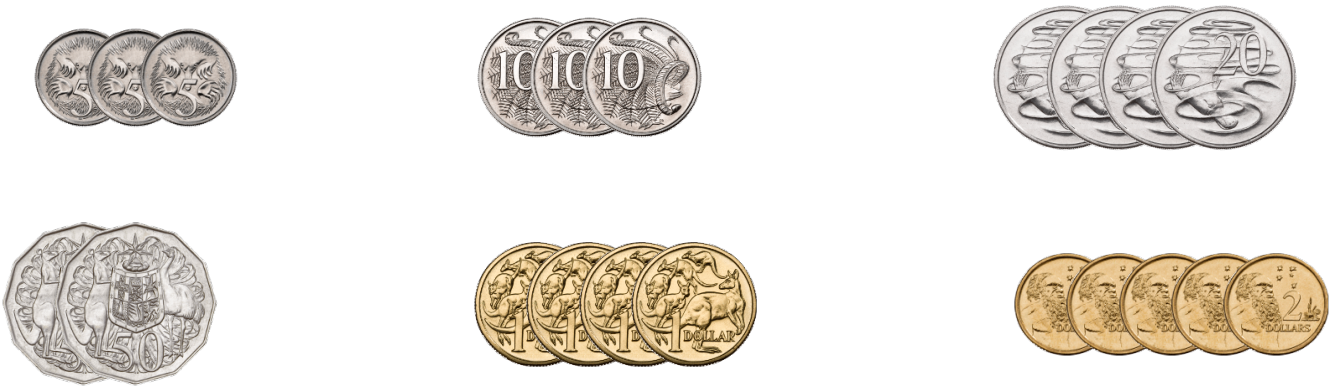

_____

Permission to use Australian currency coin designs was obtained from the Royal Australian Mint.

Counting Australian Coins (B) Answers

What is the value of each set of coins?

1.

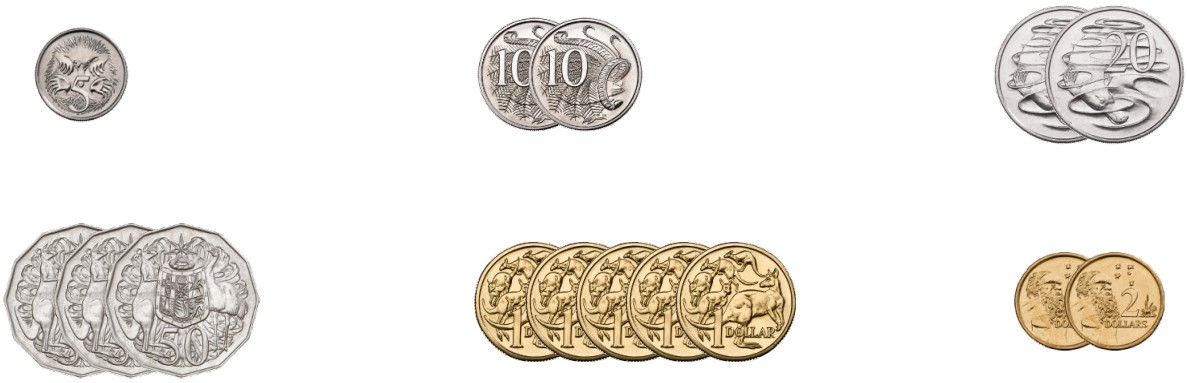

$11.15

2.

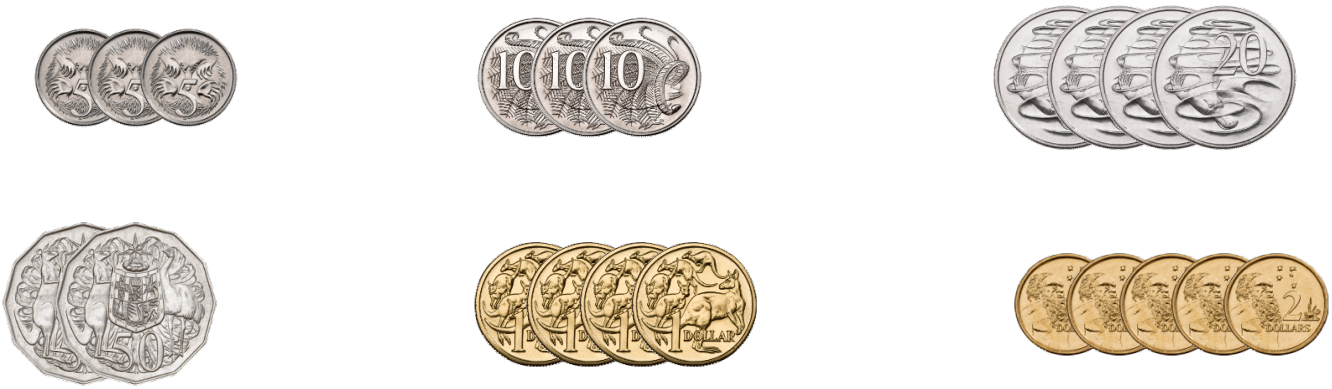

$16.25

Permission to use Australian currency coin designs was obtained from the Royal Australian Mint.

Counting Australian Coins (C)

What is the value of each set of coins?

1.

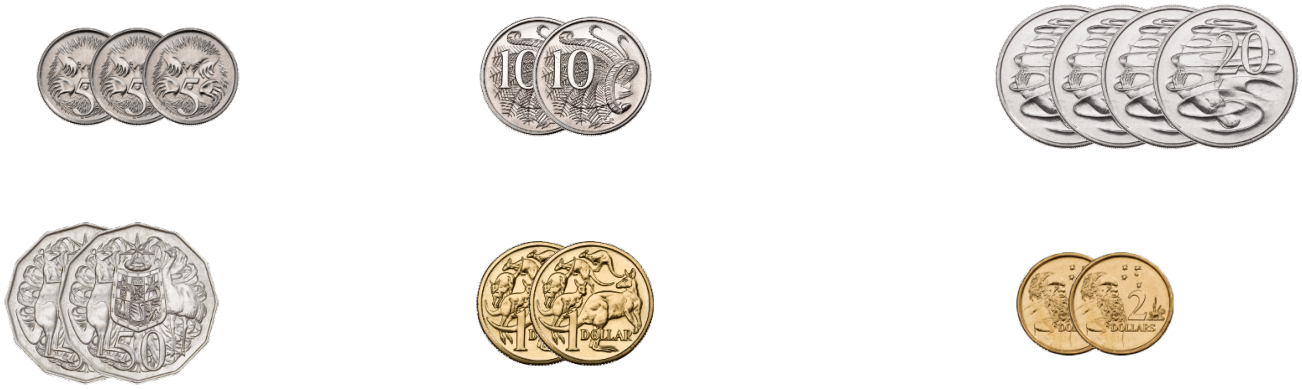

_____

2.

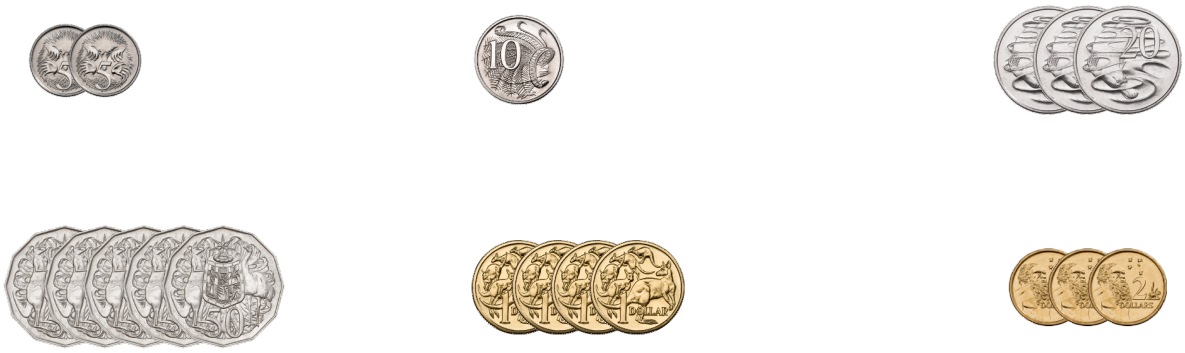

_____

Permission to use Australian currency coin designs was obtained from the Royal Australian Mint.

Counting Australian Coins (C) Answers

What is the value of each set of coins?

1.

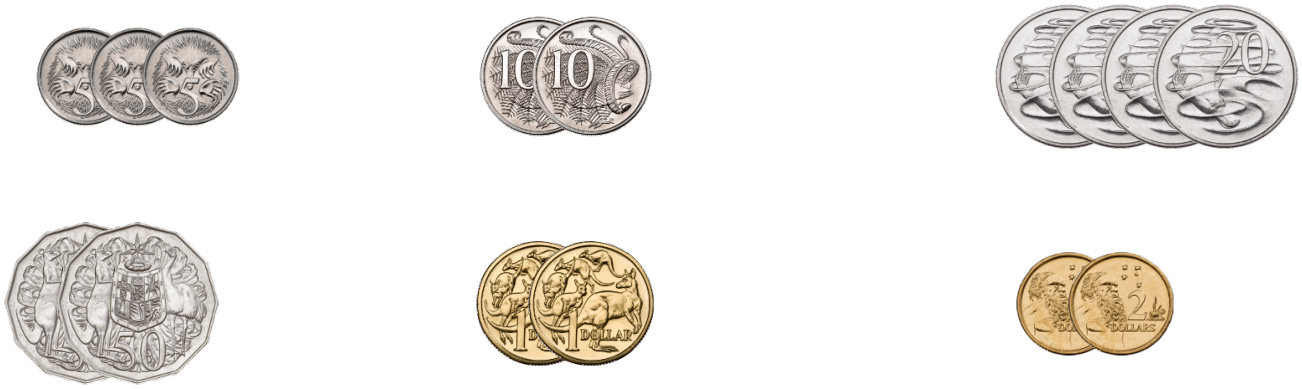

$8.15

2.

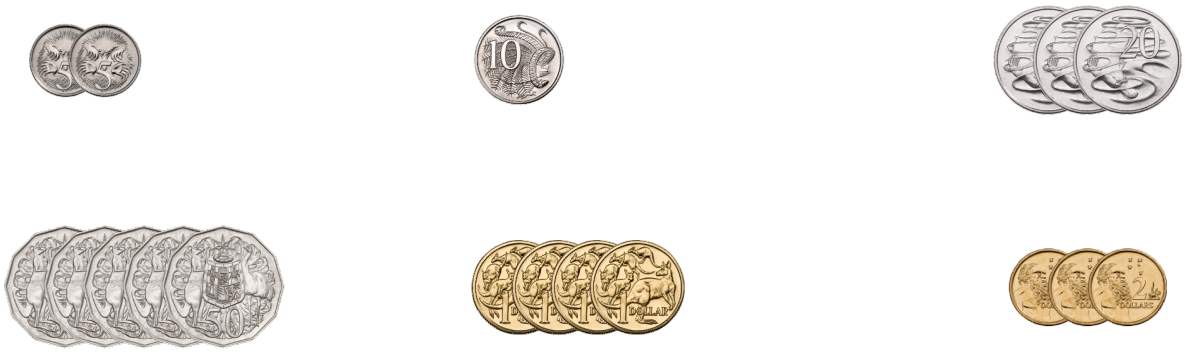

$13.30

Permission to use Australian currency coin designs was obtained from the Royal Australian Mint.

Counting Australian Coins (D)

What is the value of each set of coins?

1.

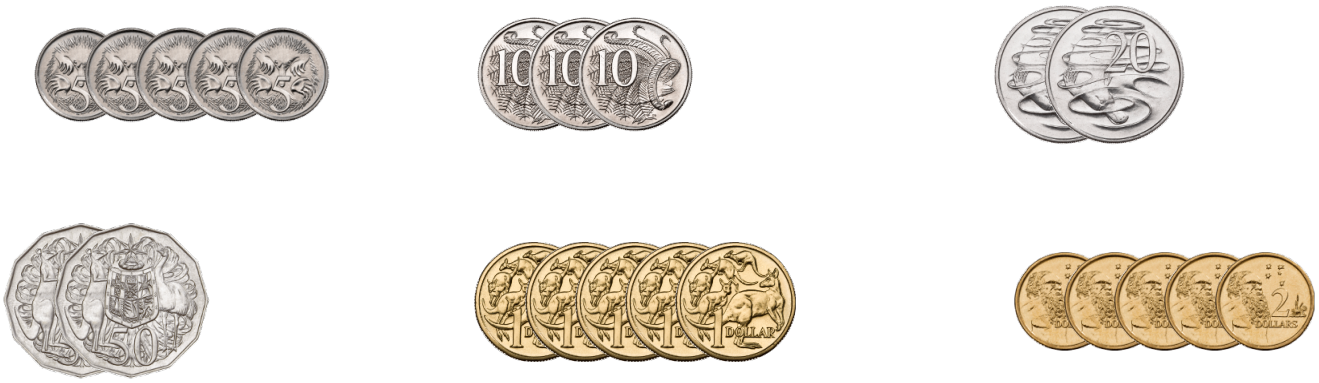

_____

2.

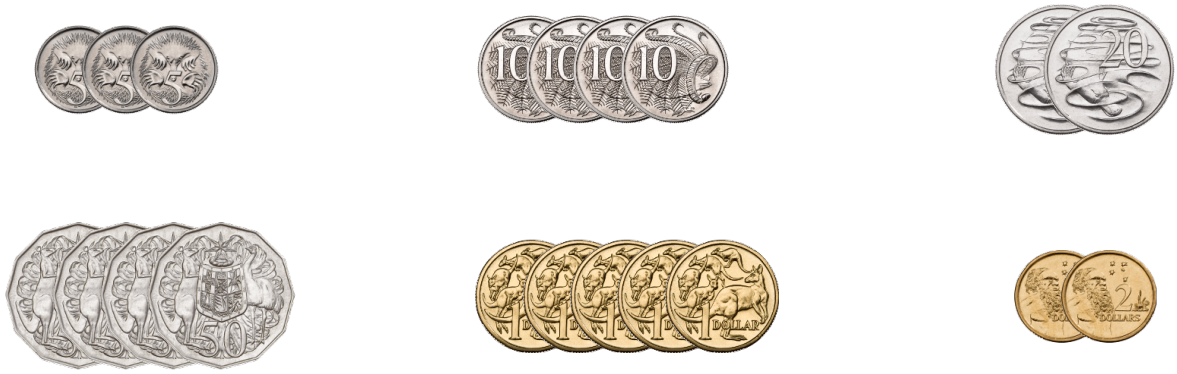

_____

Permission to use Australian currency coin designs was obtained from the Royal Australian Mint.

Counting Australian Coins (D) Answers

What is the value of each set of coins?

1.

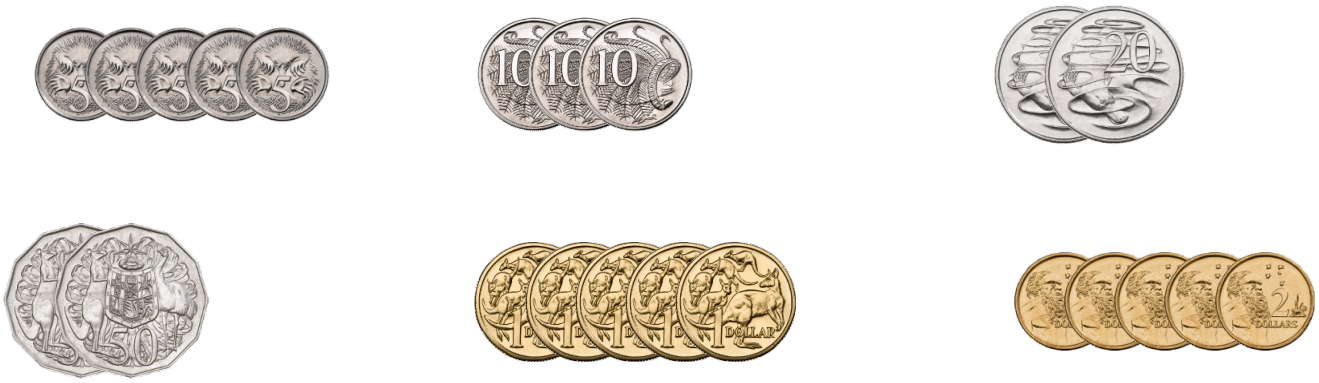

$16.95

2.

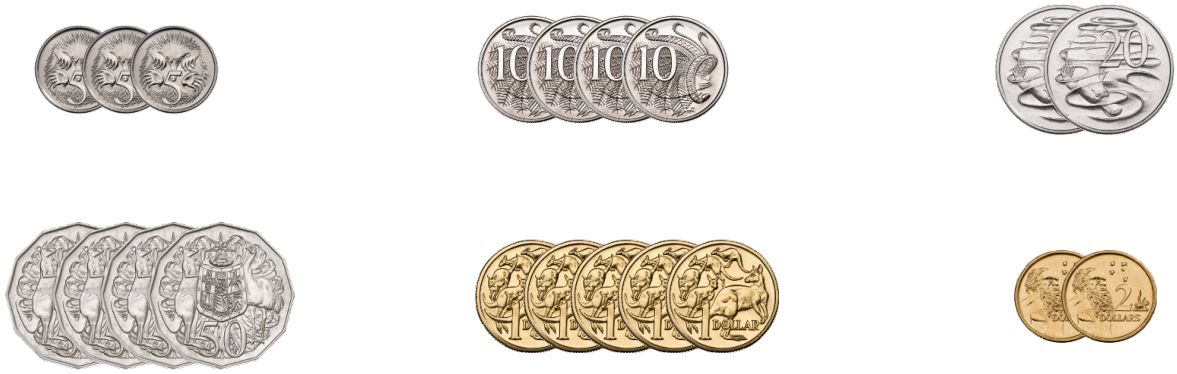

$11.95

Permission to use Australian currency coin designs was obtained from the Royal Australian Mint.

Counting Australian Coins (E)

What is the value of each set of coins?

1.

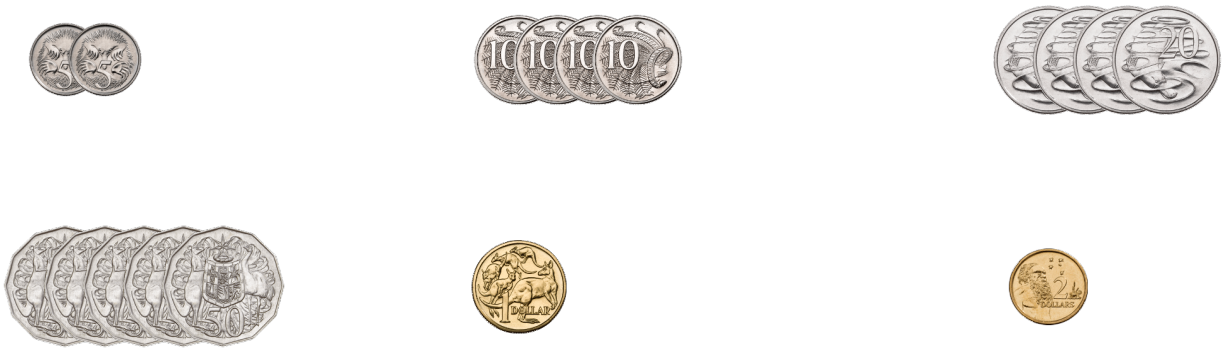

_____

2.

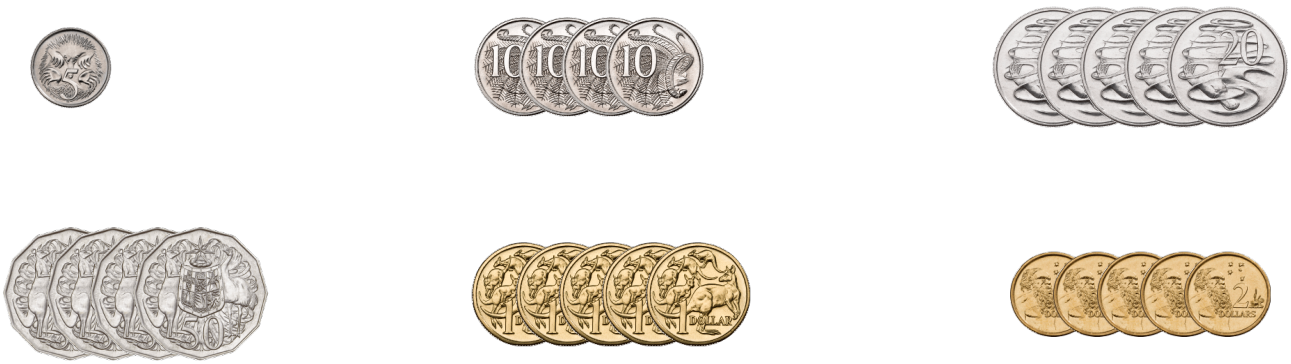

_____

Permission to use Australian currency coin designs was obtained from the Royal Australian Mint.

Counting Australian Coins (E) Answers

What is the value of each set of coins?

1.

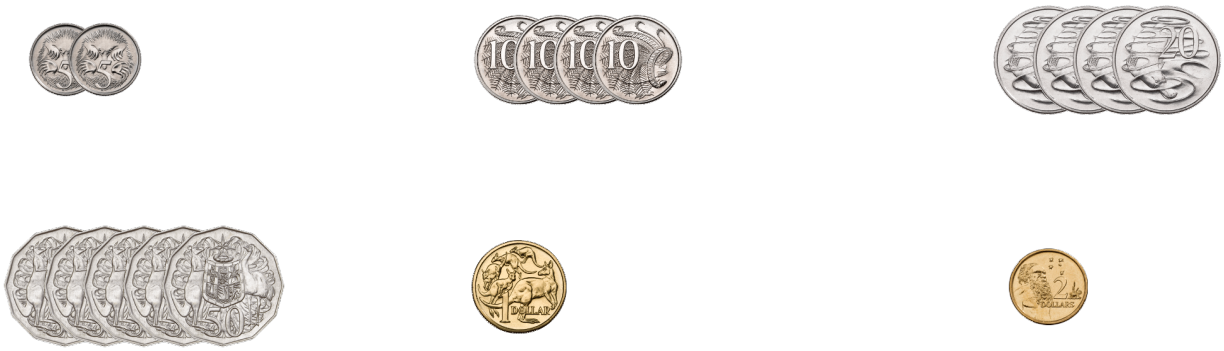

$6.80

2.

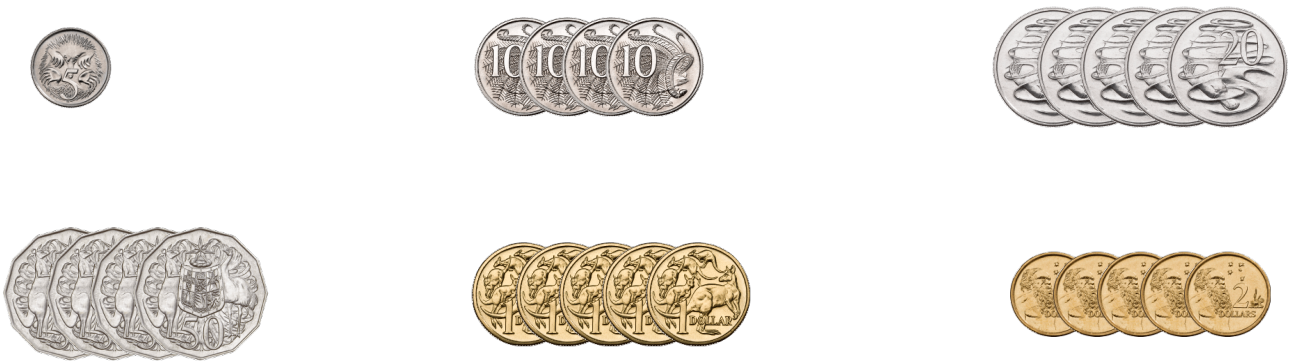

$18.45

Permission to use Australian currency coin designs was obtained from the Royal Australian Mint.

Counting Australian Coins (F)

What is the value of each set of coins?

1.

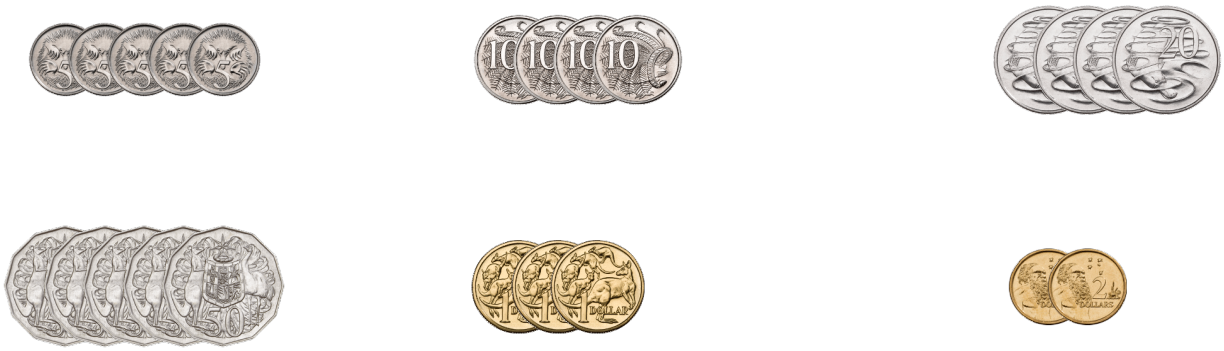

_____

2.

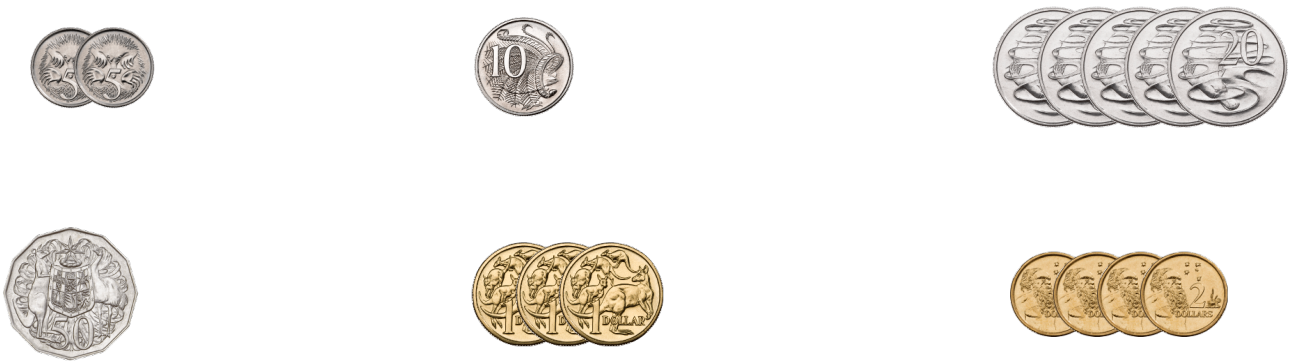

_____

Permission to use Australian currency coin designs was obtained from the Royal Australian Mint.

Counting Australian Coins (F) Answers

What is the value of each set of coins?

1.

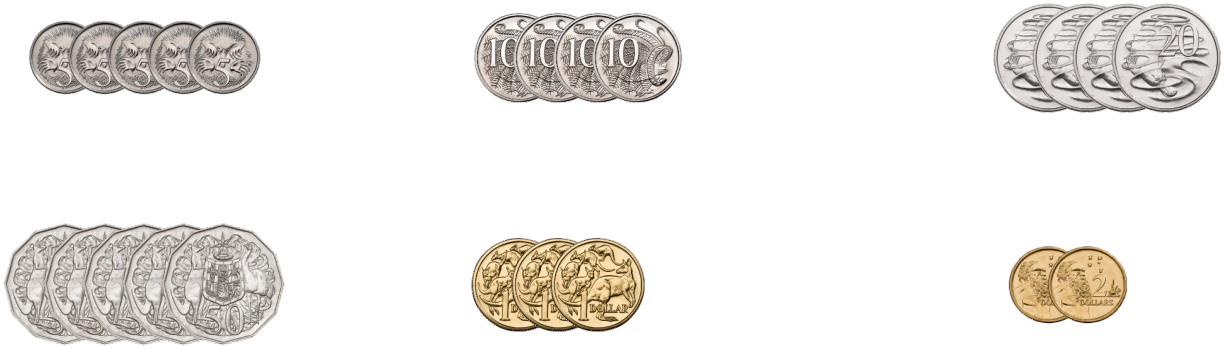

$10.95

2.

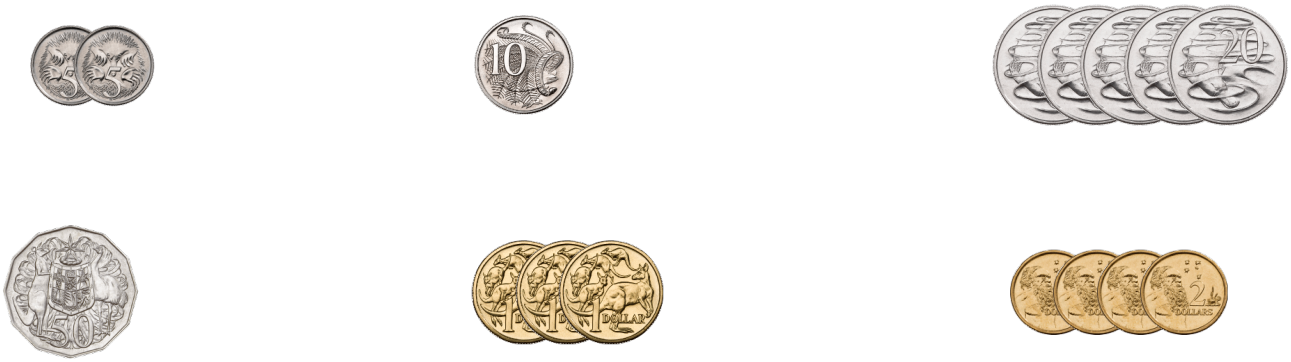

$12.70

Permission to use Australian currency coin designs was obtained from the Royal Australian Mint.

Counting Australian Coins (G)

What is the value of each set of coins?

1.

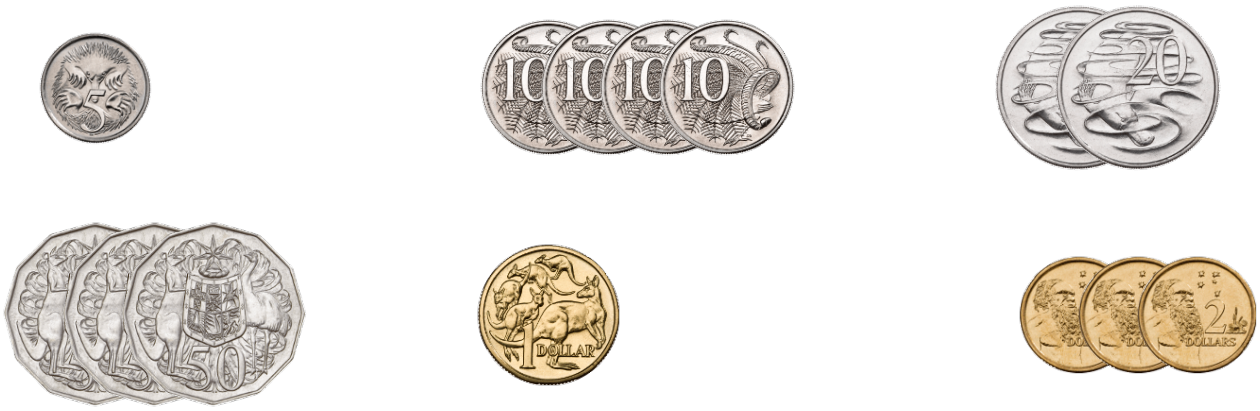

_____

2.

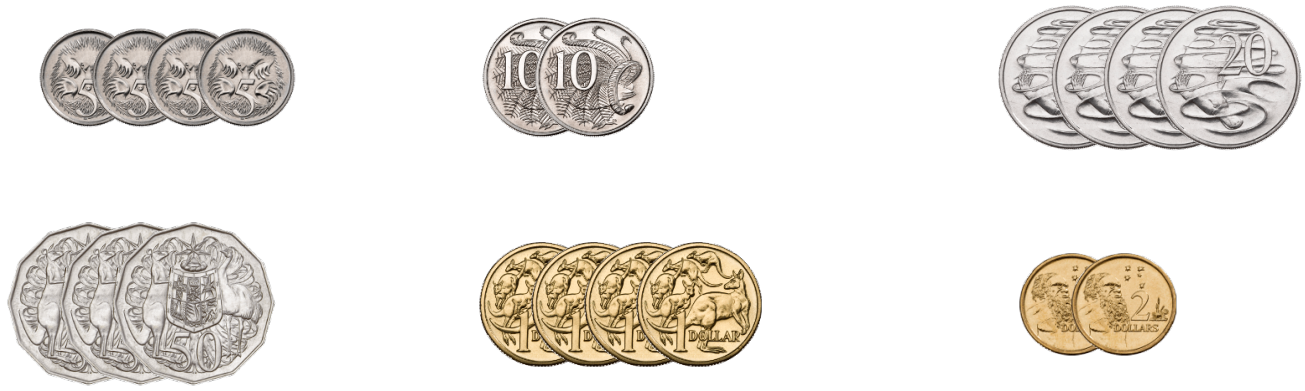

_____

Permission to use Australian currency coin designs was obtained from the Royal Australian Mint.

Counting Australian Coins (G) Answers

What is the value of each set of coins?

1.

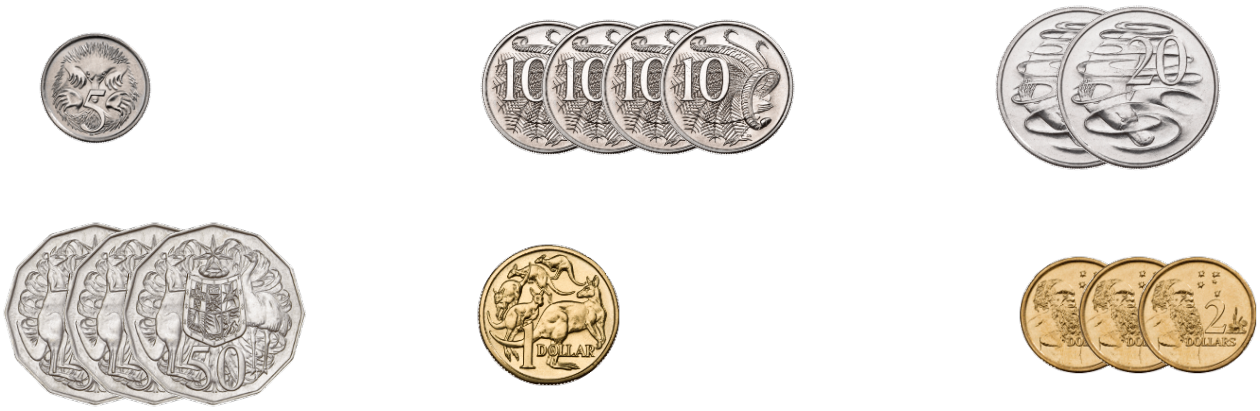

$9.35

2.

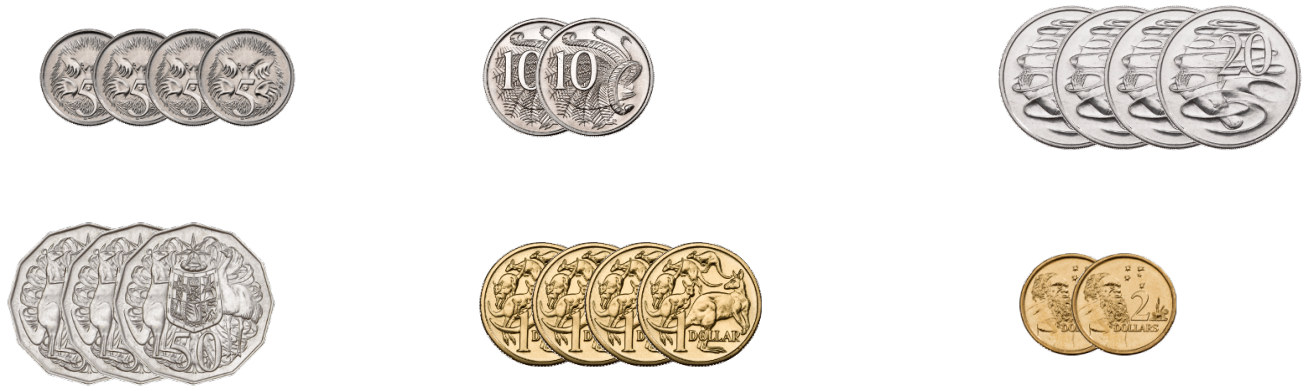

$10.70

Permission to use Australian currency coin designs was obtained from the Royal Australian Mint.

Counting Australian Coins (H)

What is the value of each set of coins?

1.

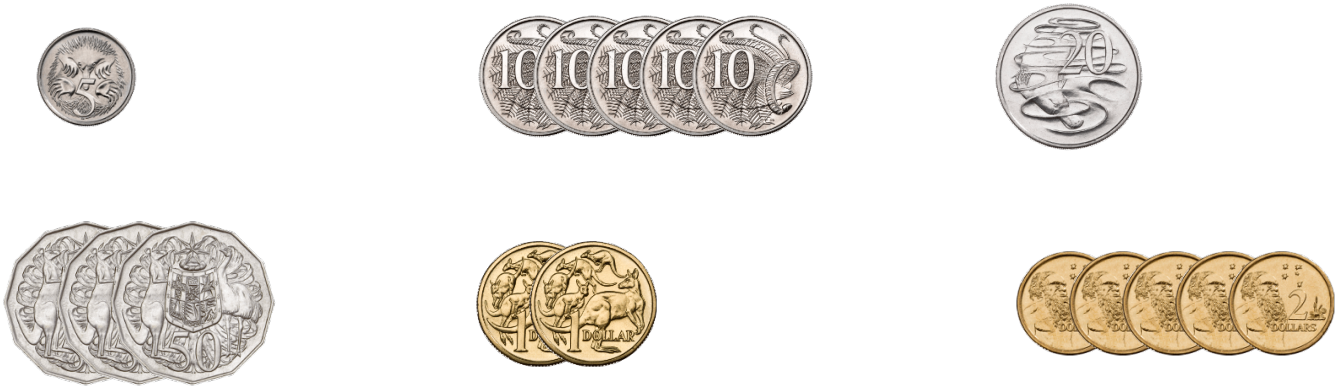

_____

2.

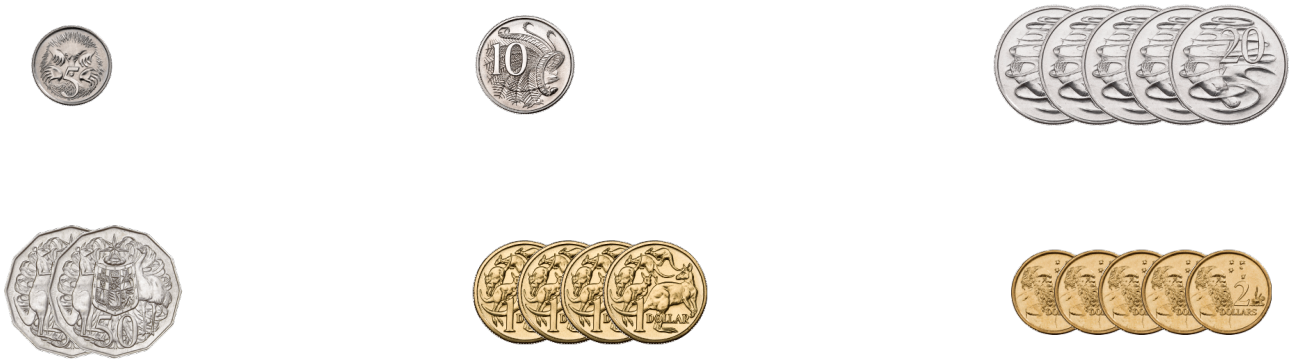

_____

Permission to use Australian currency coin designs was obtained from the Royal Australian Mint.

Counting Australian Coins (H) Answers

What is the value of each set of coins?

1.

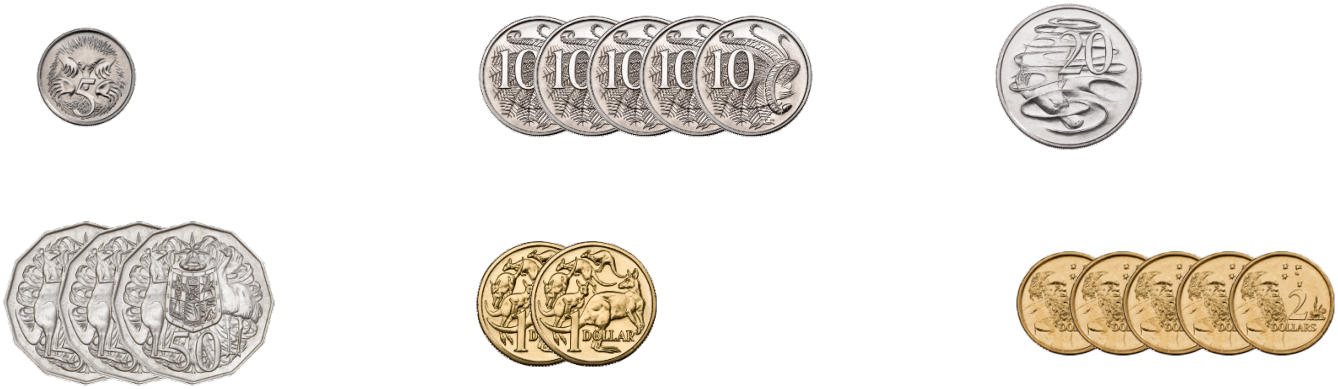

$14.25

2.

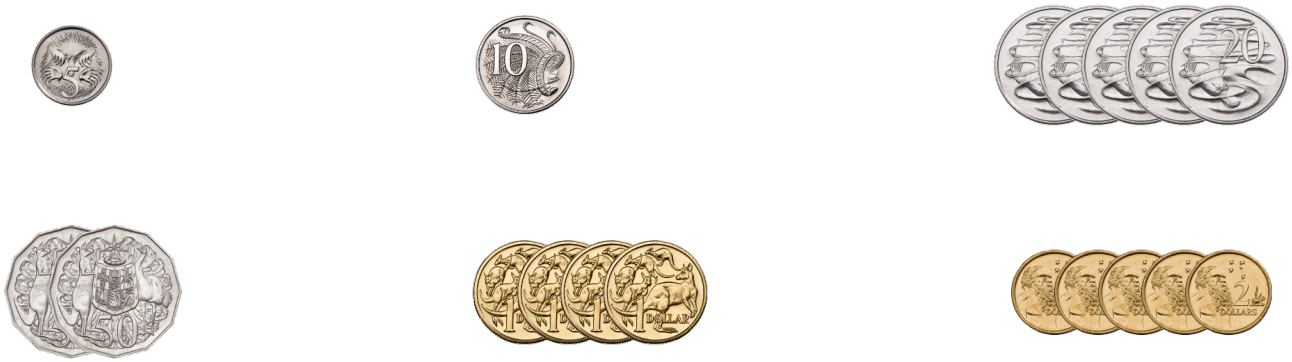

$16.15

Permission to use Australian currency coin designs was obtained from the Royal Australian Mint.

Counting Australian Coins (I)

What is the value of each set of coins?

1.

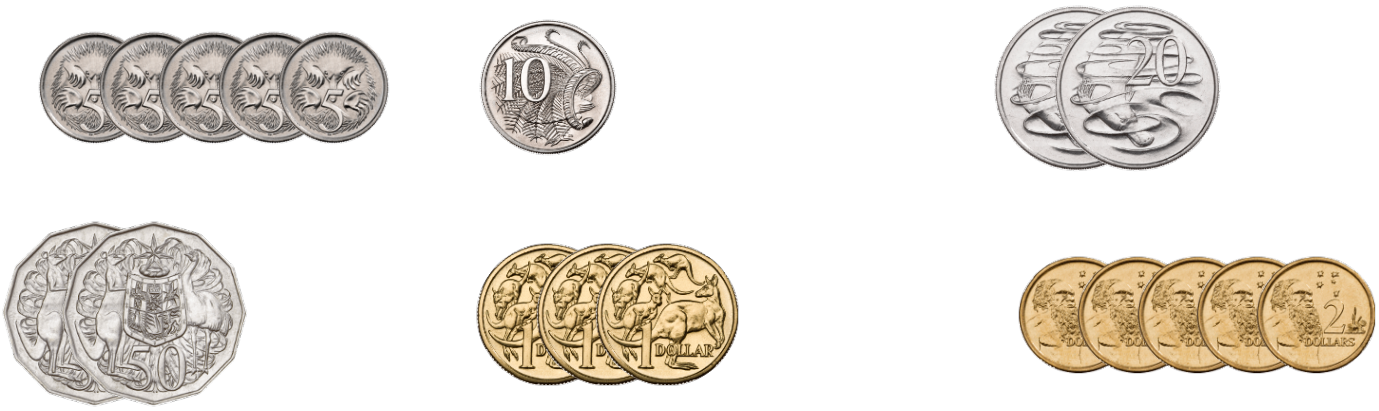

_____

2.

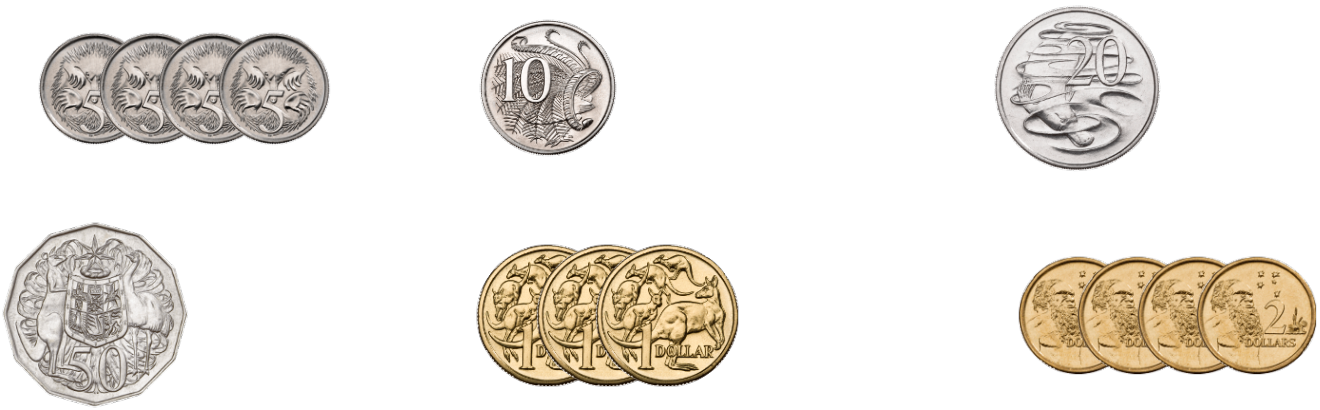

_____

Permission to use Australian currency coin designs was obtained from the Royal Australian Mint.

Counting Australian Coins (I) Answers

What is the value of each set of coins?

1.

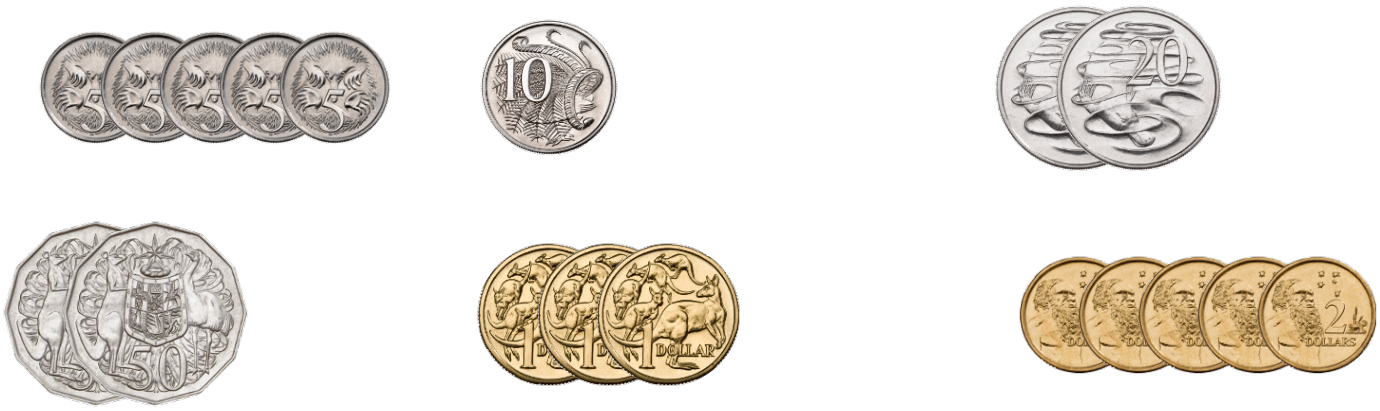

$14.75

2.

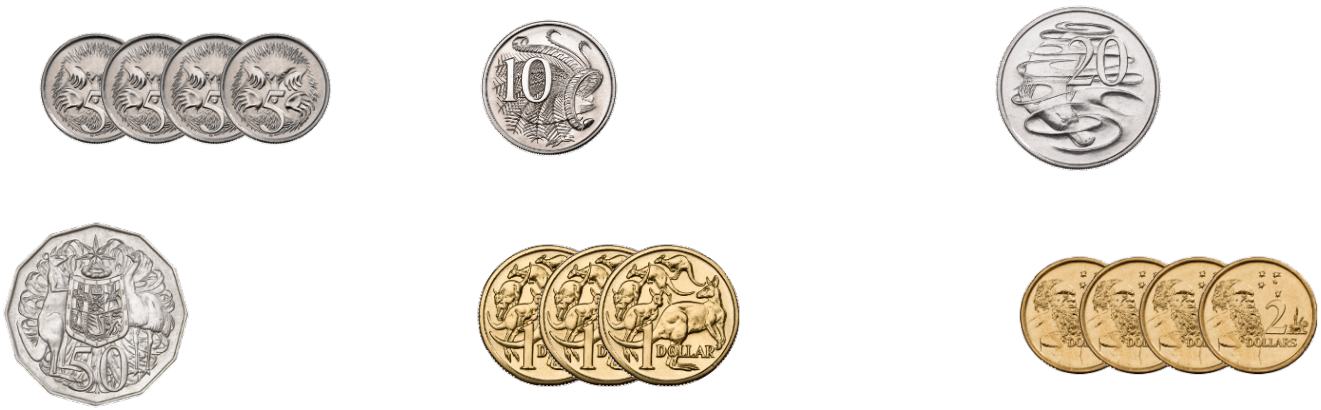

$12.00

Permission to use Australian currency coin designs was obtained from the Royal Australian Mint.

Counting Australian Coins (J)

What is the value of each set of coins?

1.

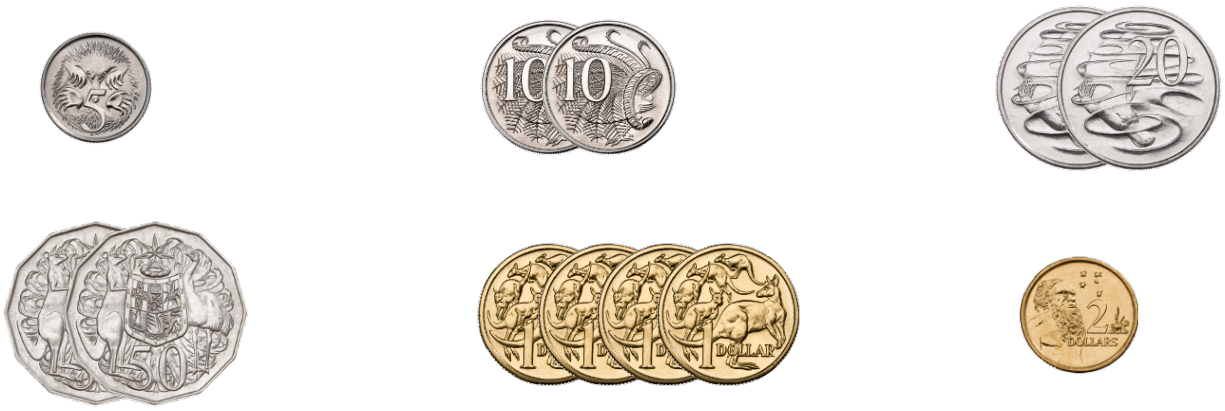

_____

2.

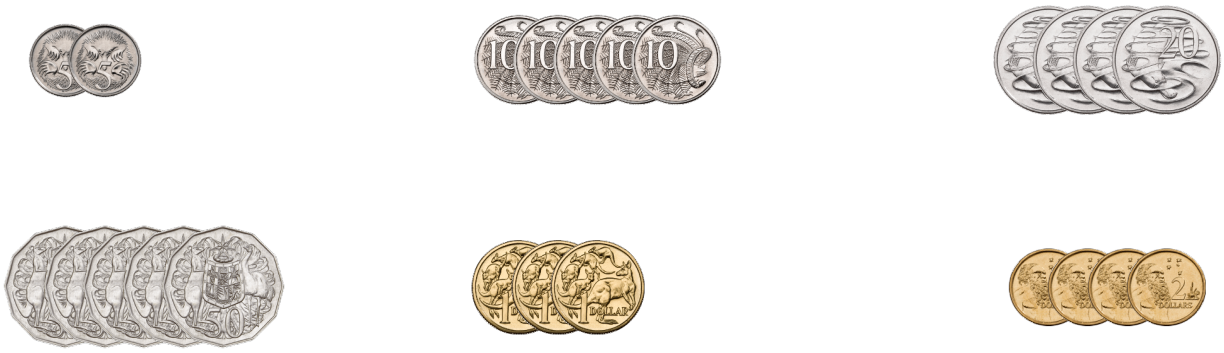

_____

Permission to use Australian currency coin designs was obtained from the Royal Australian Mint.

Counting Australian Coins (J) Answers

What is the value of each set of coins?

1.

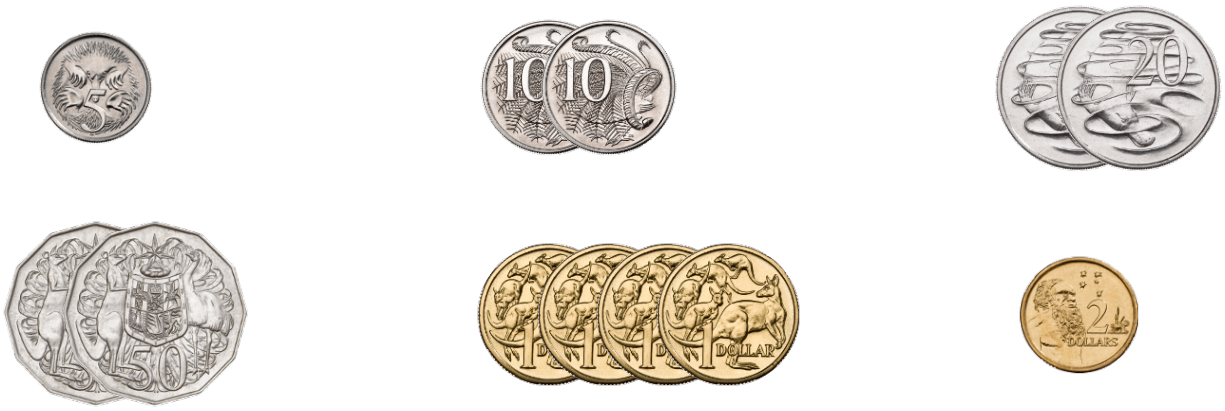

$7.65

2.

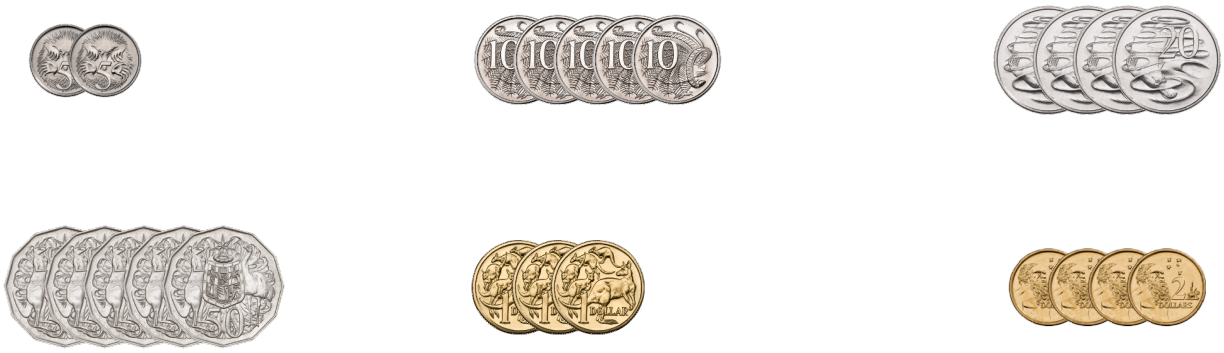

$14.90

Permission to use Australian currency coin designs was obtained from the Royal Australian Mint.