Counting British Coins (A)

What is the value of each set of coins?

1.

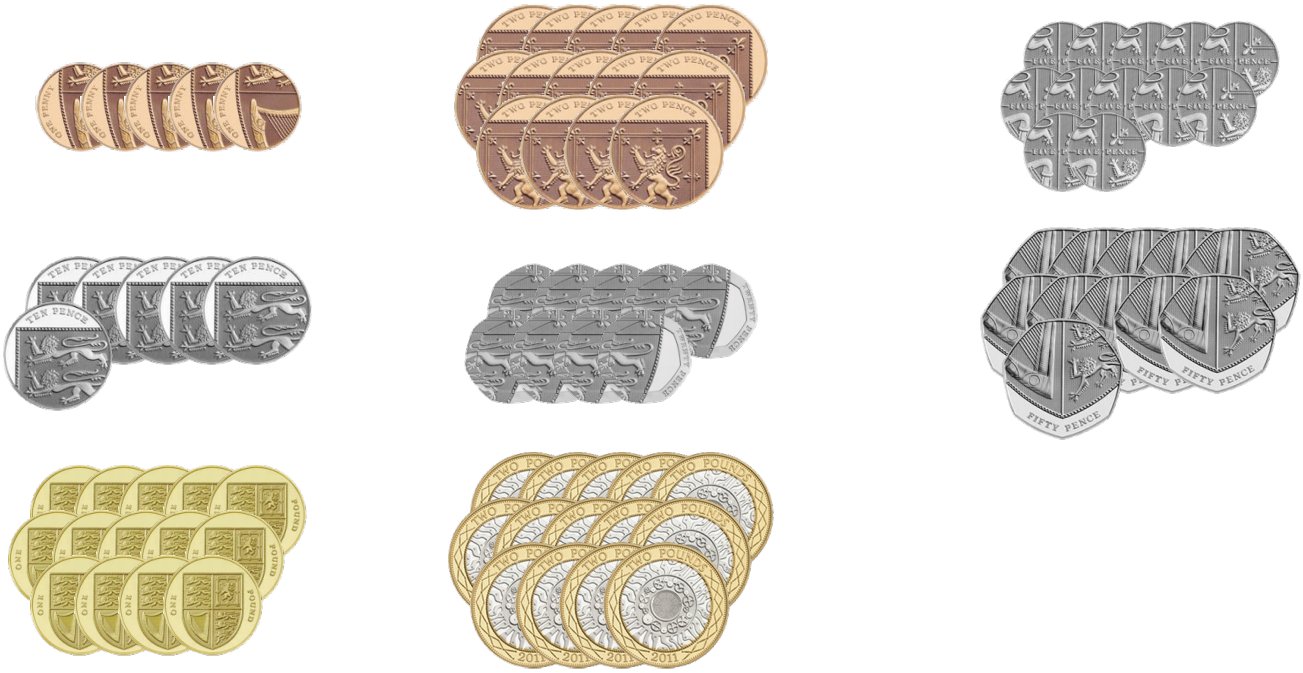

_____

2.

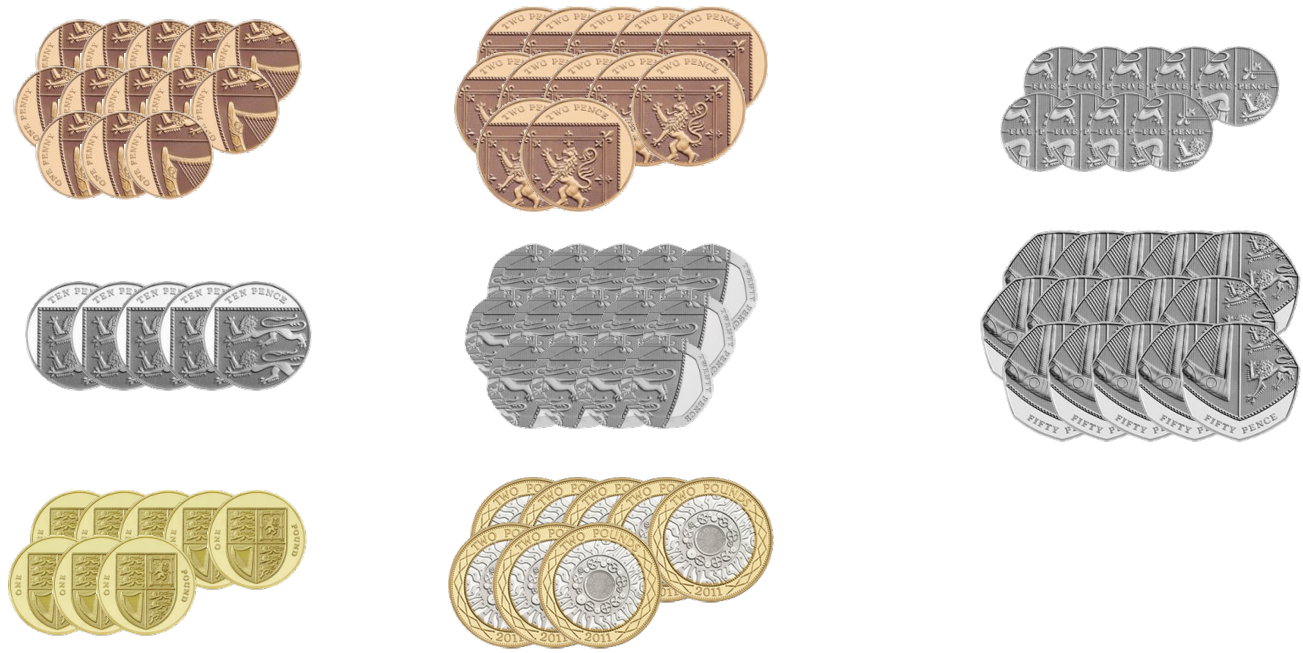

_____

British coin images from the Royal Mint

Counting British Coins (A) Answers

What is the value of each set of coins?

1.

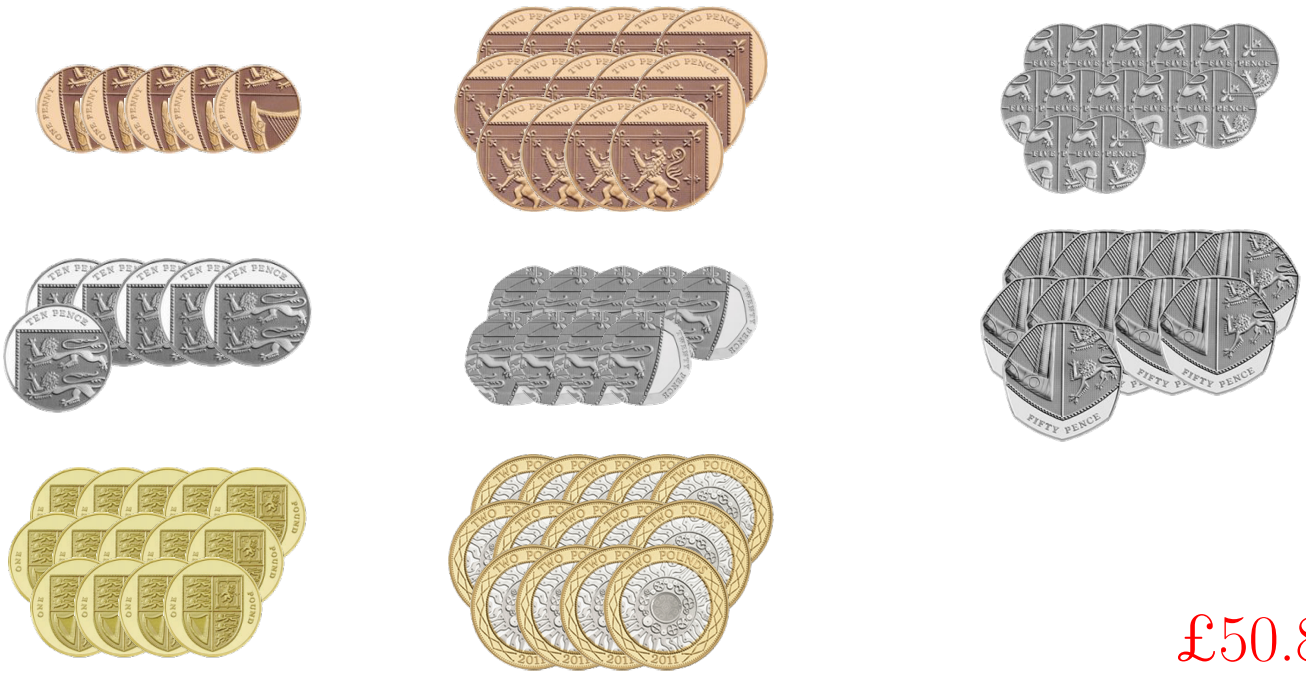

£50.83

2.

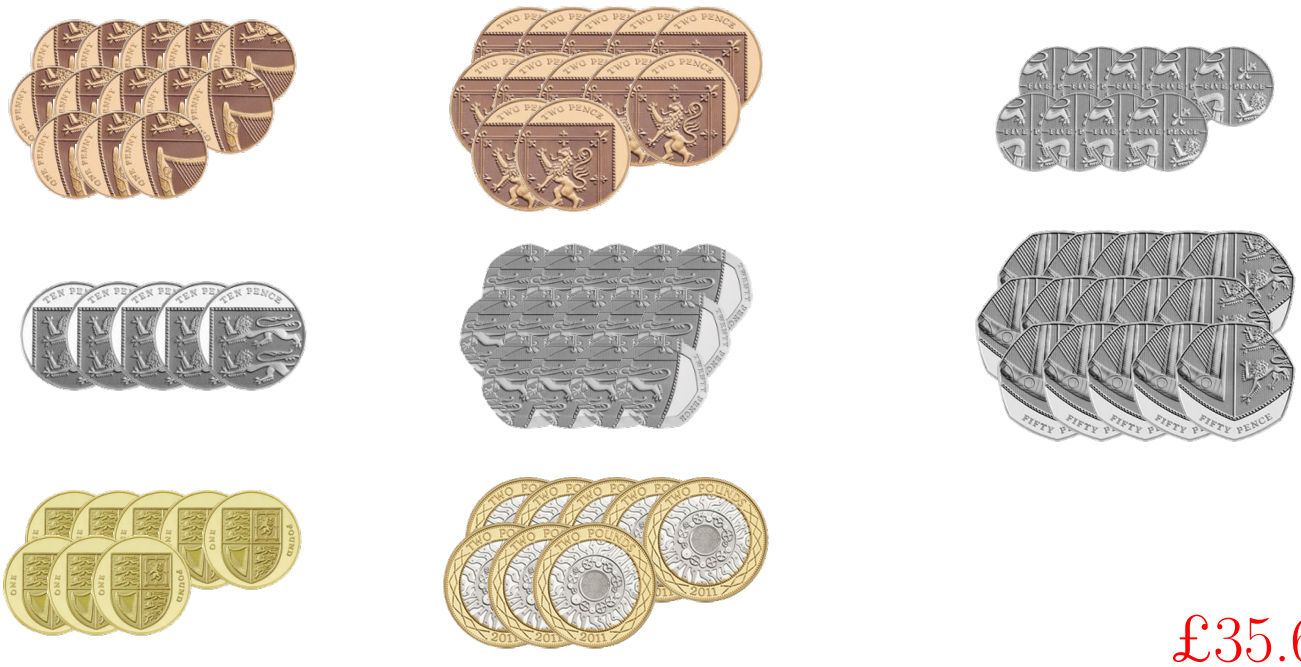

£35.62

British coin images from the Royal Mint