Counting Coins (A)

What is the value of each group of coins?

1.

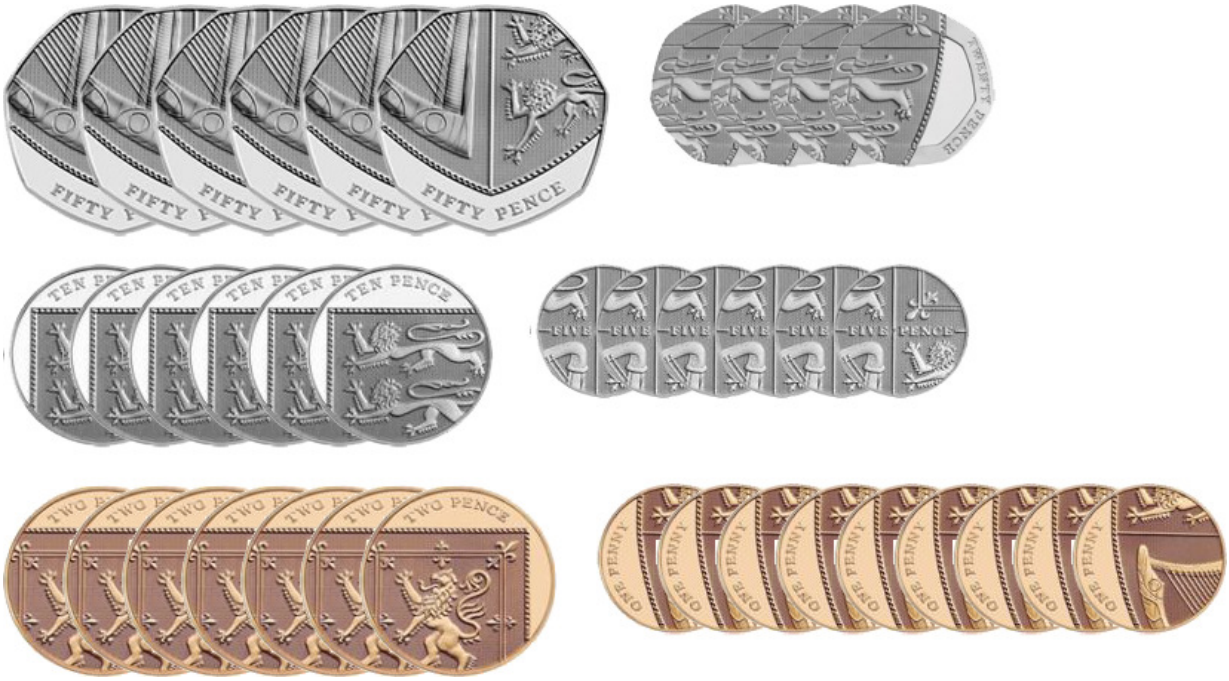

£_____

2.

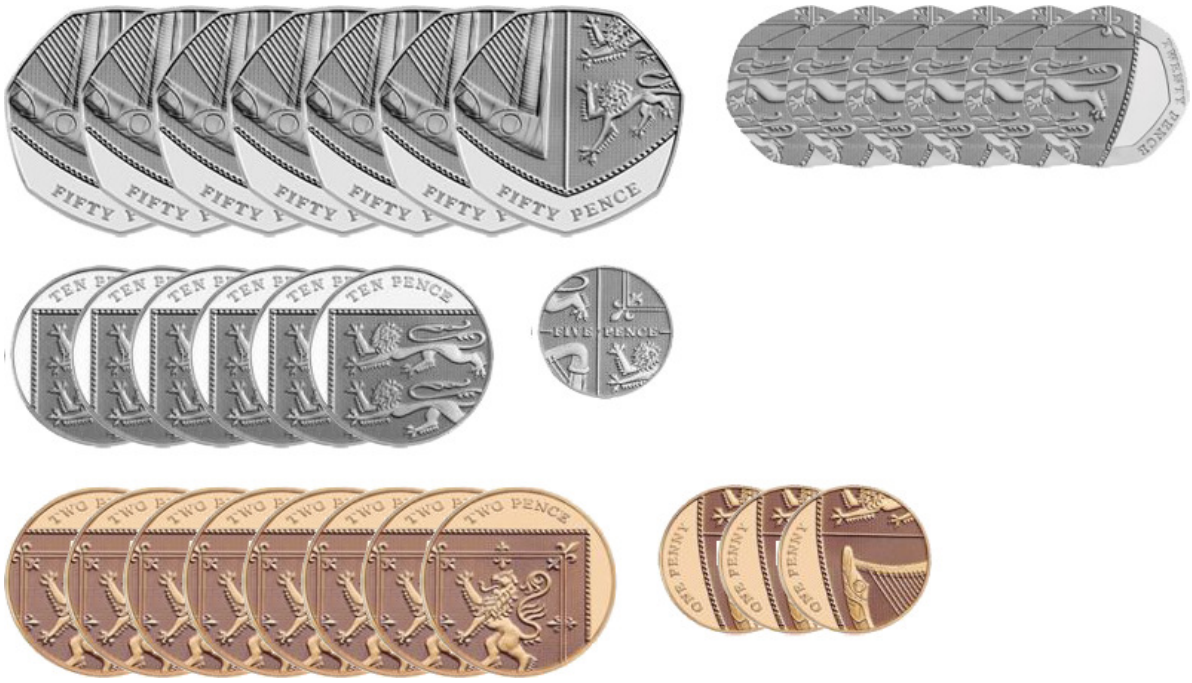

£_____

British coin images from the Royal Mint

Counting Coins (A) Answers

What is the value of each group of coins?

1.

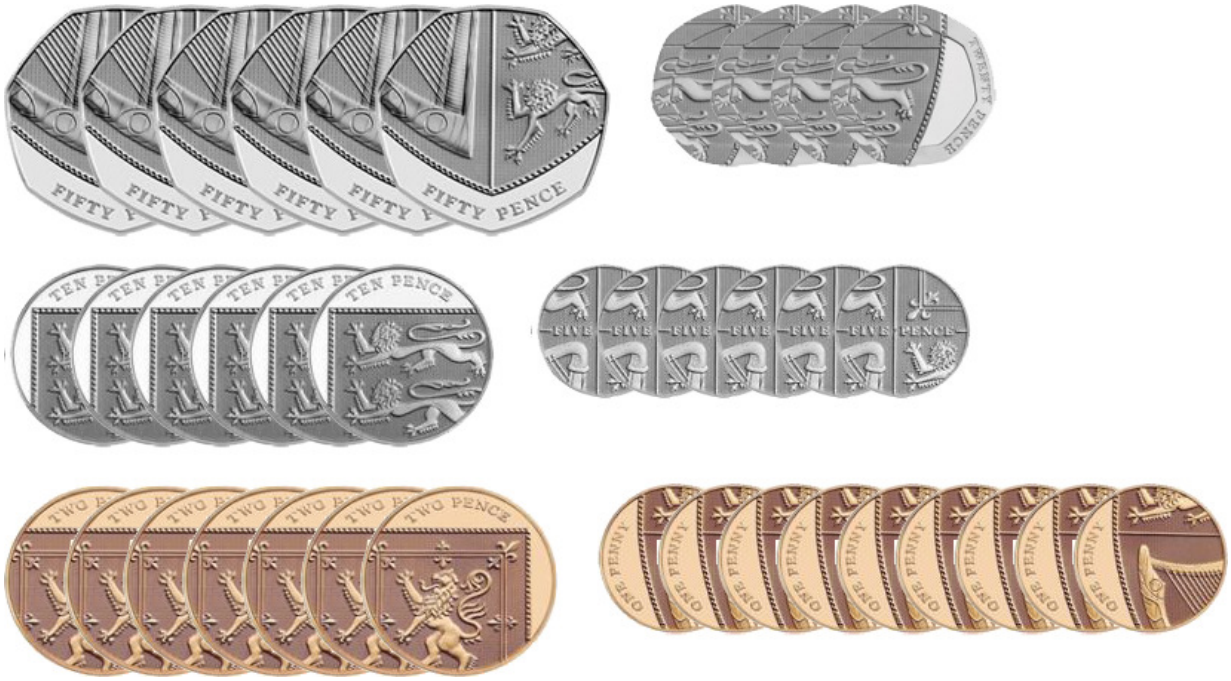

£4.93

2.

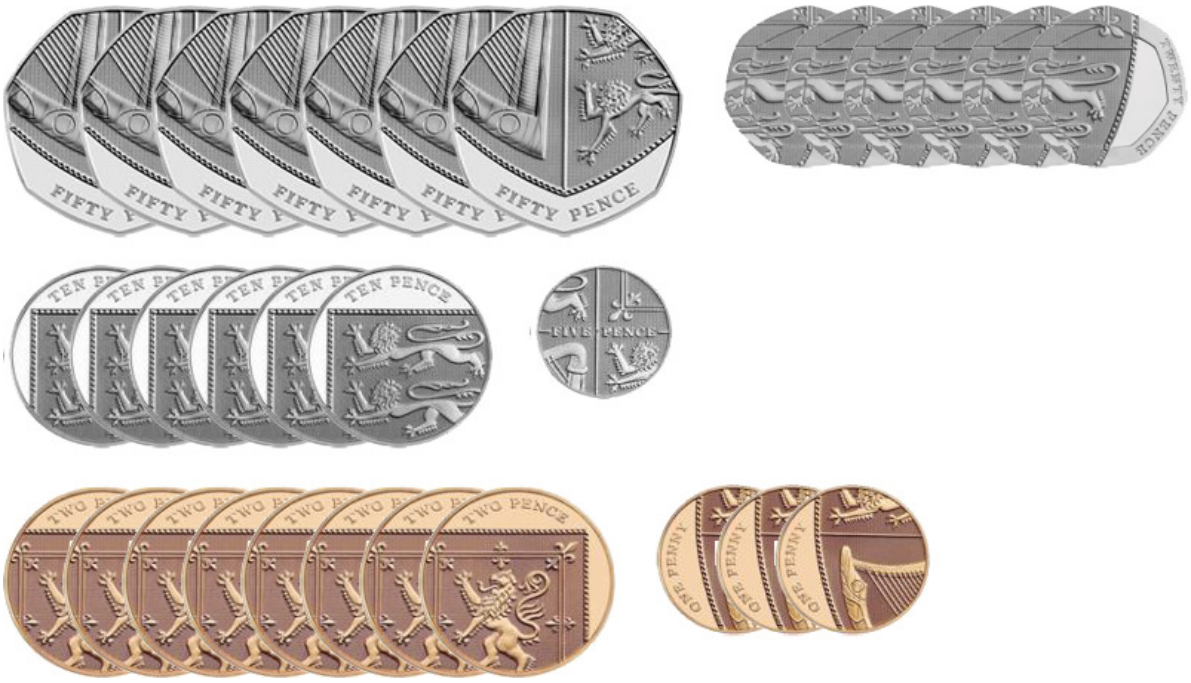

£5.54

British coin images from the Royal Mint

Counting Coins (B)

What is the value of each group of coins?

1.

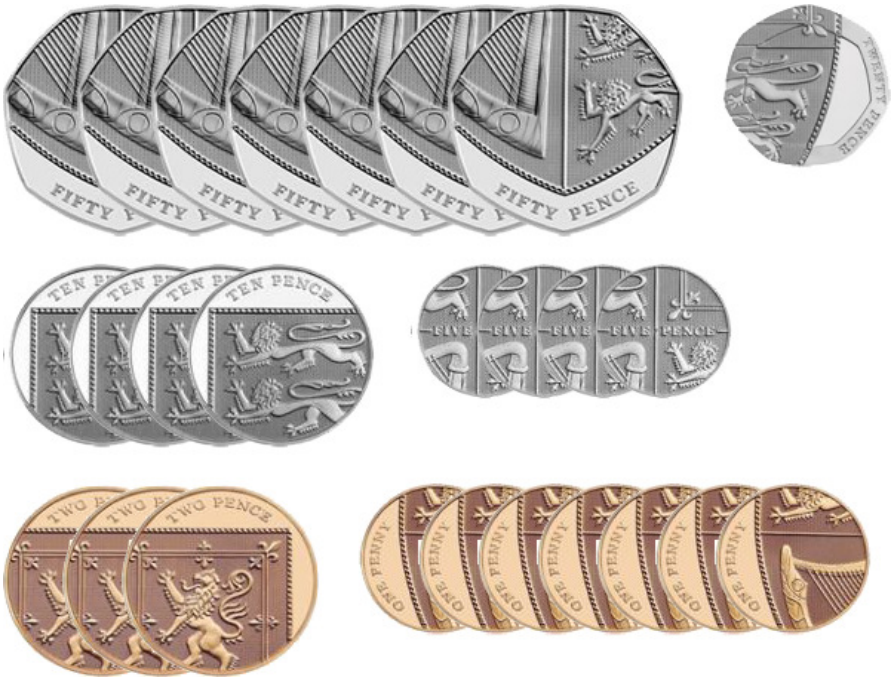

£_____

2.

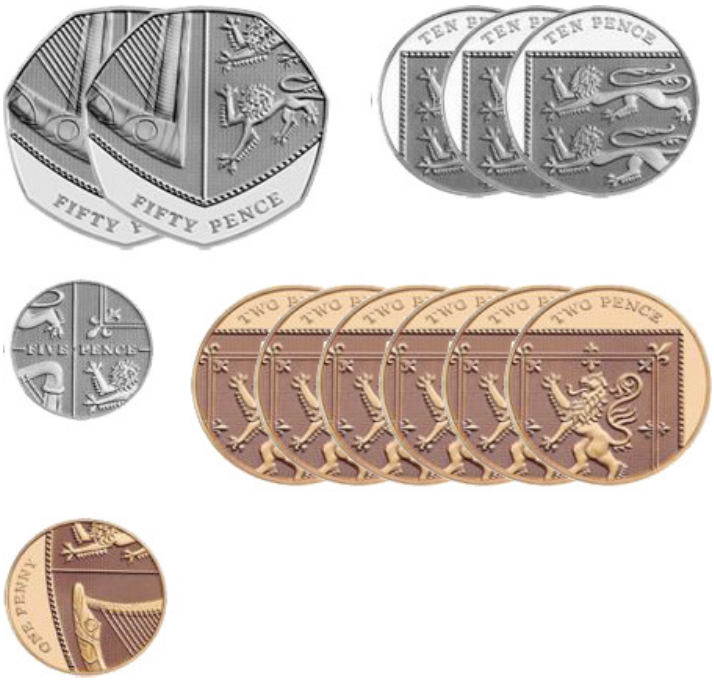

£_____

British coin images from the Royal Mint

Counting Coins (B) Answers

What is the value of each group of coins?

1.

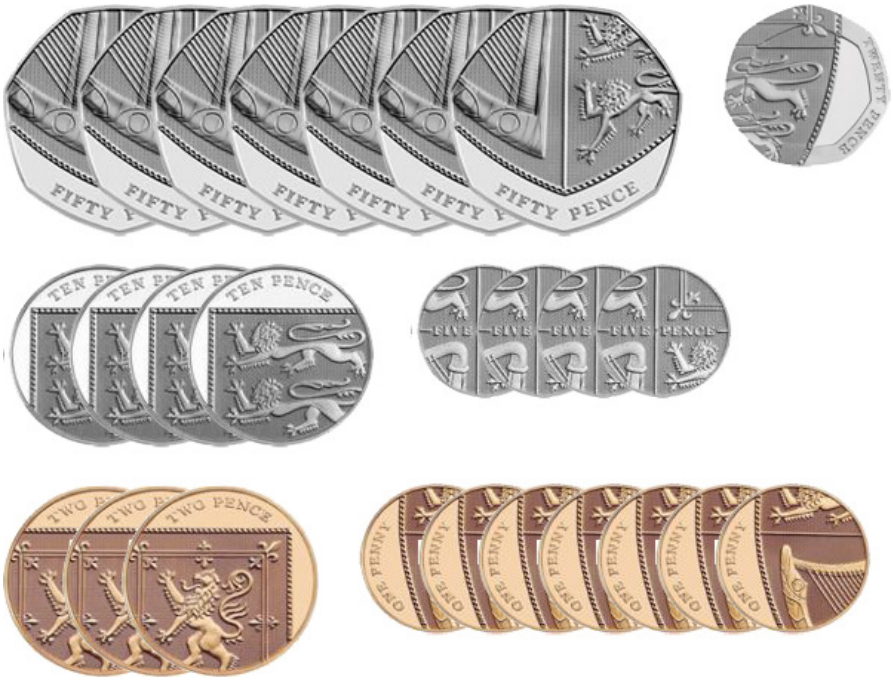

£4.43

2.

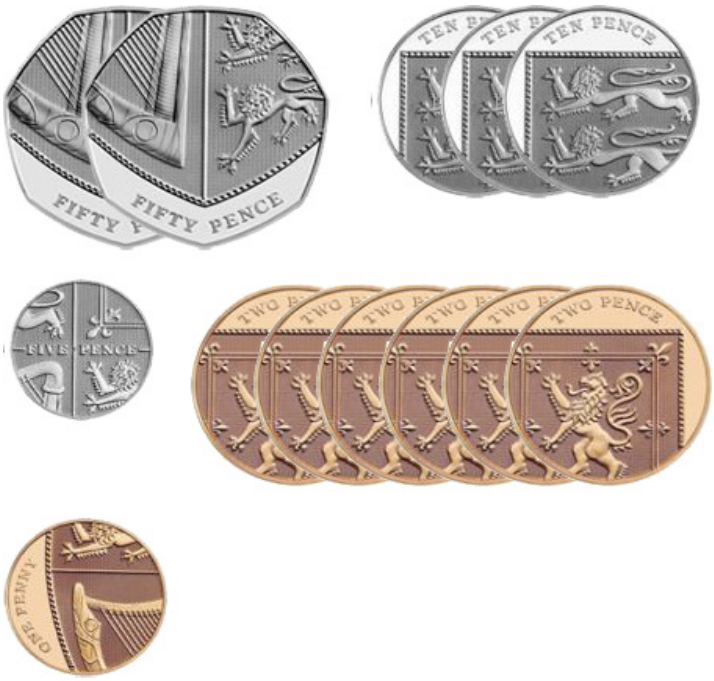

£1.48

British coin images from the Royal Mint

Counting Coins (C)

What is the value of each group of coins?

1.

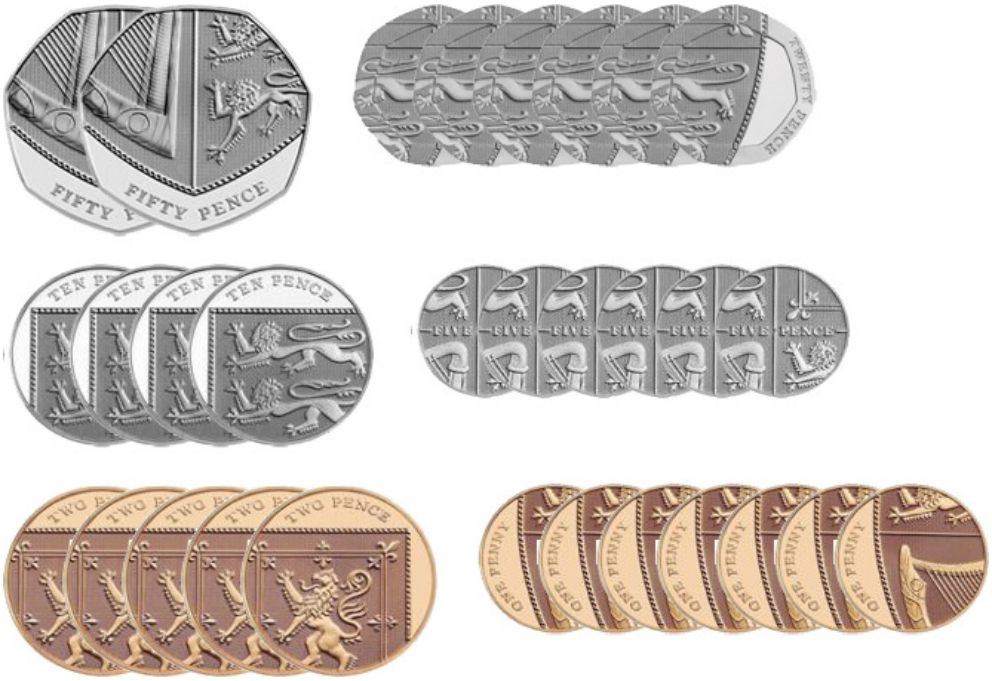

£_____

2.

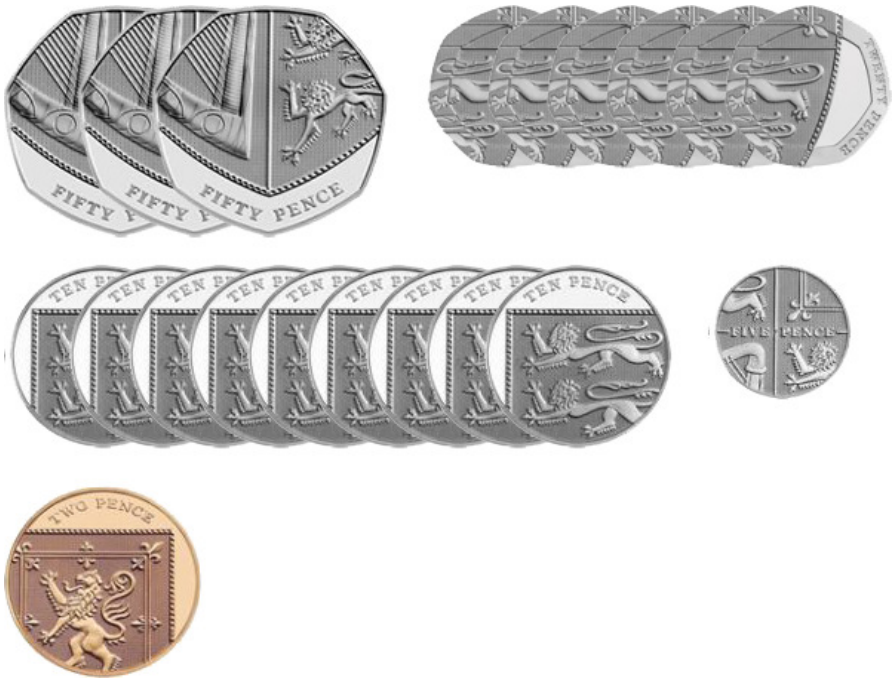

£_____

British coin images from the Royal Mint

Counting Coins (C) Answers

What is the value of each group of coins?

1.

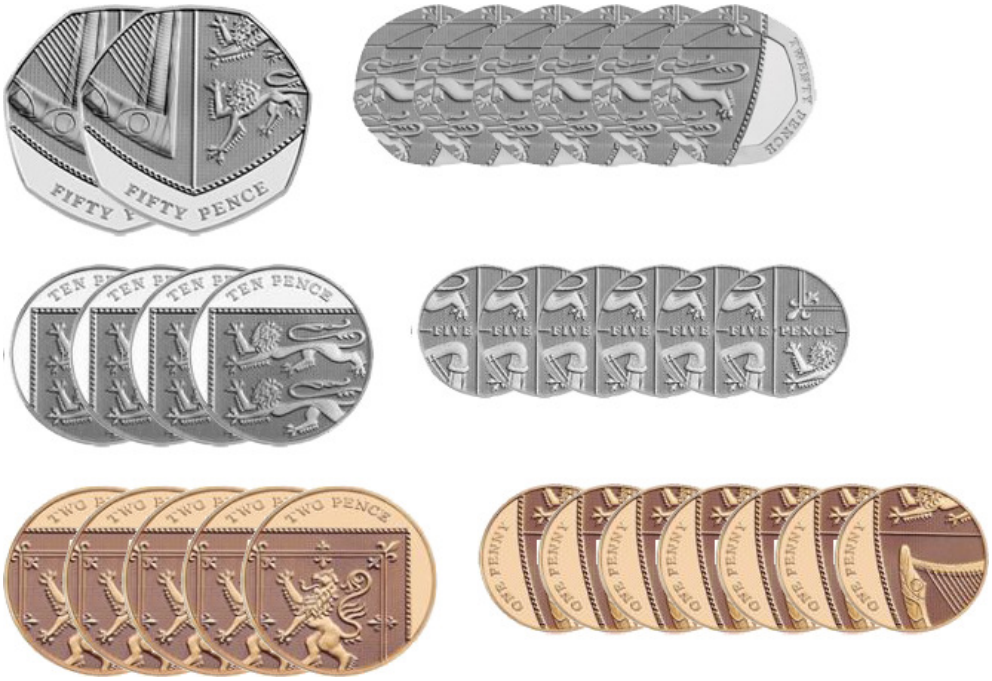

£3.07

2.

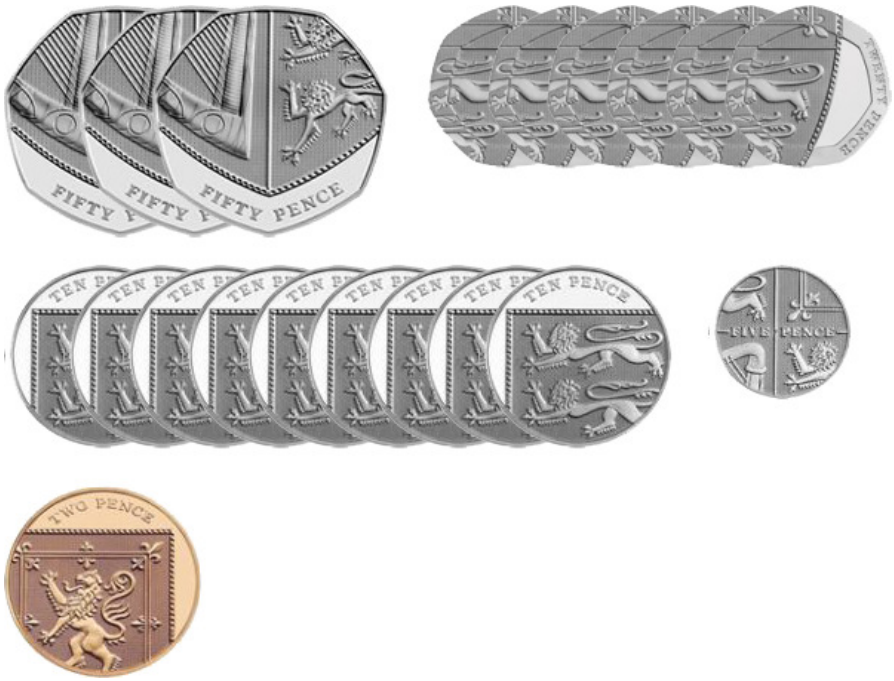

£3.67

British coin images from the Royal Mint

Counting Coins (D)

What is the value of each group of coins?

1.

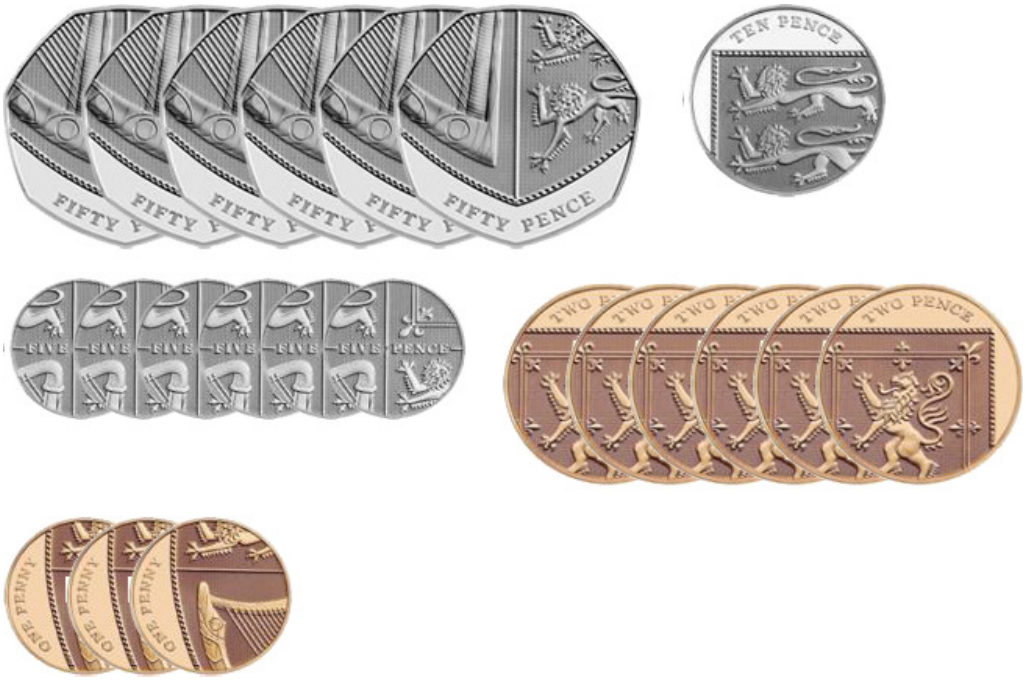

£_____

2.

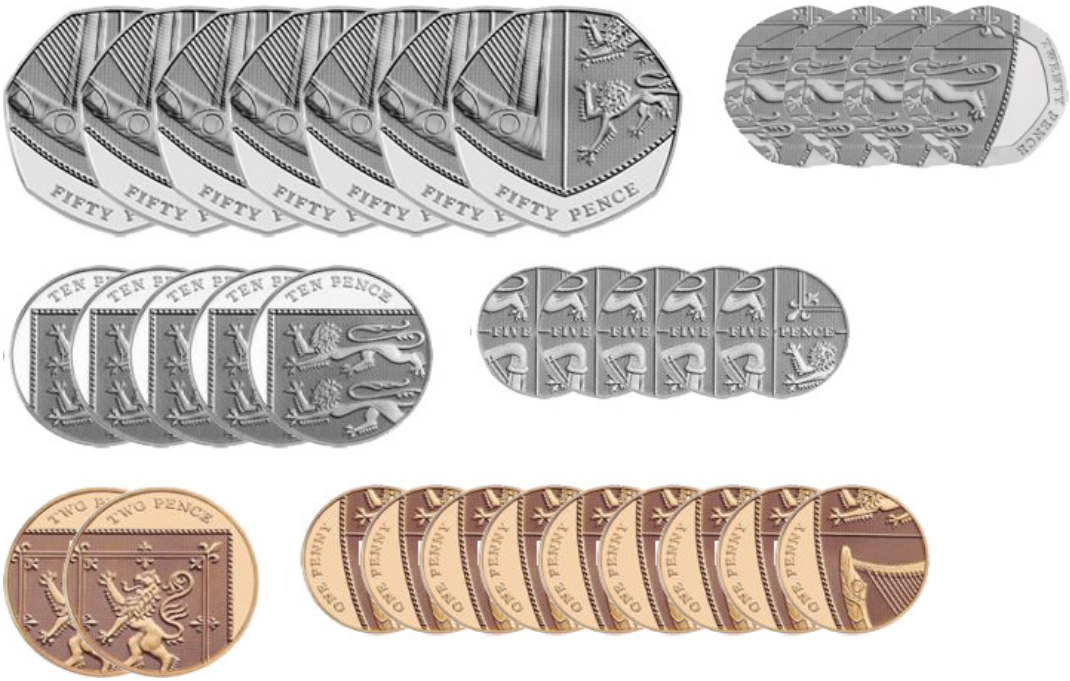

£_____

British coin images from the Royal Mint

Counting Coins (D) Answers

What is the value of each group of coins?

1.

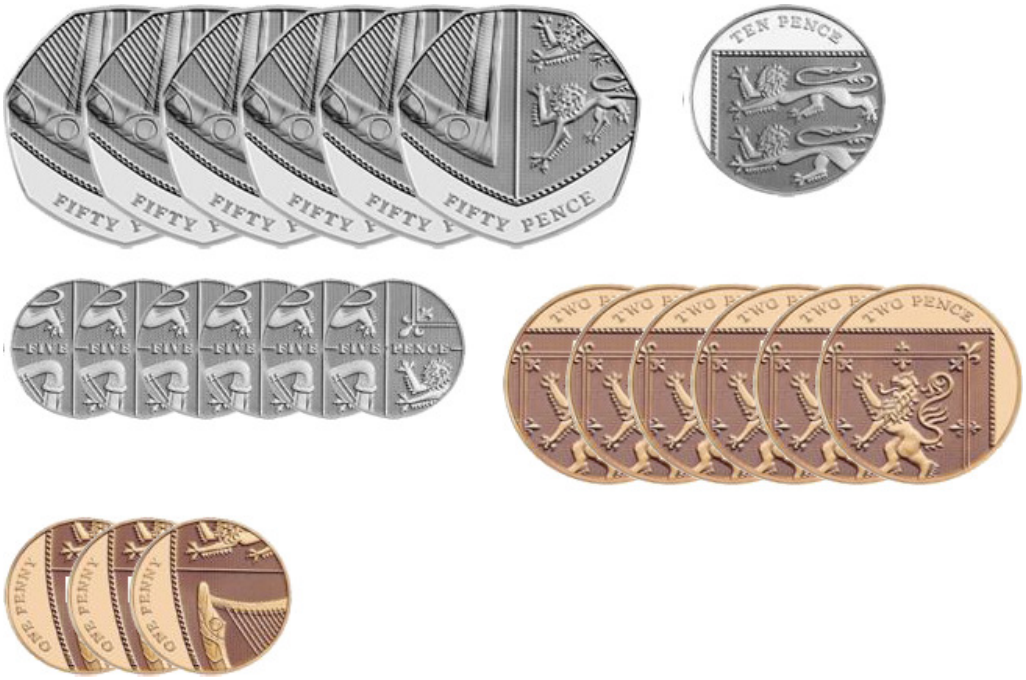

£3.55

2.

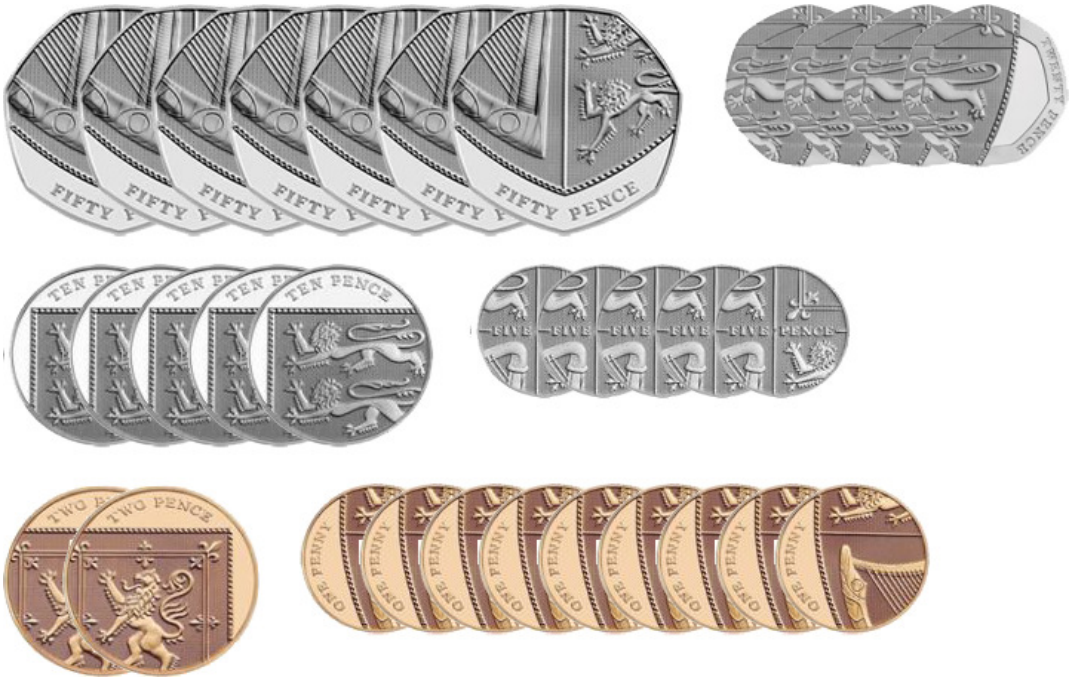

£5.18

British coin images from the Royal Mint

Counting Coins (E)

What is the value of each group of coins?

1.

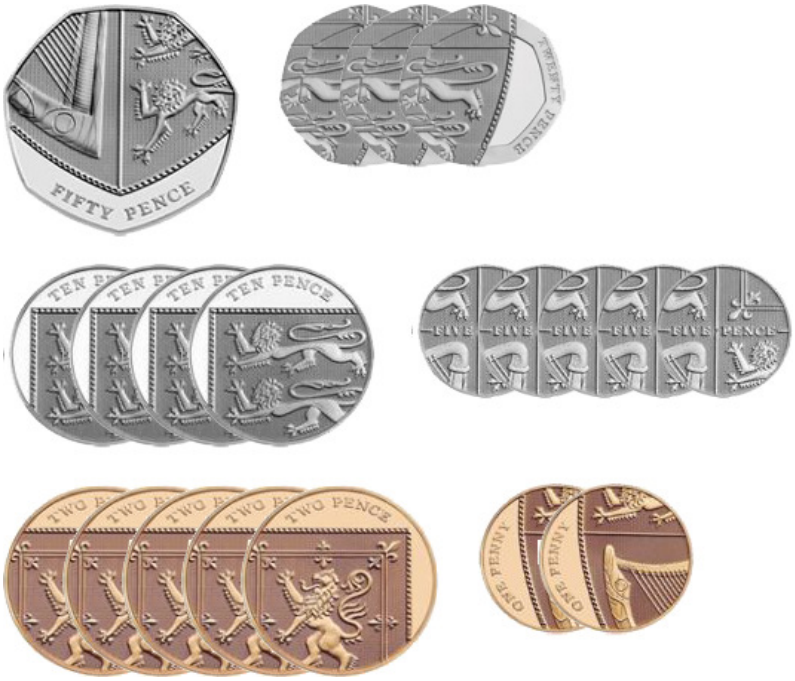

£_____

2.

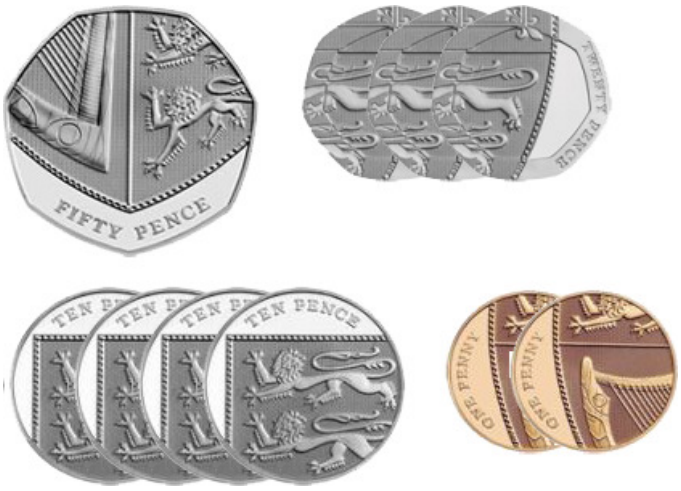

£_____

British coin images from the Royal Mint

Counting Coins (E) Answers

What is the value of each group of coins?

1.

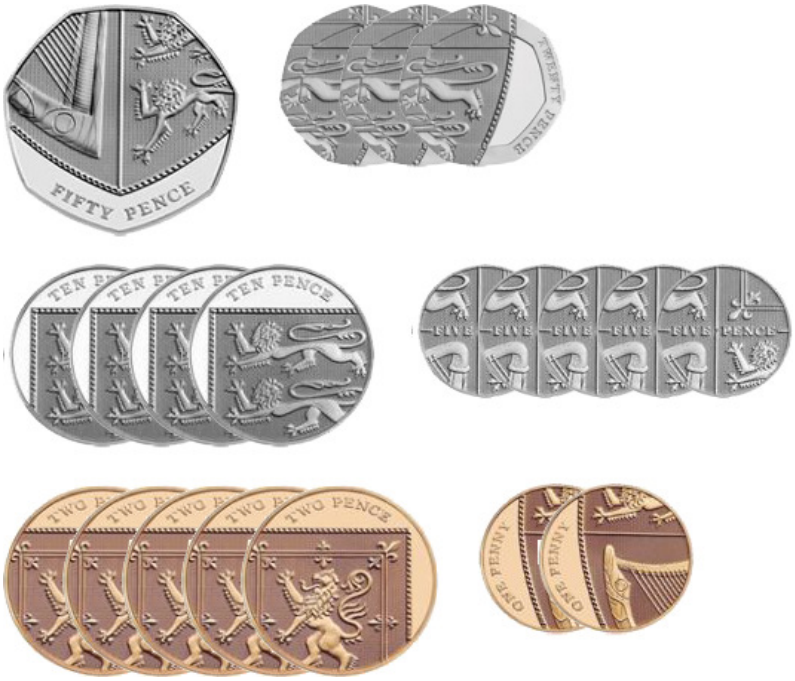

£1.87

2.

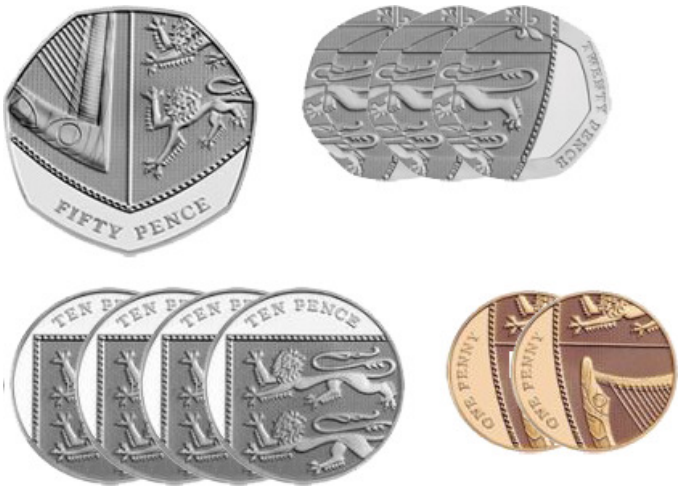

£1.52

British coin images from the Royal Mint

Counting Coins (F)

What is the value of each group of coins?

1.

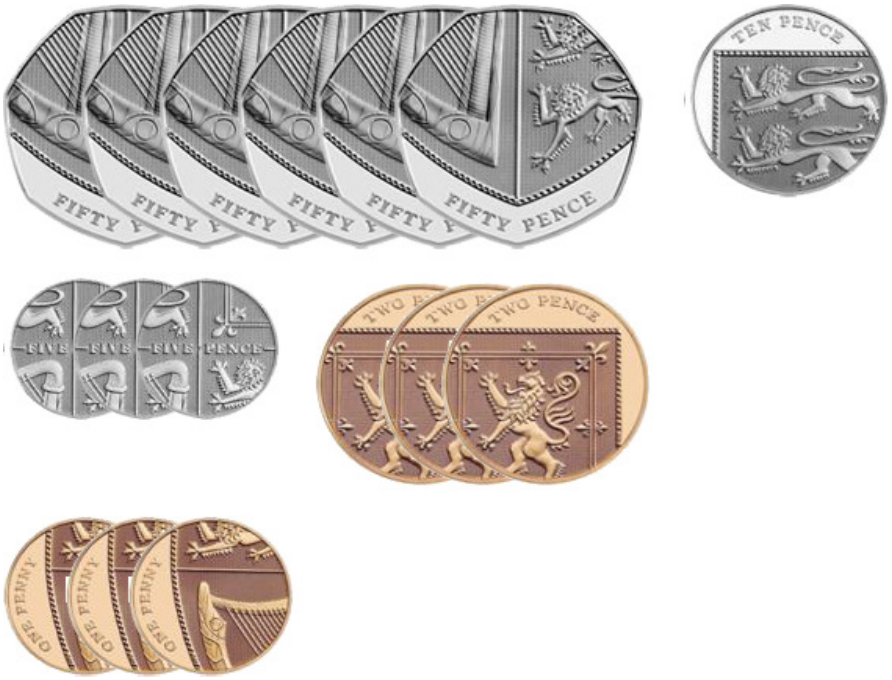

£_____

2.

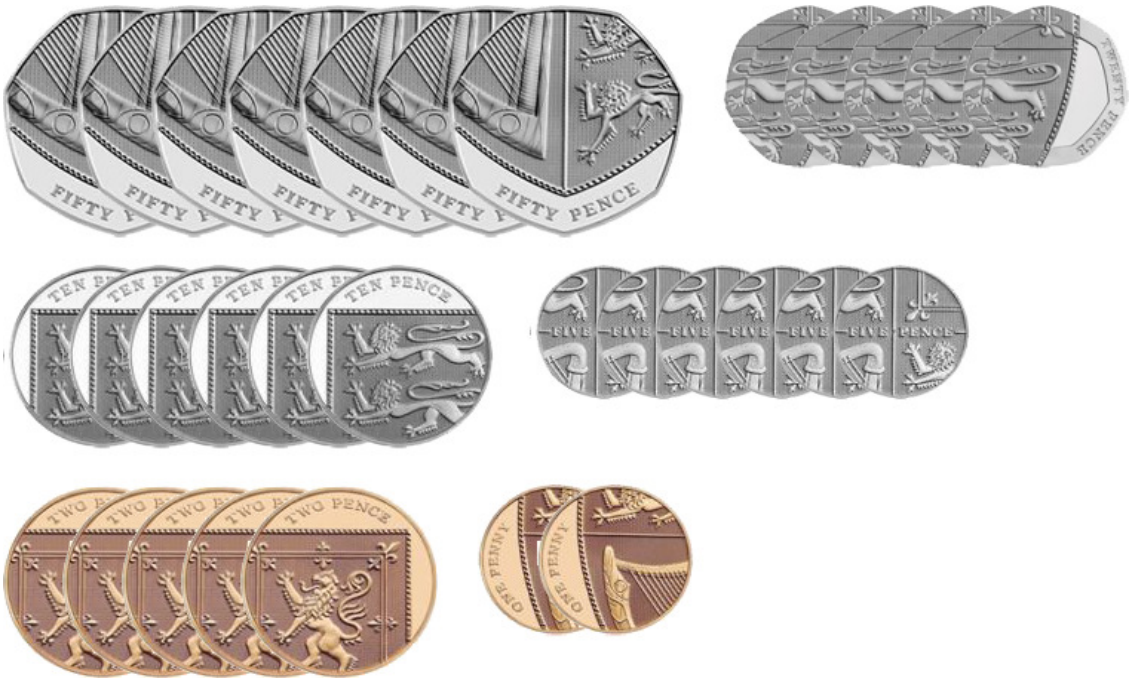

£_____

British coin images from the Royal Mint

Counting Coins (F) Answers

What is the value of each group of coins?

1.

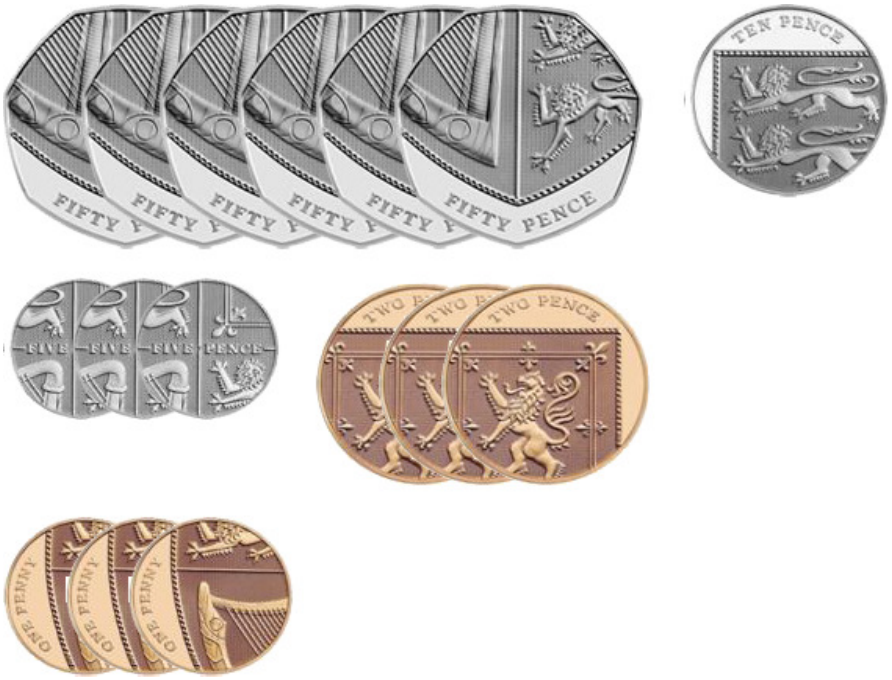

£3.34

2.

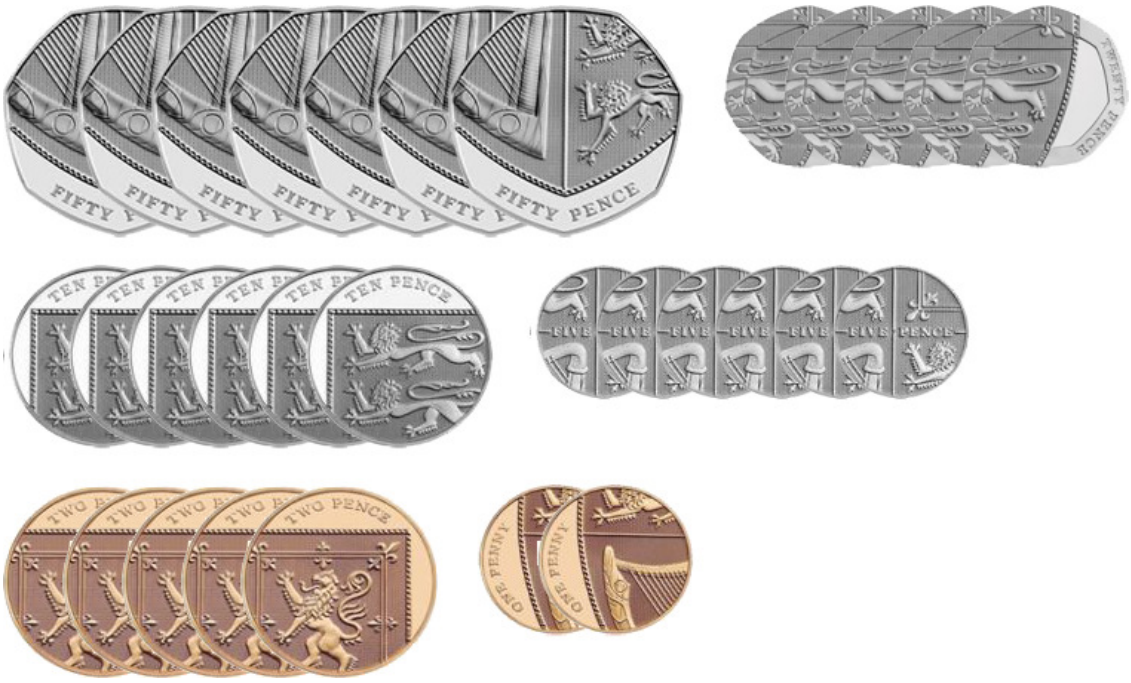

£5.52

British coin images from the Royal Mint

Counting Coins (G)

What is the value of each group of coins?

1.

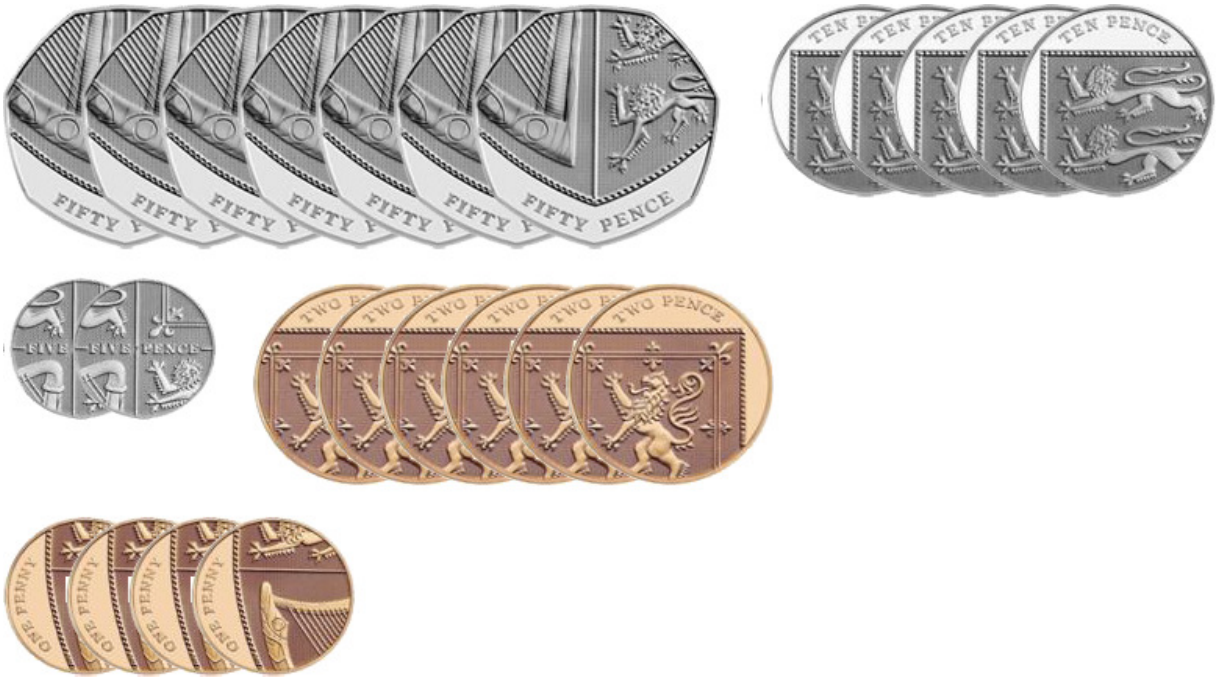

£_____

2.

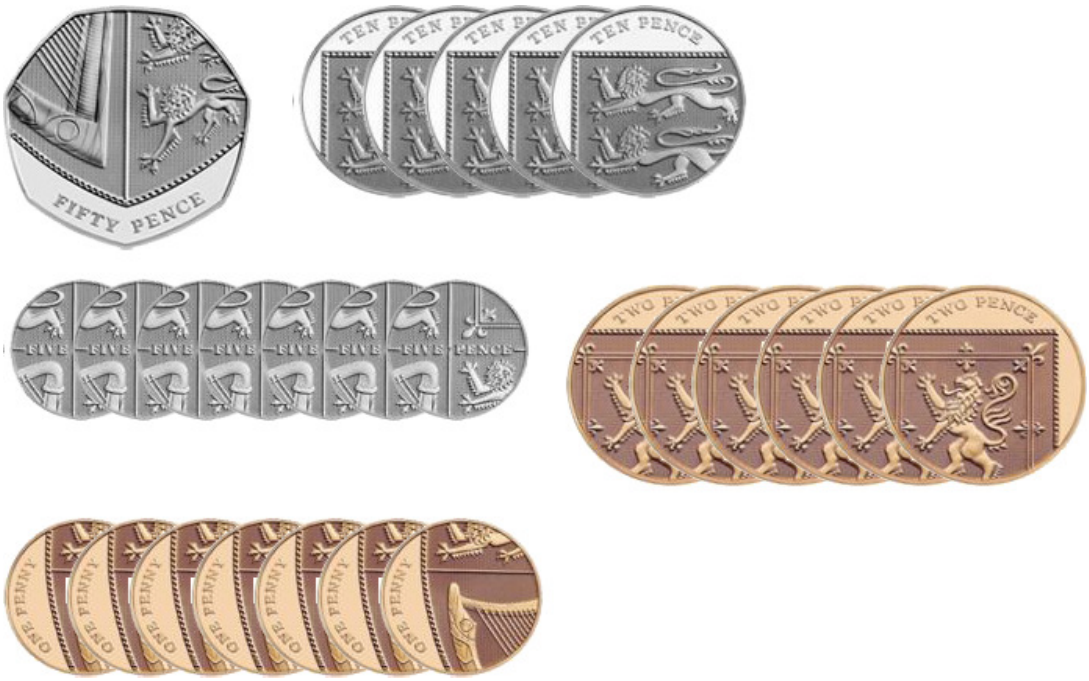

£_____

British coin images from the Royal Mint

Counting Coins (G) Answers

What is the value of each group of coins?

1.

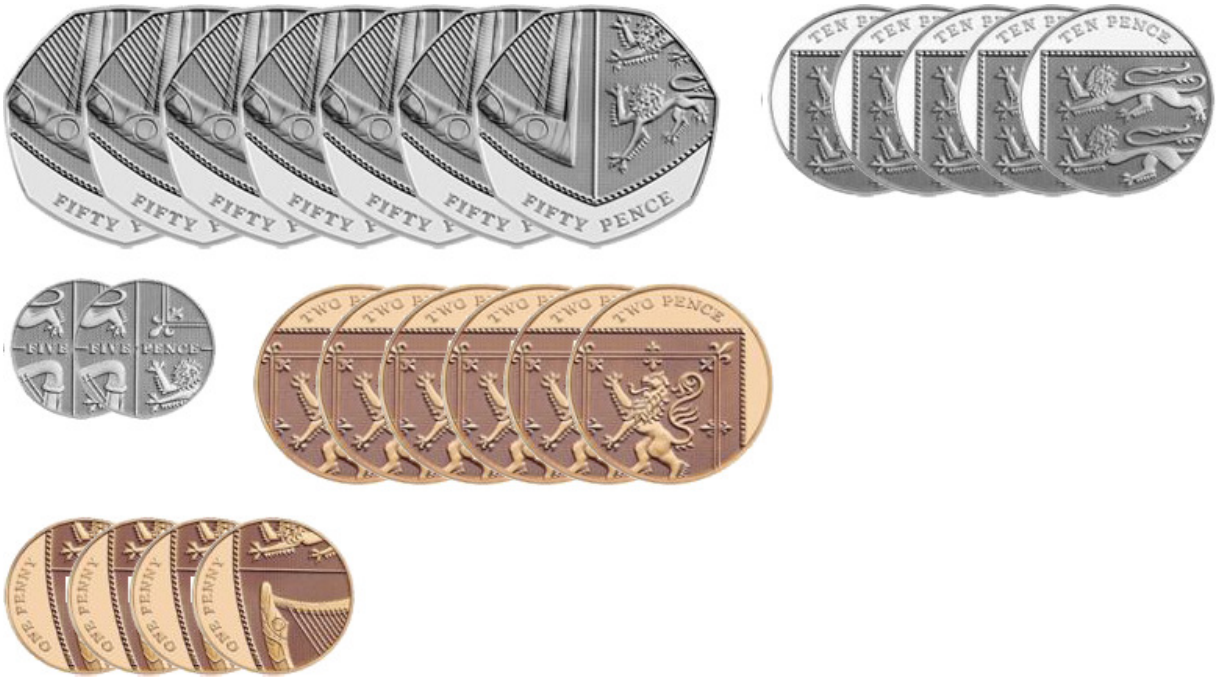

£4.26

2.

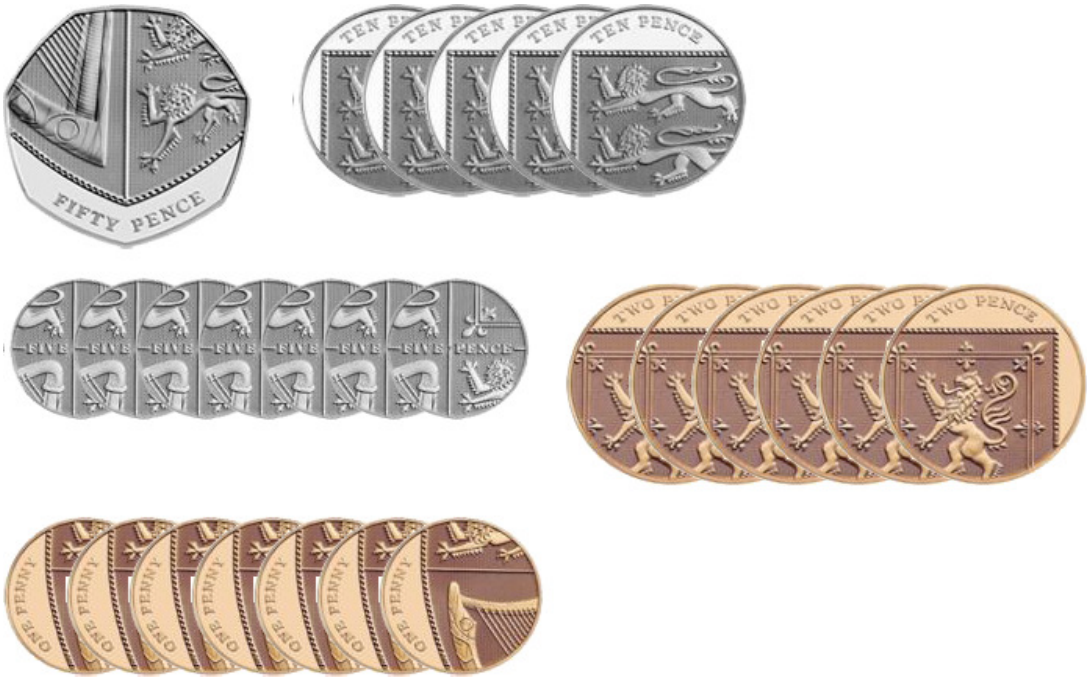

£1.54

British coin images from the Royal Mint

Counting Coins (H)

What is the value of each group of coins?

1.

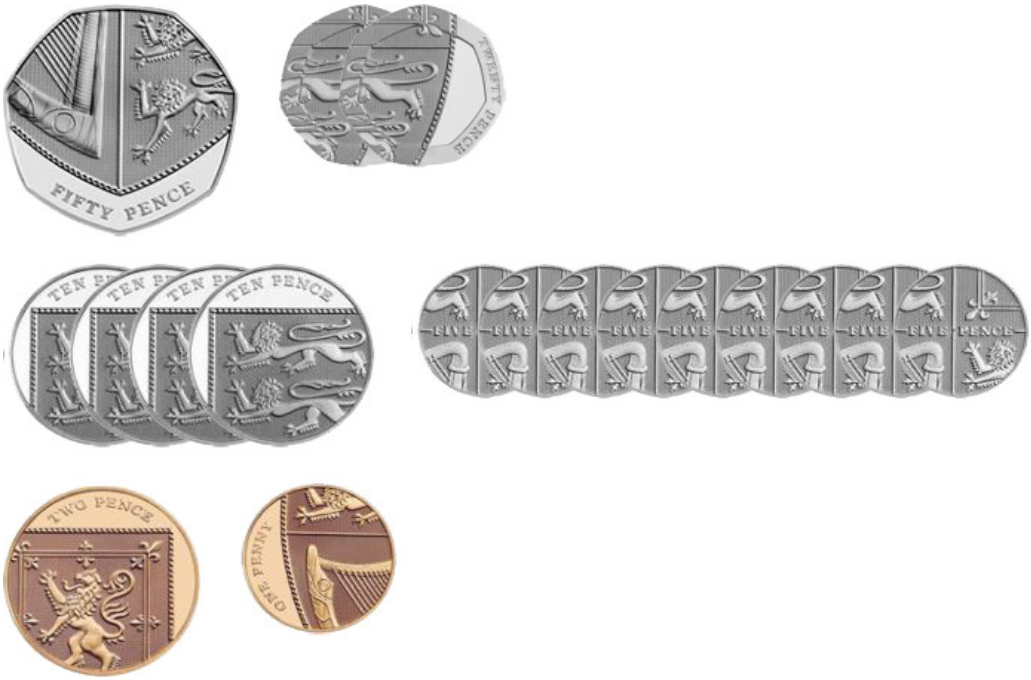

£_____

2.

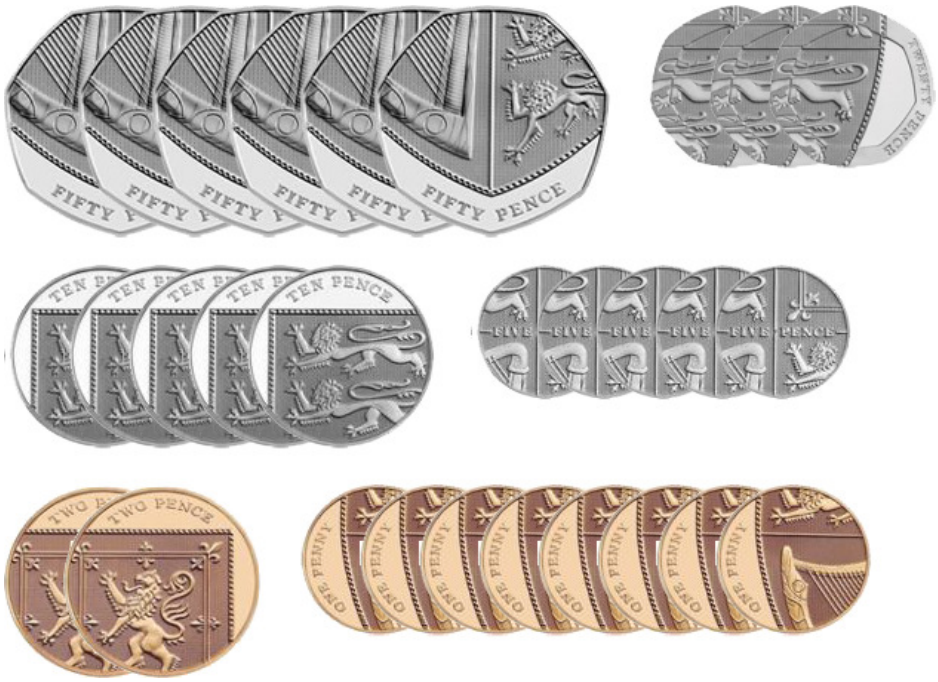

£_____

British coin images from the Royal Mint

Counting Coins (H) Answers

What is the value of each group of coins?

1.

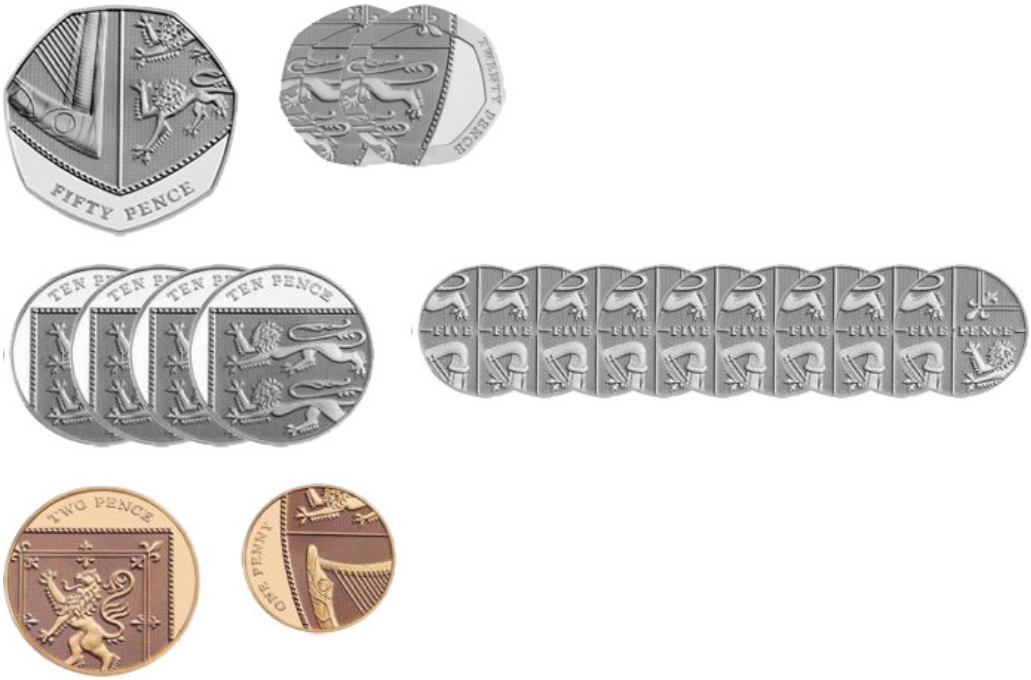

£1.78

2.

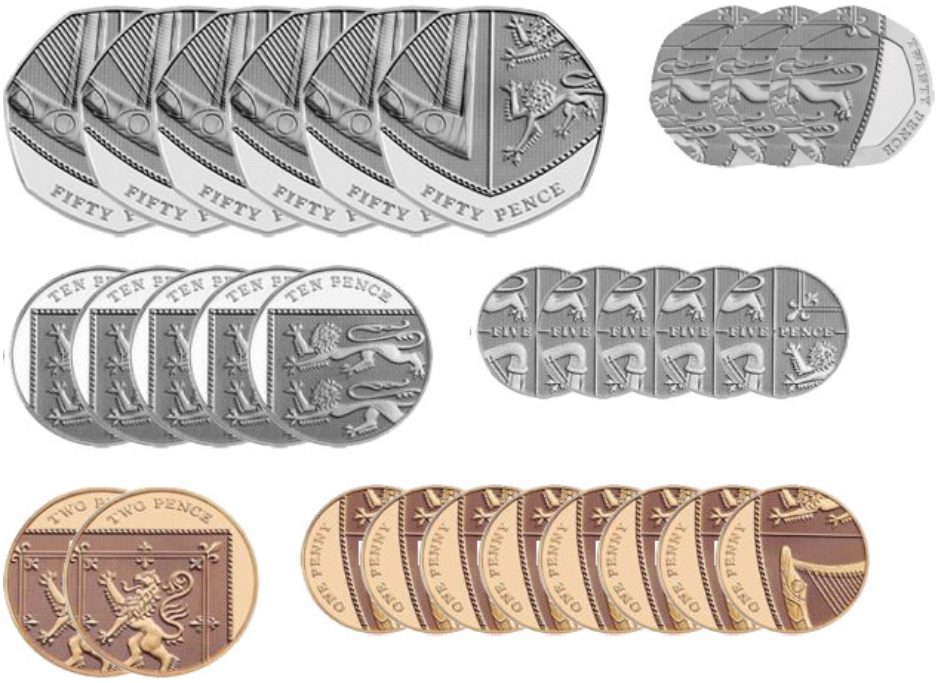

£4.47

British coin images from the Royal Mint

Counting Coins (I)

What is the value of each group of coins?

1.

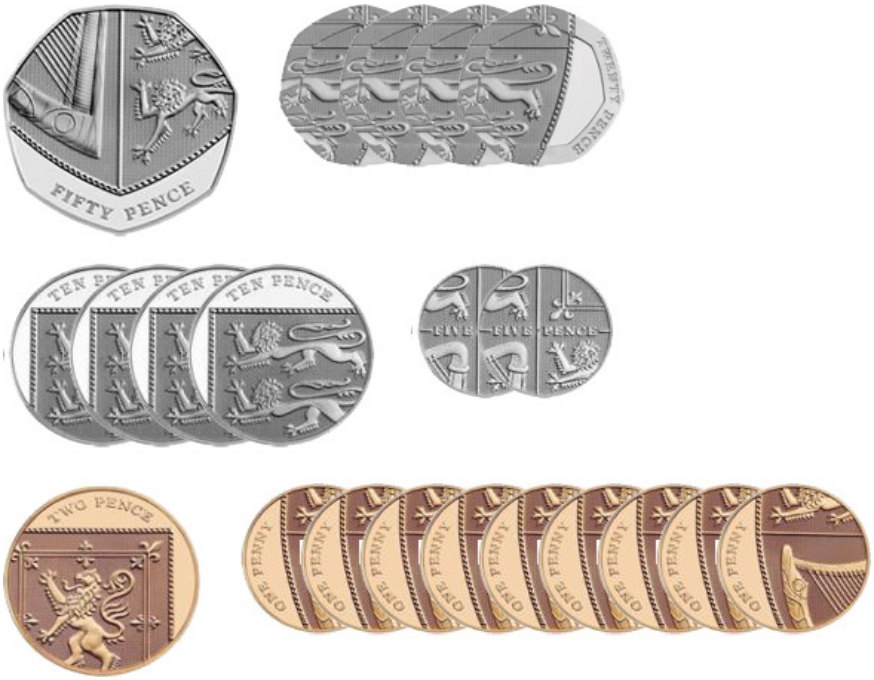

£_____

2.

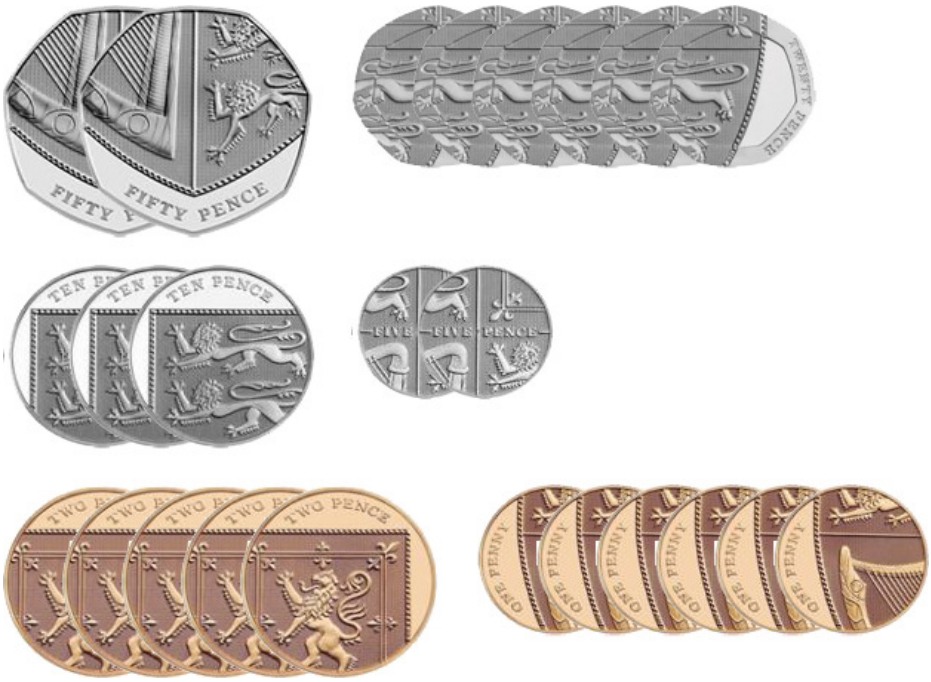

£_____

British coin images from the Royal Mint

Counting Coins (I) Answers

What is the value of each group of coins?

1.

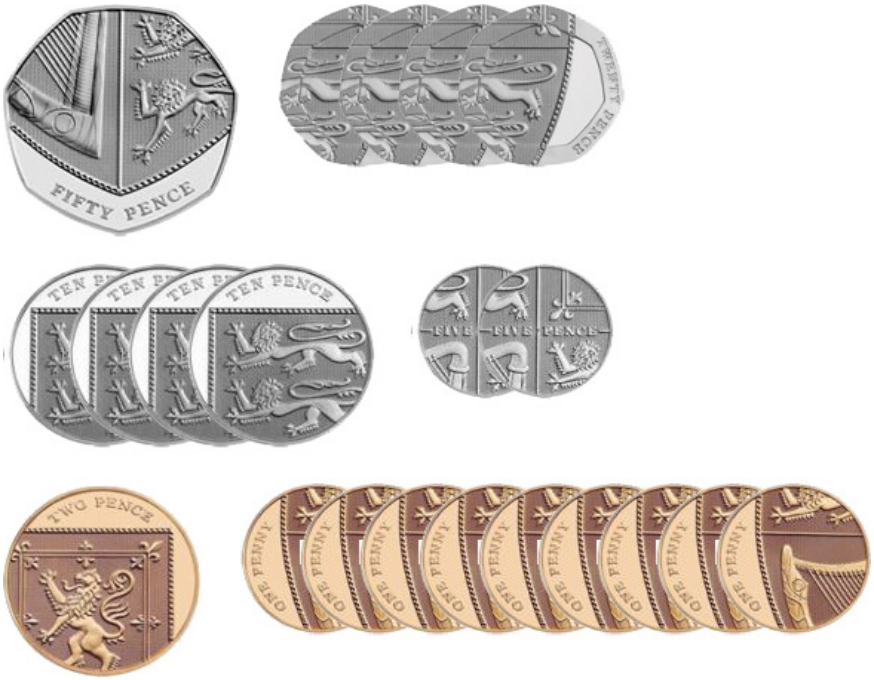

£1.91

2.

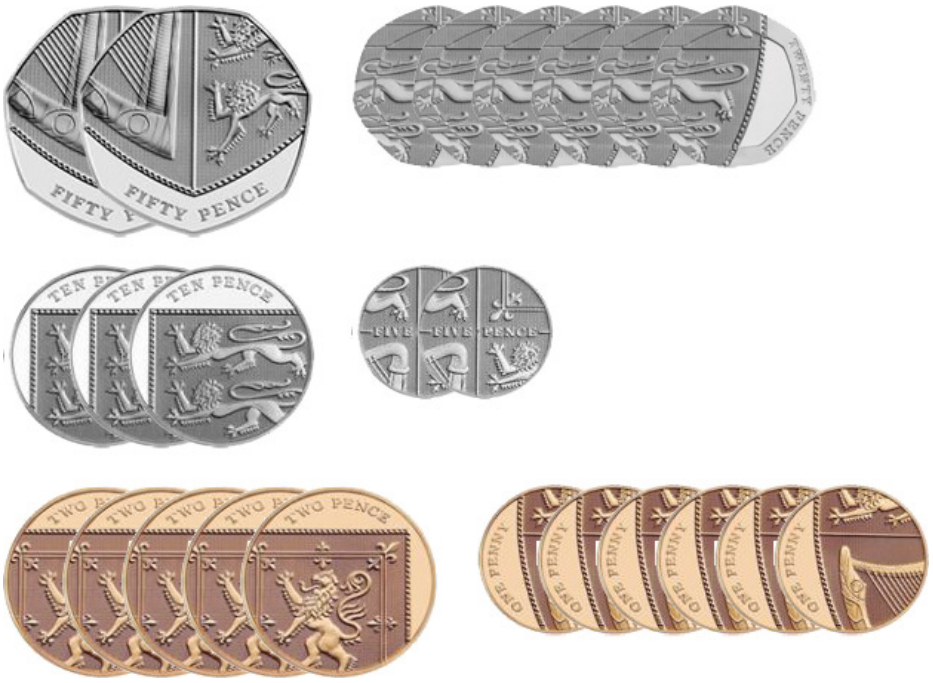

£2.76

British coin images from the Royal Mint

Counting Coins (J)

What is the value of each group of coins?

1.

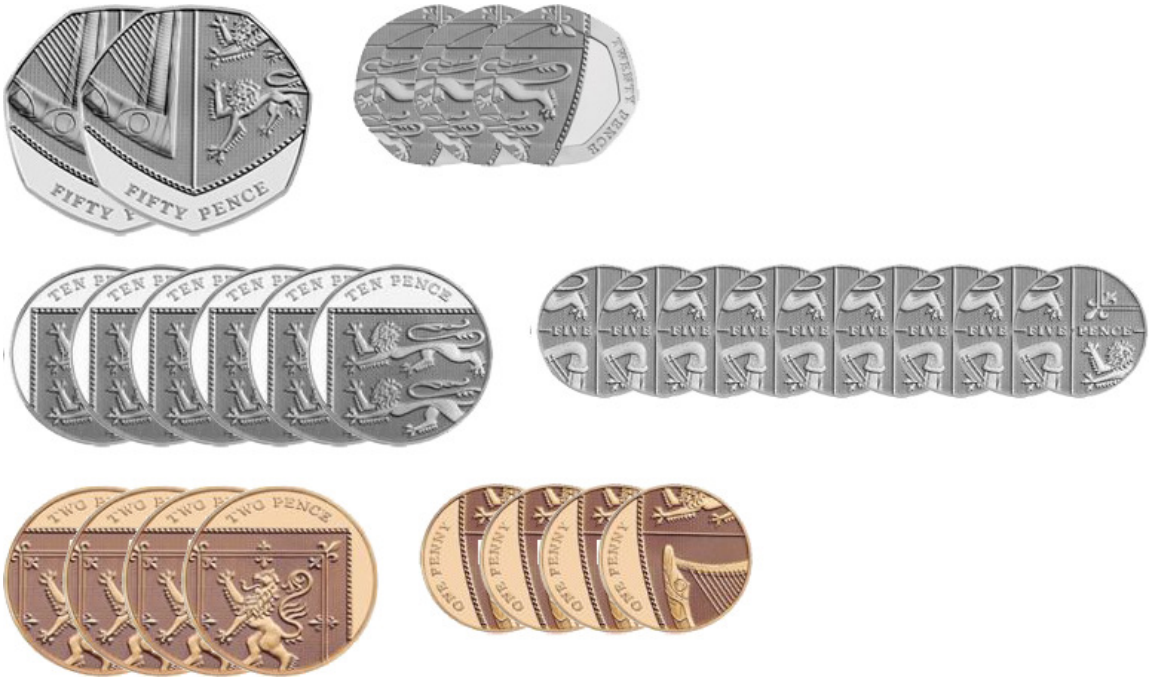

£_____

2.

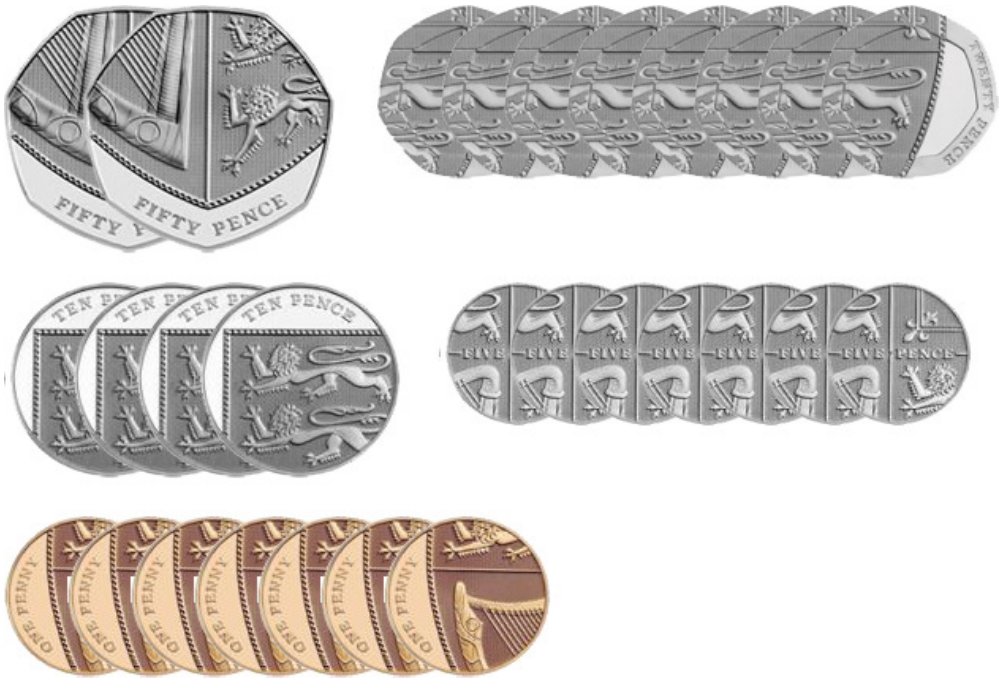

£_____

British coin images from the Royal Mint

Counting Coins (J) Answers

What is the value of each group of coins?

1.

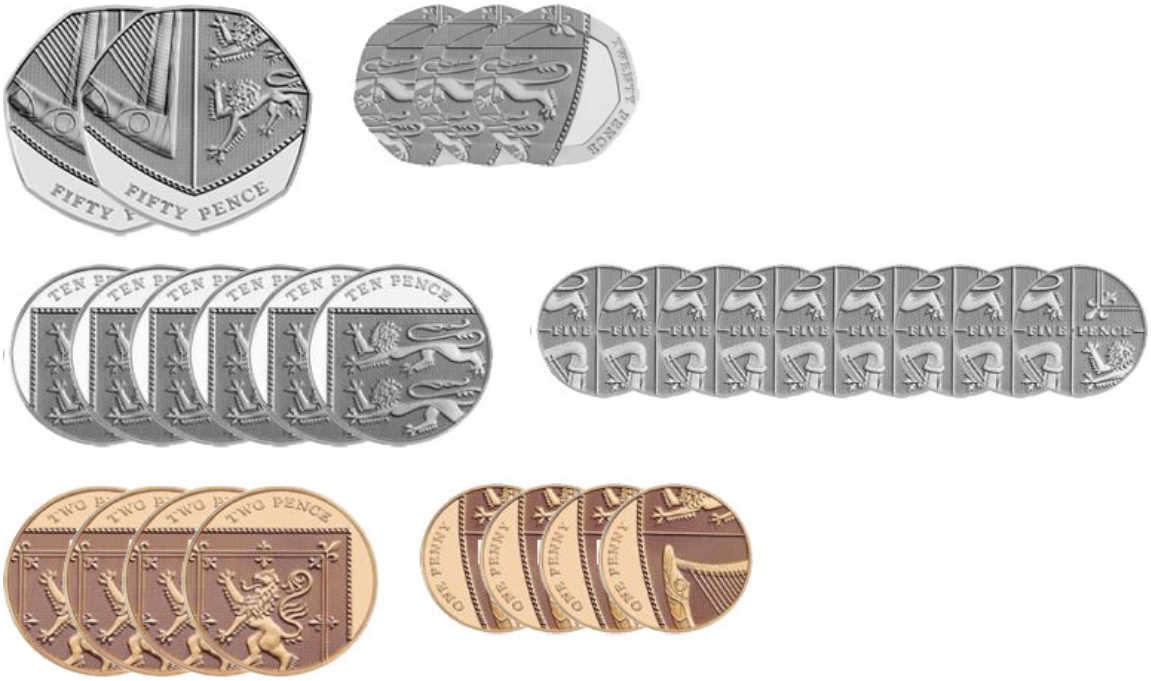

£2.77

2.

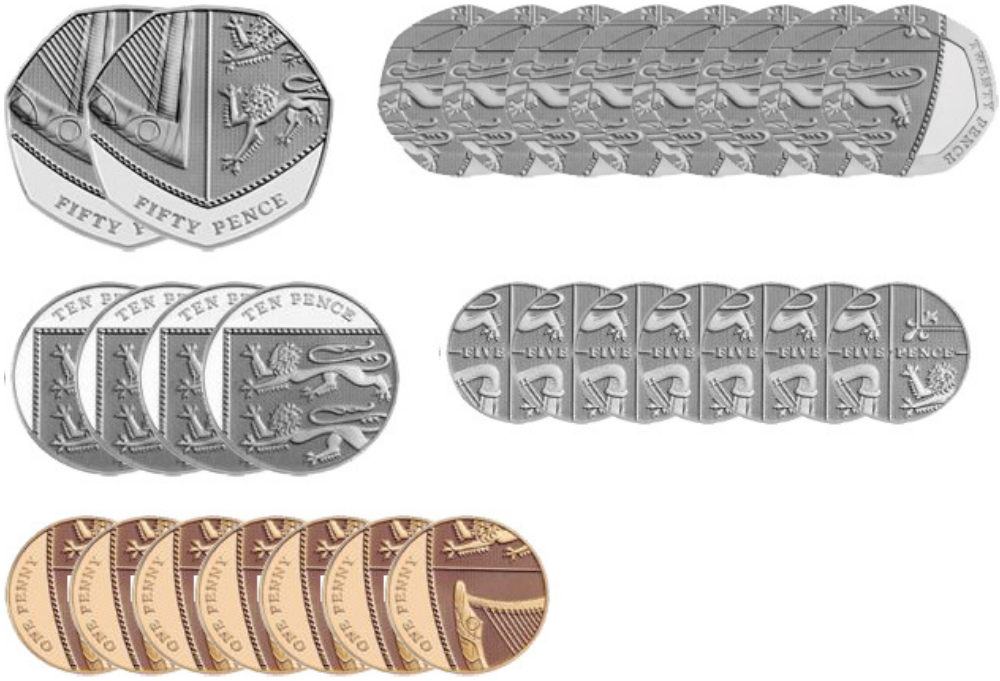

£3.42

British coin images from the Royal Mint