Counting Euro Coins (A)

What is the value of each set of coins?

1.

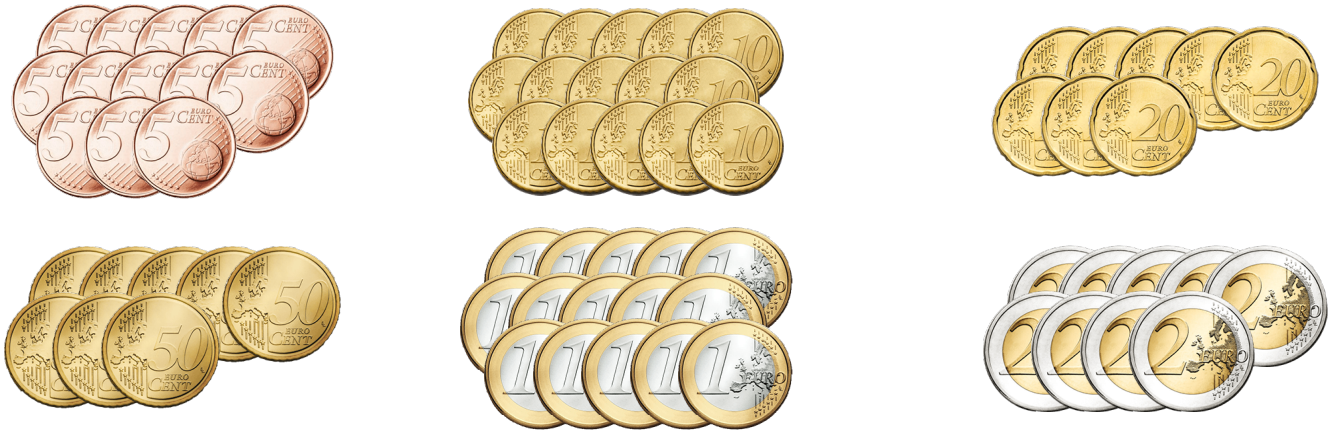

_____

2.

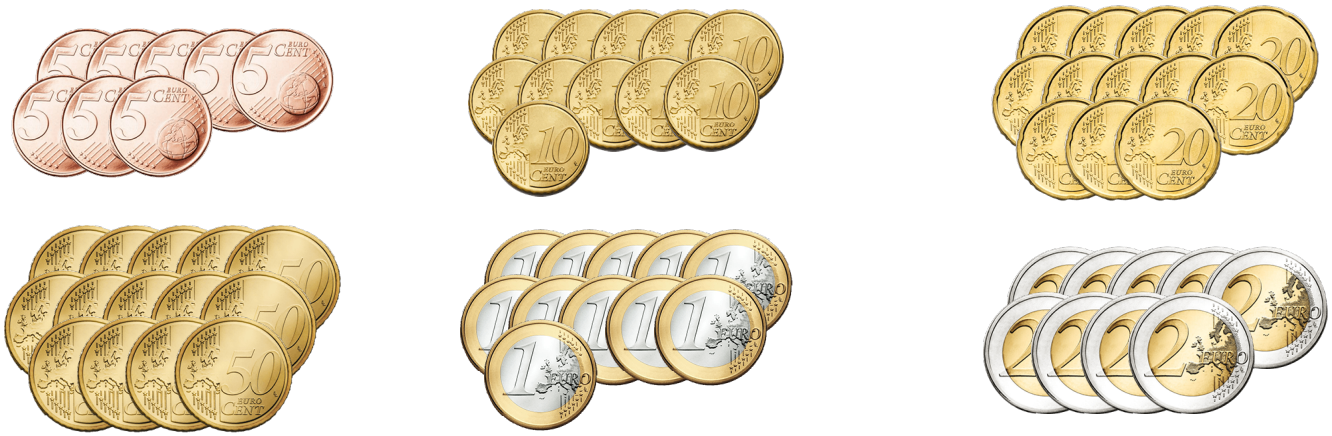

_____

Euro Coin images from the European Central Bank.

Counting Euro Coins (A) Answers

What is the value of each set of coins?

1.

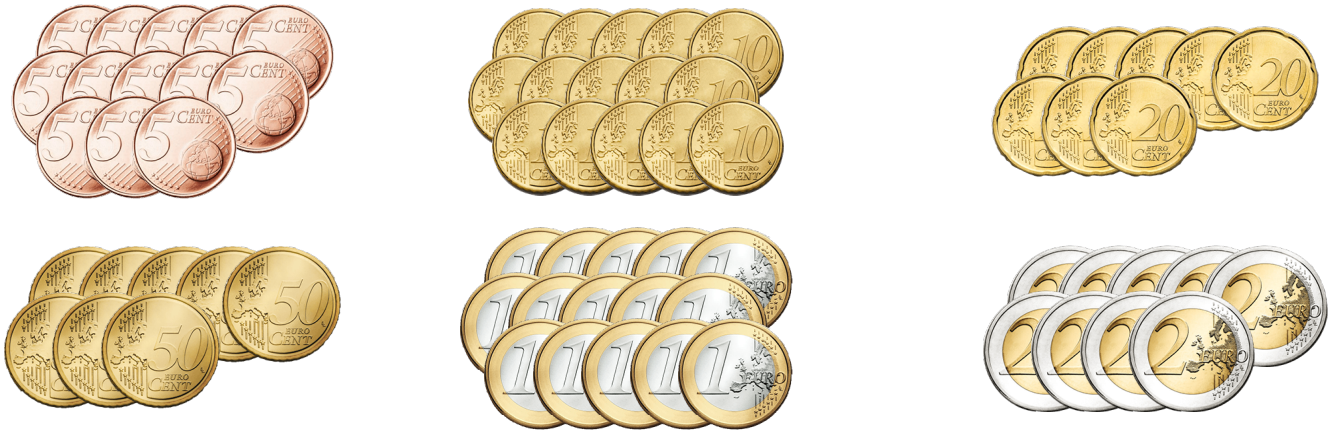

€40.75

2.

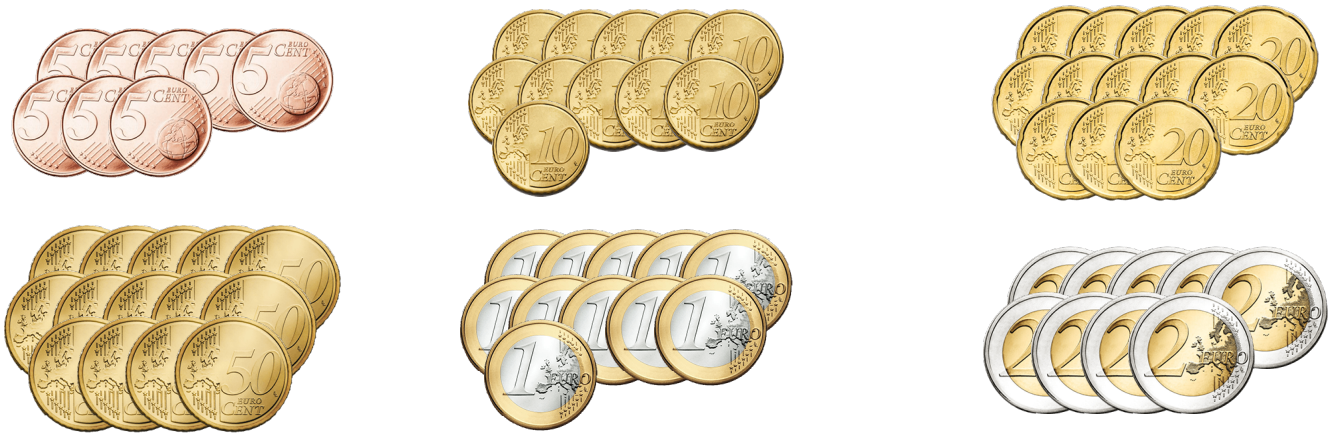

€40.10

Euro Coin images from the European Central Bank.

Counting Euro Coins (B)

What is the value of each set of coins?

1.

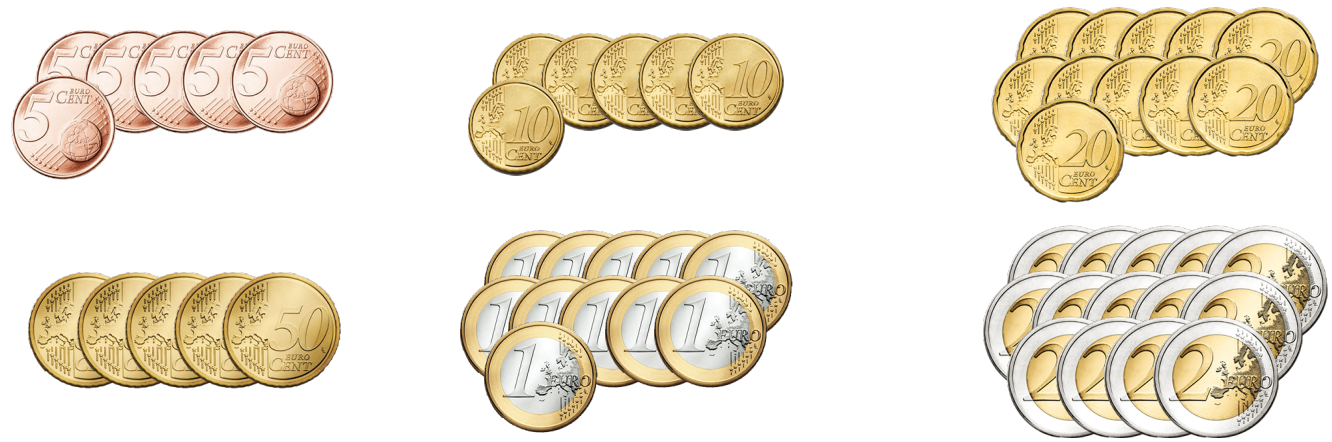

_____

2.

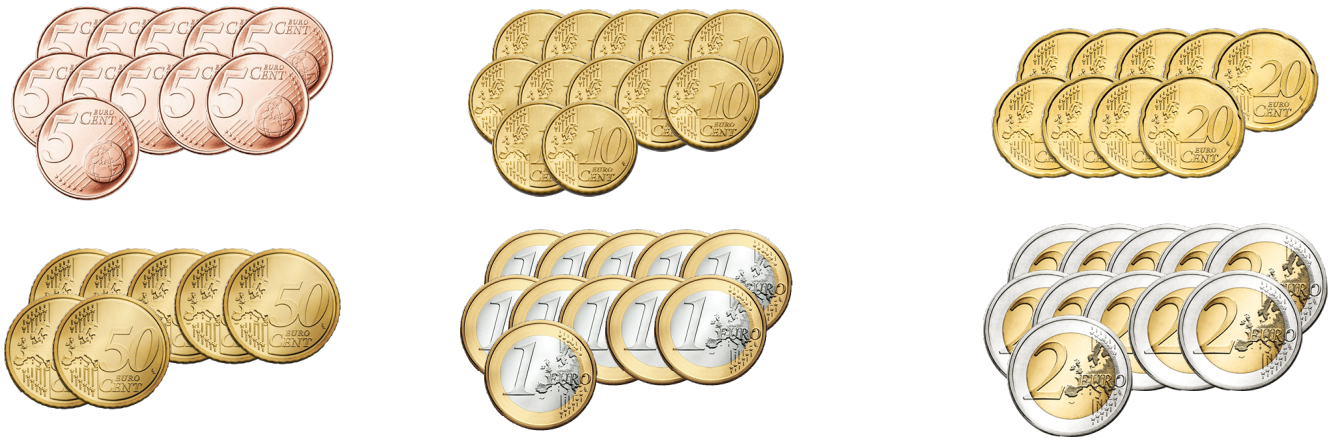

_____

Euro Coin images from the European Central Bank.

Counting Euro Coins (B) Answers

What is the value of each set of coins?

1.

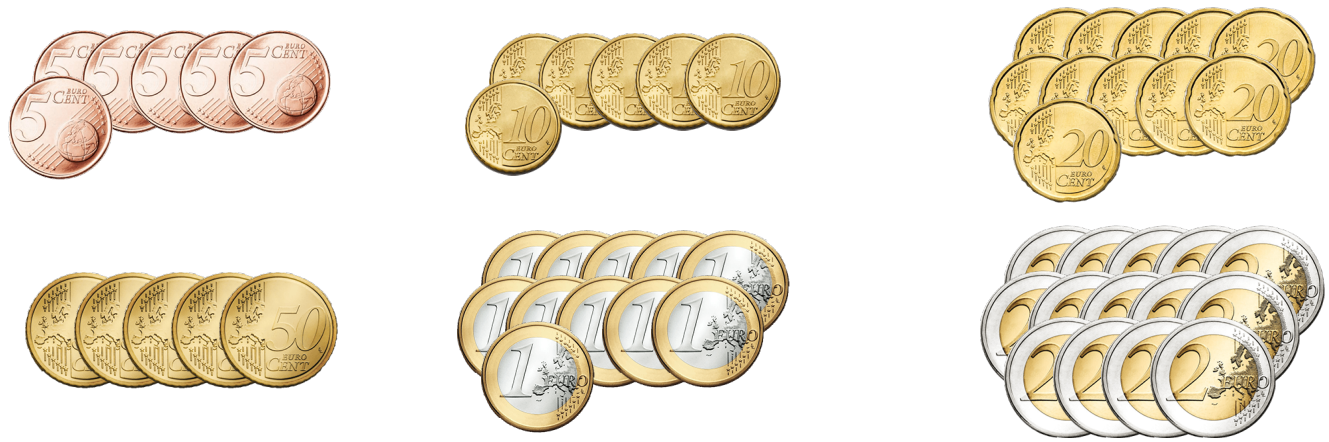

€44.60

2.

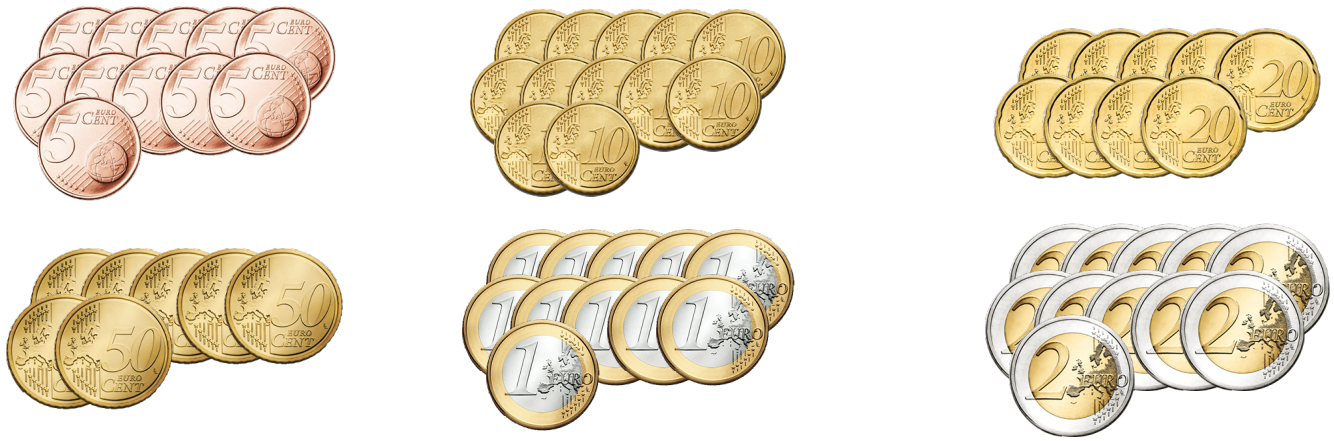

€40.05

Euro Coin images from the European Central Bank.

Counting Euro Coins (C)

What is the value of each set of coins?

1.

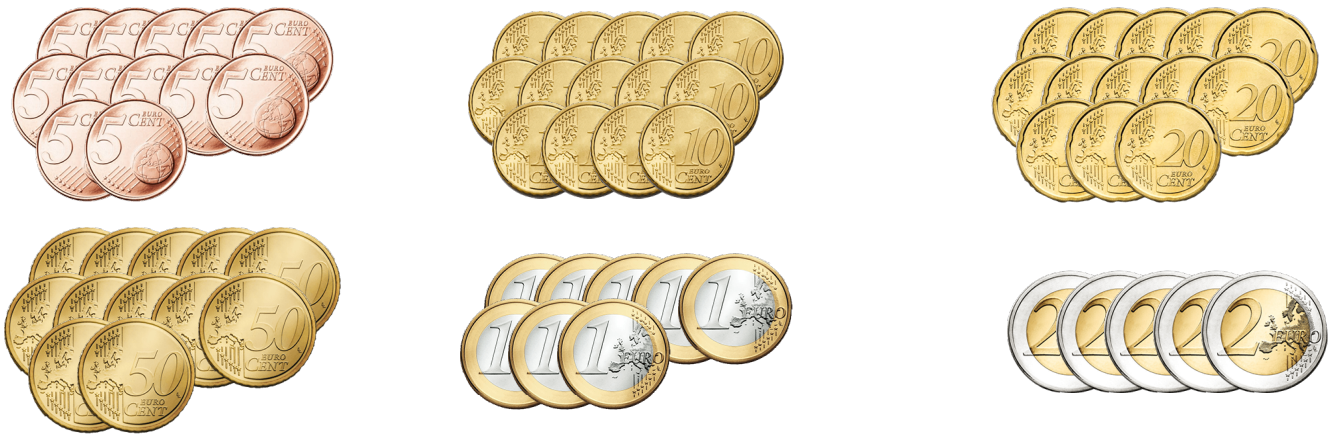

_____

2.

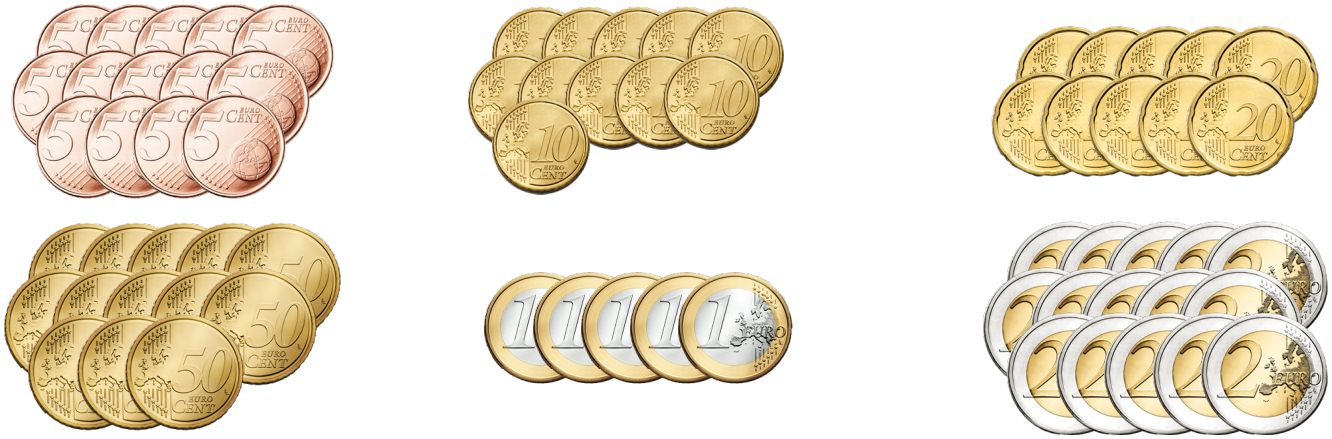

_____

Euro Coin images from the European Central Bank.

Counting Euro Coins (C) Answers

What is the value of each set of coins?

1.

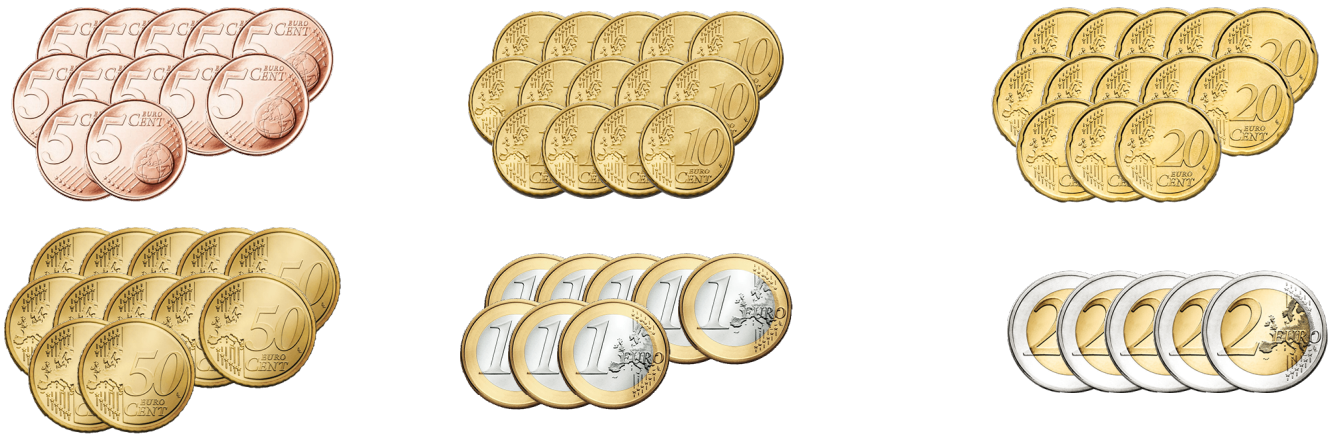

€28.60

2.

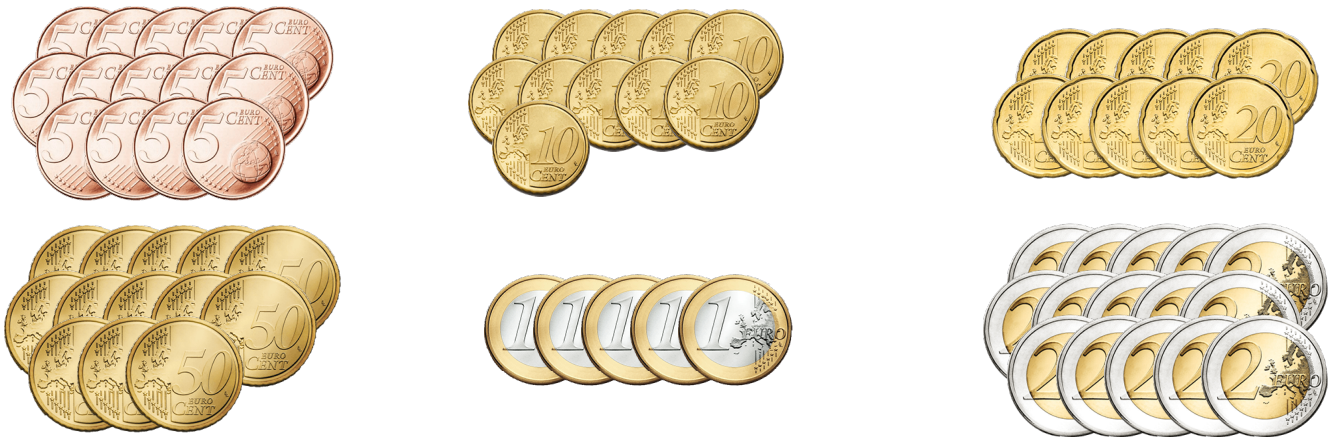

€45.30

Euro Coin images from the European Central Bank.

Counting Euro Coins (D)

What is the value of each set of coins?

1.

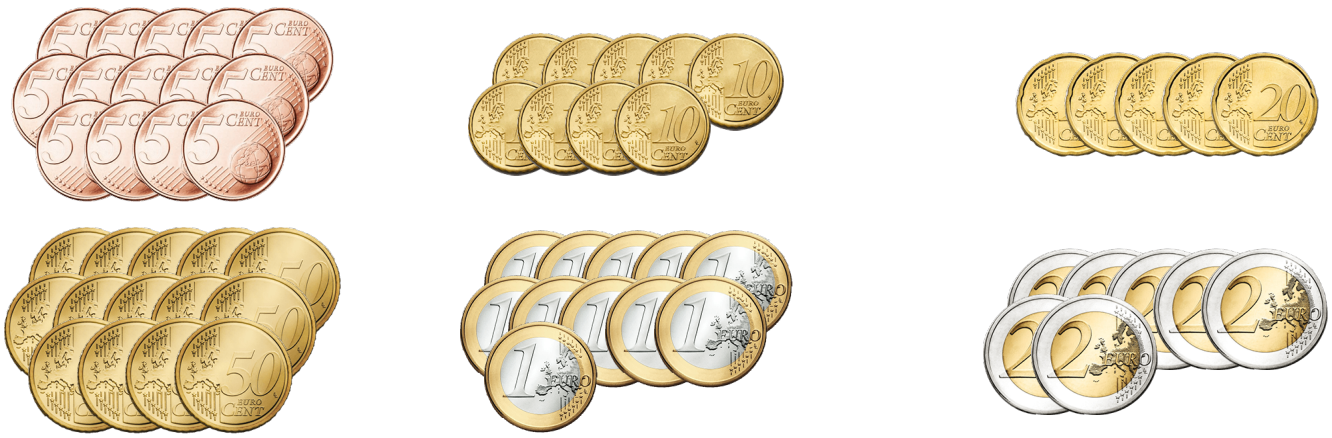

_____

2.

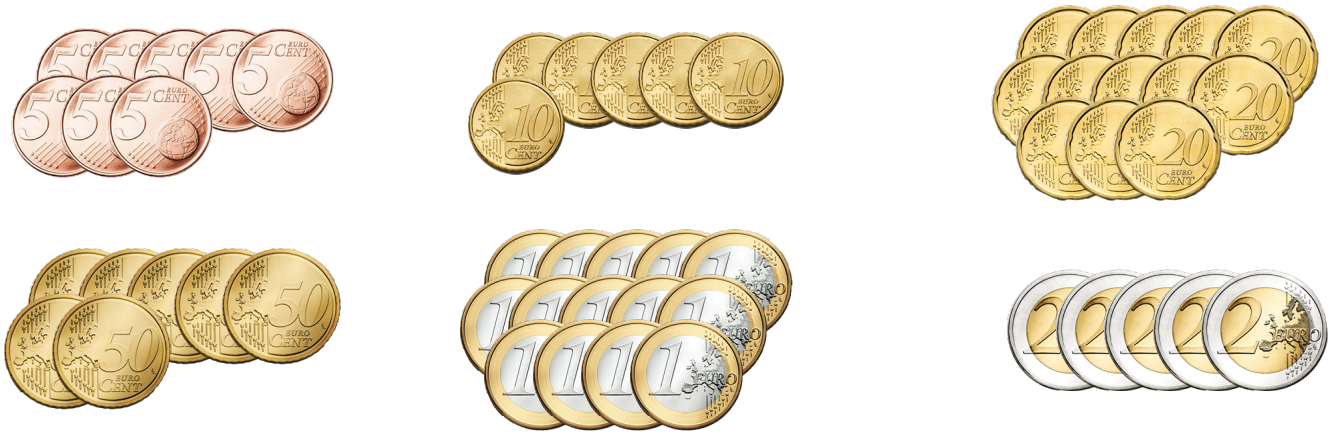

_____

Euro Coin images from the European Central Bank.

Counting Euro Coins (D) Answers

What is the value of each set of coins?

1.

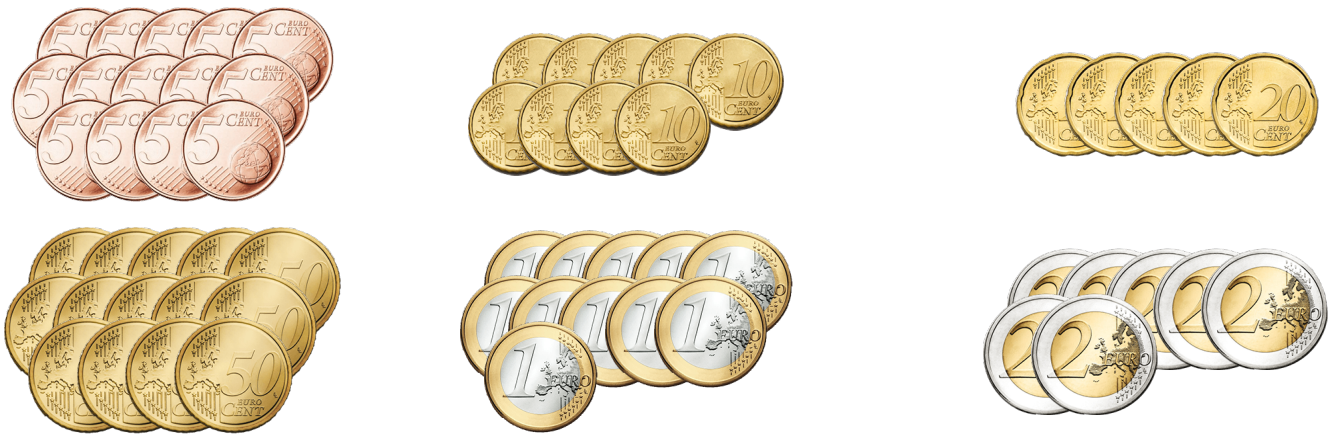

€34.60

2.

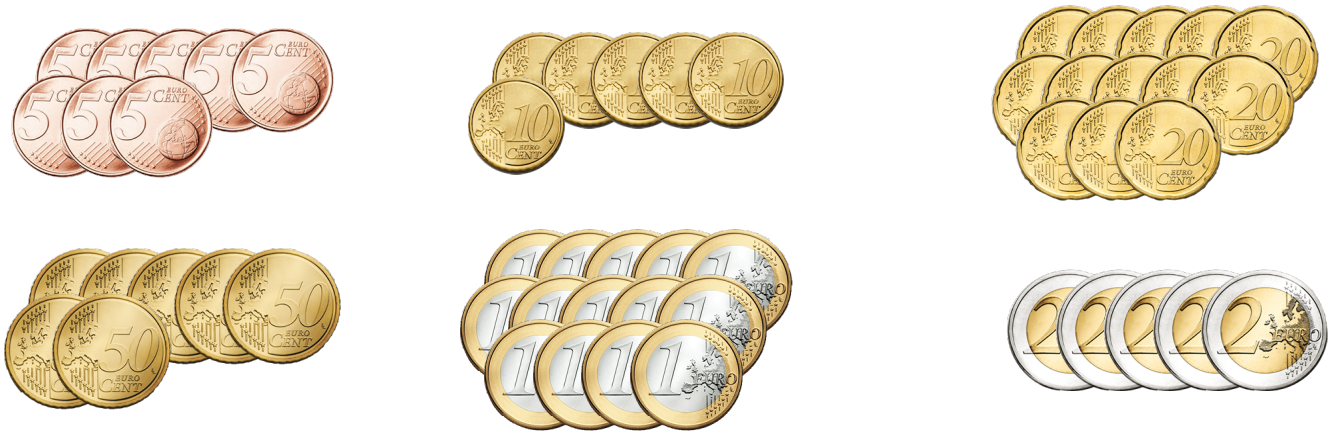

€31.10

Euro Coin images from the European Central Bank.

Counting Euro Coins (E)

What is the value of each set of coins?

1.

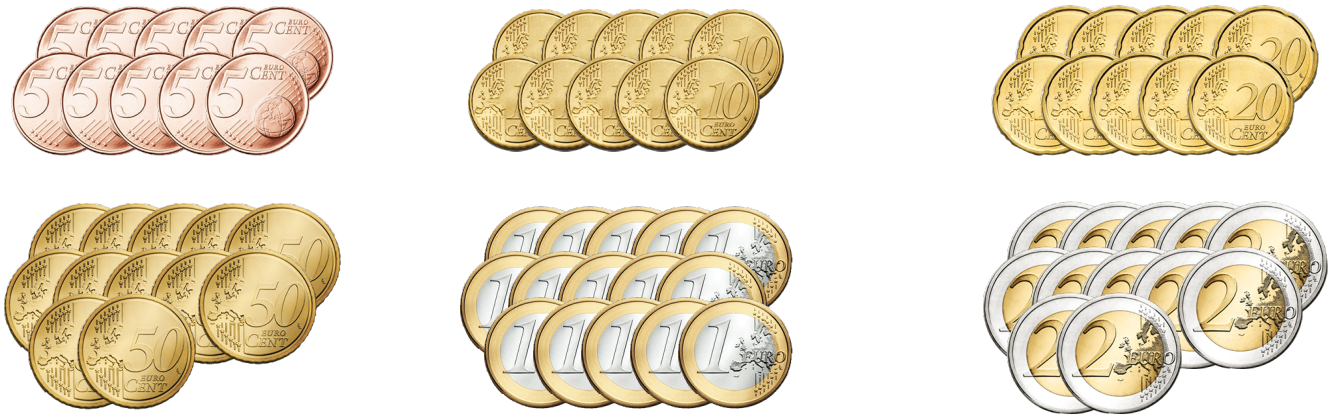

_____

2.

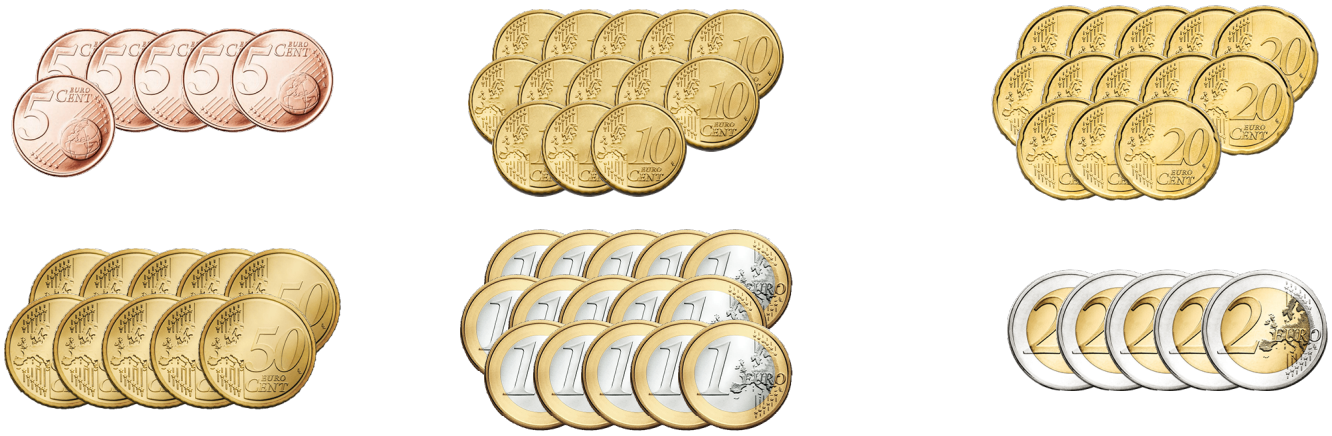

_____

Euro Coin images from the European Central Bank.

Counting Euro Coins (E) Answers

What is the value of each set of coins?

1.

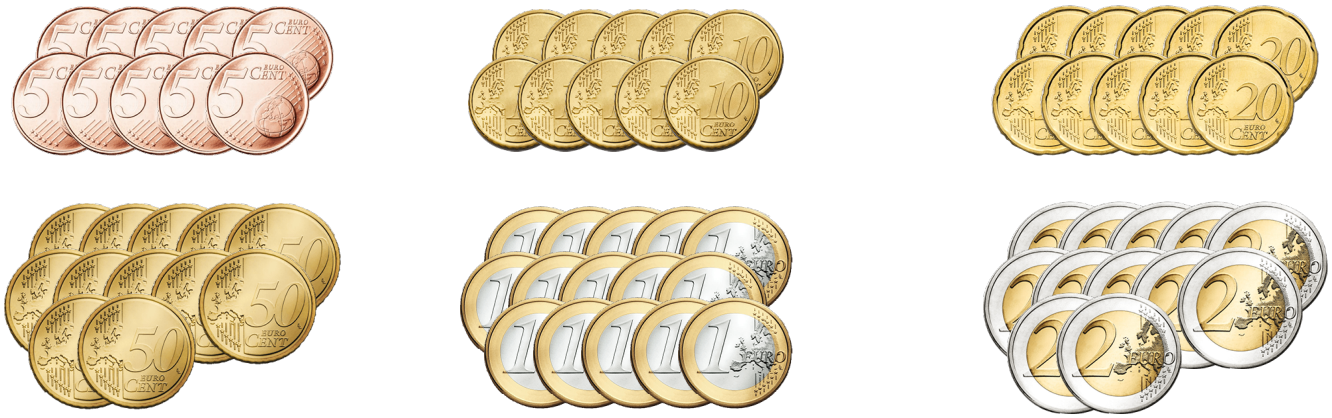

€48.50

2.

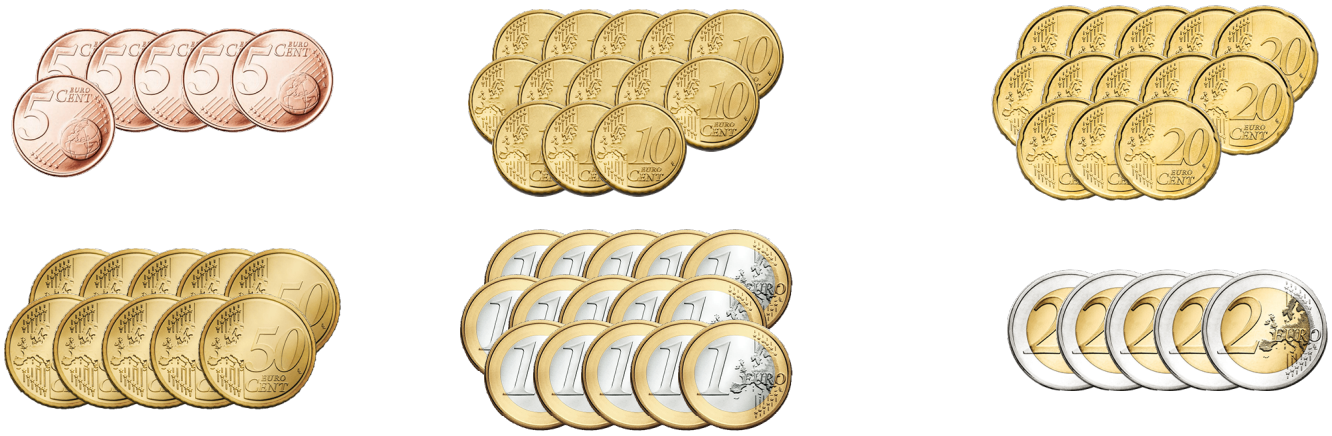

€34.20

Euro Coin images from the European Central Bank.

Counting Euro Coins (F)

What is the value of each set of coins?

1.

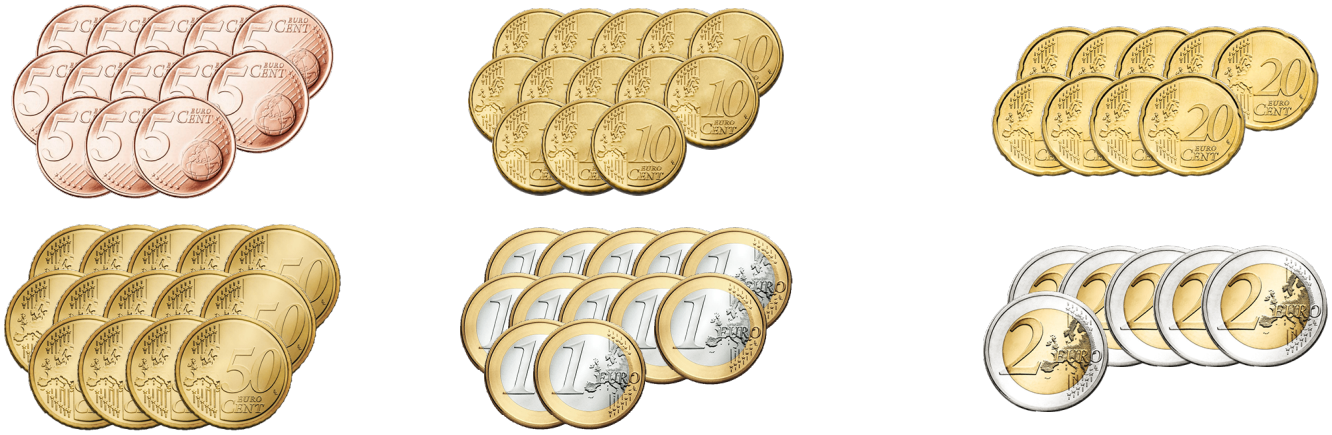

_____

2.

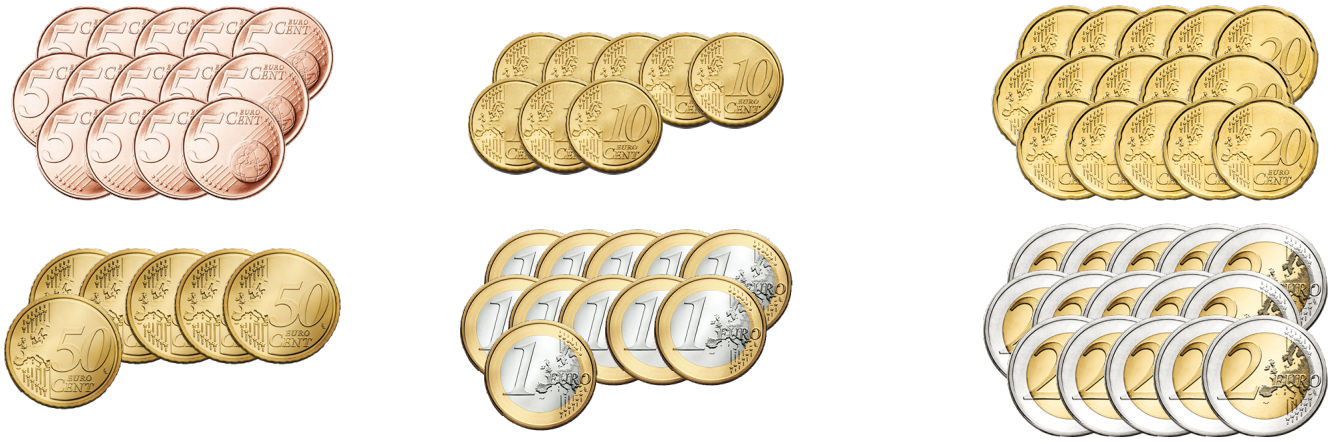

_____

Euro Coin images from the European Central Bank.

Counting Euro Coins (F) Answers

What is the value of each set of coins?

1.

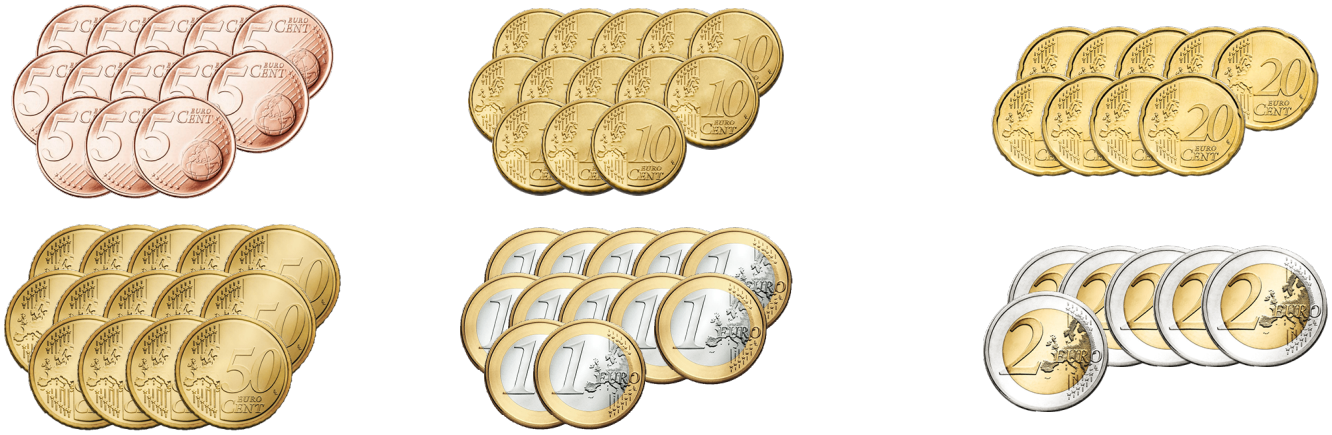

€34.75

2.

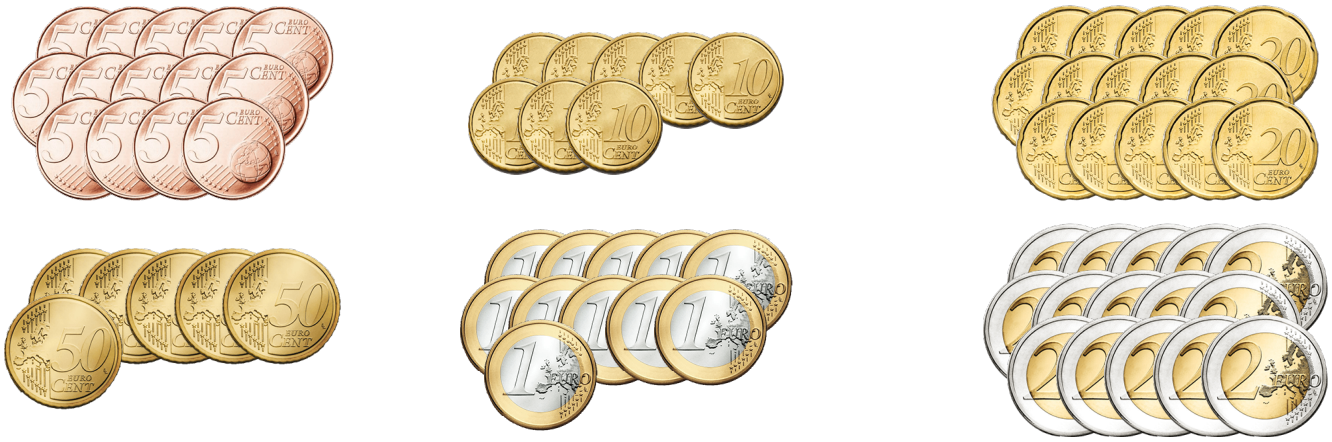

€48.50

Euro Coin images from the European Central Bank.

Counting Euro Coins (G)

What is the value of each set of coins?

1.

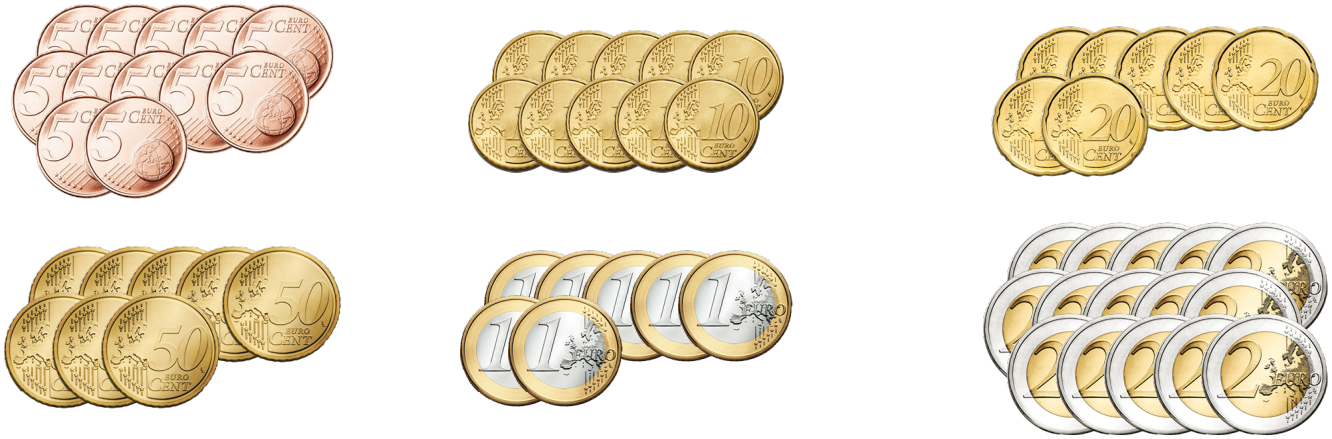

_____

2.

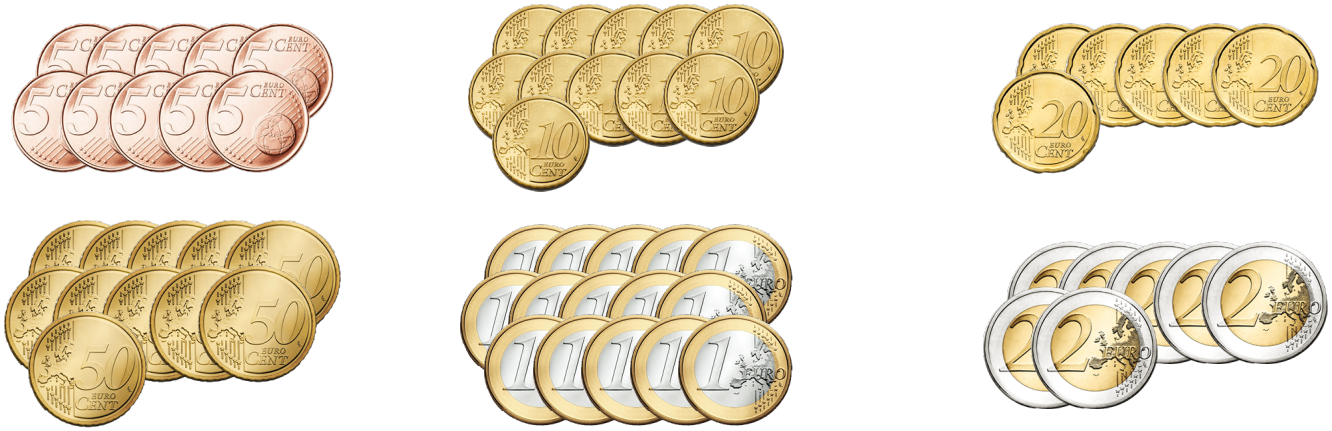

_____

Euro Coin images from the European Central Bank.

Counting Euro Coins (G) Answers

What is the value of each set of coins?

1.

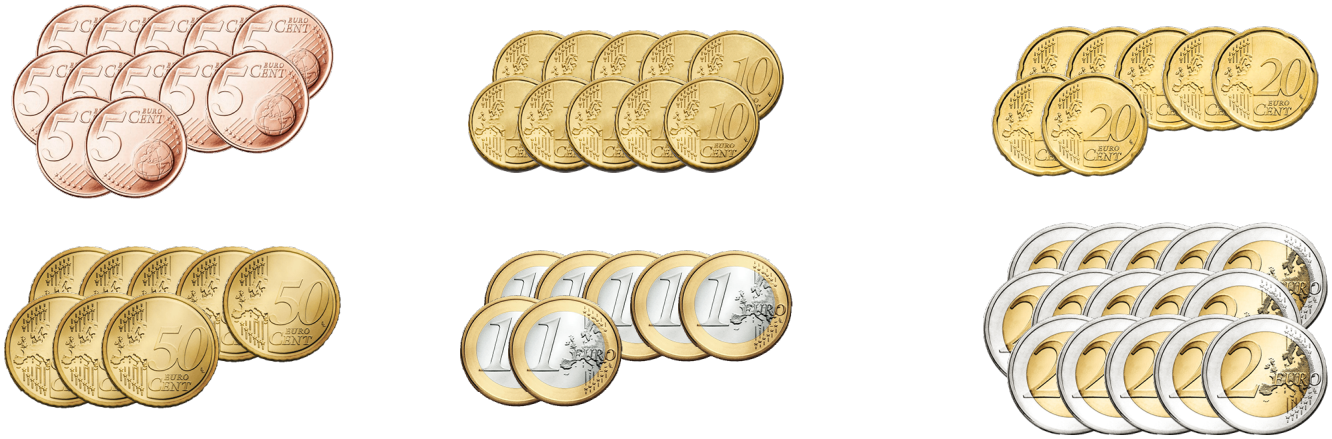

€44.00

2.

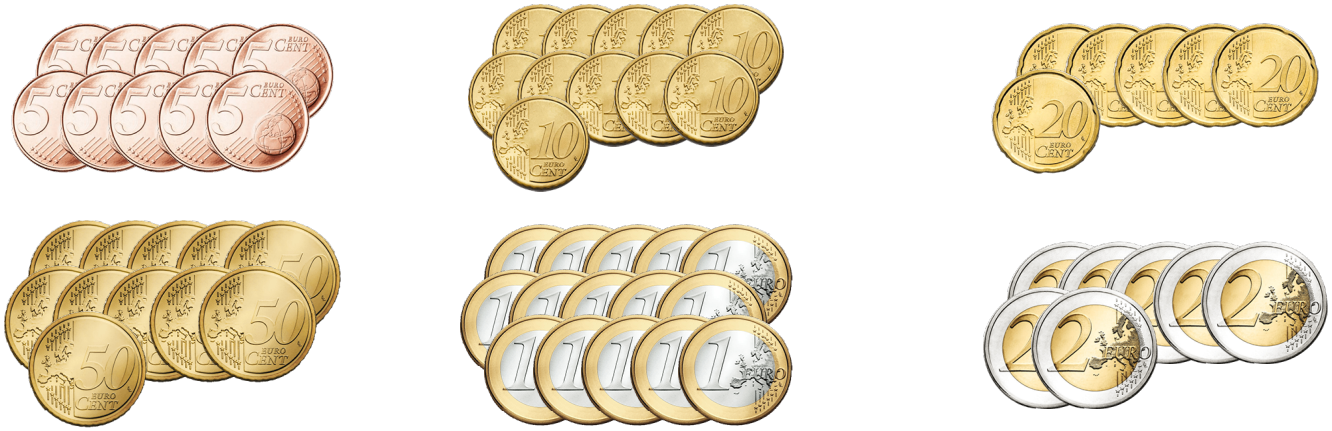

€37.30

Euro Coin images from the European Central Bank.

Counting Euro Coins (H)

What is the value of each set of coins?

1.

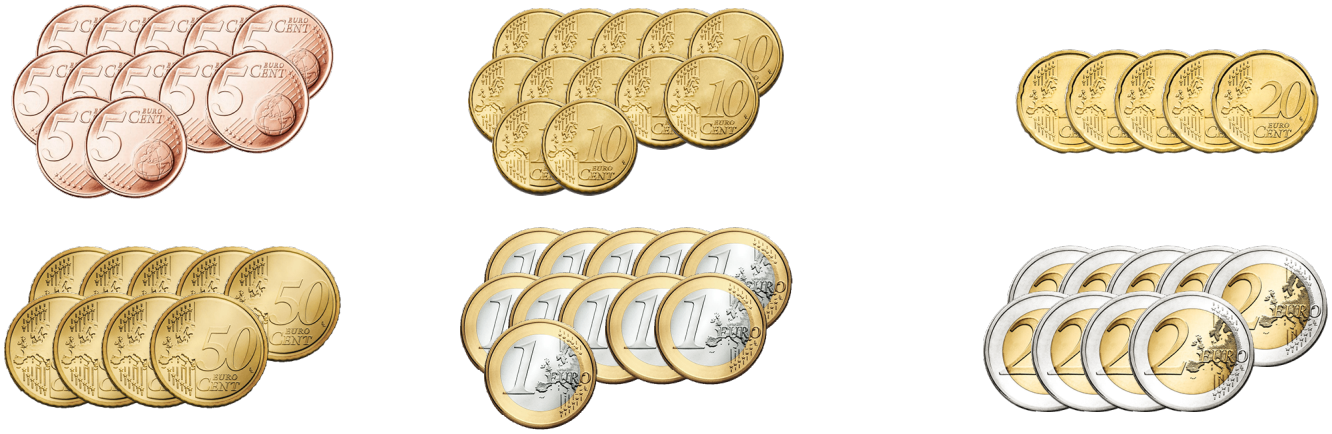

_____

2.

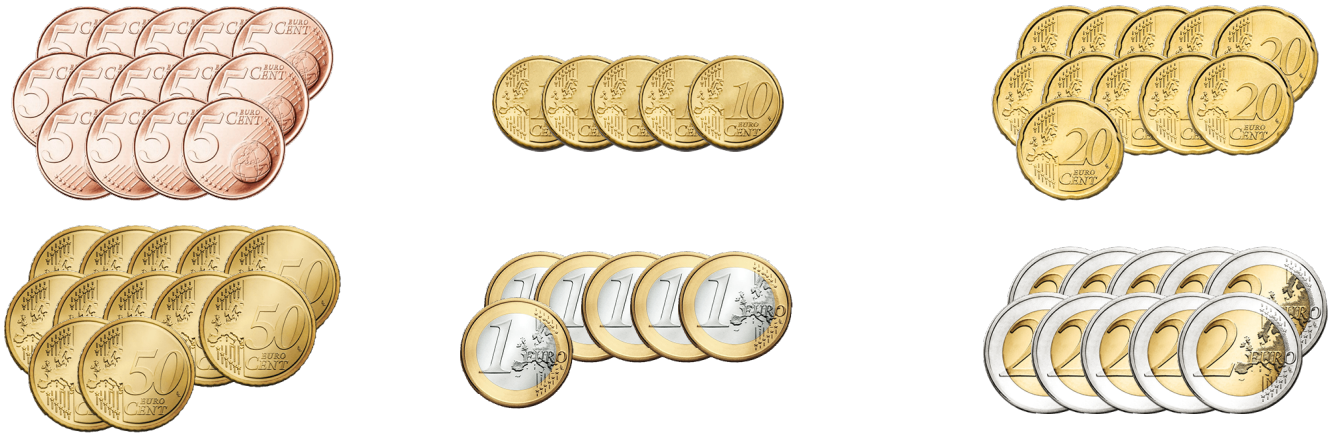

_____

Euro Coin images from the European Central Bank.

Counting Euro Coins (H) Answers

What is the value of each set of coins?

1.

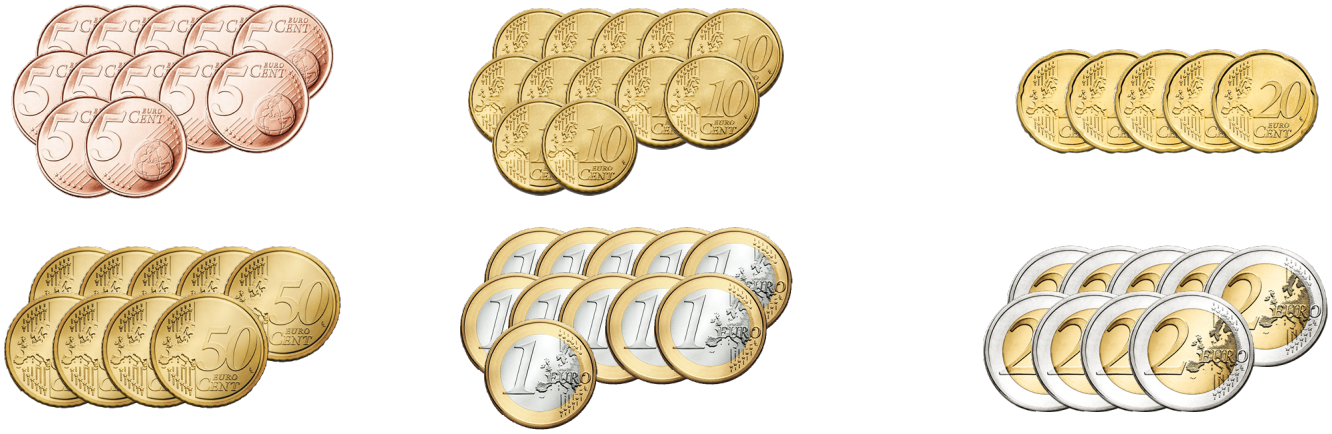

€36.30

2.

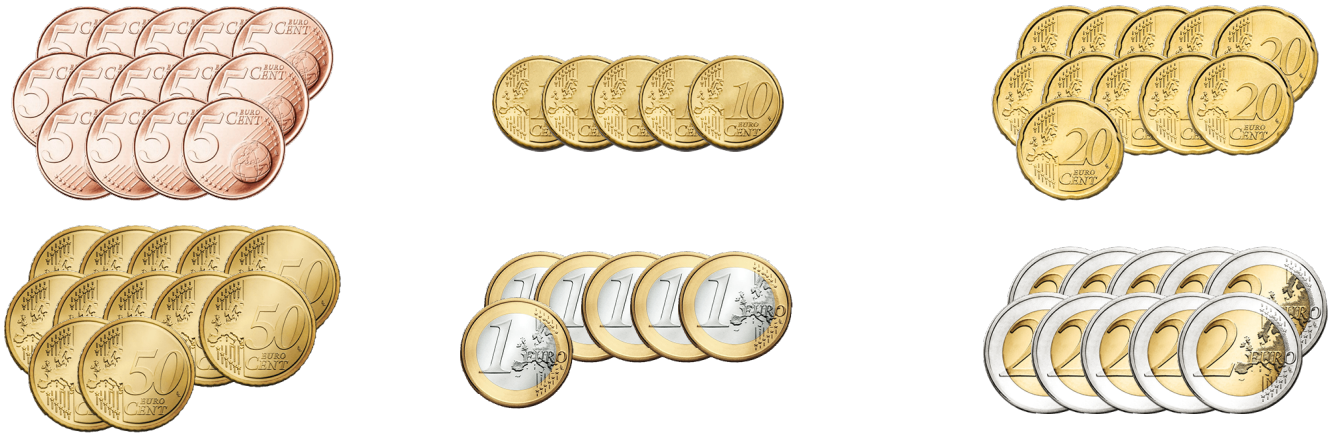

€35.40

Euro Coin images from the European Central Bank.

Counting Euro Coins (I)

What is the value of each set of coins?

1.

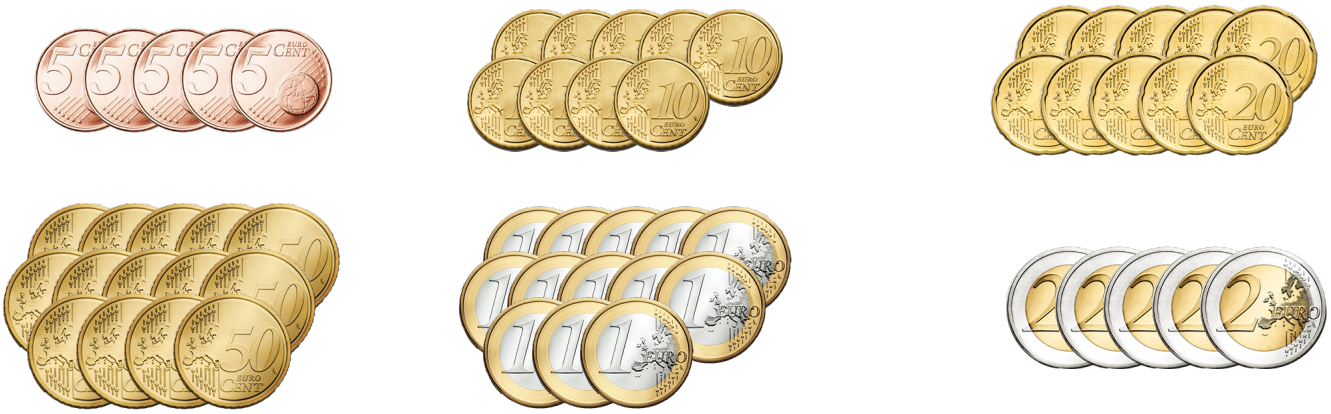

_____

2.

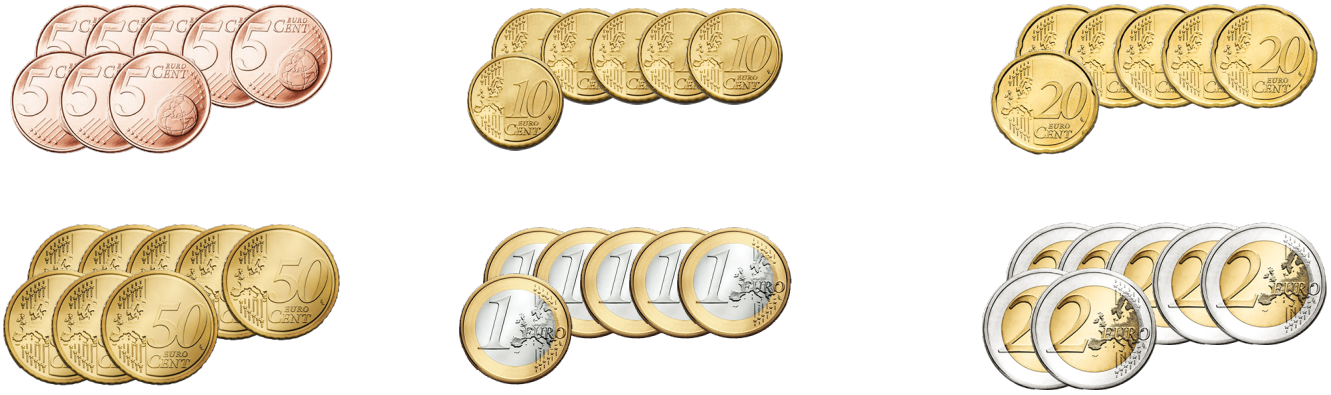

_____

Euro Coin images from the European Central Bank.

Counting Euro Coins (I) Answers

What is the value of each set of coins?

1.

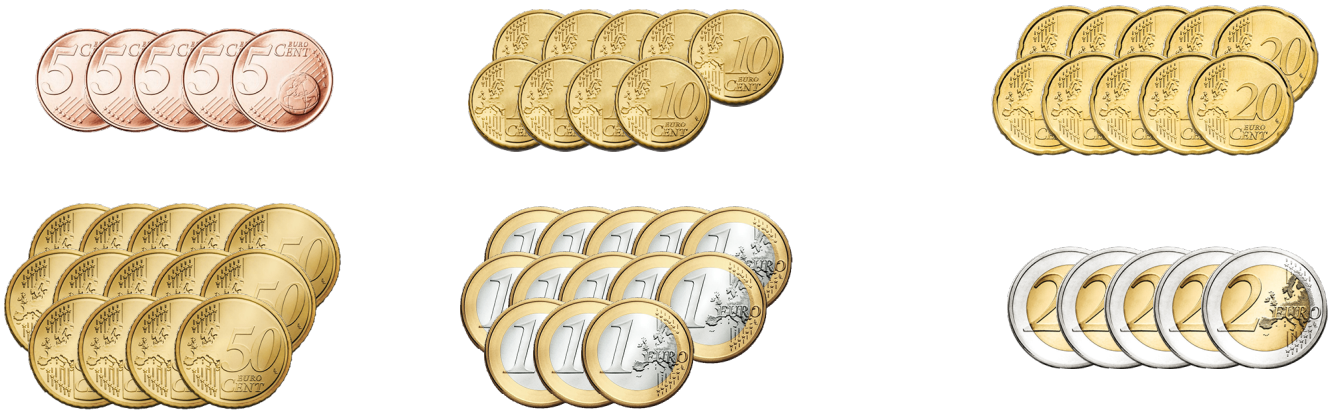

€33.15

2.

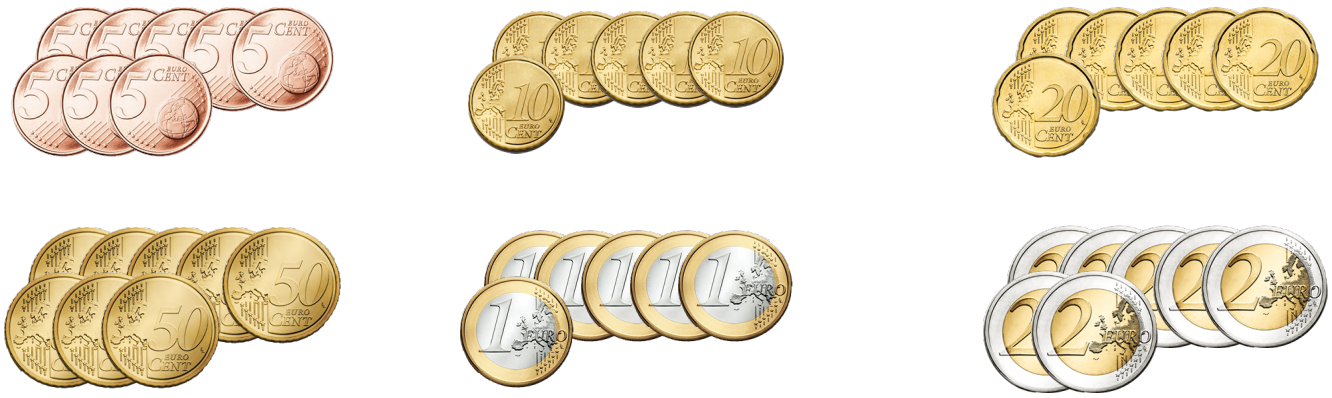

€26.20

Euro Coin images from the European Central Bank.

Counting Euro Coins (J)

What is the value of each set of coins?

1.

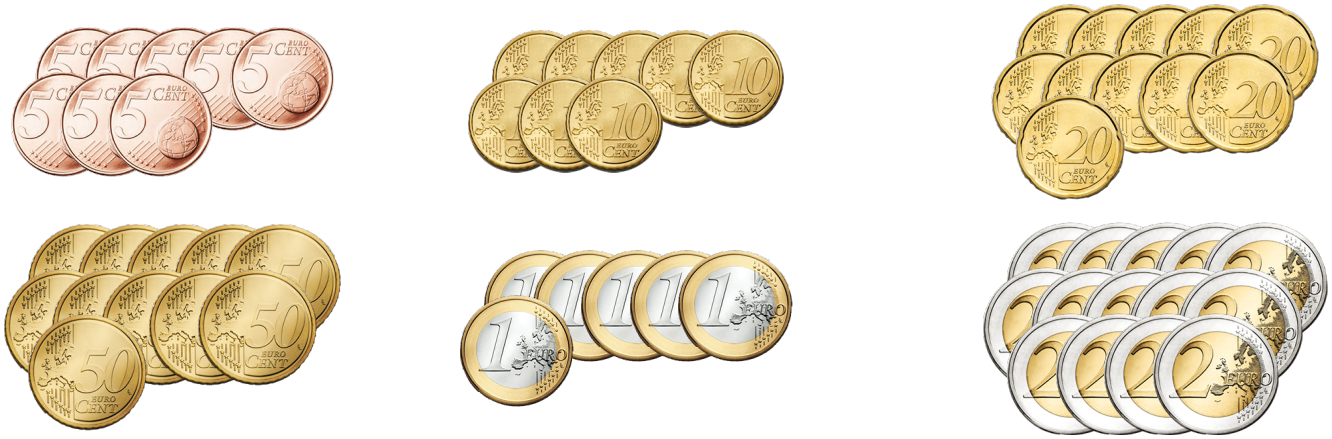

_____

2.

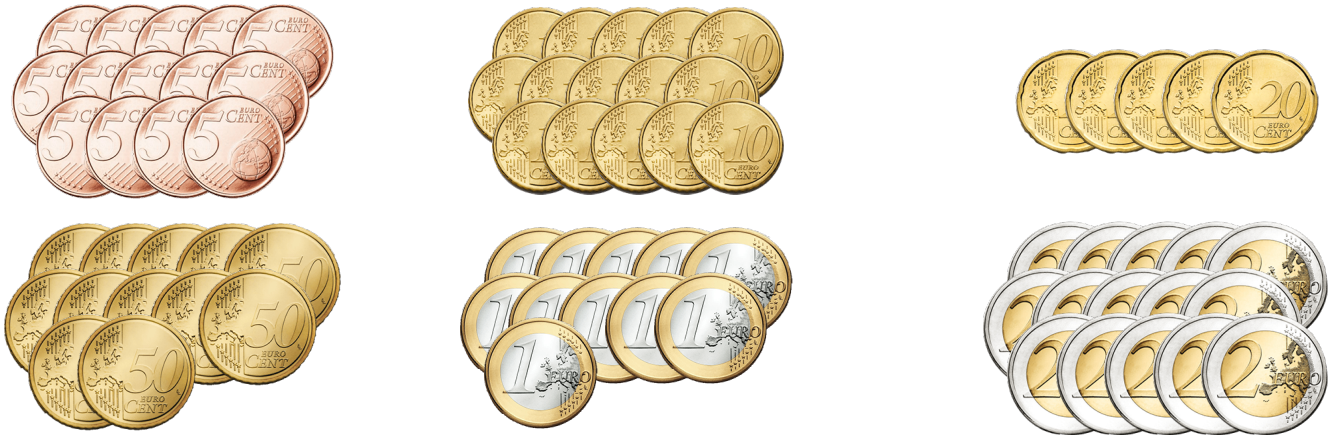

_____

Euro Coin images from the European Central Bank.

Counting Euro Coins (J) Answers

What is the value of each set of coins?

1.

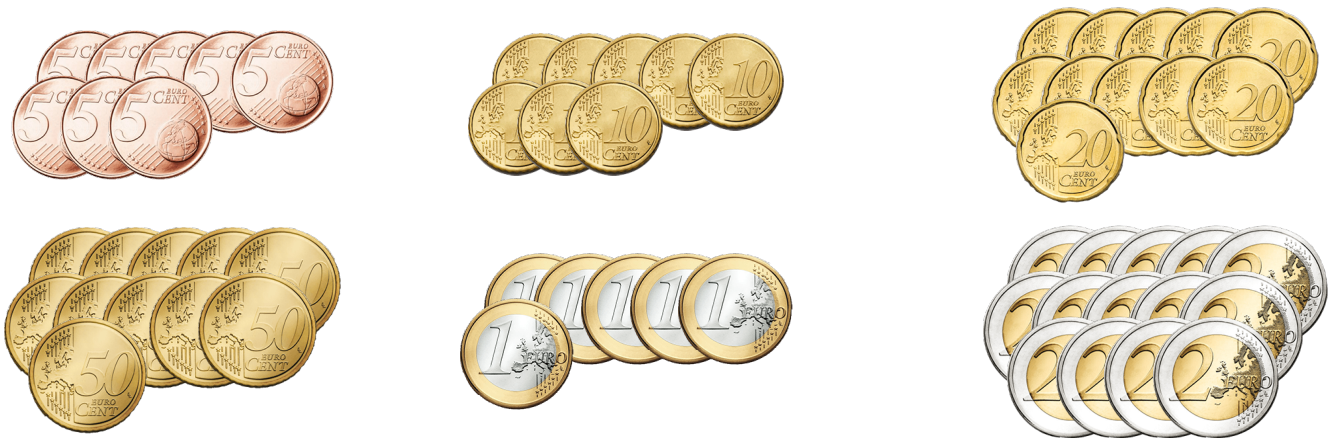

€42.90

2.

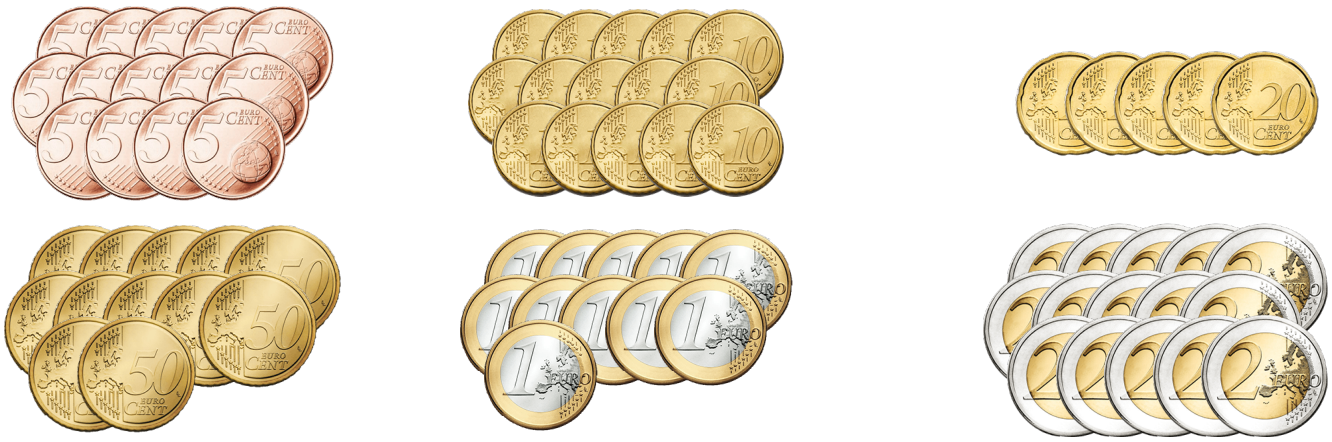

€50.20

Euro Coin images from the European Central Bank.