Counting Euro Coins (A)

What is the value of each set of coins?

1.

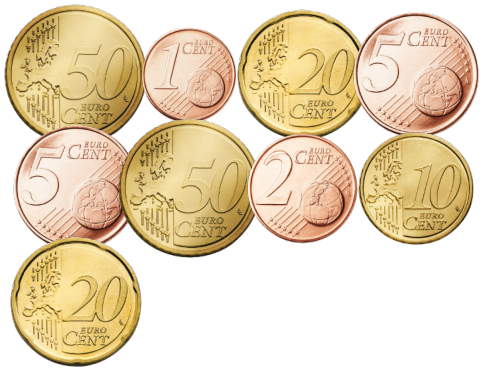

€ _____

2.

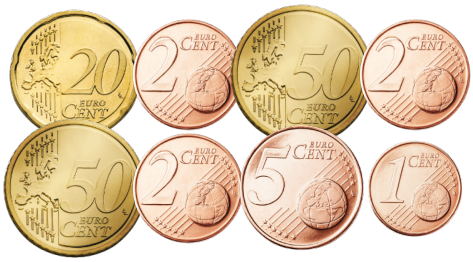

€ _____

3.

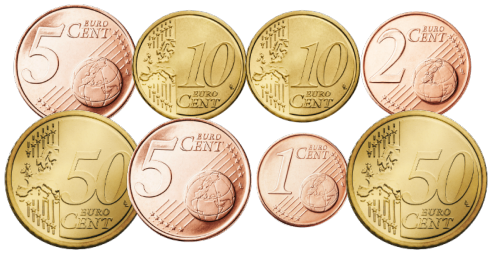

€ _____

4.

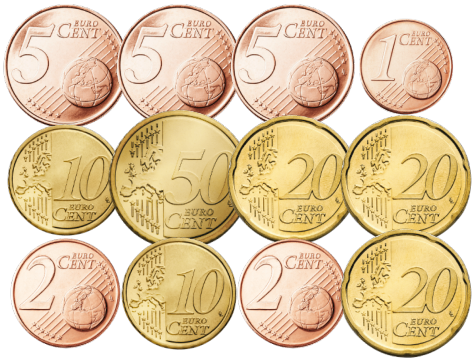

€ _____

5.

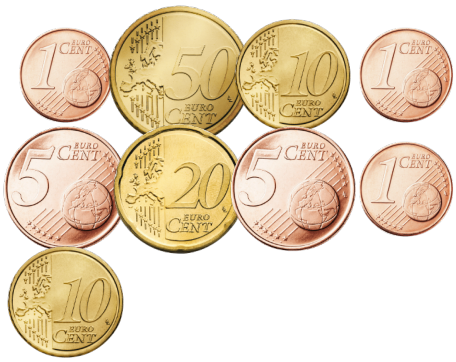

€ _____

6.

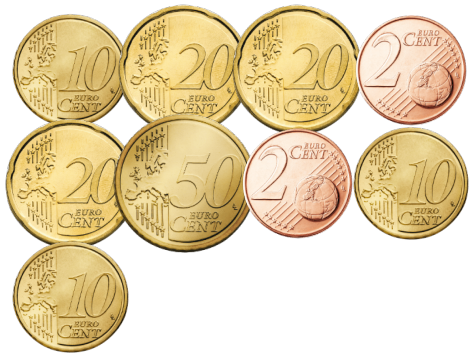

€ _____

Euro coin images provided by the European Central Bank

Counting Euro Coins (A) Answers

What is the value of each set of coins?

1.

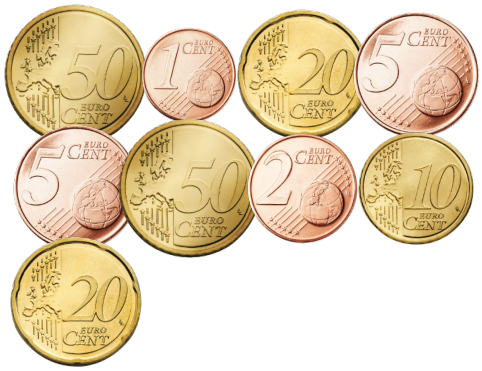

€1.63

2.

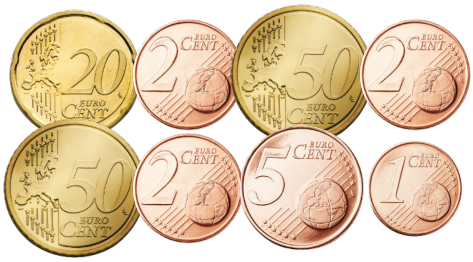

€1.32

3.

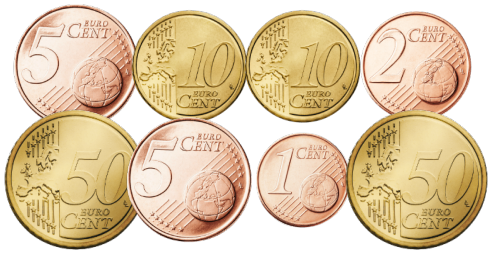

€1.33

4.

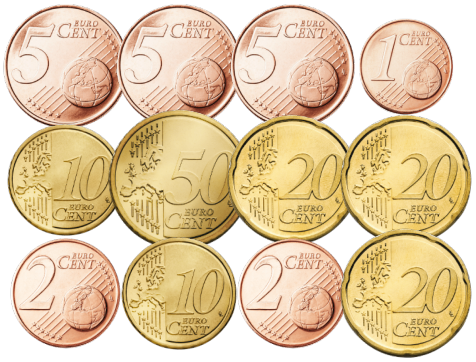

€1.50

5.

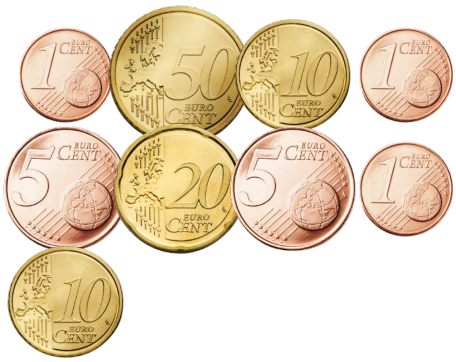

€1.03

6.

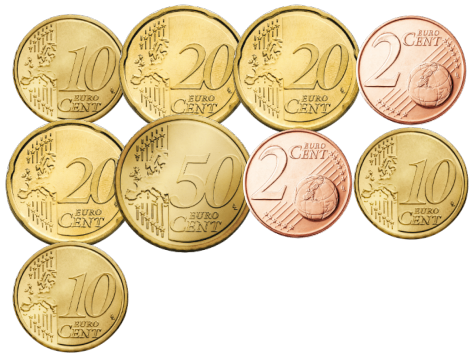

€1.44

Euro coin images provided by the European Central Bank

Counting Euro Coins (B)

What is the value of each set of coins?

1.

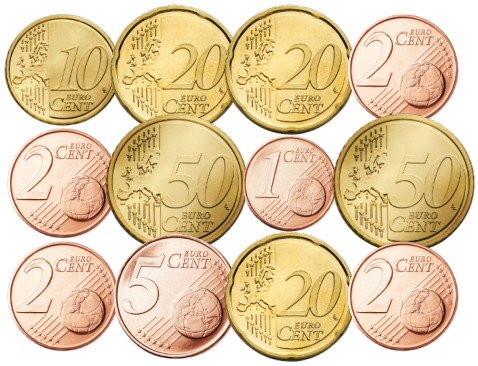

€ _____

2.

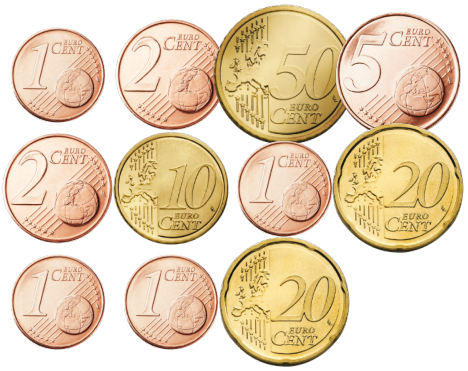

€ _____

3.

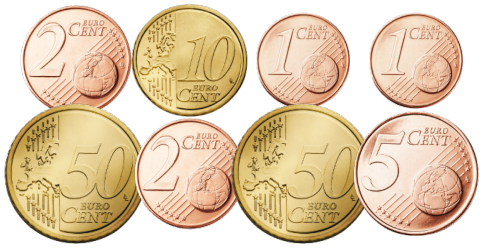

€ _____

4.

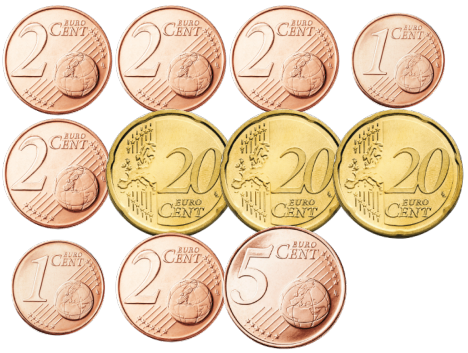

€ _____

5.

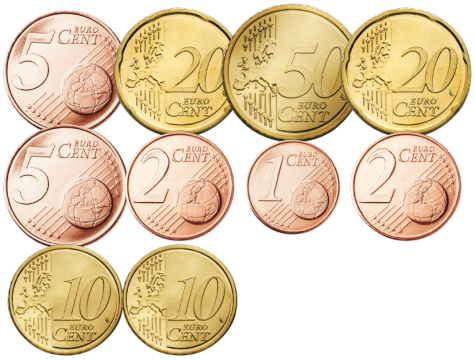

€ _____

6.

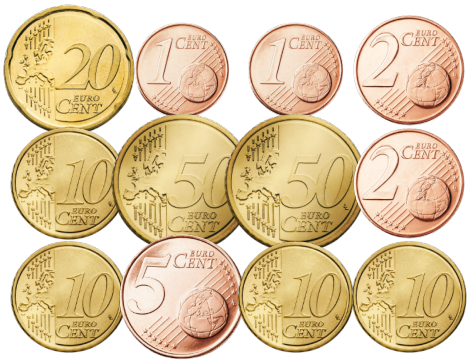

€ _____

Euro coin images provided by the European Central Bank

Counting Euro Coins (B) Answers

What is the value of each set of coins?

1.

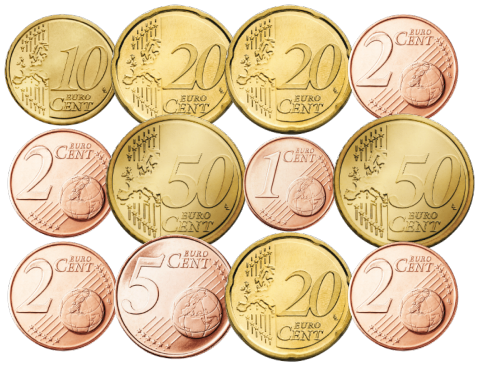

€1.84

2.

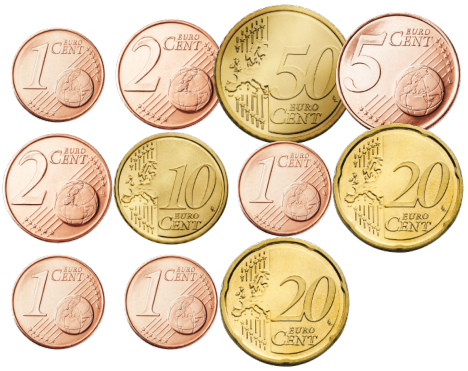

€1.13

3.

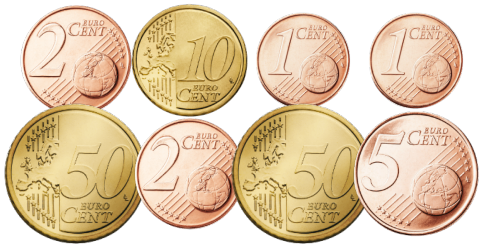

€1.21

4.

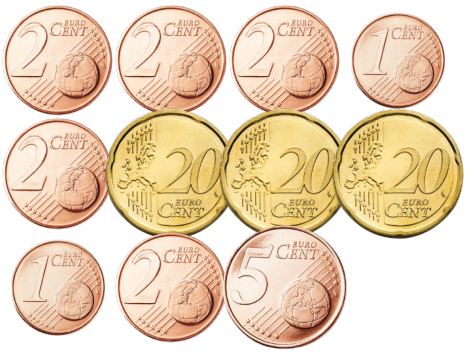

€0.77

5.

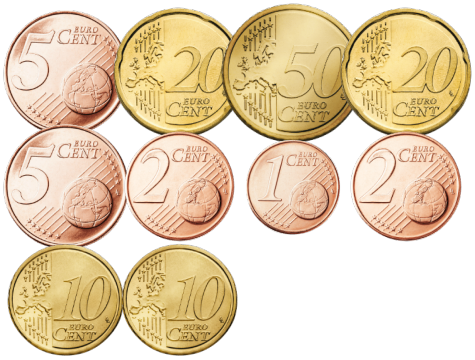

€1.25

6.

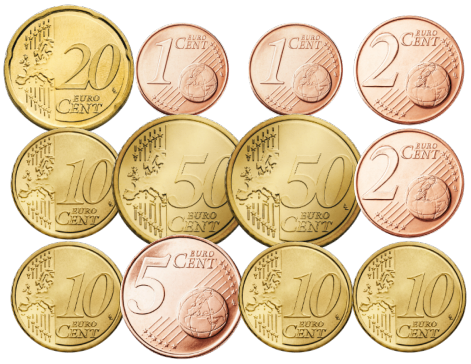

€1.71

Euro coin images provided by the European Central Bank

Counting Euro Coins (C)

What is the value of each set of coins?

1.

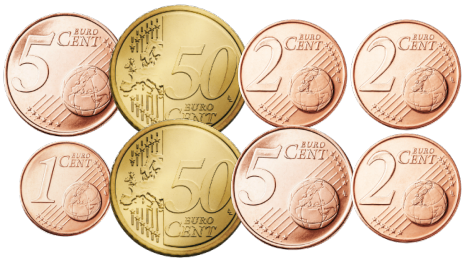

€ _____

2.

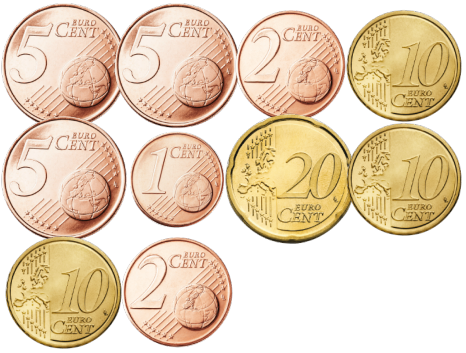

€ _____

3.

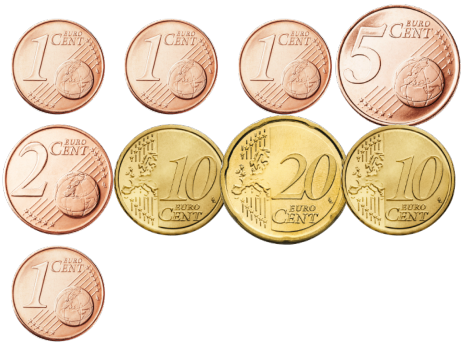

€ _____

4.

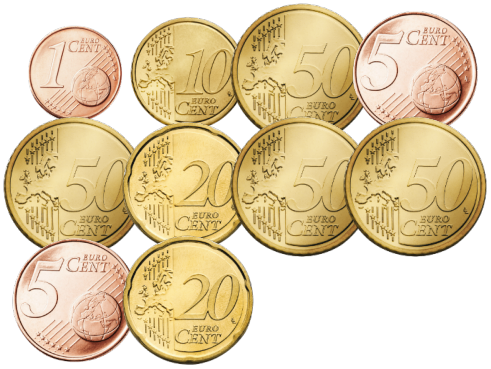

€ _____

5.

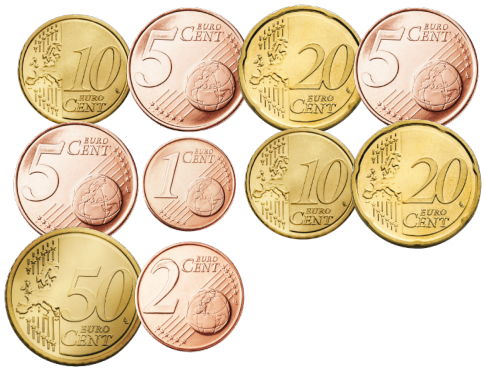

€ _____

6.

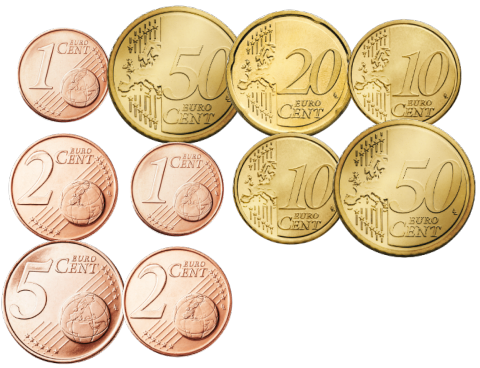

€ _____

Euro coin images provided by the European Central Bank

Counting Euro Coins (C) Answers

What is the value of each set of coins?

1.

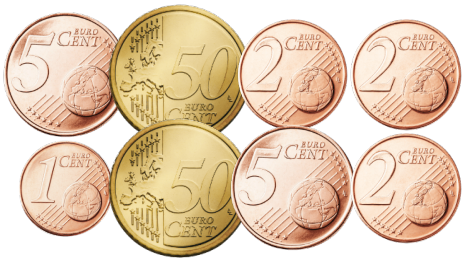

€1.17

2.

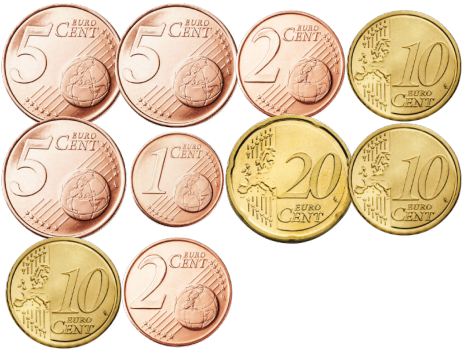

€0.70

3.

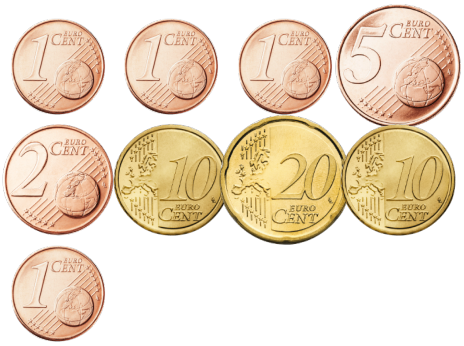

€0.51

4.

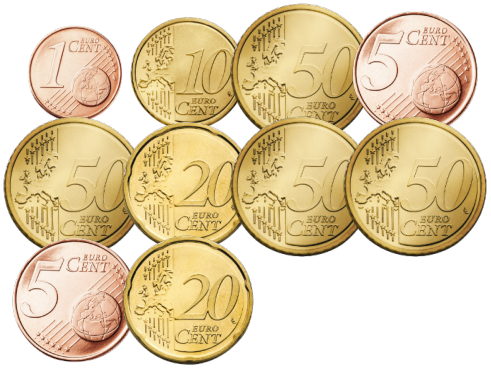

€2.61

5.

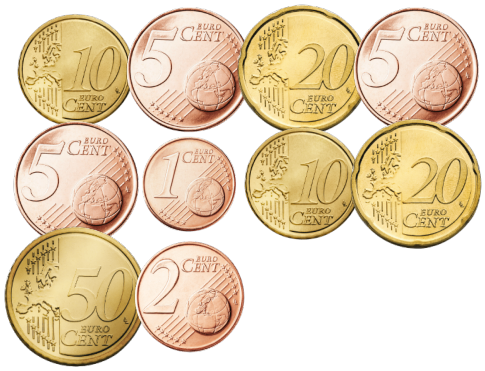

€1.28

6.

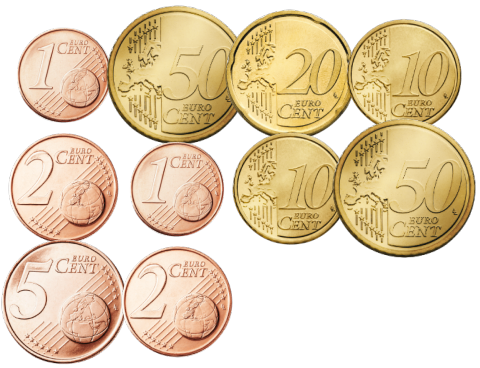

€1.51

Euro coin images provided by the European Central Bank

Counting Euro Coins (D)

What is the value of each set of coins?

1.

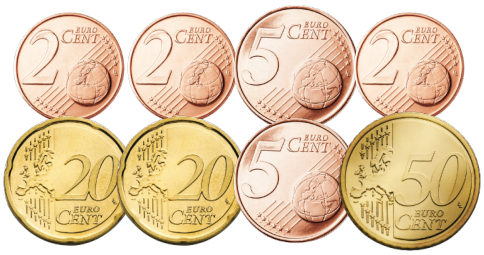

€ _____

2.

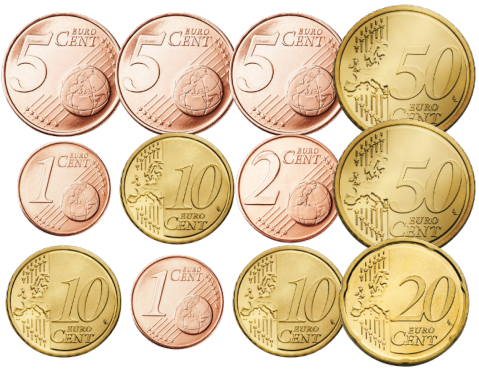

€ _____

3.

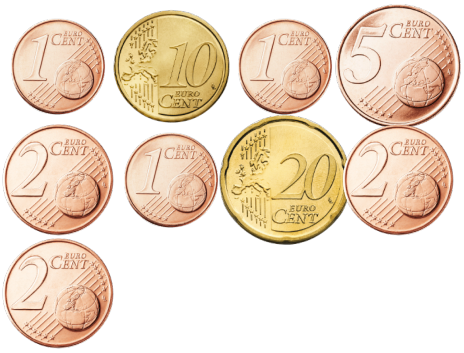

€ _____

4.

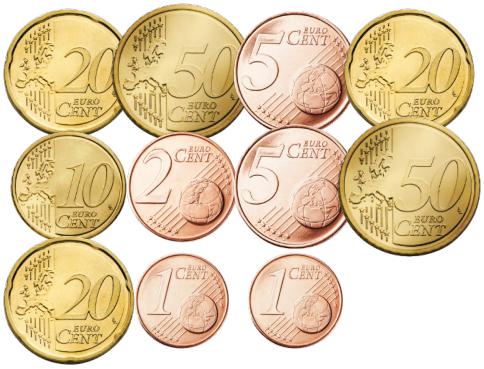

€ _____

5.

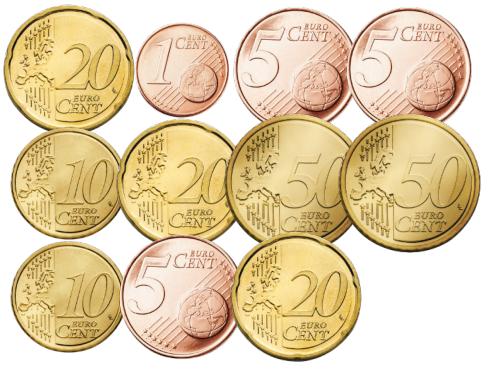

€ _____

6.

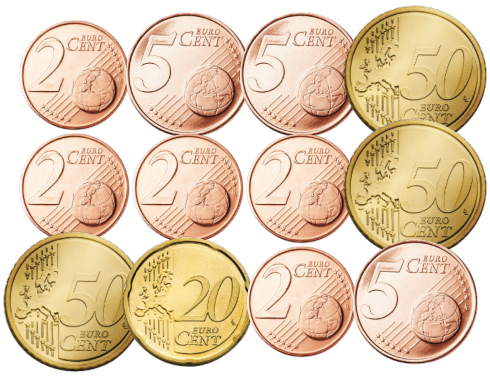

€ _____

Euro coin images provided by the European Central Bank

Counting Euro Coins (D) Answers

What is the value of each set of coins?

1.

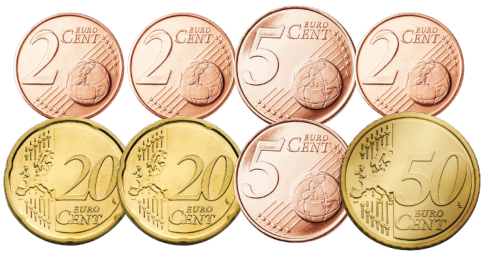

€1.06

2.

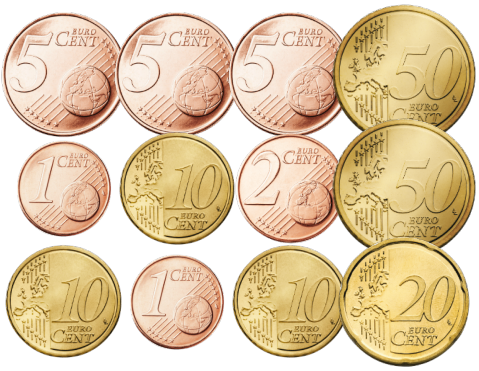

€1.69

3.

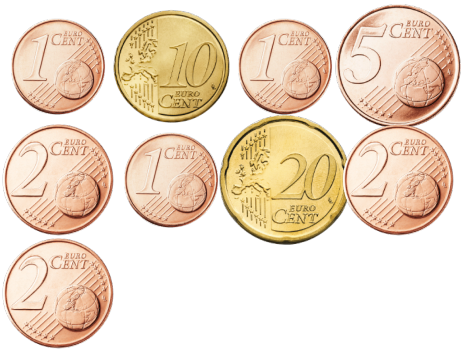

€0.44

4.

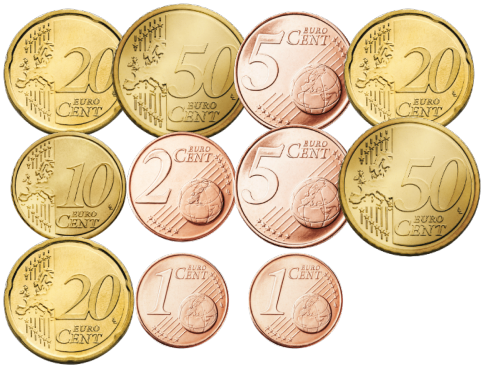

€1.84

5.

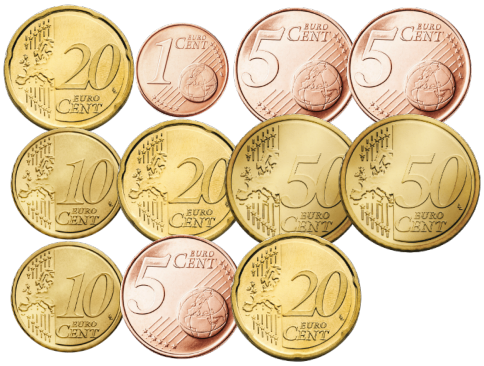

€1.96

6.

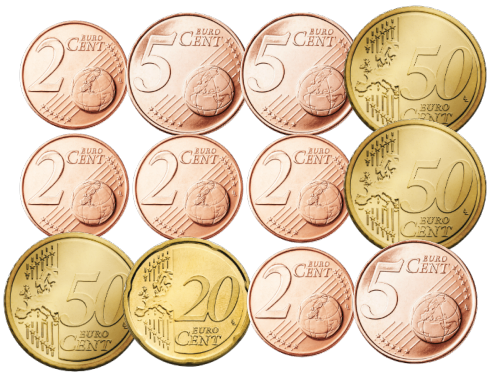

€1.95

Euro coin images provided by the European Central Bank

Counting Euro Coins (E)

What is the value of each set of coins?

1.

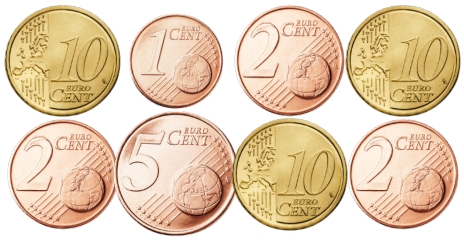

€ _____

2.

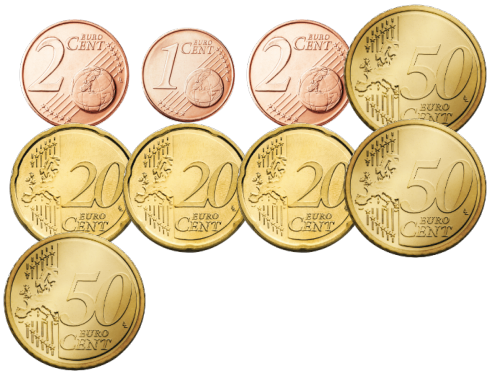

€ _____

3.

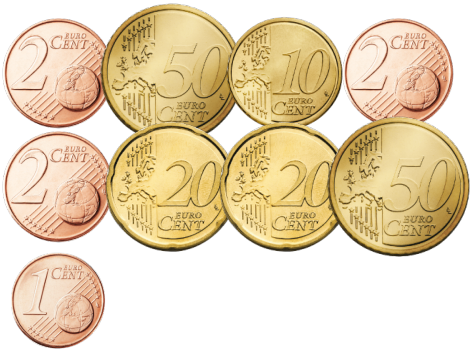

€ _____

4.

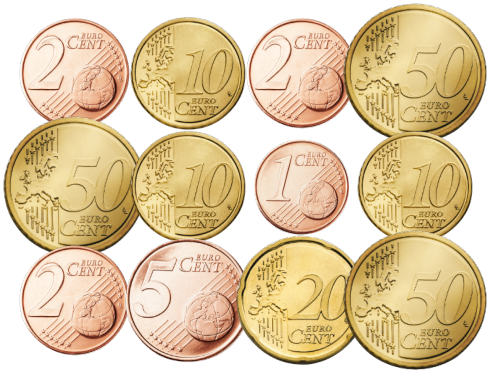

€ _____

5.

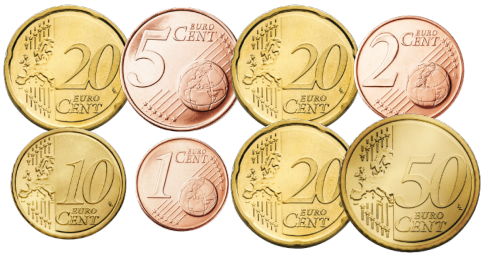

€ _____

6.

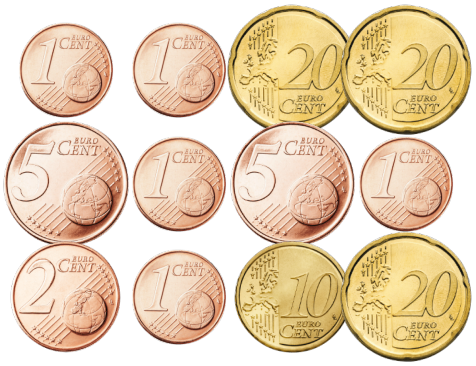

€ _____

Euro coin images provided by the European Central Bank

Counting Euro Coins (E) Answers

What is the value of each set of coins?

1.

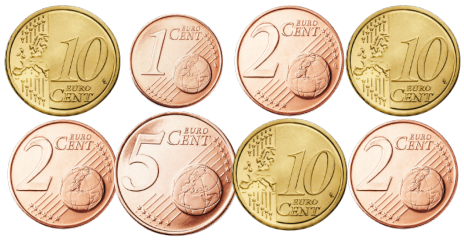

€0.42

2.

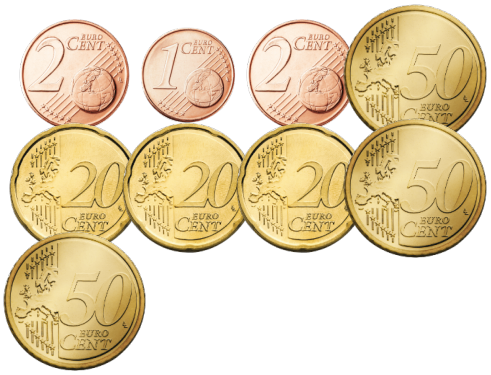

€2.15

3.

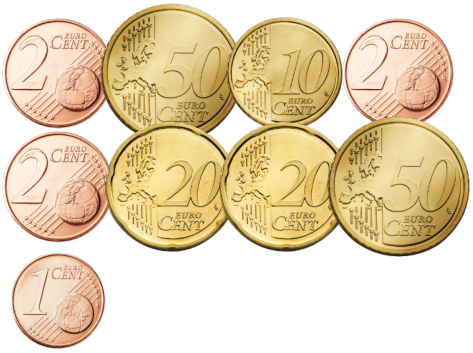

€1.57

4.

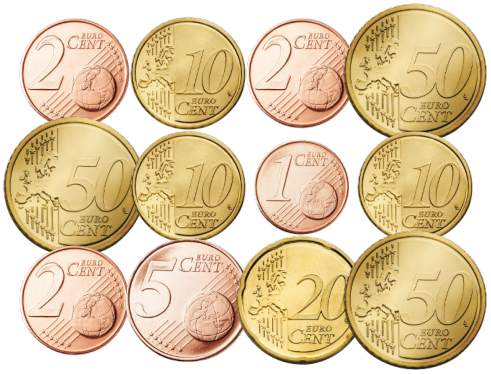

€2.12

5.

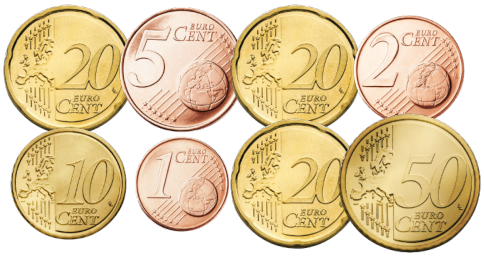

€1.28

6.

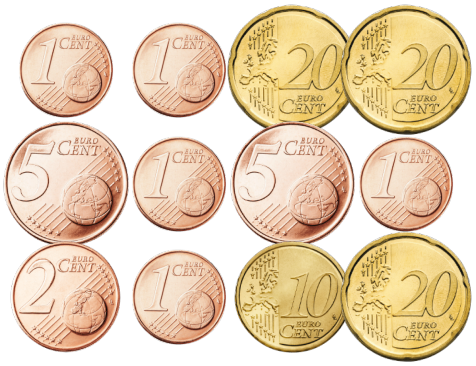

€0.87

Euro coin images provided by the European Central Bank

Counting Euro Coins (F)

What is the value of each set of coins?

1.

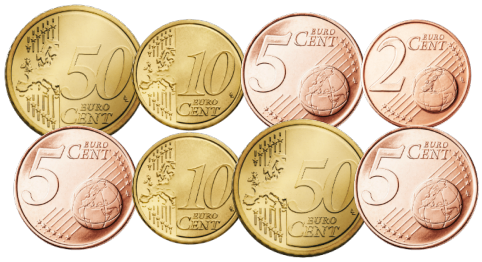

€ _____

2.

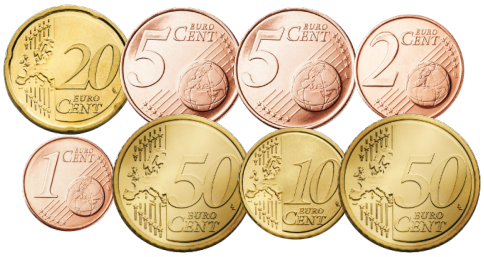

€ _____

3.

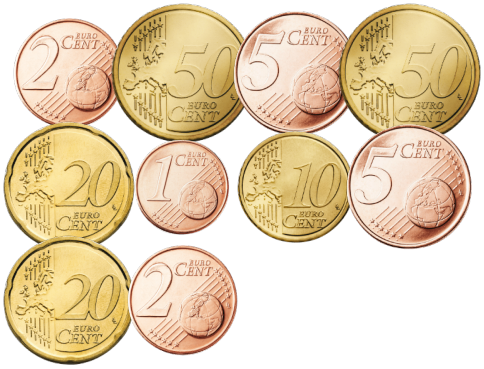

€ _____

4.

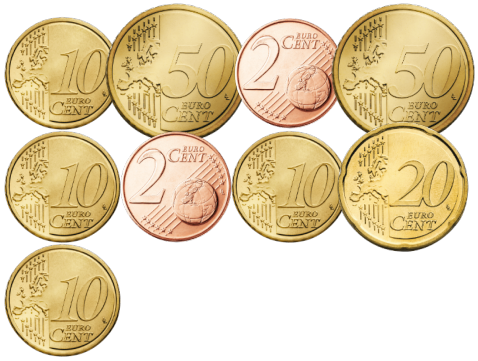

€ _____

5.

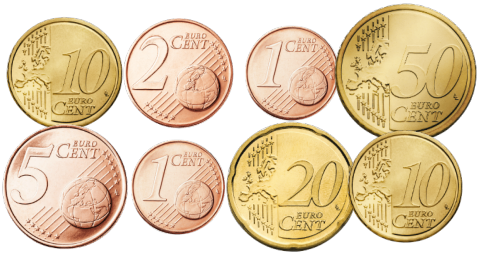

€ _____

6.

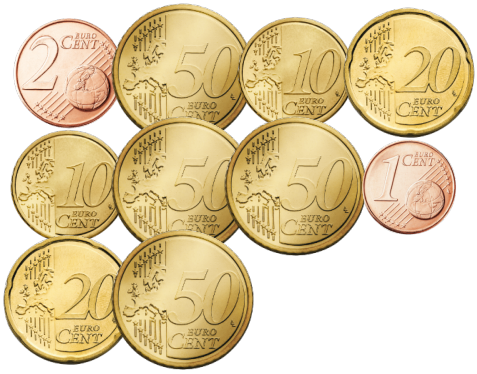

€ _____

Euro coin images provided by the European Central Bank

Counting Euro Coins (F) Answers

What is the value of each set of coins?

1.

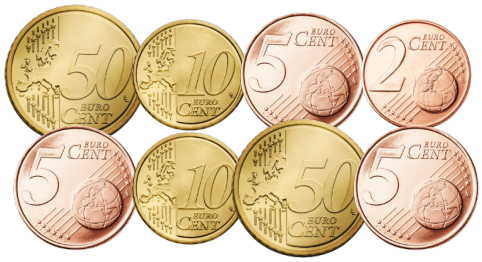

€1.37

2.

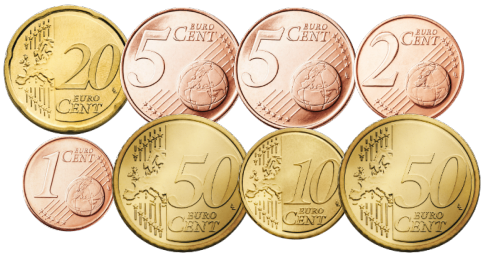

€1.43

3.

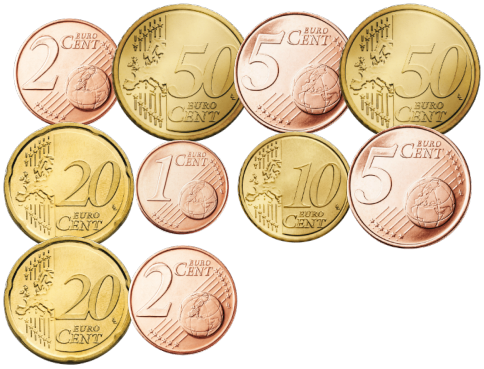

€1.65

4.

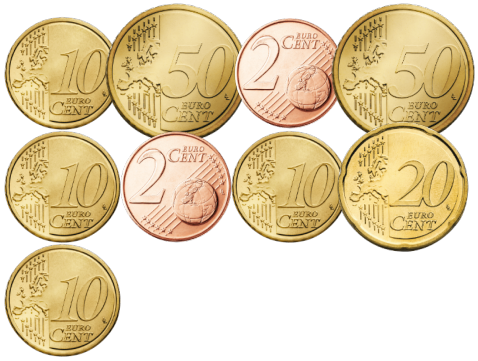

€1.64

5.

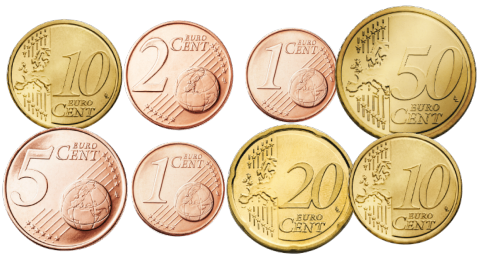

€0.99

6.

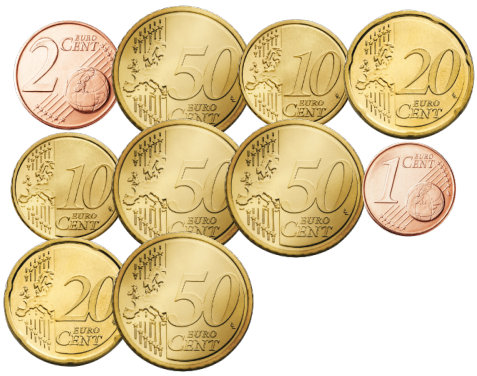

€2.63

Euro coin images provided by the European Central Bank

Counting Euro Coins (G)

What is the value of each set of coins?

1.

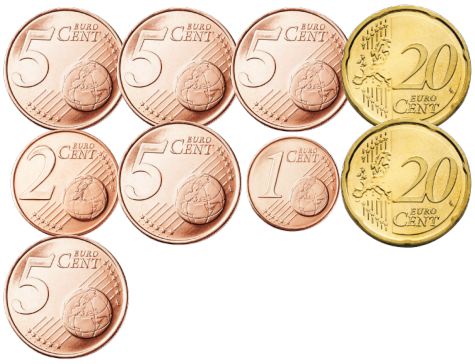

€ _____

2.

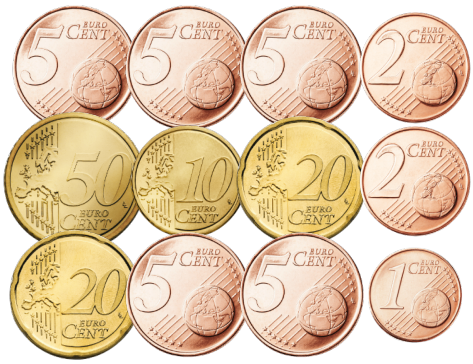

€ _____

3.

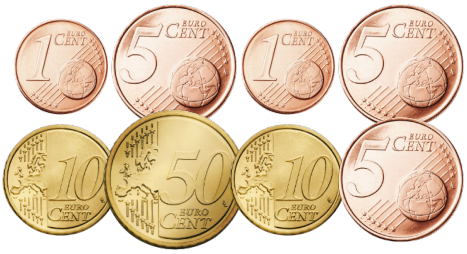

€ _____

4.

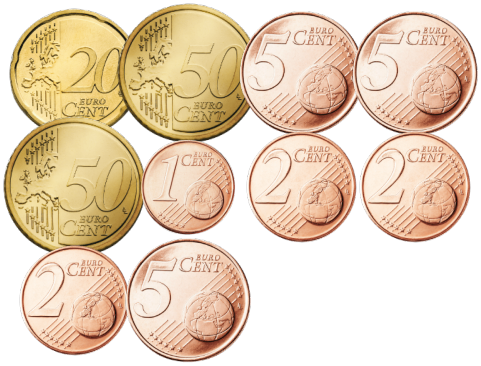

€ _____

5.

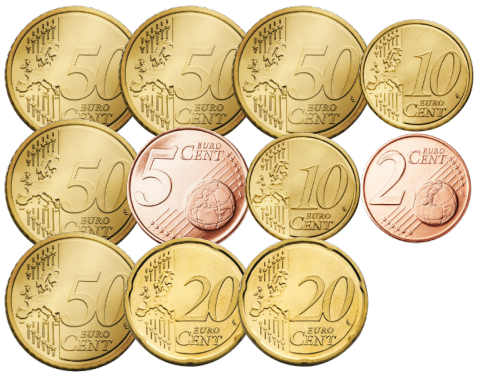

€ _____

6.

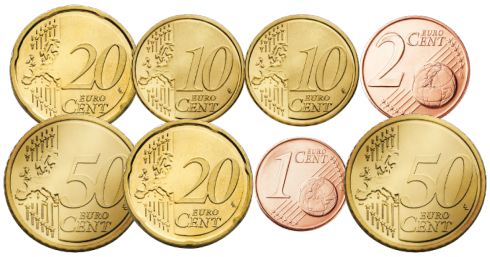

€ _____

Euro coin images provided by the European Central Bank

Counting Euro Coins (G) Answers

What is the value of each set of coins?

1.

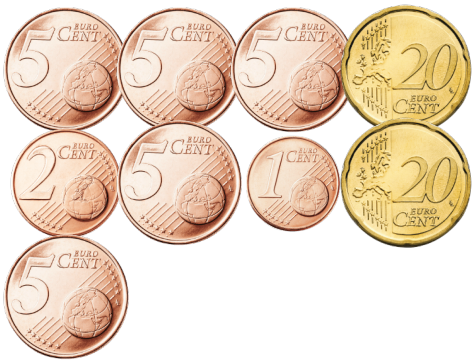

€0.68

2.

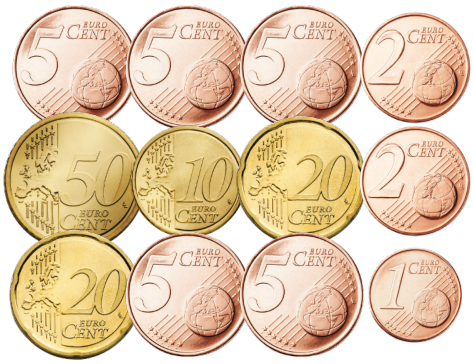

€1.30

3.

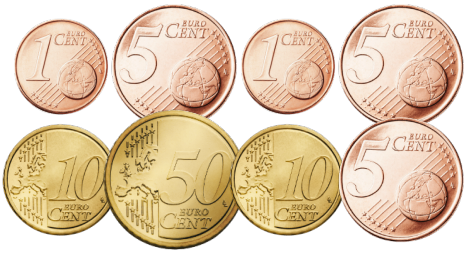

€0.87

4.

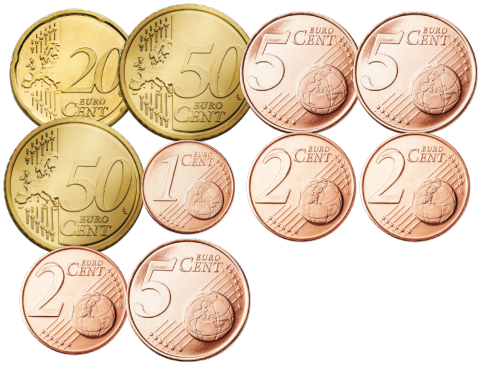

€1.42

5.

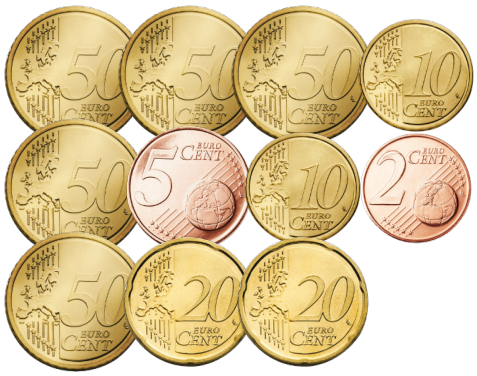

€3.17

6.

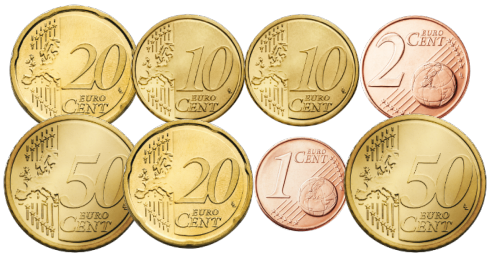

€1.63

Euro coin images provided by the European Central Bank

Counting Euro Coins (H)

What is the value of each set of coins?

1.

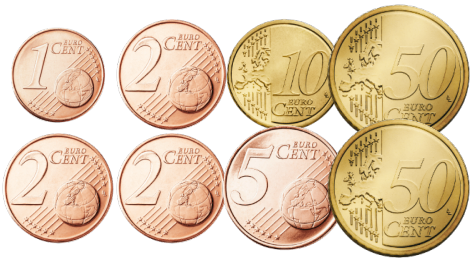

€ _____

2.

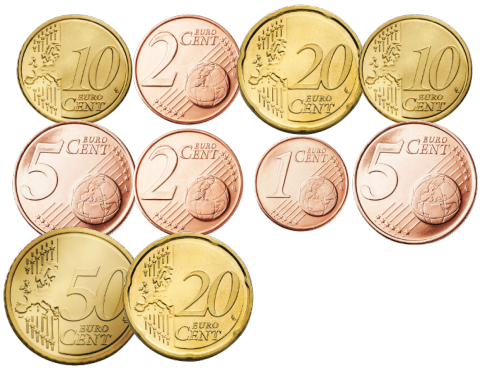

€ _____

3.

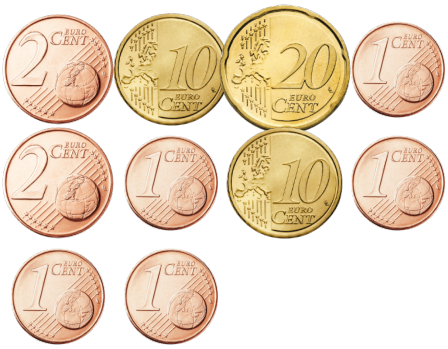

€ _____

4.

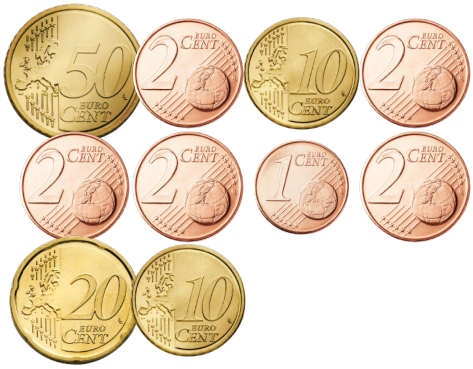

€ _____

5.

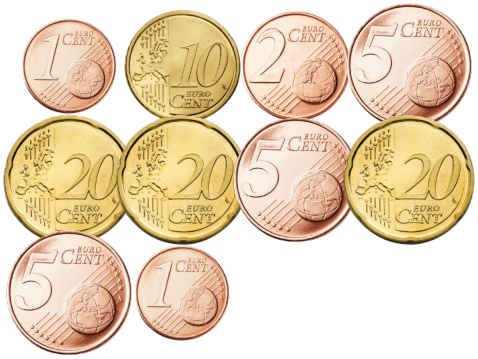

€ _____

6.

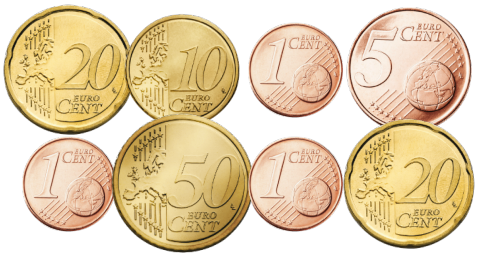

€ _____

Euro coin images provided by the European Central Bank

Counting Euro Coins (H) Answers

What is the value of each set of coins?

1.

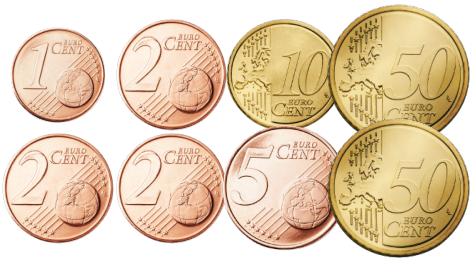

€1.22

2.

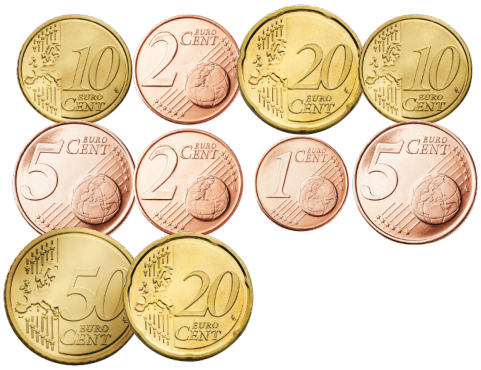

€1.25

3.

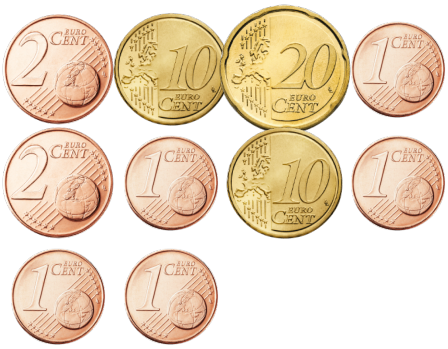

€0.49

4.

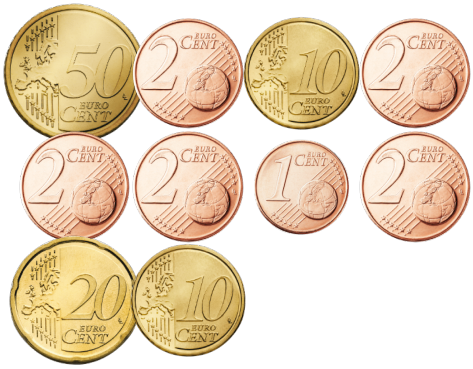

€1.01

5.

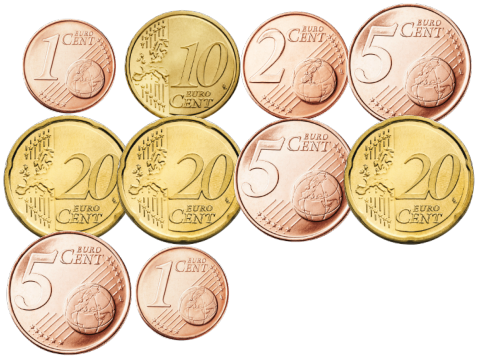

€0.89

6.

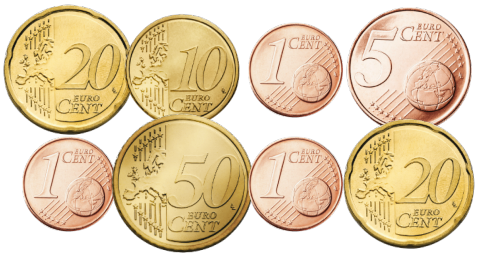

€1.08

Euro coin images provided by the European Central Bank

Counting Euro Coins (I)

What is the value of each set of coins?

1.

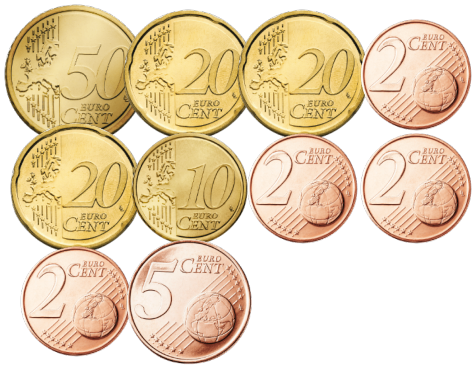

€ _____

2.

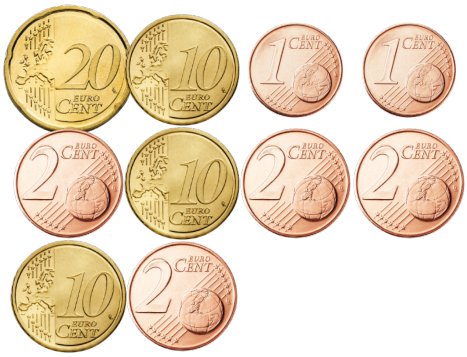

€ _____

3.

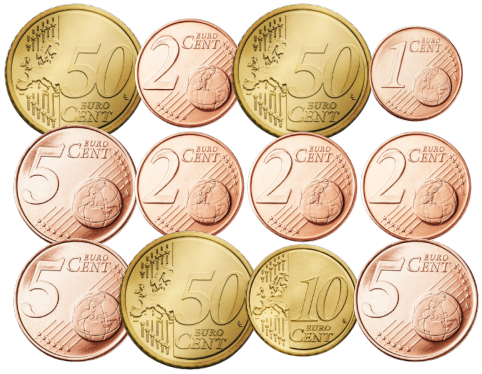

€ _____

4.

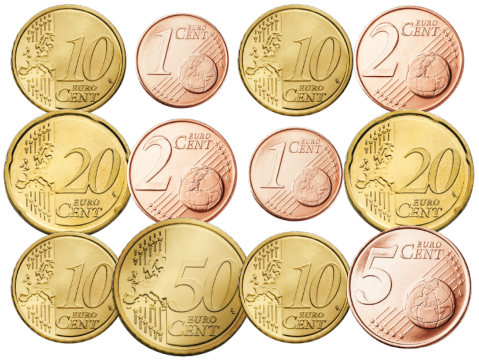

€ _____

5.

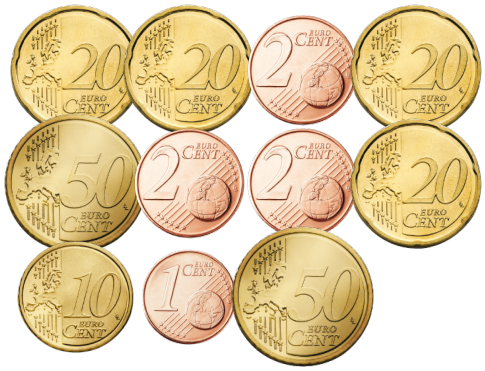

€ _____

6.

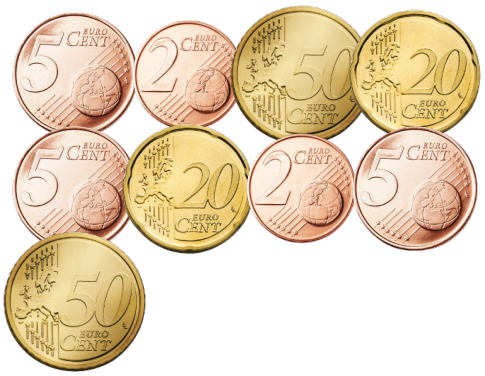

€ _____

Euro coin images provided by the European Central Bank

Counting Euro Coins (I) Answers

What is the value of each set of coins?

1.

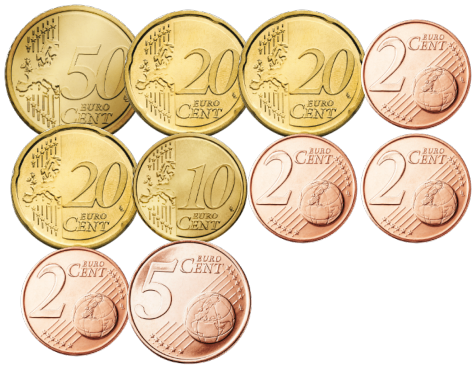

€1.33

2.

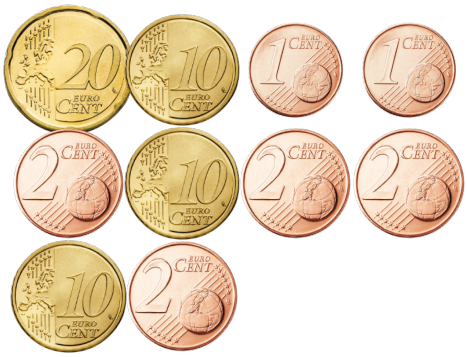

€0.60

3.

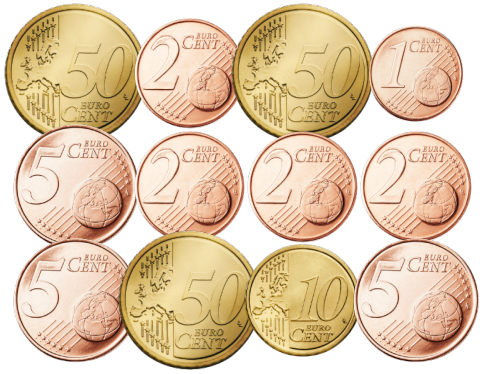

€1.84

4.

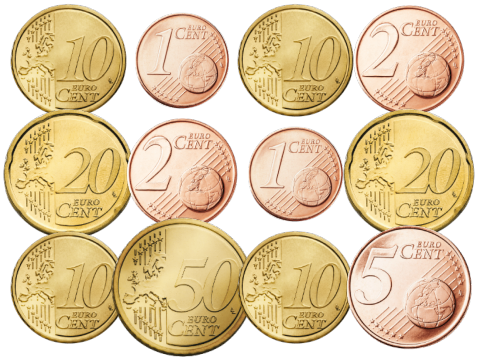

€1.41

5.

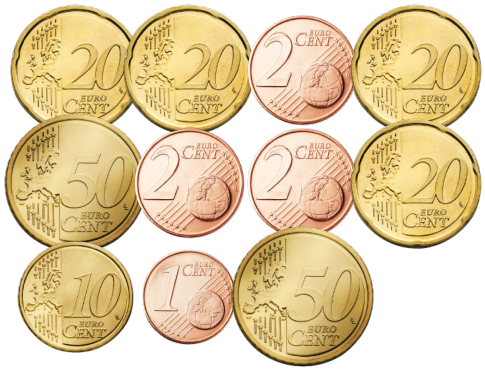

€1.97

6.

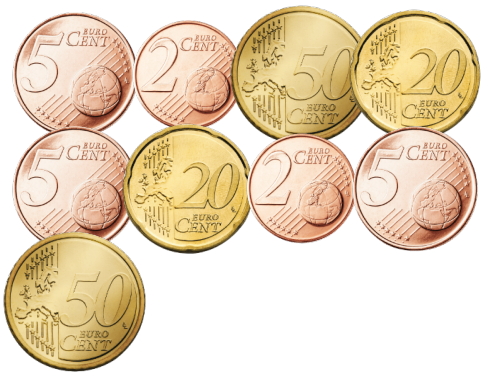

€1.59

Euro coin images provided by the European Central Bank

Counting Euro Coins (J)

What is the value of each set of coins?

1.

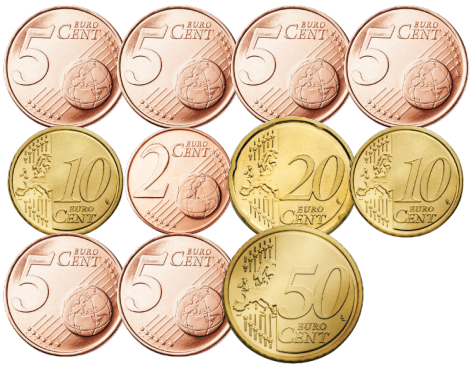

€ _____

2.

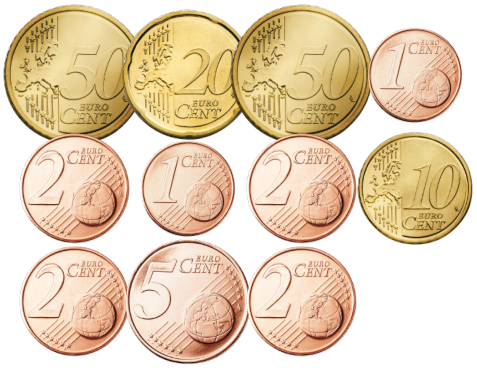

€ _____

3.

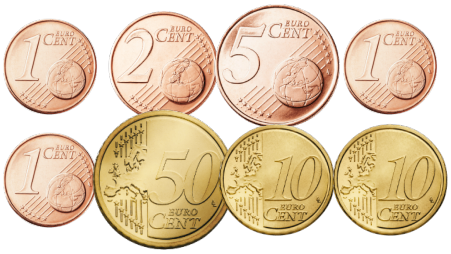

€ _____

4.

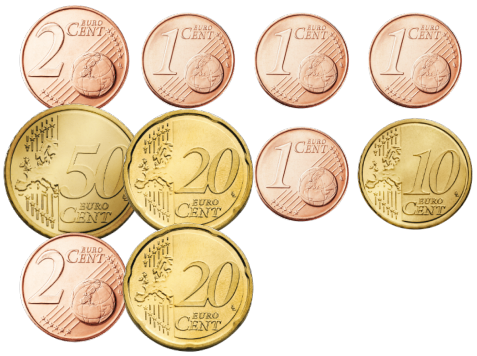

€ _____

5.

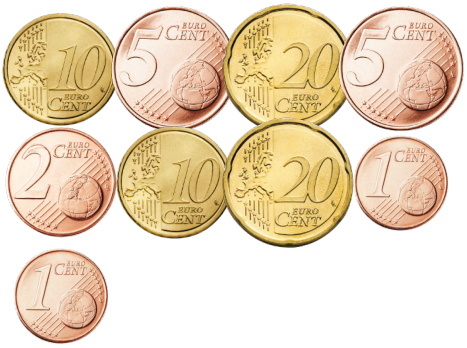

€ _____

6.

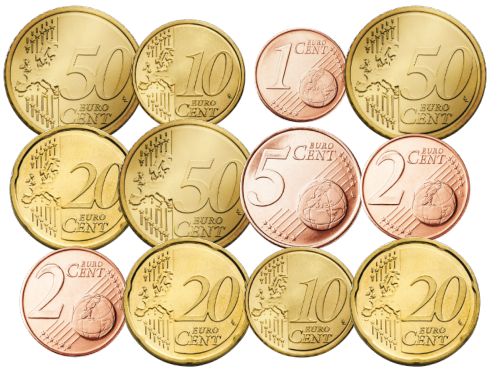

€ _____

Euro coin images provided by the European Central Bank

Counting Euro Coins (J) Answers

What is the value of each set of coins?

1.

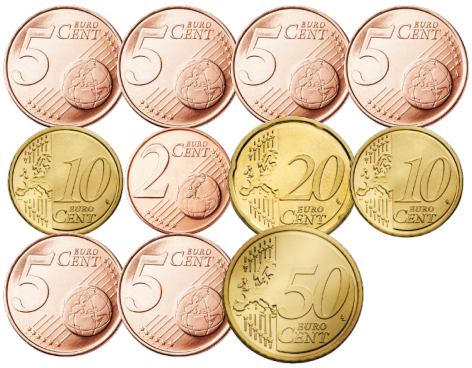

€1.22

2.

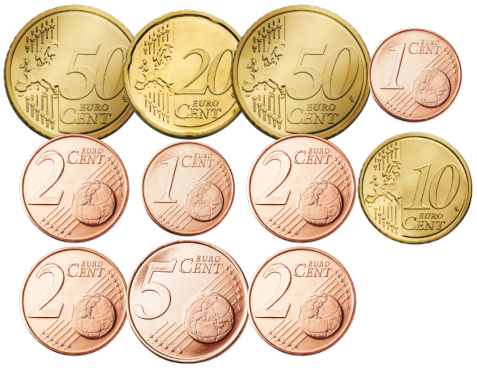

€1.45

3.

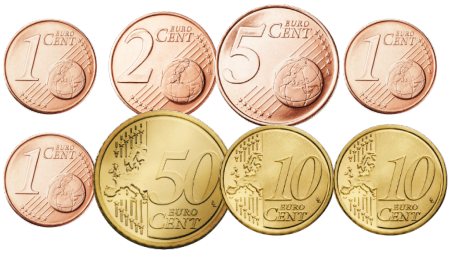

€0.80

4.

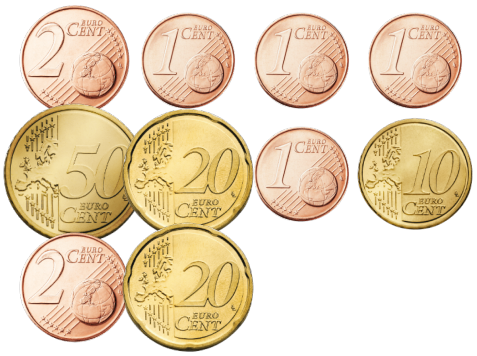

€1.08

5.

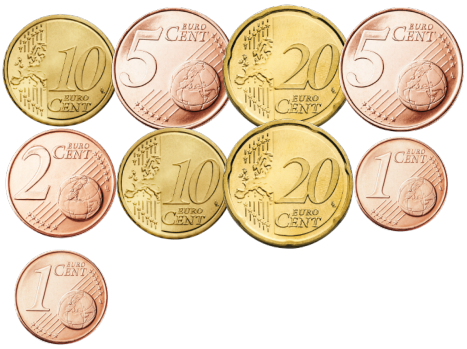

€0.74

6.

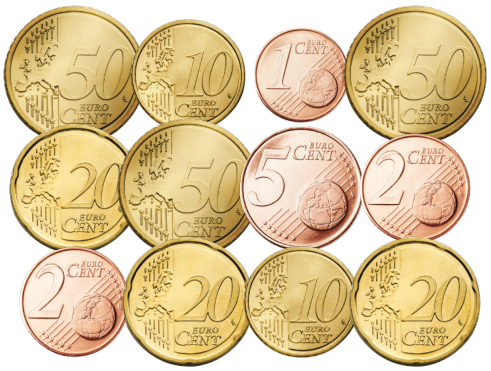

€2.40

Euro coin images provided by the European Central Bank