Counting Euro Coins (A)

What is the value of each set of coins?

1.

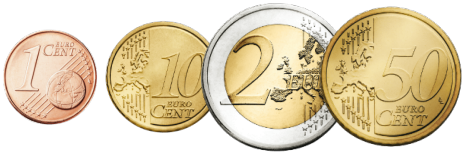

€ _____

2.

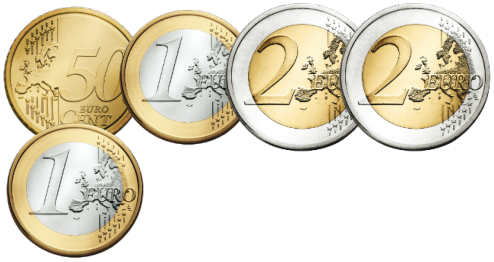

€ _____

3.

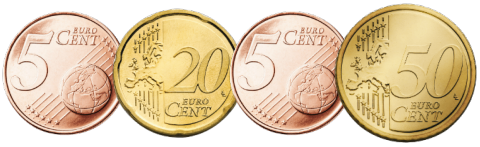

€ _____

4.

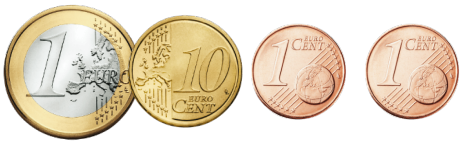

€ _____

5.

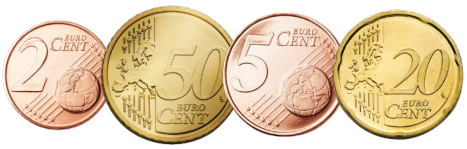

€ _____

6.

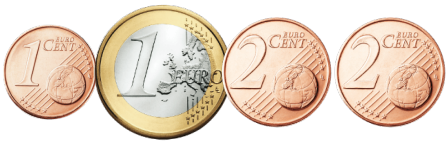

€ _____

Euro coin images provided by the European Central Bank

Counting Euro Coins (A) Answers

What is the value of each set of coins?

1.

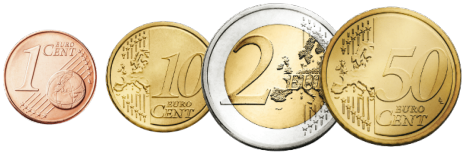

€2.61

2.

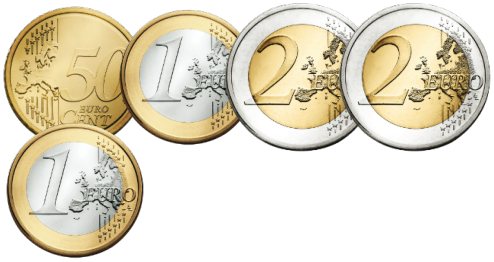

€6.50

3.

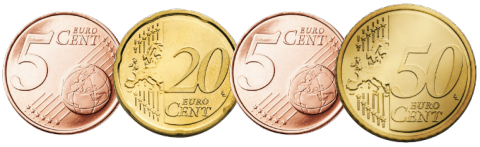

€0.80

4.

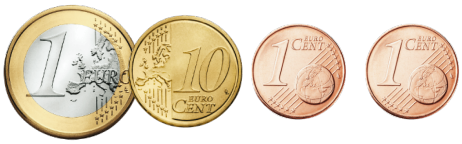

€1.12

5.

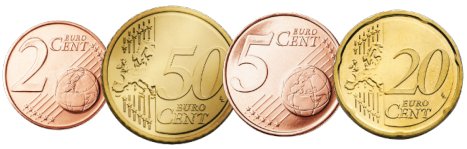

€0.77

6.

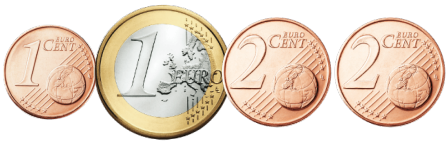

€1.05

Euro coin images provided by the European Central Bank

Counting Euro Coins (B)

What is the value of each set of coins?

1.

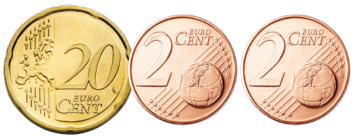

€ _____

2.

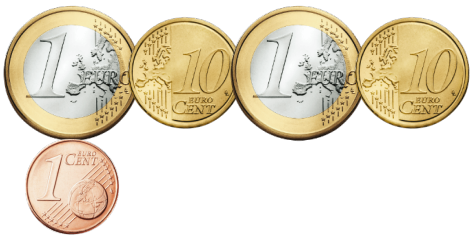

€ _____

3.

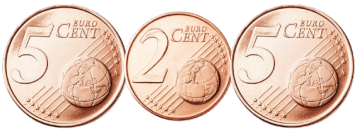

€ _____

4.

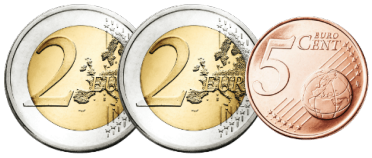

€ _____

5.

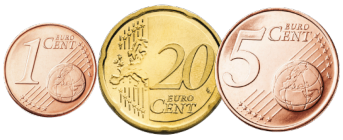

€ _____

6.

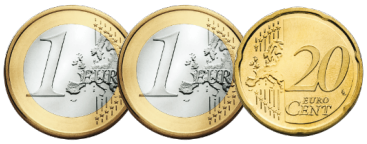

€ _____

Euro coin images provided by the European Central Bank

Counting Euro Coins (B) Answers

What is the value of each set of coins?

1.

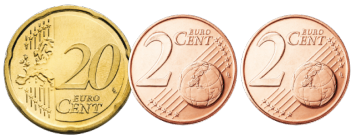

€0.24

2.

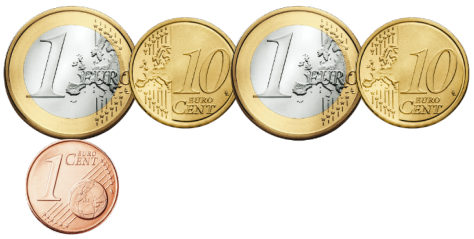

€2.21

3.

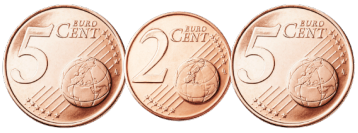

€0.12

4.

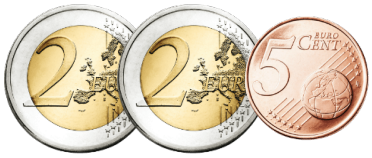

€4.05

5.

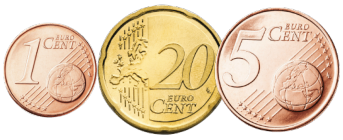

€0.26

6.

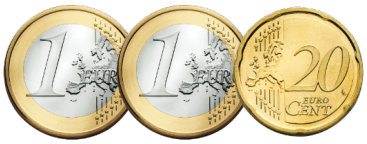

€2.20

Euro coin images provided by the European Central Bank

Counting Euro Coins (C)

What is the value of each set of coins?

1.

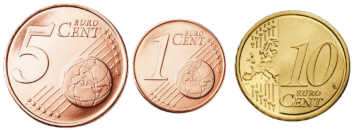

€ _____

2.

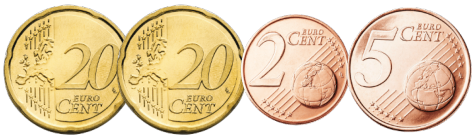

€ _____

3.

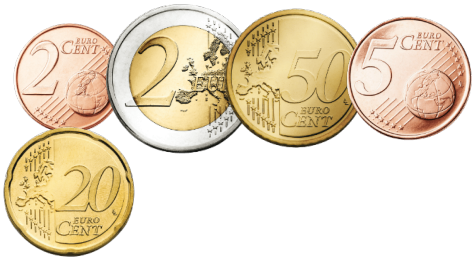

€ _____

4.

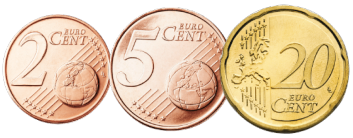

€ _____

5.

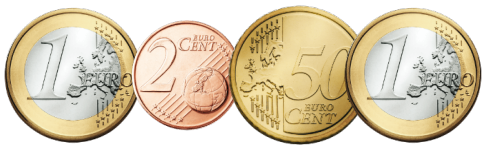

€ _____

6.

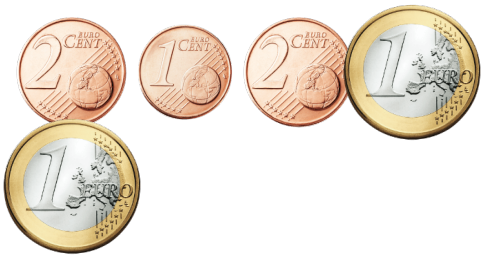

€ _____

Euro coin images provided by the European Central Bank

Counting Euro Coins (C) Answers

What is the value of each set of coins?

1.

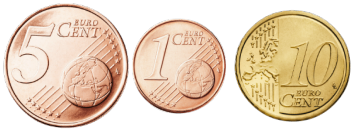

€0.16

2.

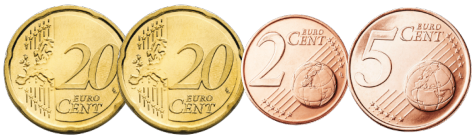

€0.47

3.

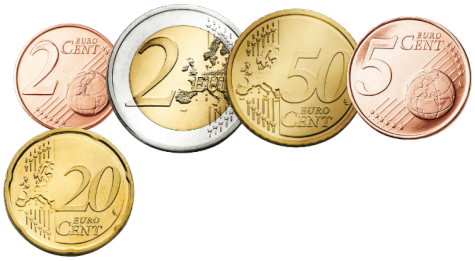

€2.77

4.

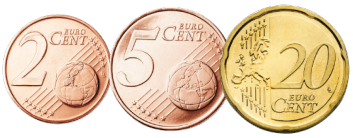

€0.27

5.

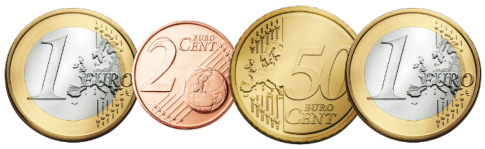

€2.52

6.

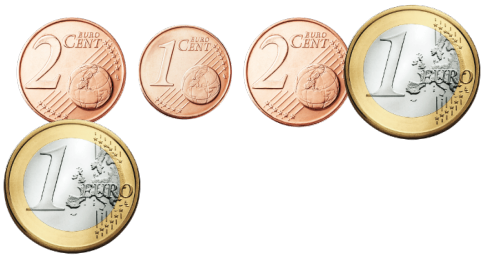

€2.05

Euro coin images provided by the European Central Bank

Counting Euro Coins (D)

What is the value of each set of coins?

1.

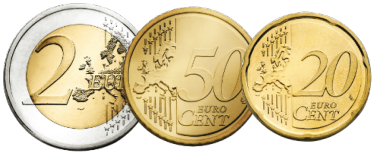

€ _____

2.

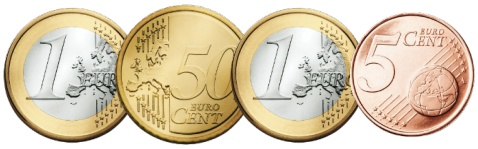

€ _____

3.

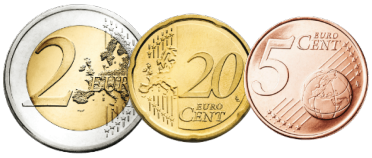

€ _____

4.

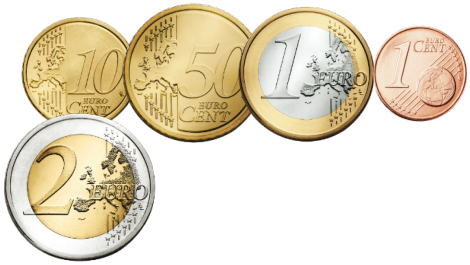

€ _____

5.

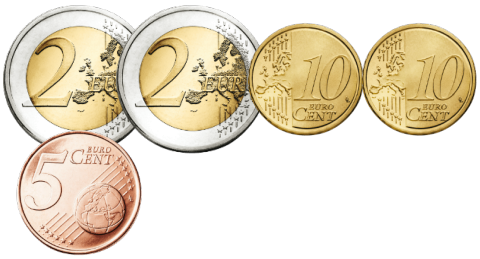

€ _____

6.

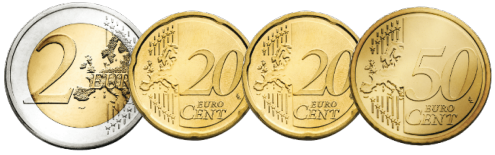

€ _____

Euro coin images provided by the European Central Bank

Counting Euro Coins (D) Answers

What is the value of each set of coins?

1.

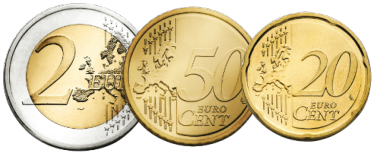

€2.70

2.

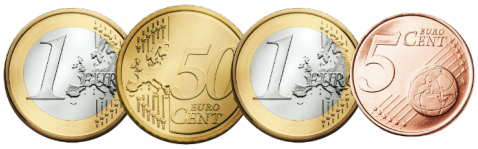

€2.55

3.

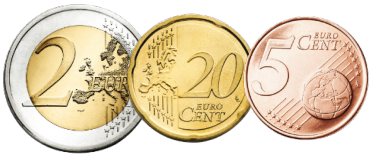

€2.25

4.

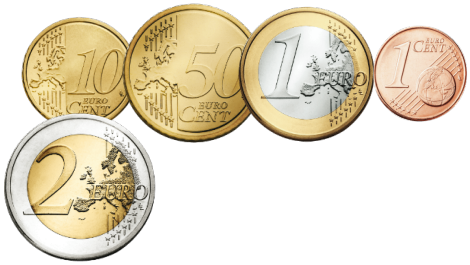

€3.61

5.

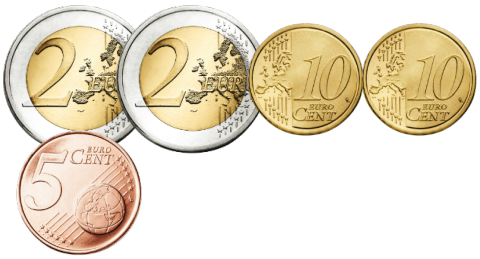

€4.25

6.

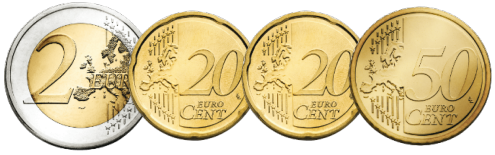

€2.90

Euro coin images provided by the European Central Bank

Counting Euro Coins (E)

What is the value of each set of coins?

1.

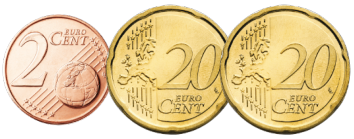

€ _____

2.

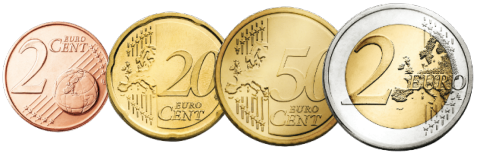

€ _____

3.

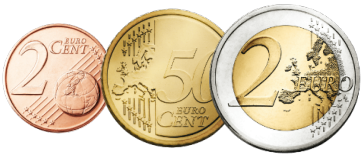

€ _____

4.

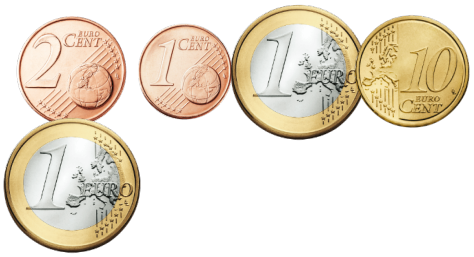

€ _____

5.

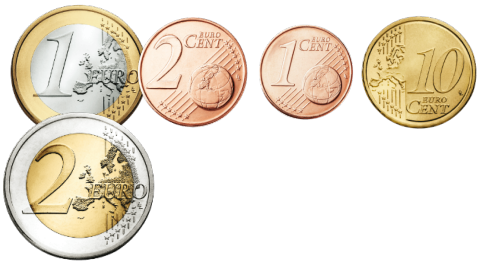

€ _____

6.

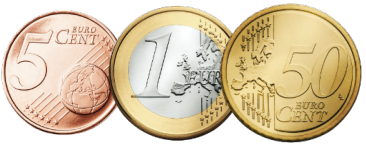

€ _____

Euro coin images provided by the European Central Bank

Counting Euro Coins (E) Answers

What is the value of each set of coins?

1.

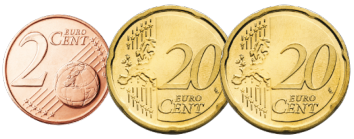

€0.42

2.

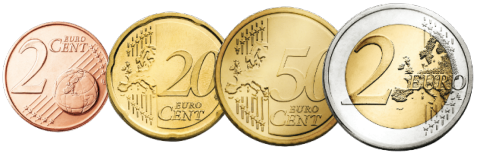

€2.72

3.

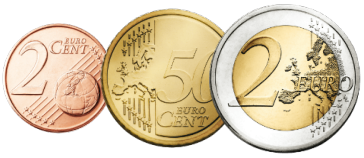

€2.52

4.

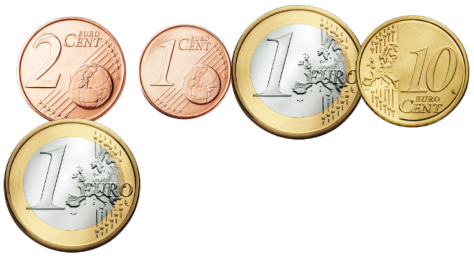

€2.13

5.

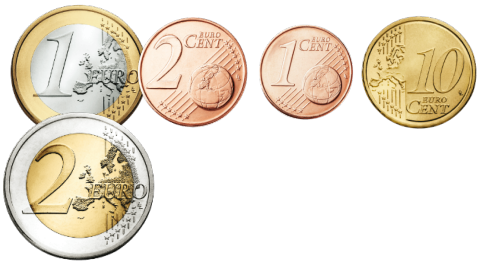

€3.13

6.

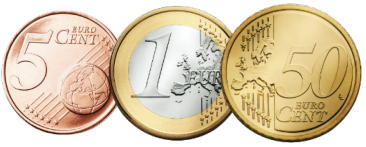

€1.55

Euro coin images provided by the European Central Bank

Counting Euro Coins (F)

What is the value of each set of coins?

1.

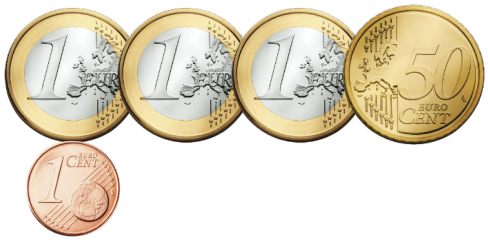

€ _____

2.

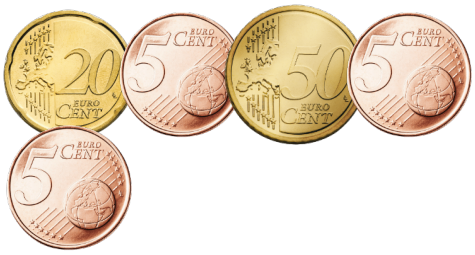

€ _____

3.

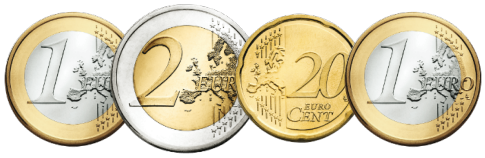

€ _____

4.

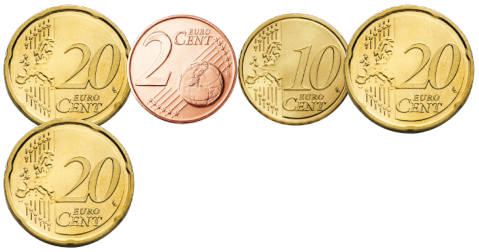

€ _____

5.

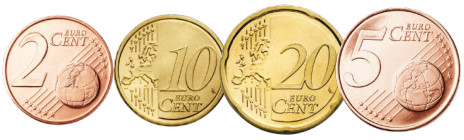

€ _____

6.

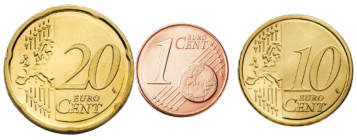

€ _____

Euro coin images provided by the European Central Bank

Counting Euro Coins (F) Answers

What is the value of each set of coins?

1.

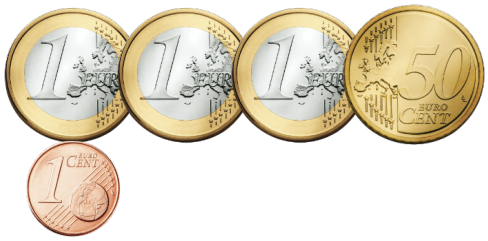

€3.51

2.

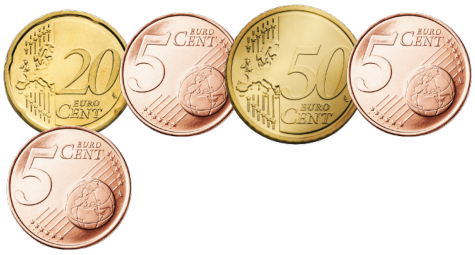

€0.85

3.

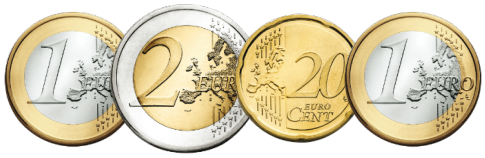

€4.20

4.

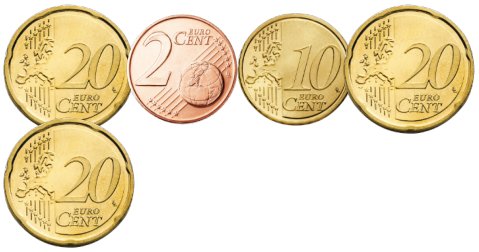

€0.72

5.

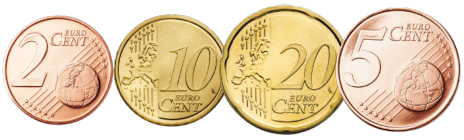

€0.37

6.

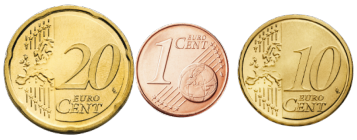

€0.31

Euro coin images provided by the European Central Bank

Counting Euro Coins (G)

What is the value of each set of coins?

1.

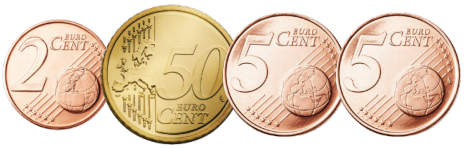

€ _____

2.

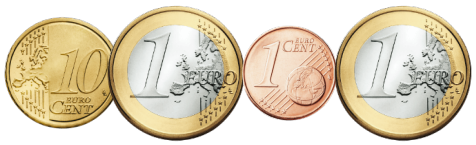

€ _____

3.

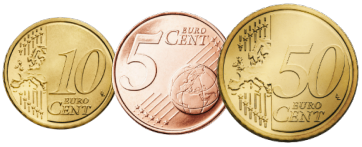

€ _____

4.

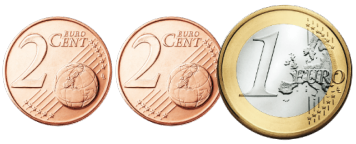

€ _____

5.

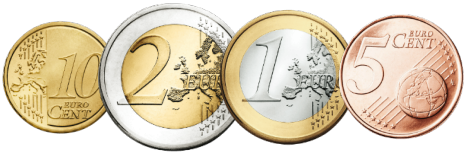

€ _____

6.

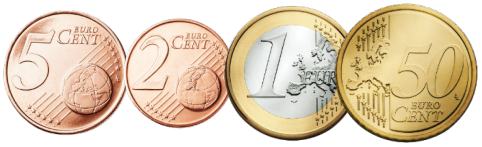

€ _____

Euro coin images provided by the European Central Bank

Counting Euro Coins (G) Answers

What is the value of each set of coins?

1.

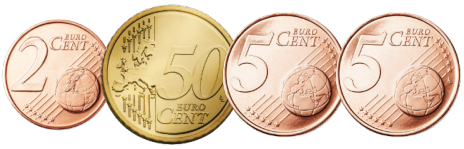

€0.62

2.

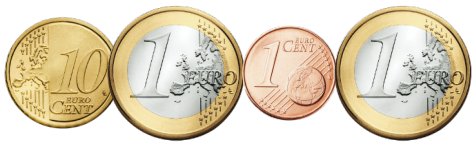

€2.11

3.

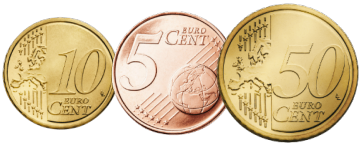

€0.65

4.

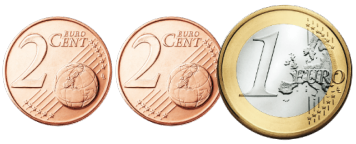

€1.04

5.

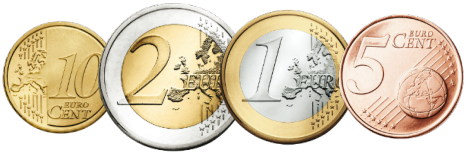

€3.15

6.

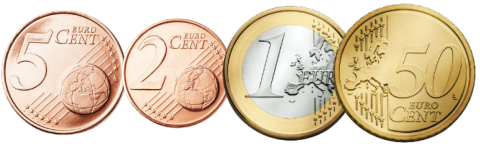

€1.57

Euro coin images provided by the European Central Bank

Counting Euro Coins (H)

What is the value of each set of coins?

1.

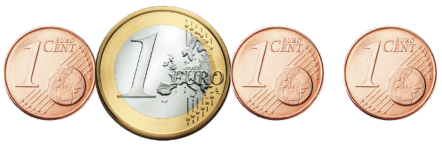

€ _____

2.

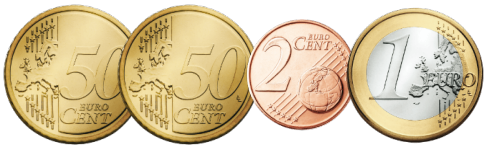

€ _____

3.

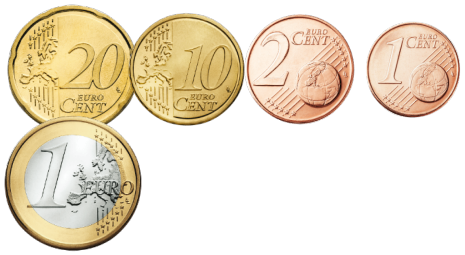

€ _____

4.

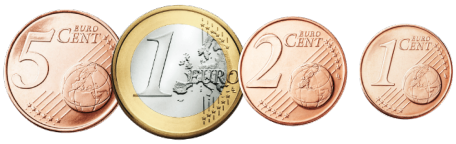

€ _____

5.

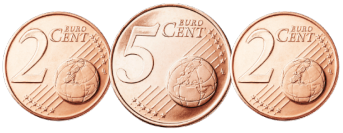

€ _____

6.

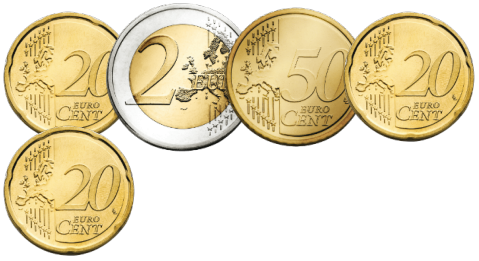

€ _____

Euro coin images provided by the European Central Bank

Counting Euro Coins (H) Answers

What is the value of each set of coins?

1.

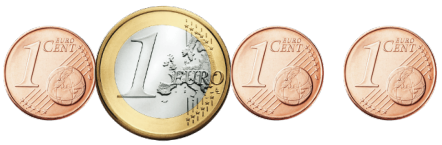

€1.03

2.

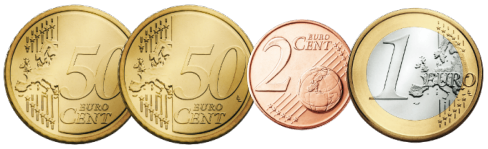

€2.02

3.

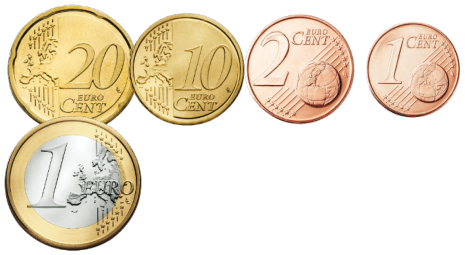

€1.33

4.

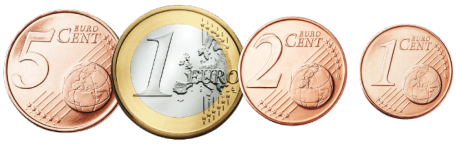

€1.08

5.

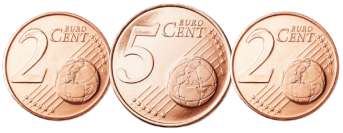

€0.09

6.

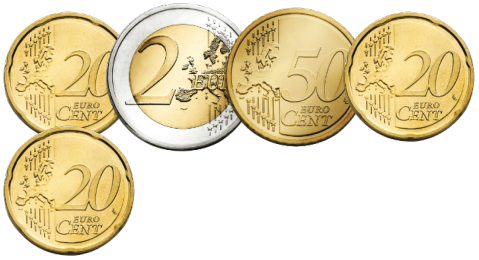

€3.10

Euro coin images provided by the European Central Bank

Counting Euro Coins (I)

What is the value of each set of coins?

1.

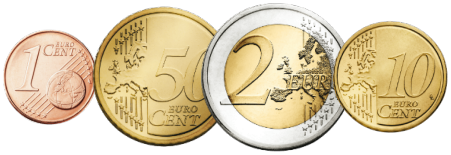

€ _____

2.

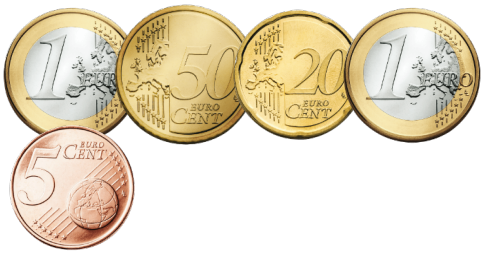

€ _____

3.

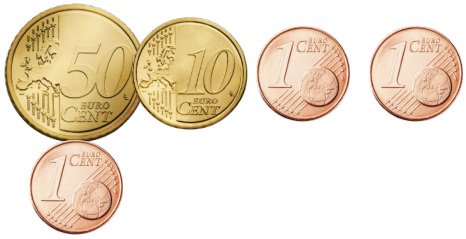

€ _____

4.

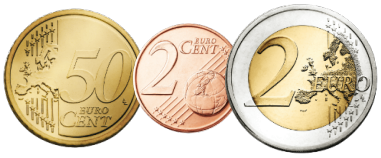

€ _____

5.

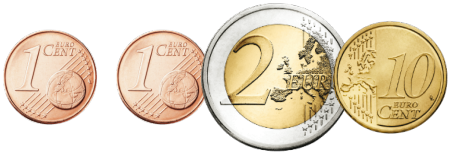

€ _____

6.

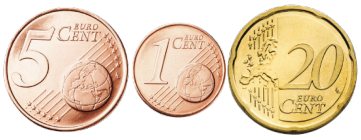

€ _____

Euro coin images provided by the European Central Bank

Counting Euro Coins (I) Answers

What is the value of each set of coins?

1.

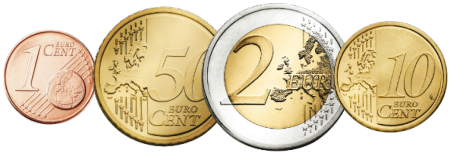

€2.61

2.

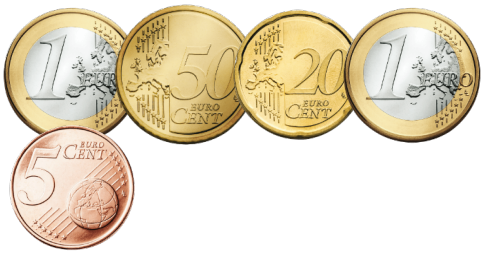

€2.75

3.

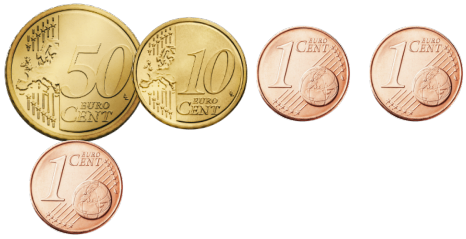

€0.63

4.

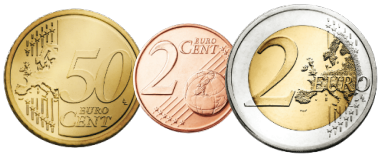

€2.52

5.

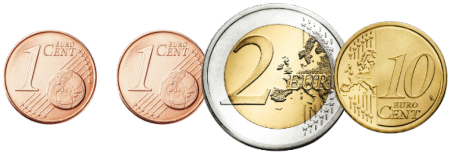

€2.12

6.

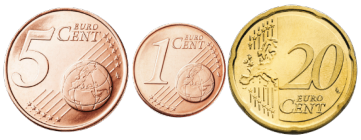

€0.26

Euro coin images provided by the European Central Bank

Counting Euro Coins (J)

What is the value of each set of coins?

1.

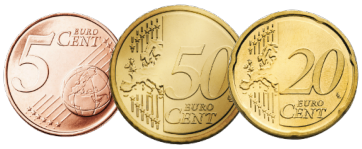

€ _____

2.

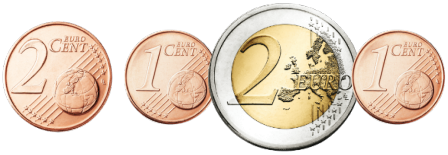

€ _____

3.

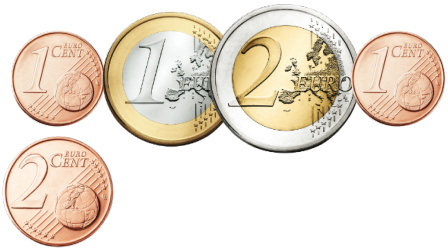

€ _____

4.

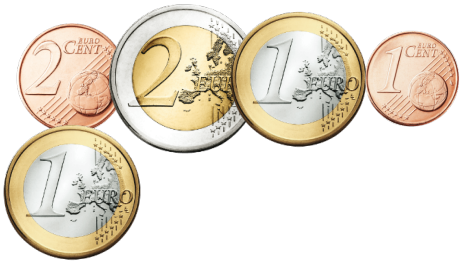

€ _____

5.

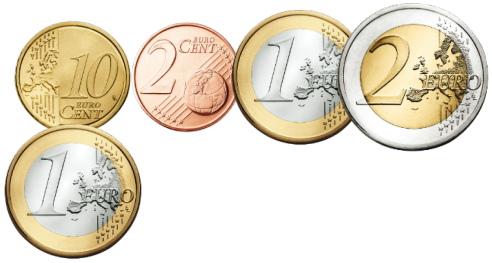

€ _____

6.

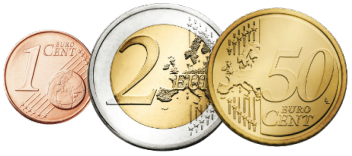

€ _____

Euro coin images provided by the European Central Bank

Counting Euro Coins (J) Answers

What is the value of each set of coins?

1.

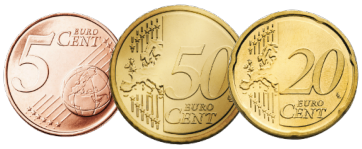

€0.75

2.

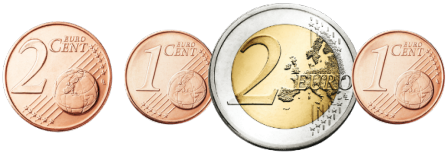

€2.04

3.

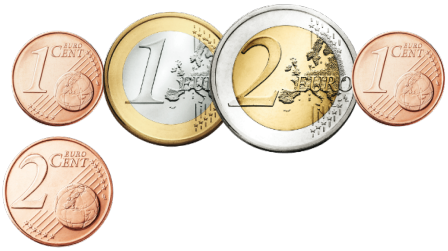

€3.04

4.

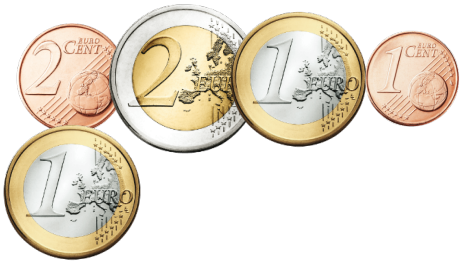

€4.03

5.

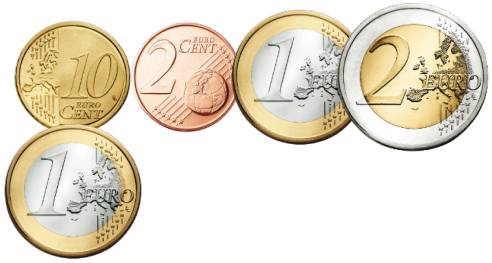

€4.12

6.

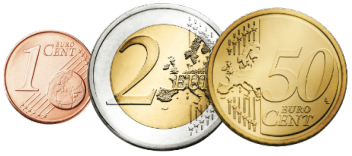

€2.51

Euro coin images provided by the European Central Bank