Counting Coins (A)

What is the value of each group of coins?

1.

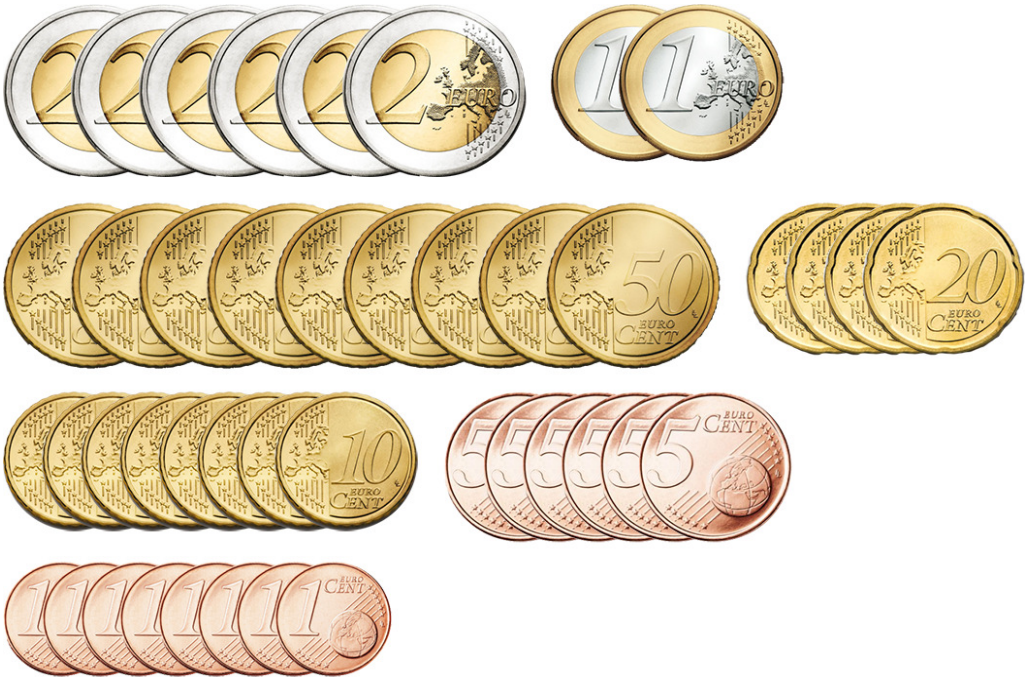

_____€

2.

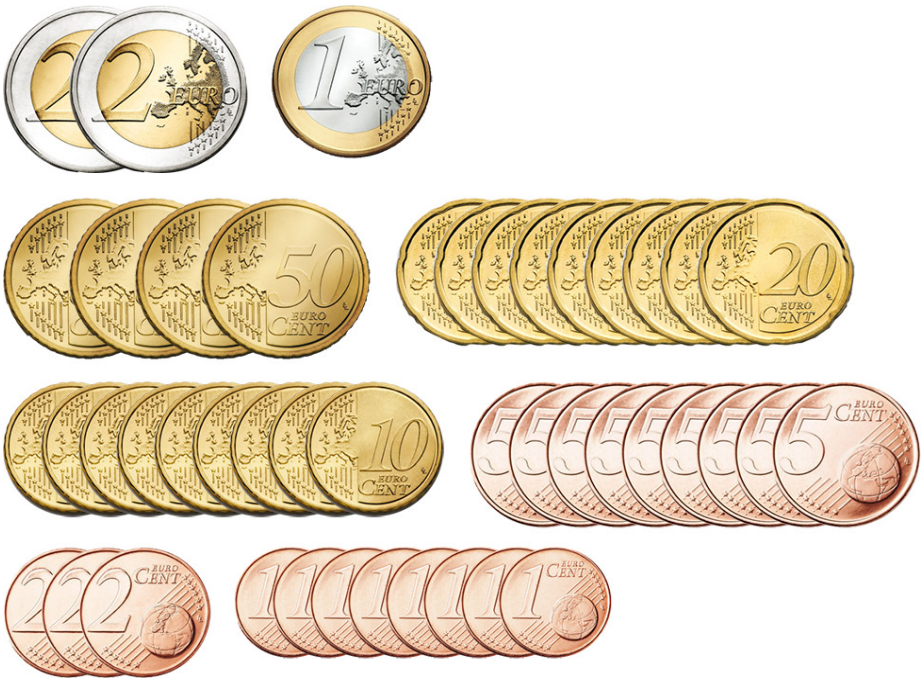

_____€

Euro Coin images from the European Central Bank

Counting Coins (A) Answers

What is the value of each group of coins?

1.

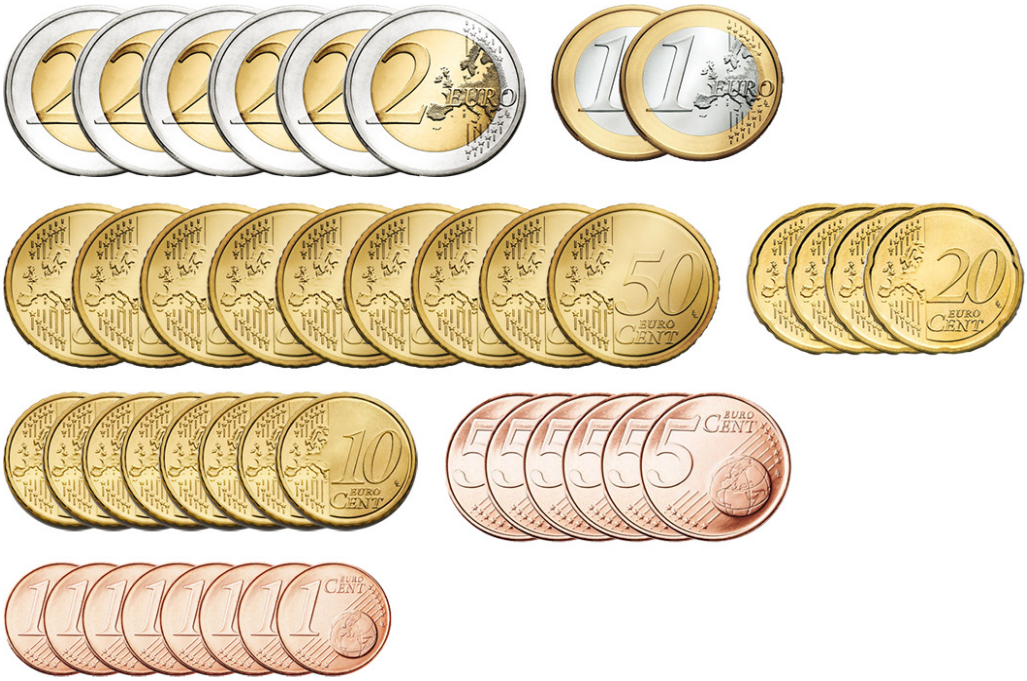

20,48 €

2.

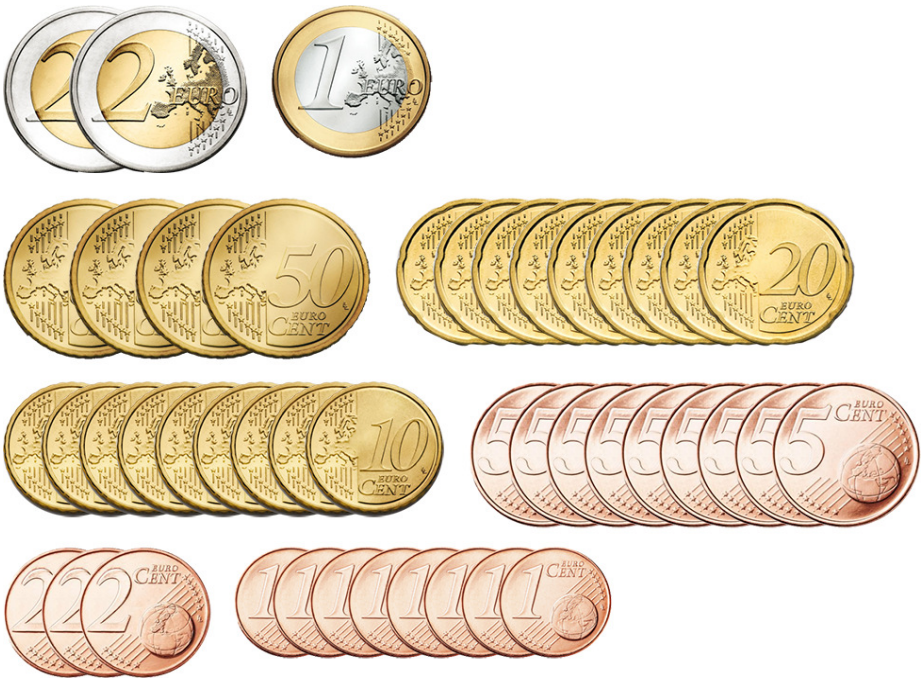

10,29 €

Euro Coin images from the European Central Bank

Counting Coins (B)

What is the value of each group of coins?

1.

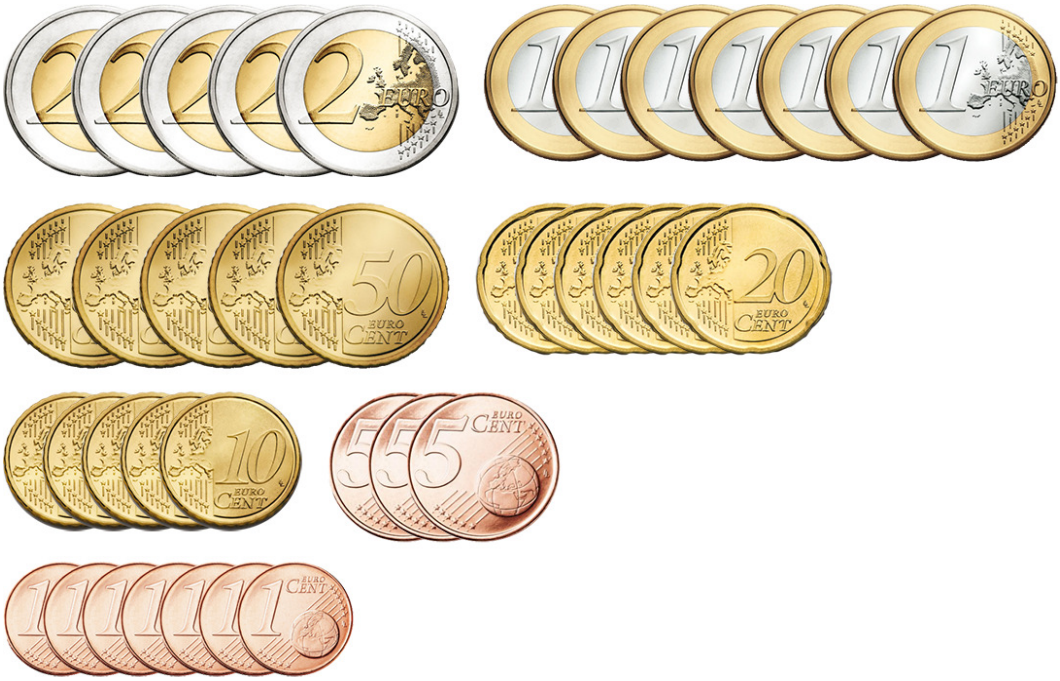

_____€

2.

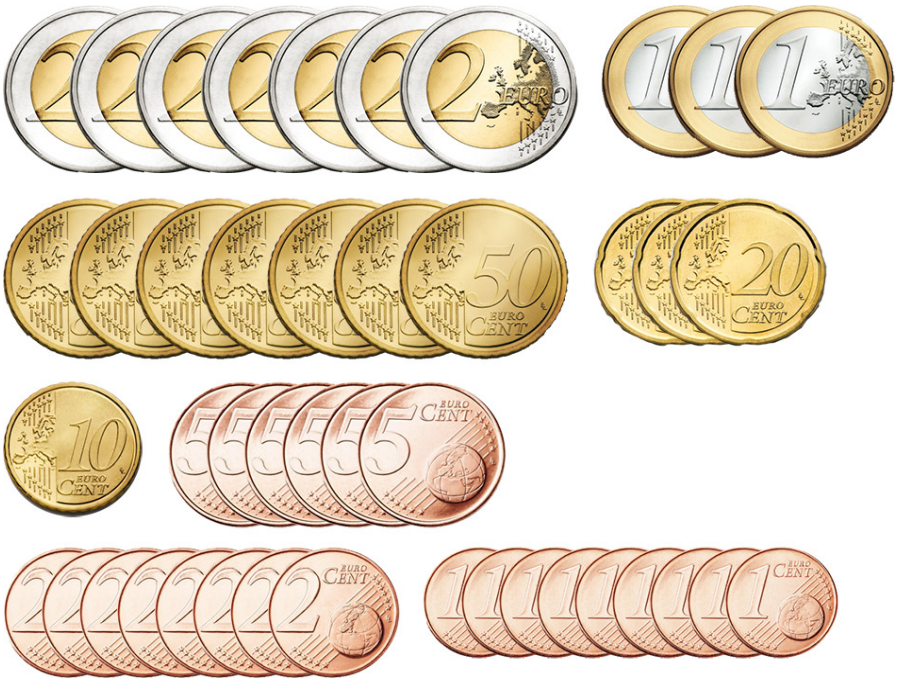

_____€

Euro Coin images from the European Central Bank

Counting Coins (B) Answers

What is the value of each group of coins?

1.

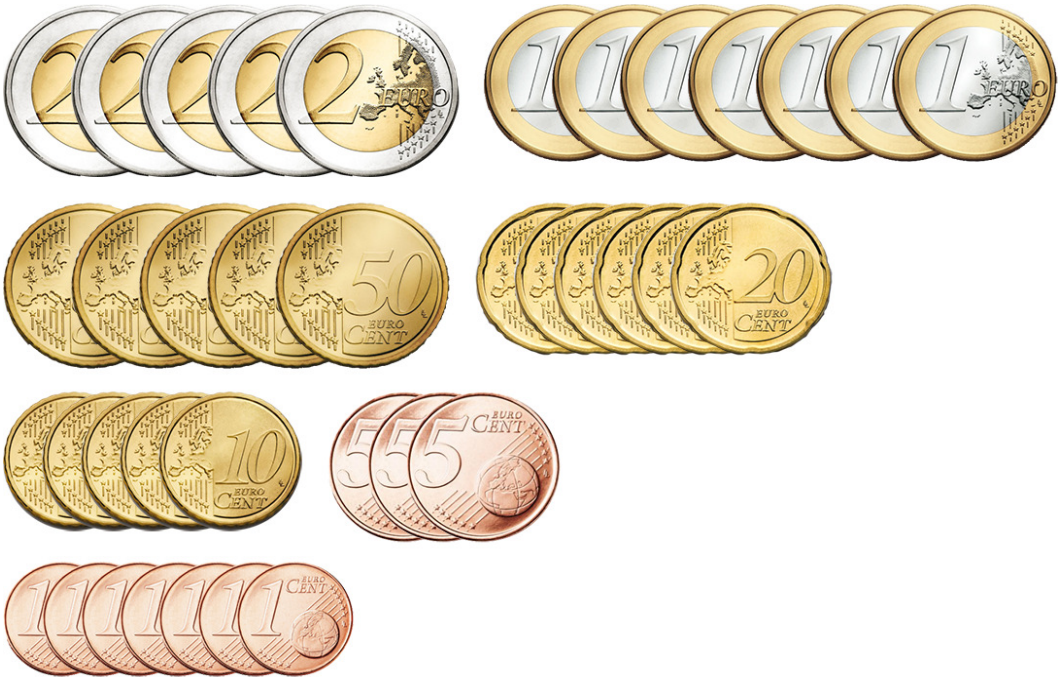

21,42 €

2.

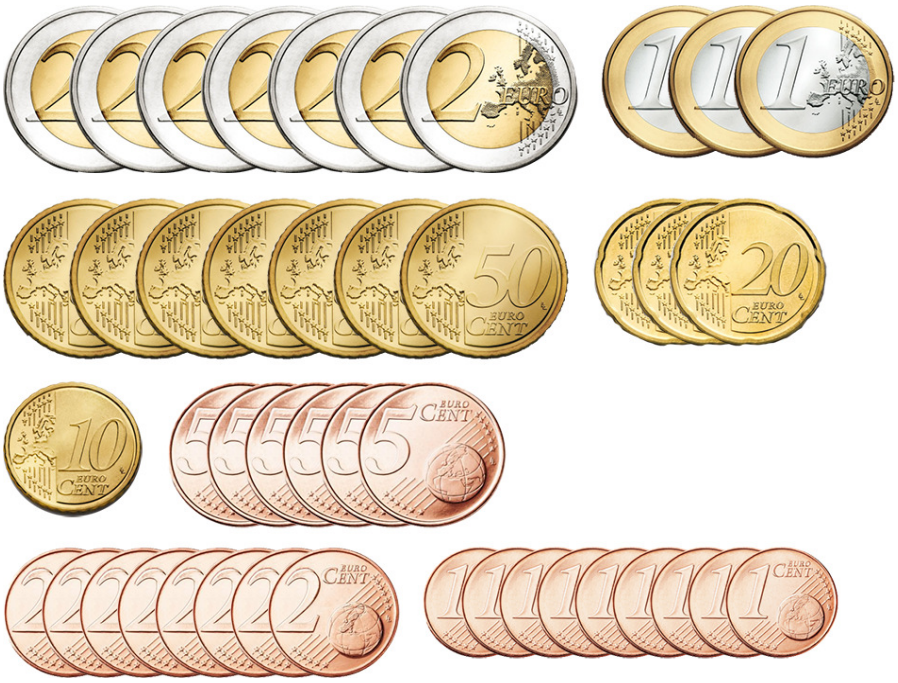

21,75 €

Euro Coin images from the European Central Bank

Counting Coins (C)

What is the value of each group of coins?

1.

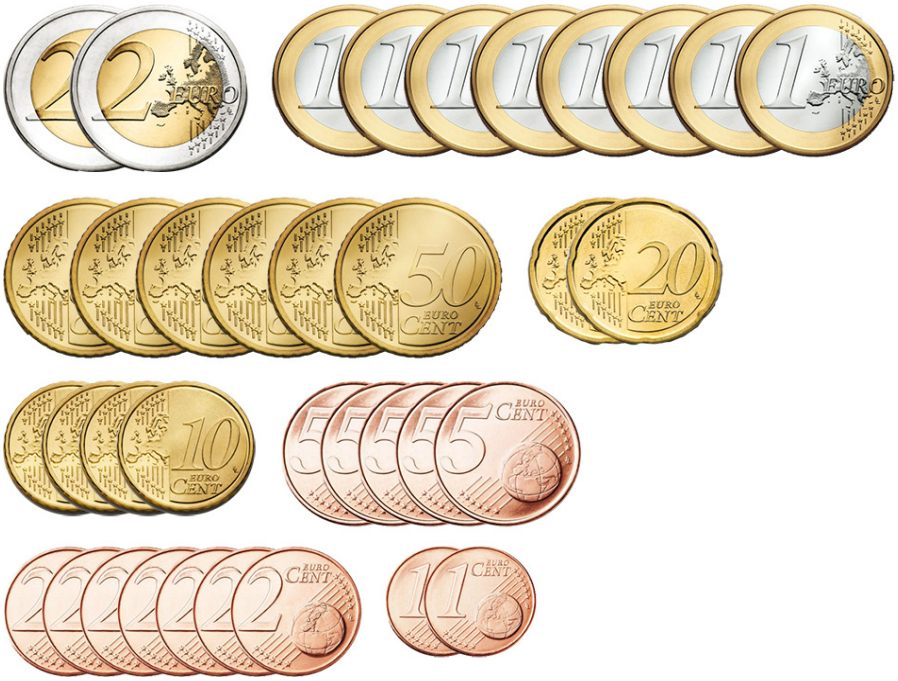

_____€

2.

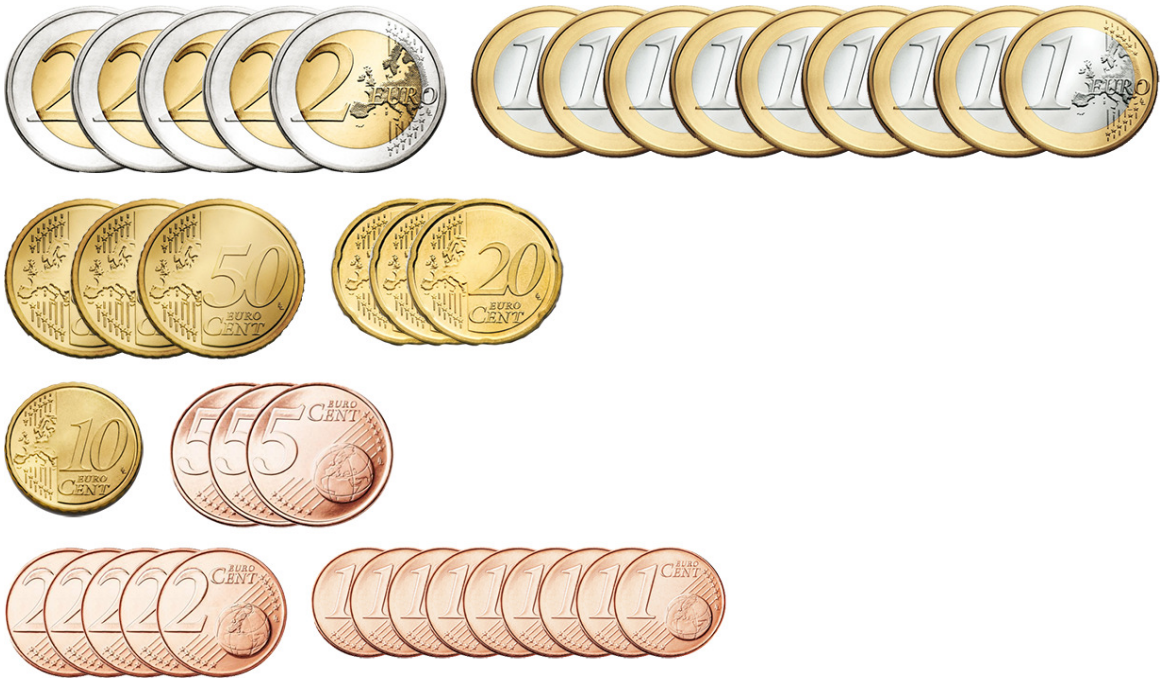

_____€

Euro Coin images from the European Central Bank

Counting Coins (C) Answers

What is the value of each group of coins?

1.

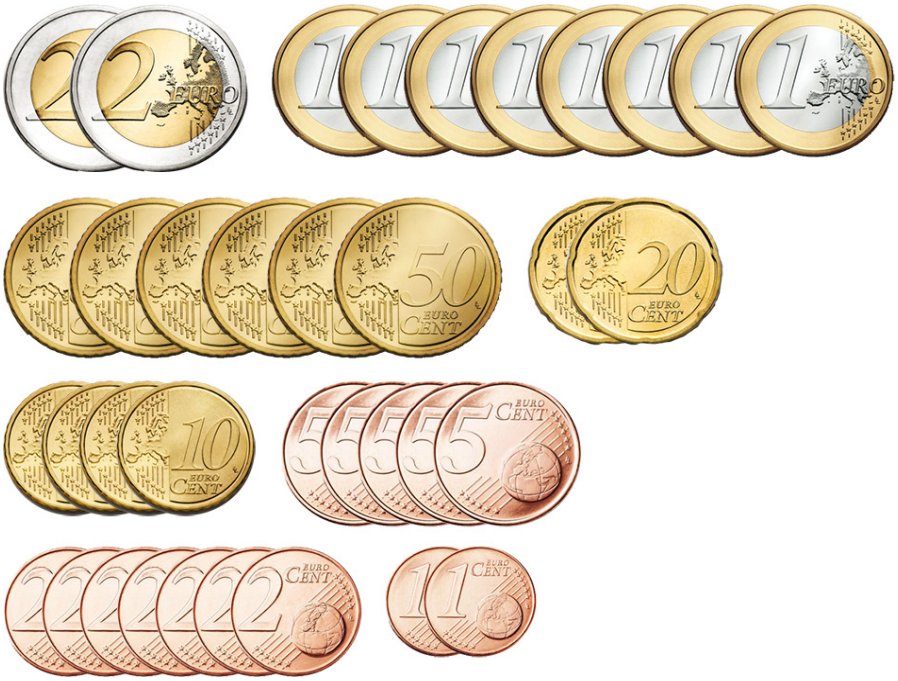

16,21 €

2.

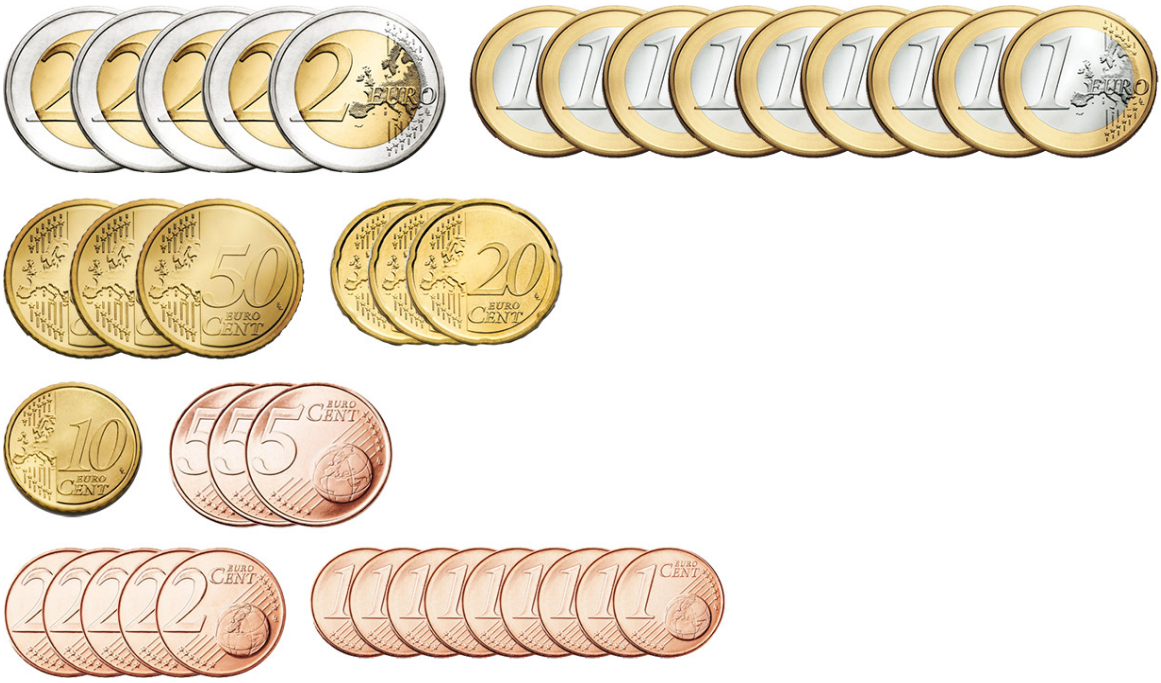

21,54 €

Euro Coin images from the European Central Bank

Counting Coins (D)

What is the value of each group of coins?

1.

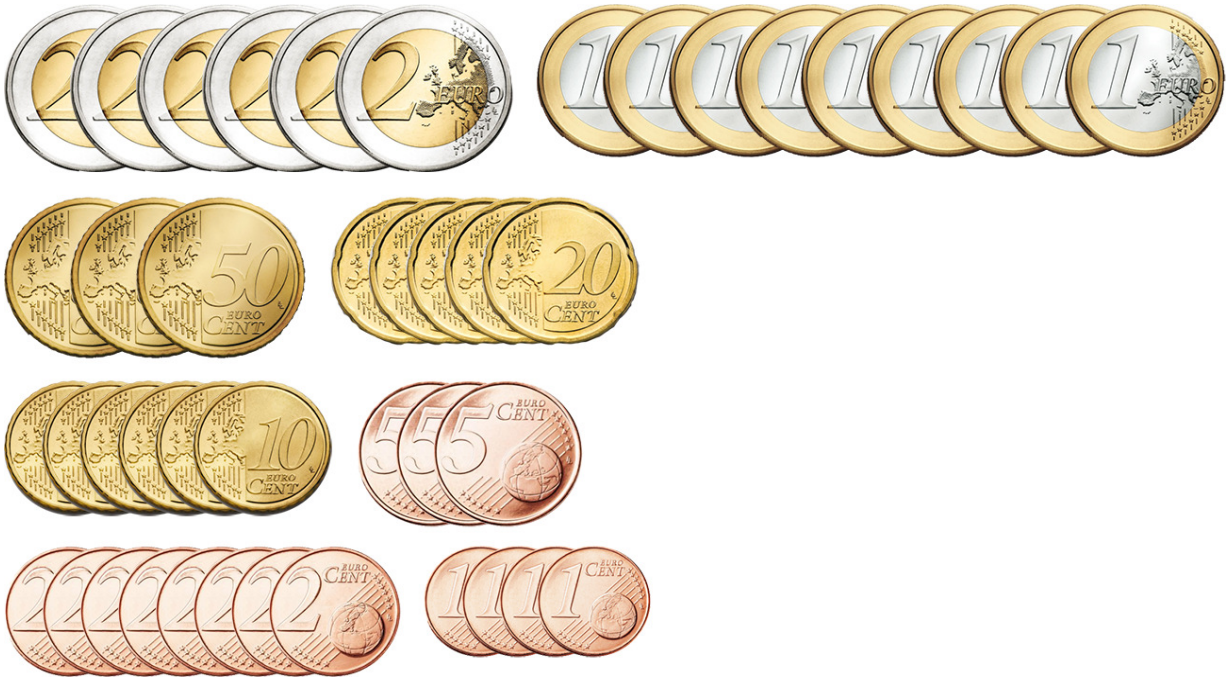

_____€

2.

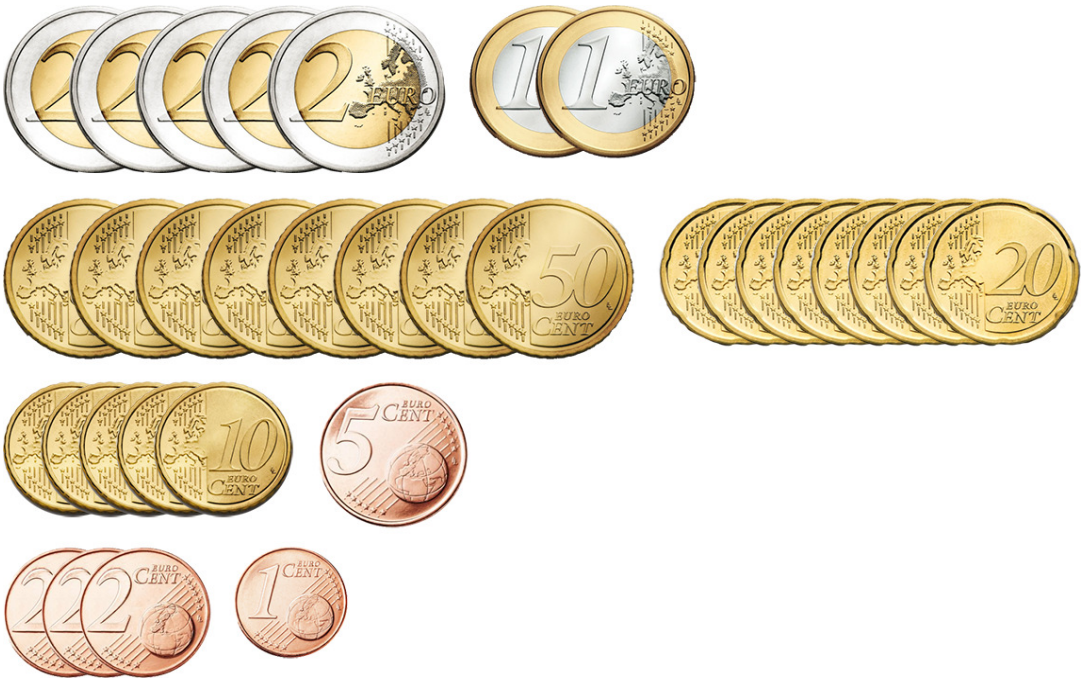

_____€

Euro Coin images from the European Central Bank

Counting Coins (D) Answers

What is the value of each group of coins?

1.

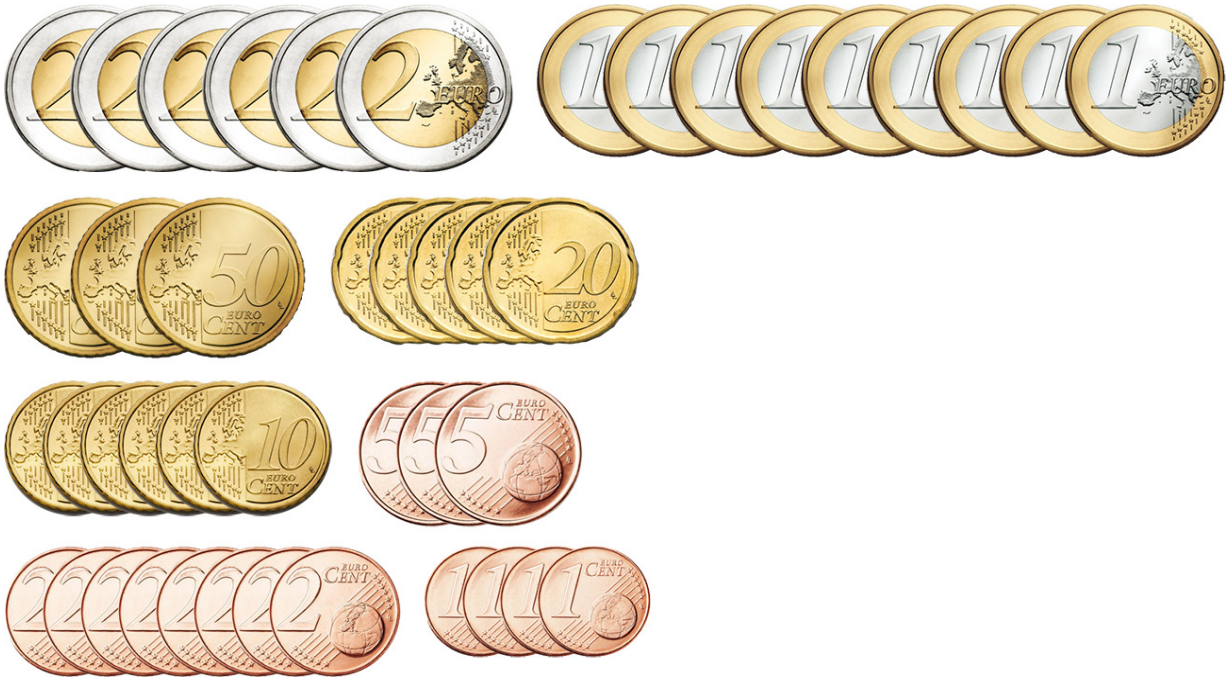

24,45 €

2.

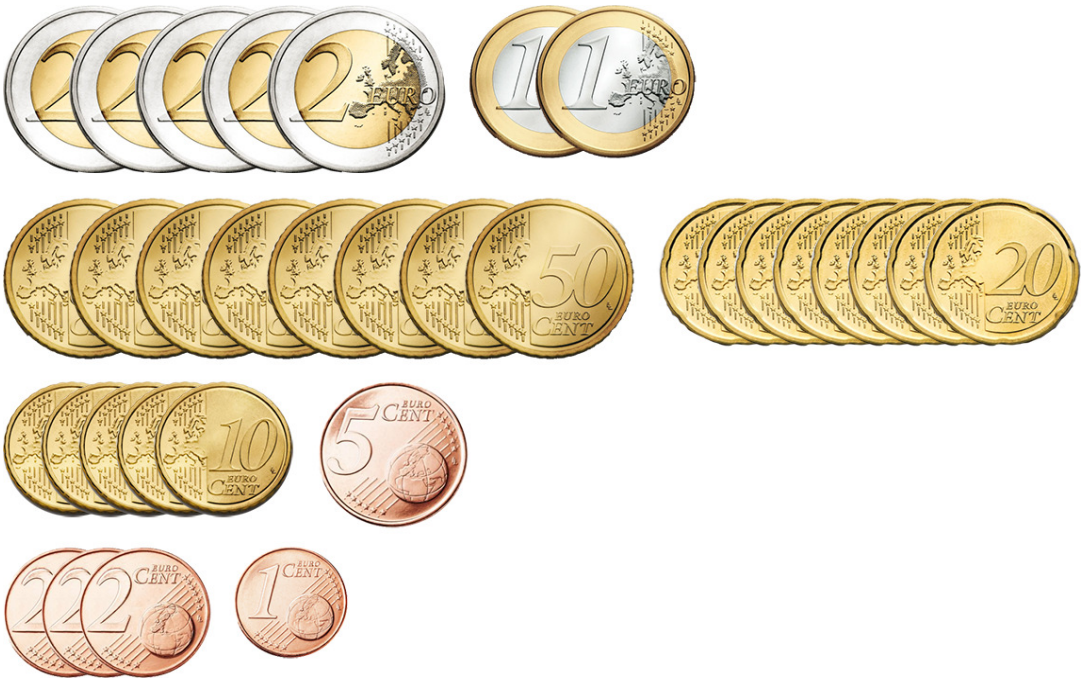

18,22 €

Euro Coin images from the European Central Bank

Counting Coins (E)

What is the value of each group of coins?

1.

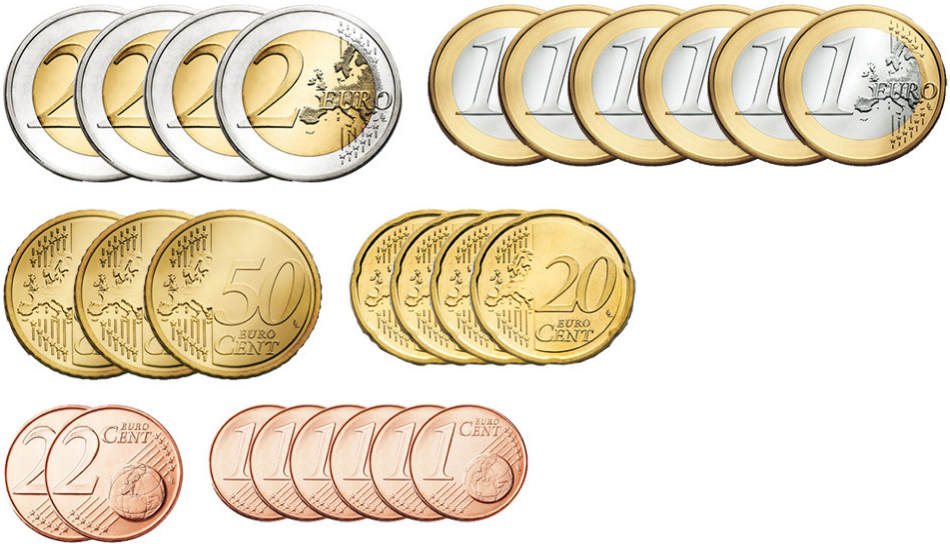

_____€

2.

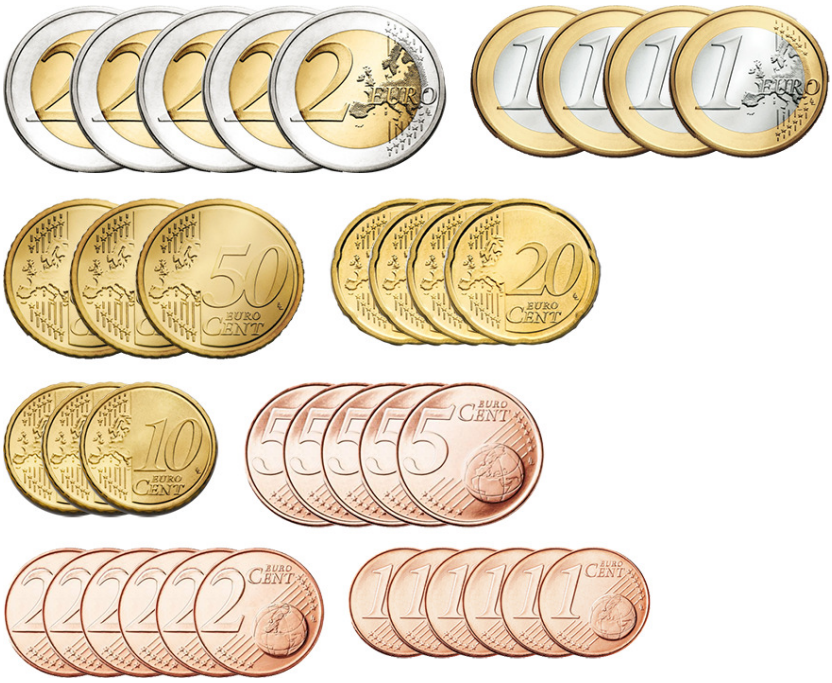

_____€

Euro Coin images from the European Central Bank

Counting Coins (E) Answers

What is the value of each group of coins?

1.

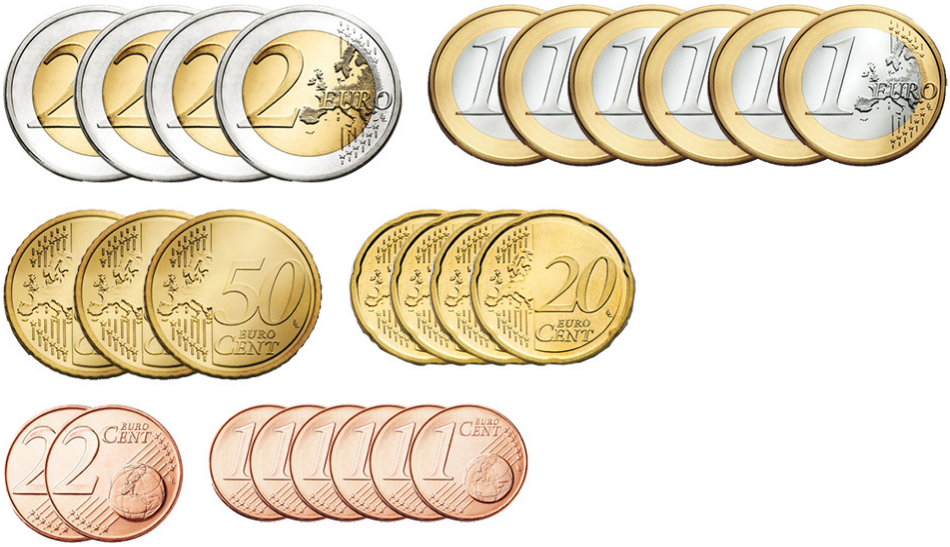

16,40 €

2.

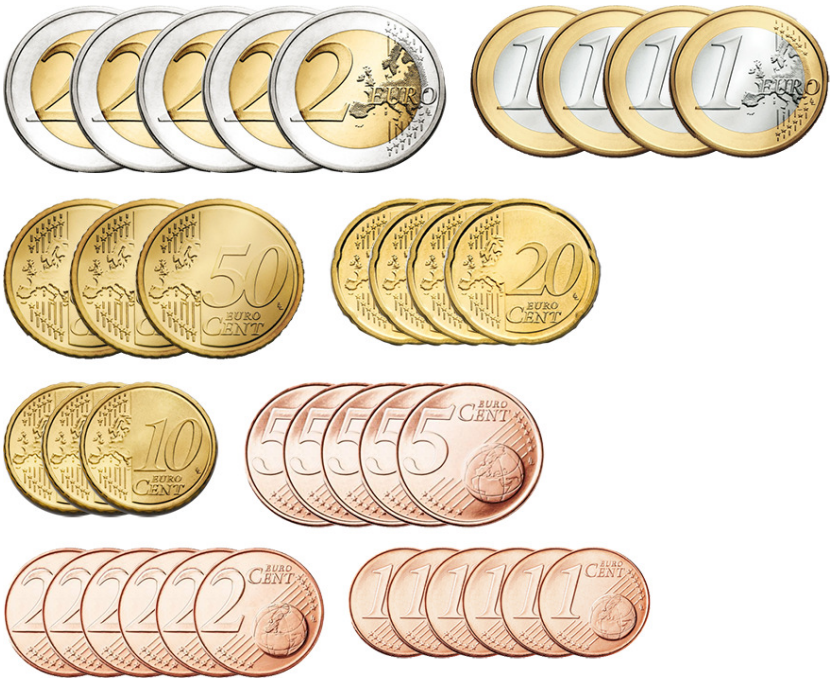

17,03 €

Euro Coin images from the European Central Bank

Counting Coins (F)

What is the value of each group of coins?

1.

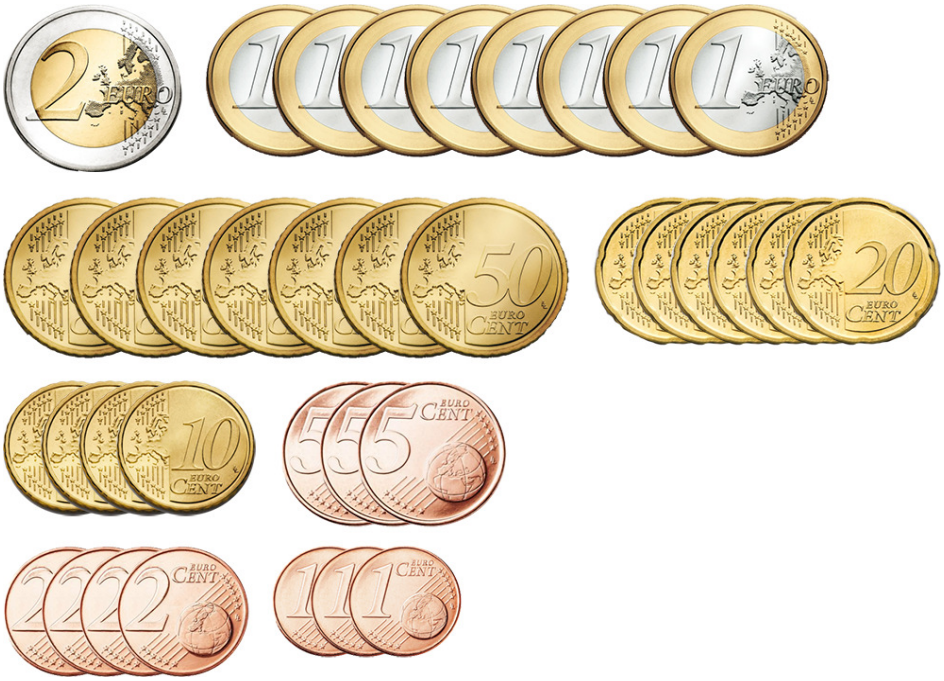

_____€

2.

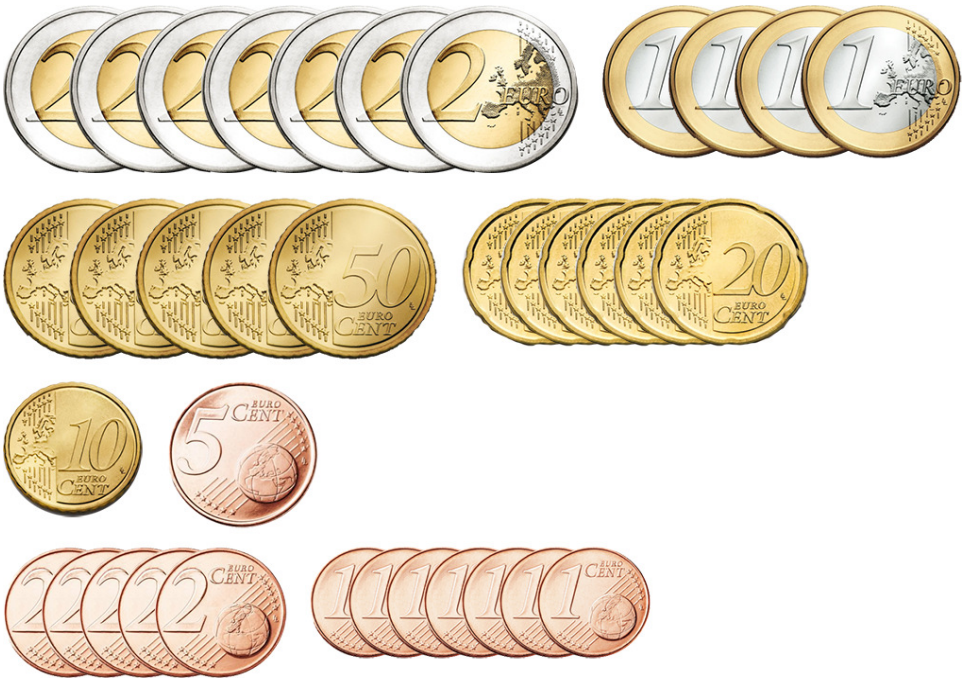

_____€

Euro Coin images from the European Central Bank

Counting Coins (F) Answers

What is the value of each group of coins?

1.

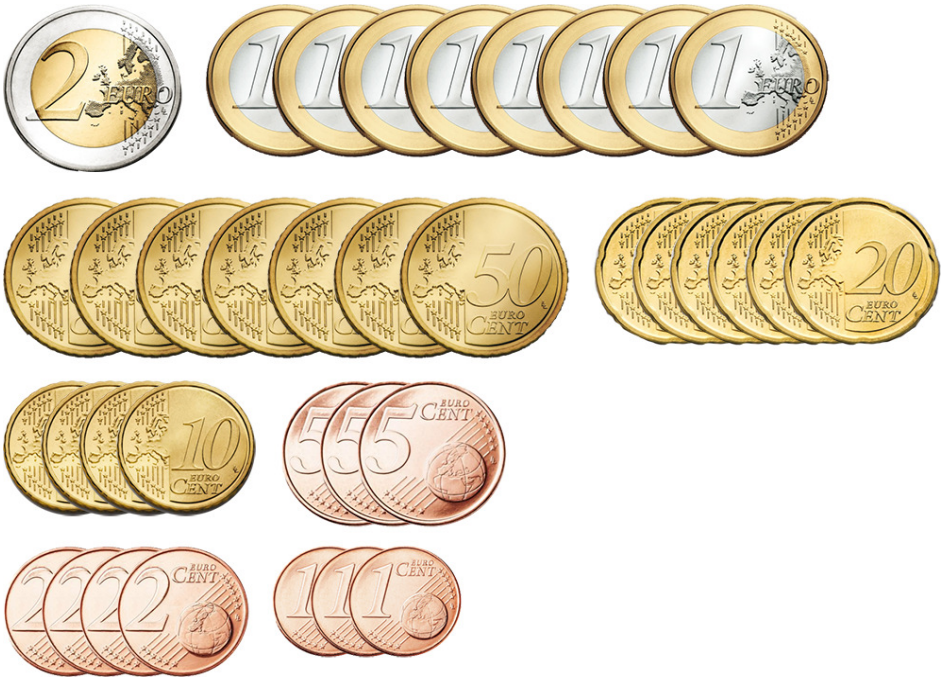

15,36 €

2.

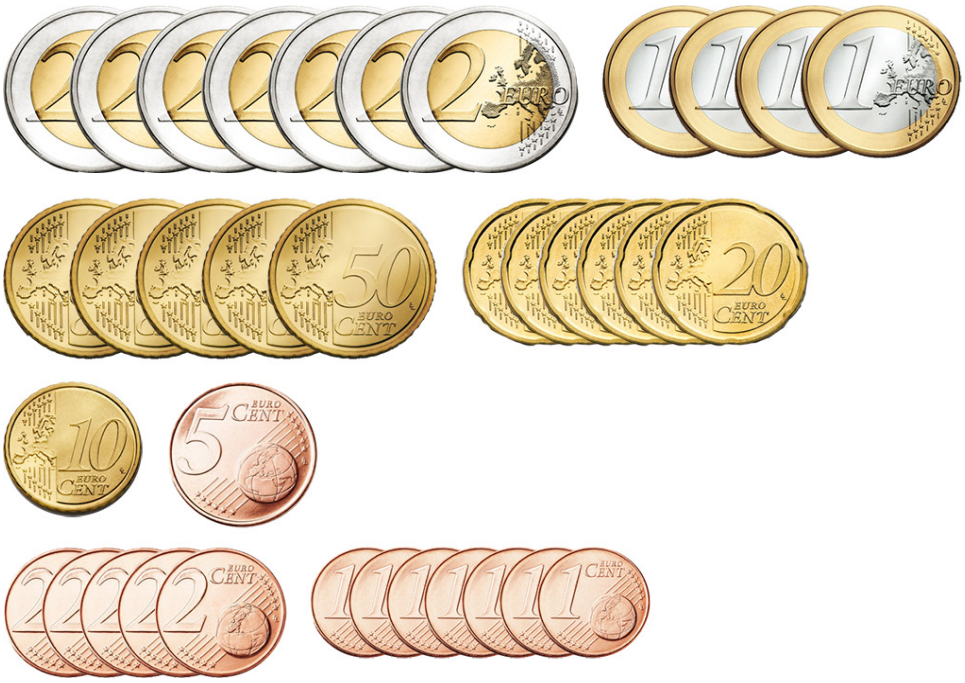

22,02 €

Euro Coin images from the European Central Bank

Counting Coins (G)

What is the value of each group of coins?

1.

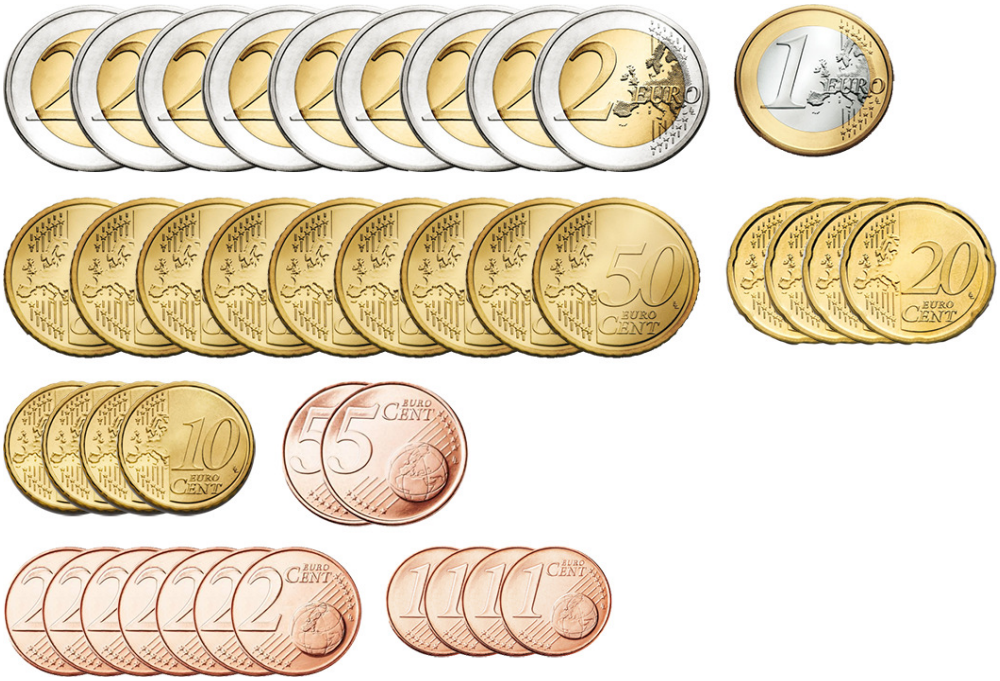

_____€

2.

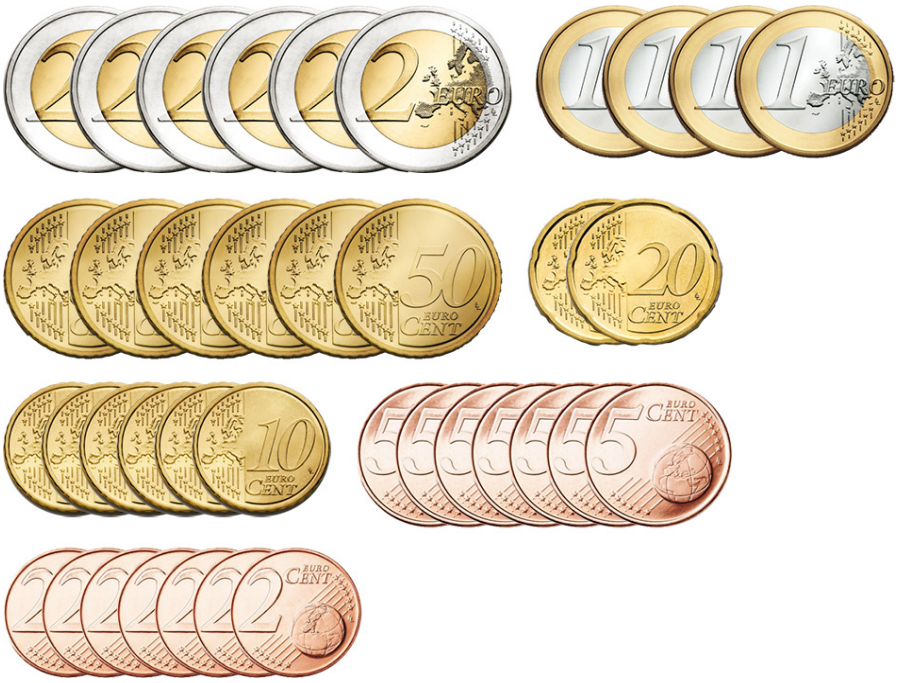

_____€

Euro Coin images from the European Central Bank

Counting Coins (G) Answers

What is the value of each group of coins?

1.

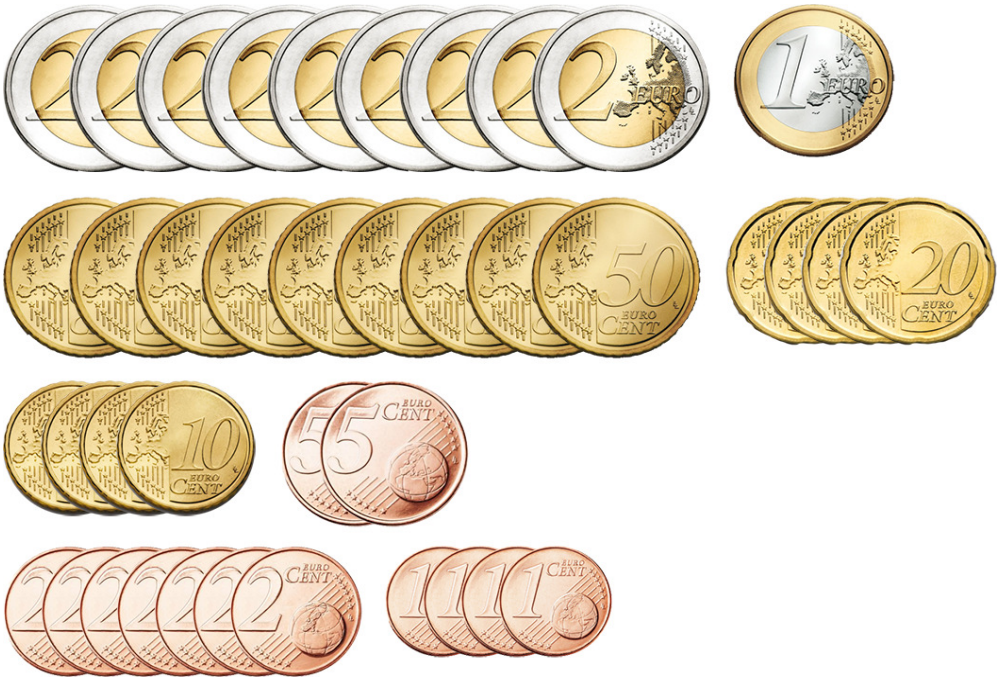

24,98 €

2.

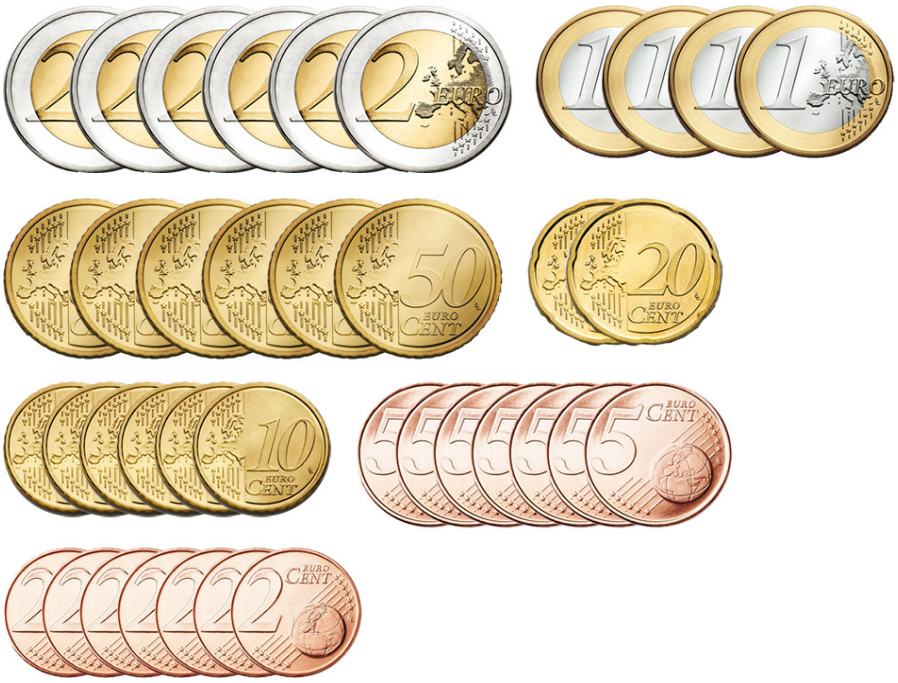

20,49 €

Euro Coin images from the European Central Bank

Counting Coins (H)

What is the value of each group of coins?

1

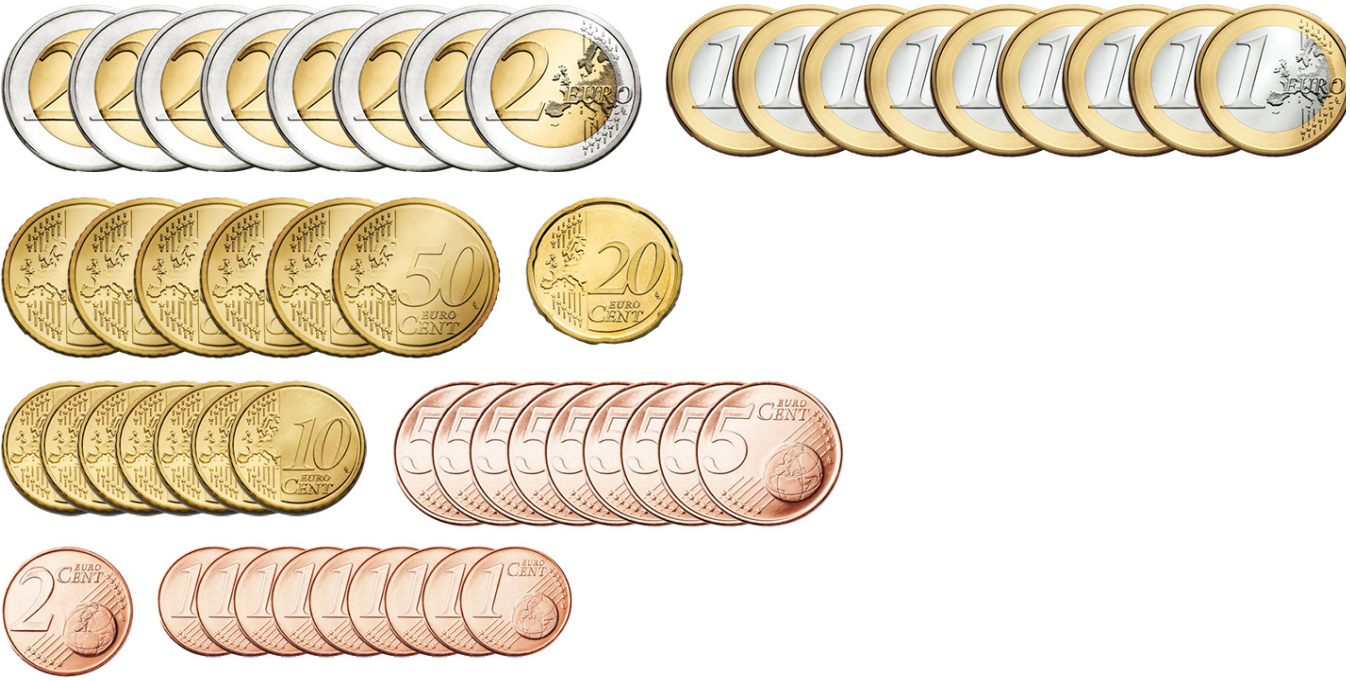

_____€

2.

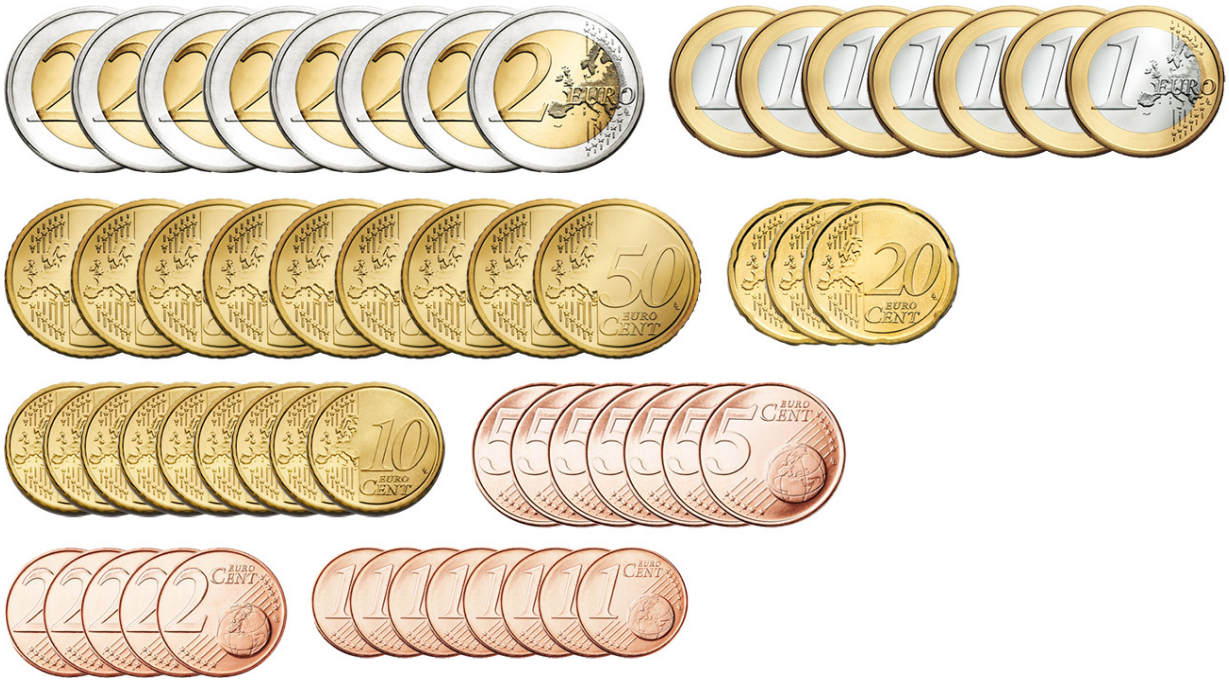

_____€

Euro Coin images from the European Central Bank

Counting Coins (H) Answers

What is the value of each group of coins?

1

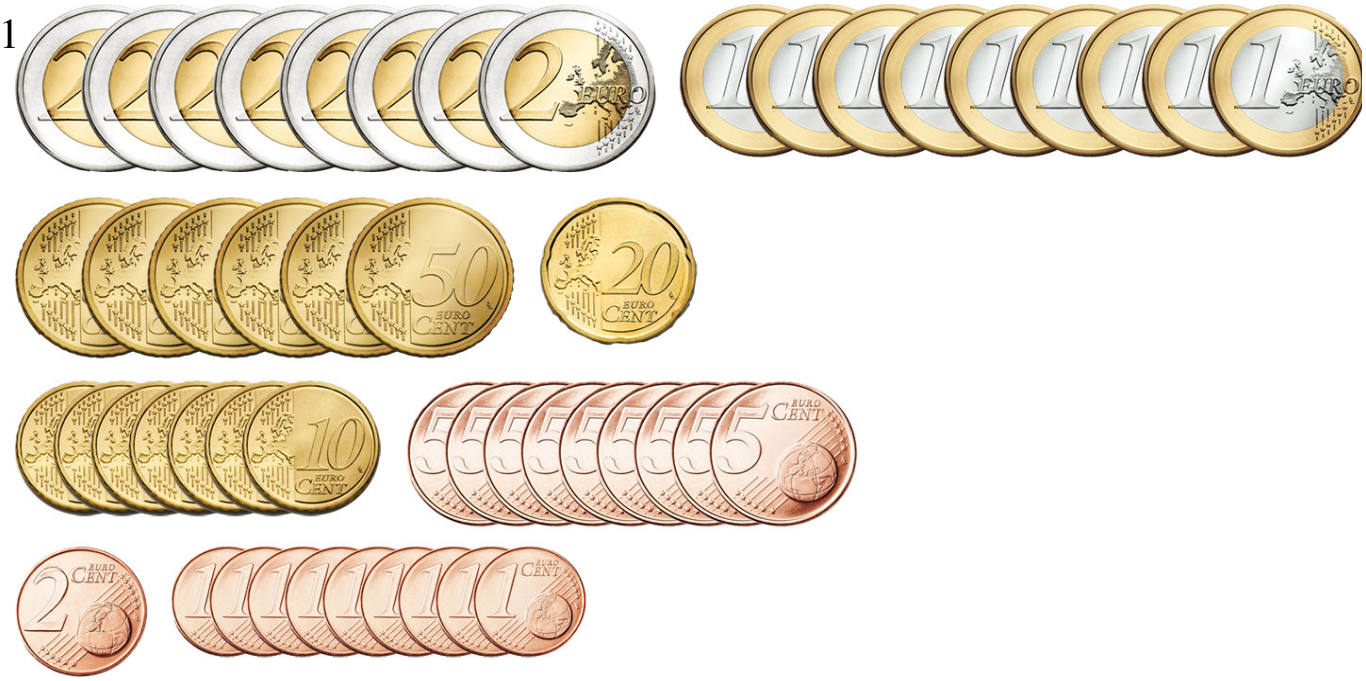

29,46 €

2.

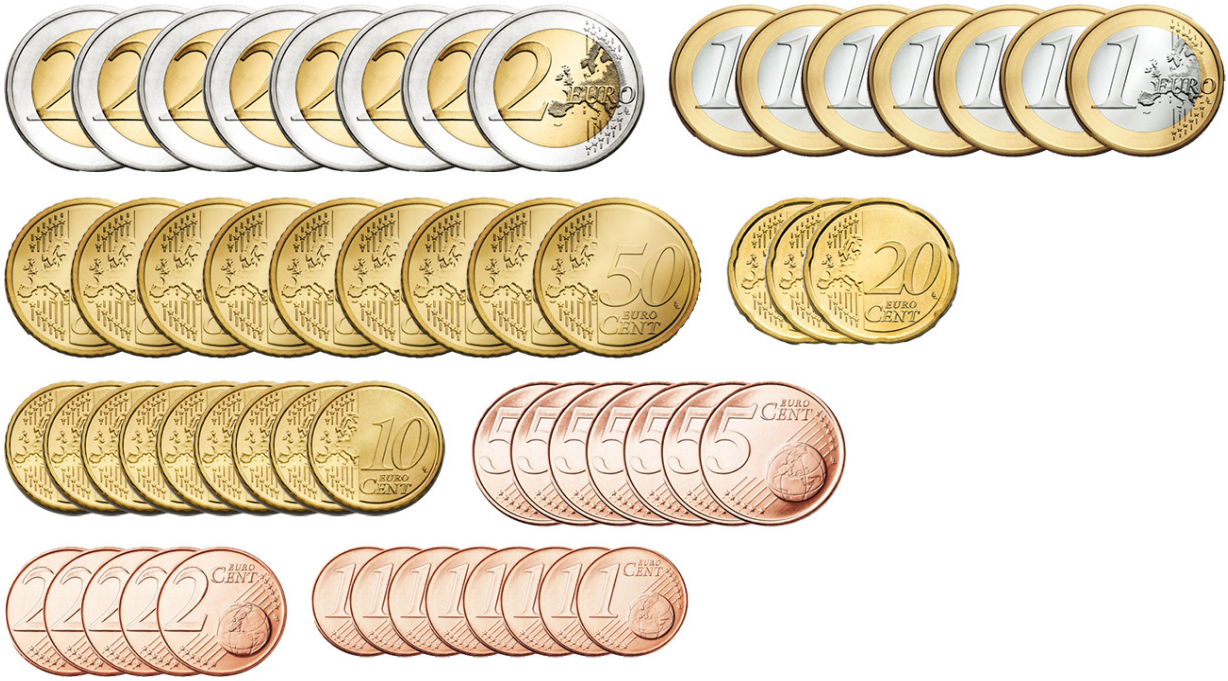

29,53 €

Euro Coin images from the European Central Bank

Counting Coins (I)

What is the value of each group of coins?

1.

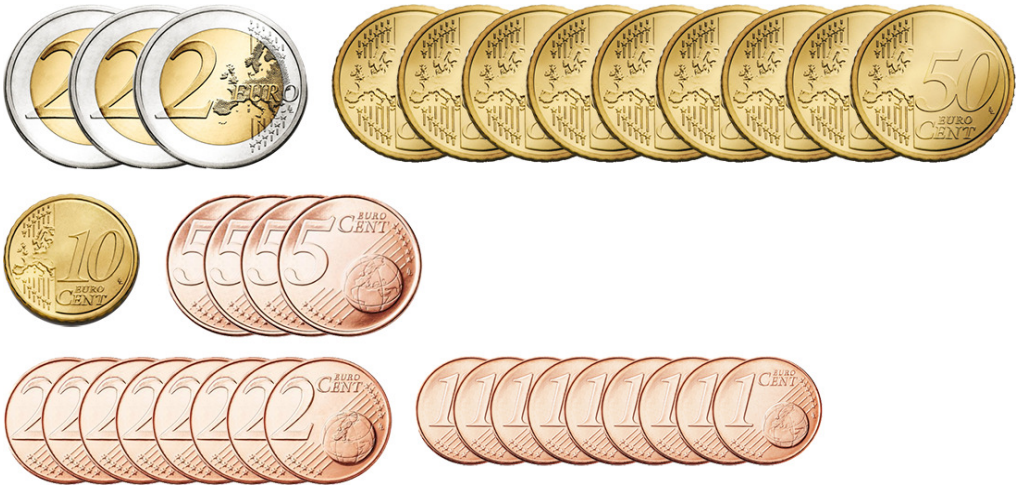

_____€

2.

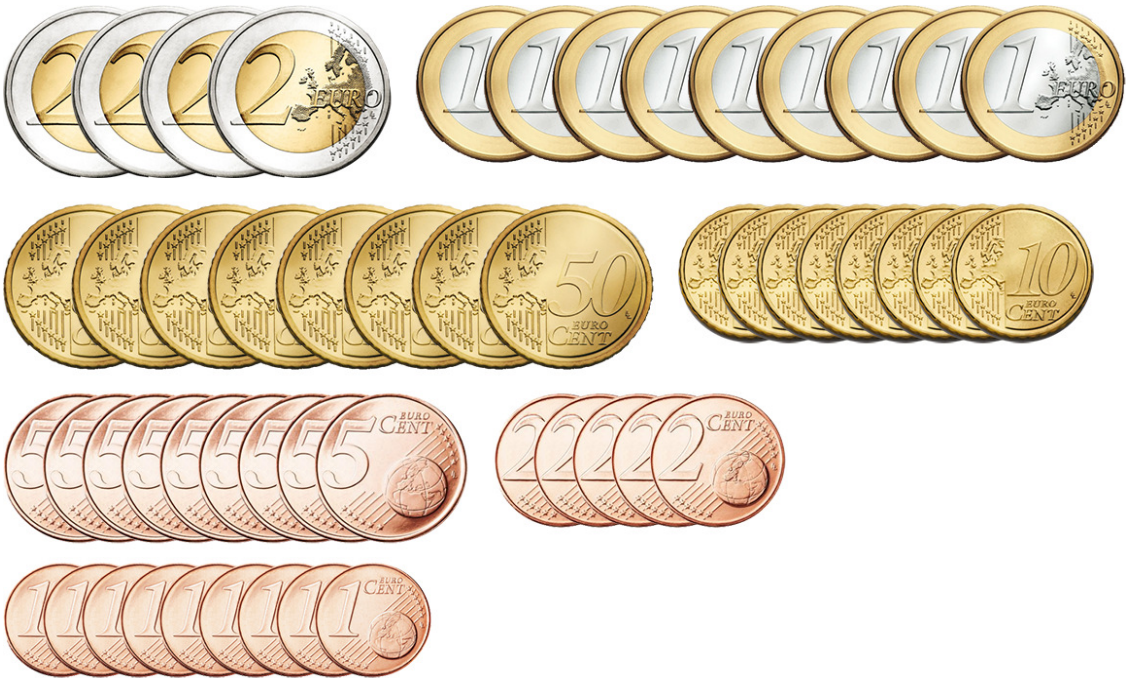

_____€

Euro Coin images from the European Central Bank

Counting Coins (I) Answers

What is the value of each group of coins?

1.

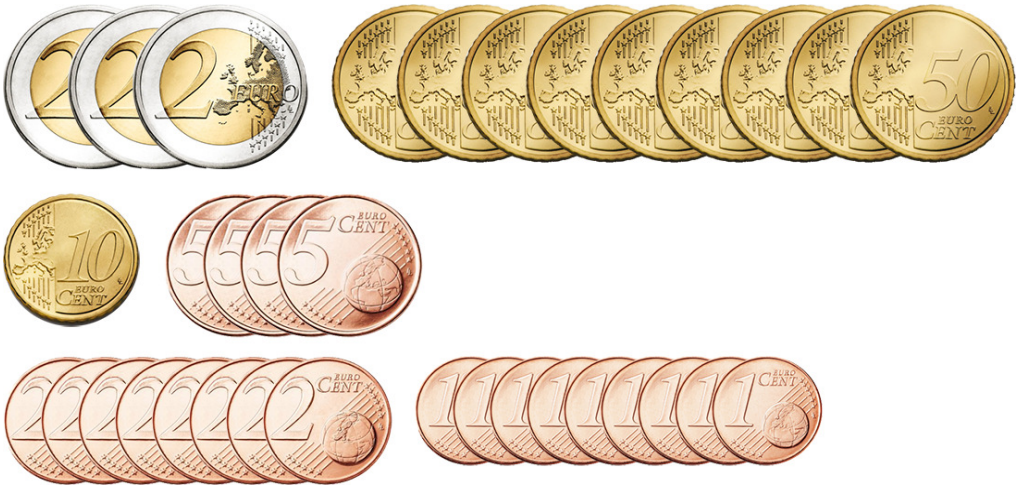

11,05 €

2.

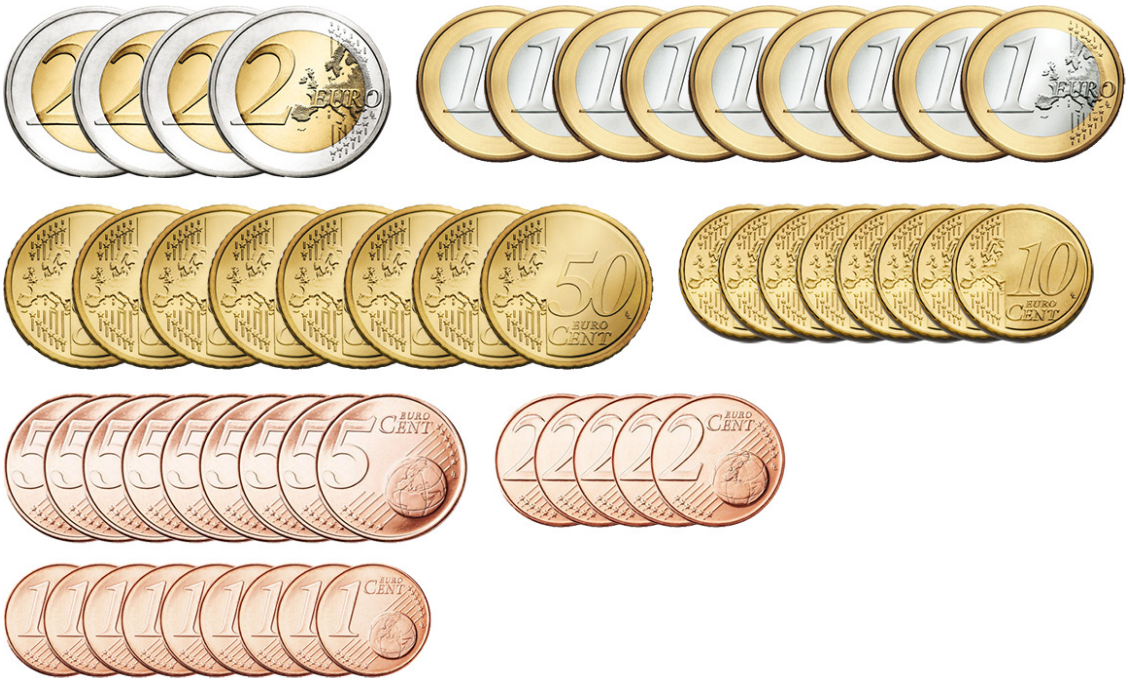

22,44 €

Euro Coin images from the European Central Bank

Counting Coins (J)

What is the value of each group of coins?

1.

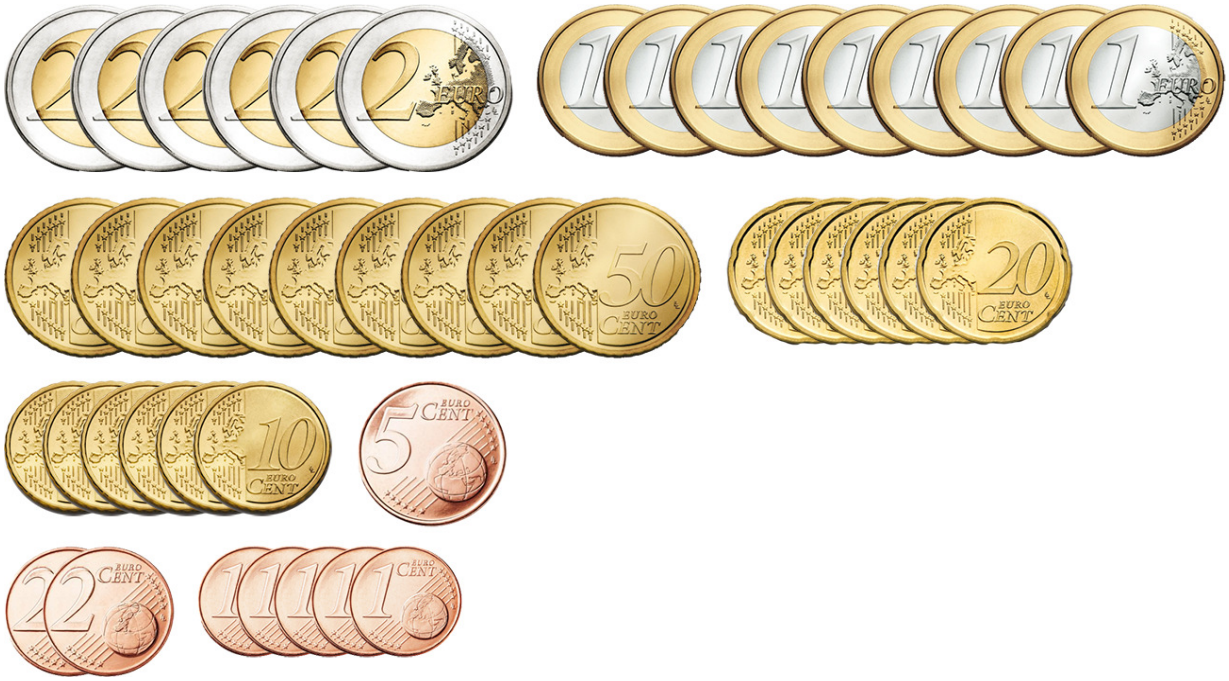

_____€

2.

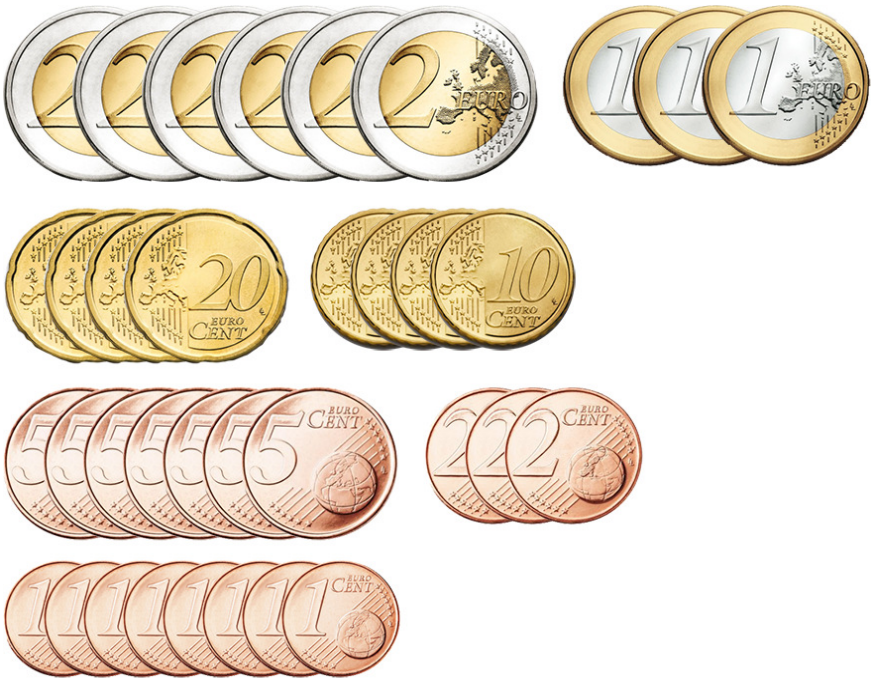

_____€

Euro Coin images from the European Central Bank

Counting Coins (J) Answers

What is the value of each group of coins?

1.

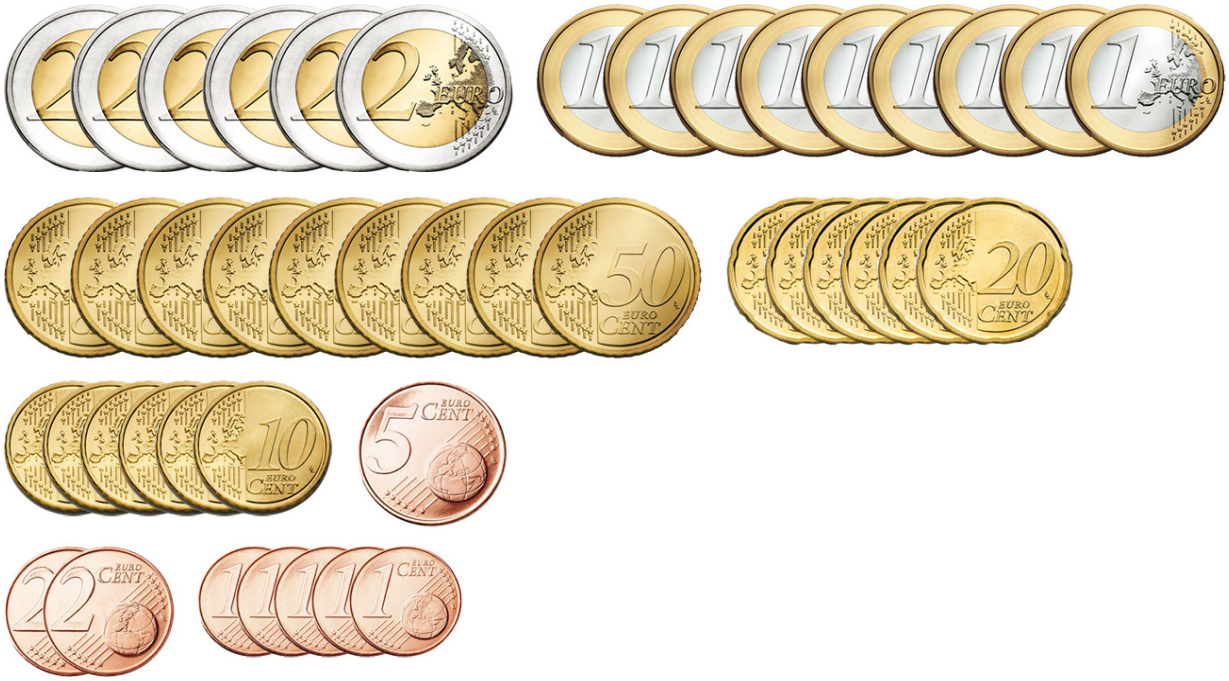

27,44 €

2.

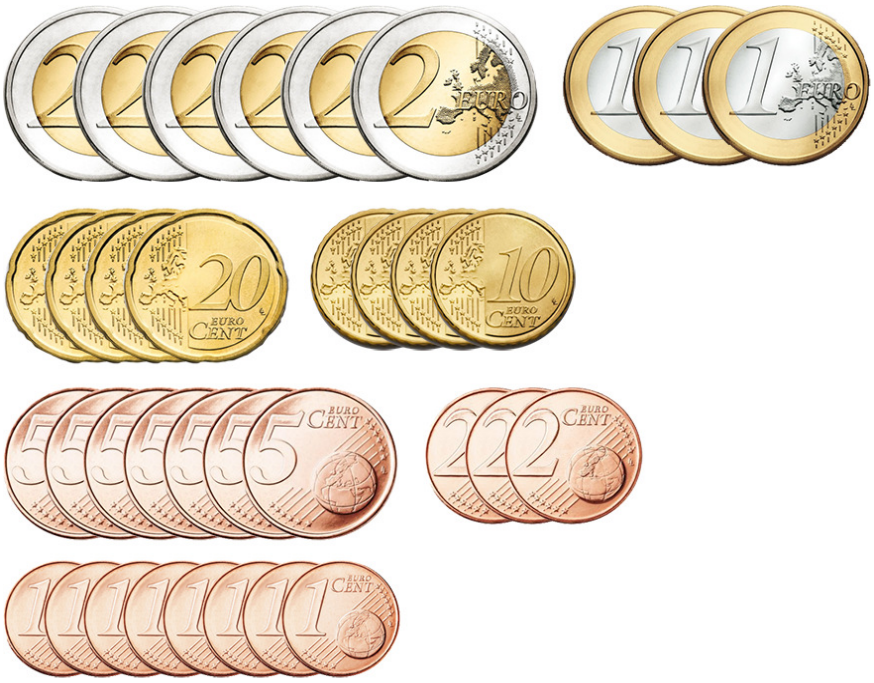

16,69 €

Euro Coin images from the European Central Bank