# Counting Australian Coins (E)

What is the value of each set of coins?

1.

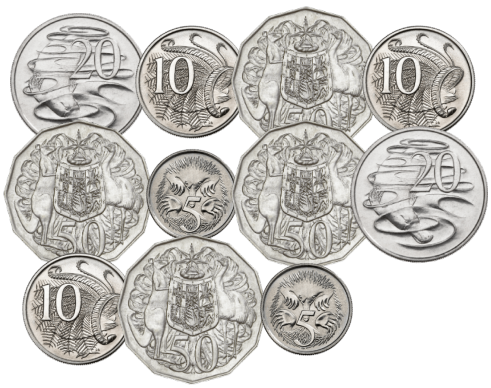

$ _____

2.

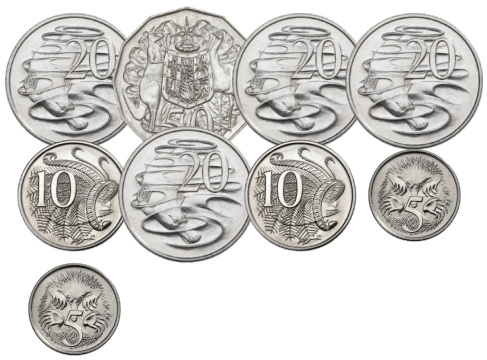

$ _____

3.

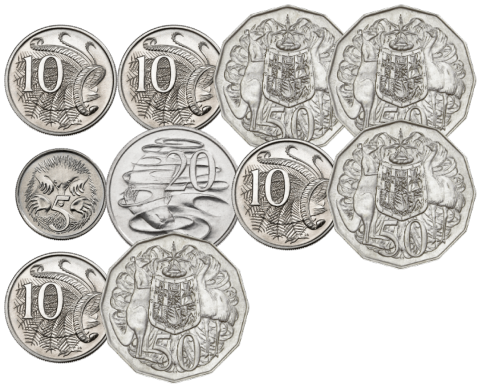

$ _____

4.

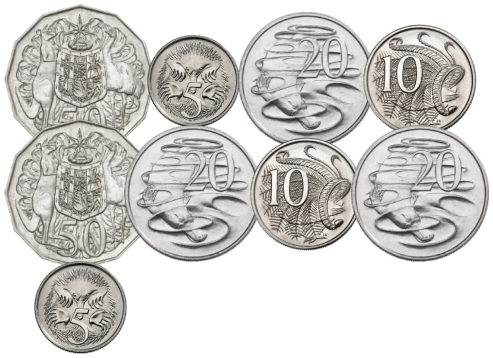

$ _____

5.

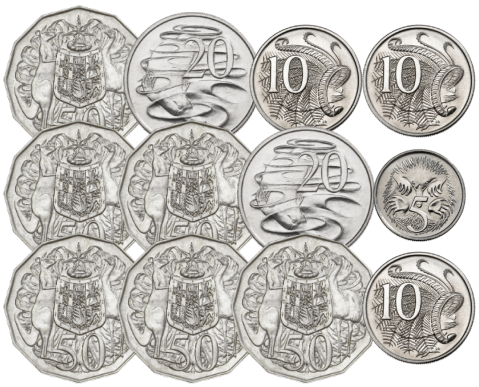

$ _____

6.

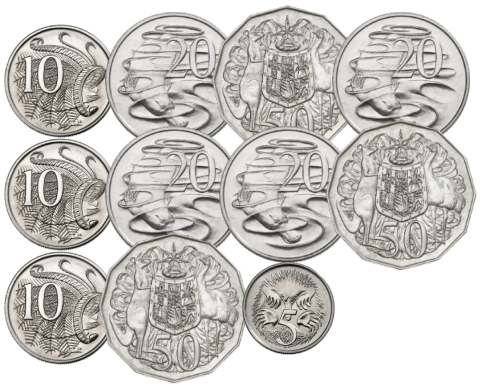

$ _____

Permission to use Australian currency coin designs was obtained from the Royal Australian Mint

# Counting Australian Coins (E) Answers

What is the value of each set of coins?

1.

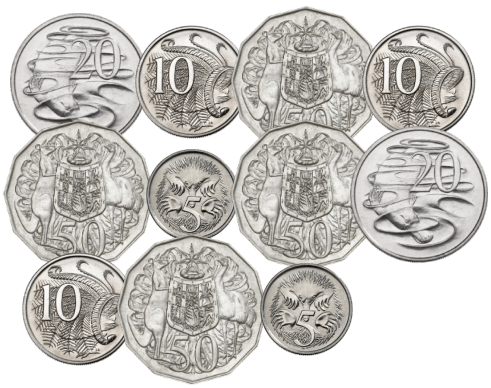

$2.80

2.

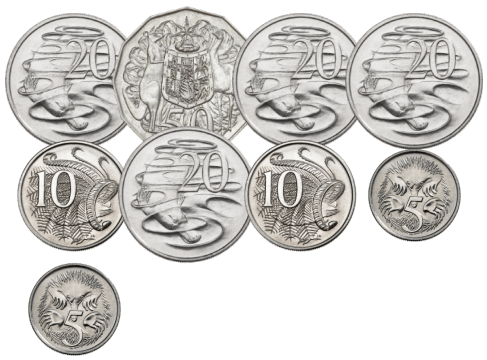

$1.60

3.

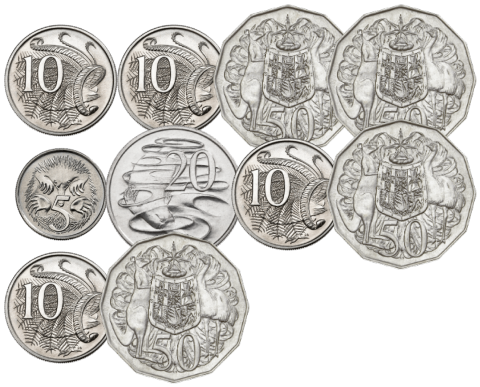

$2.65

4.

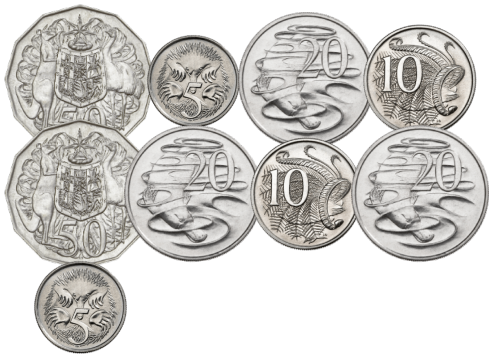

$1.90

5.

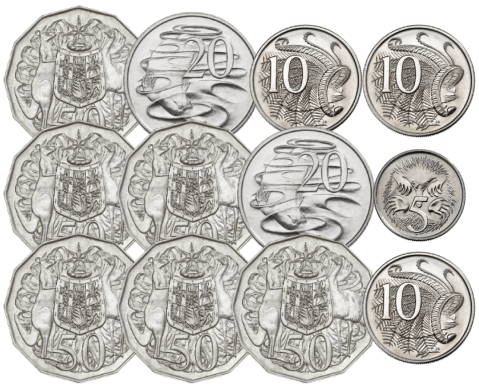

$3.75

6.

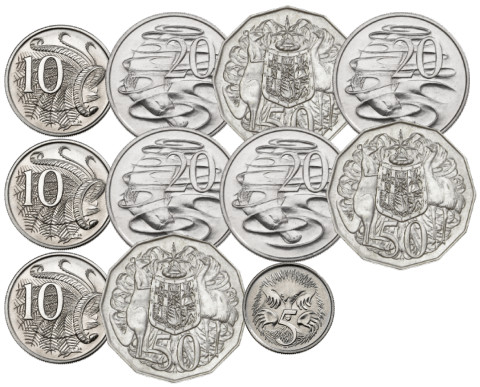

$2.65

Permission to use Australian currency coin designs was obtained from the Royal Australian Mint