Counting Australian Coins (H)

What is the value of each set of coins?

1.

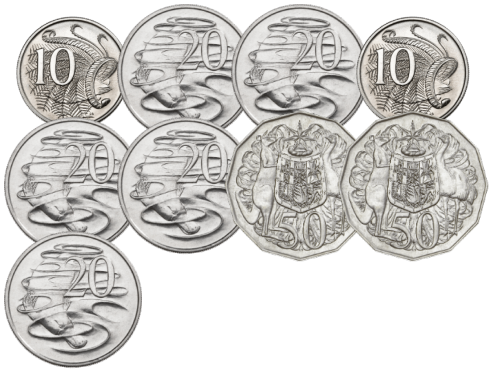

$ _____

2.

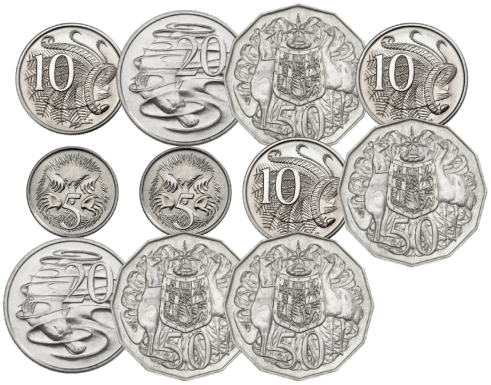

$ _____

3.

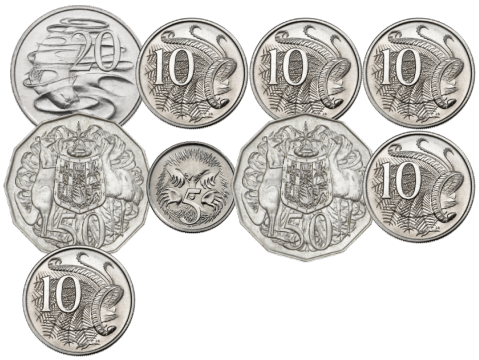

$ _____

4.

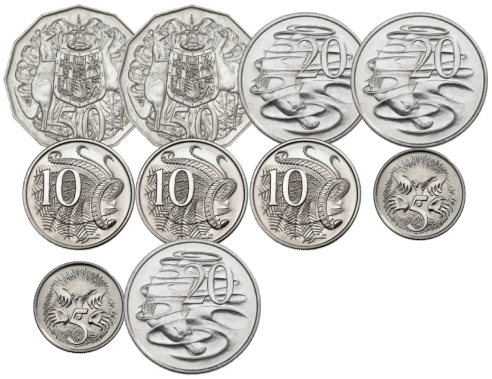

$ _____

5.

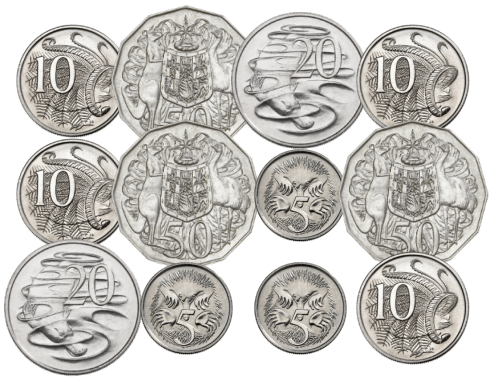

$ _____

6.

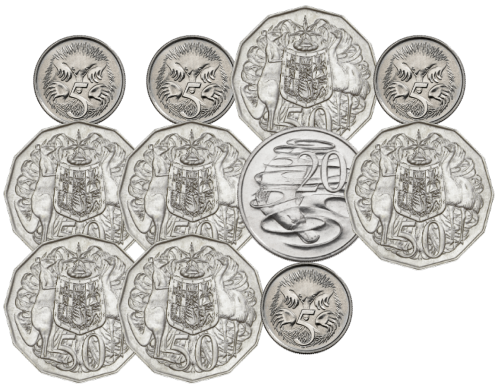

$ _____

Permission to use Australian currency coin designs was obtained from the Royal Australian Mint

Counting Australian Coins (H) Answers

What is the value of each set of coins?

1.

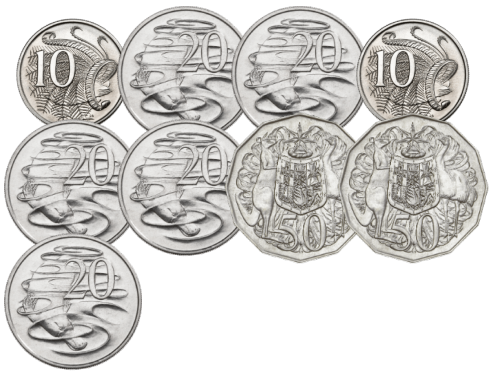

$2.20

2.

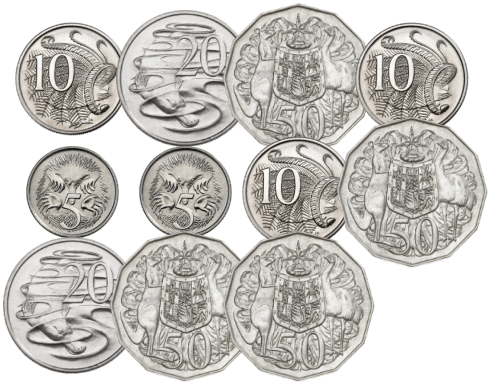

$2.80

3.

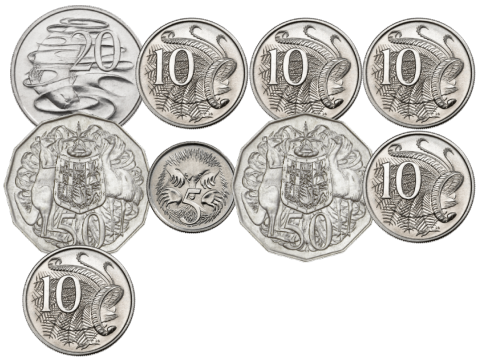

$1.75

4.

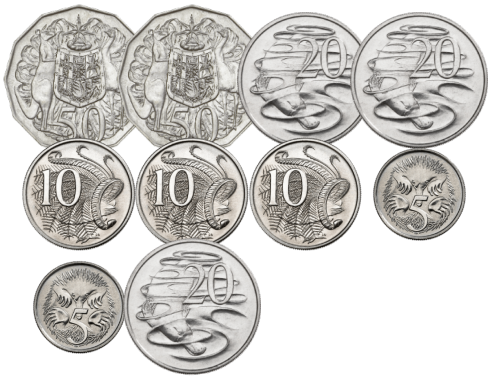

$2.00

5.

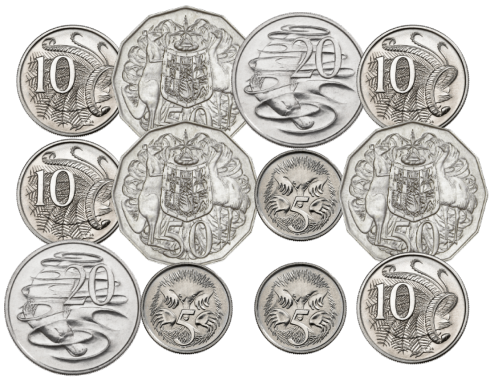

$2.45

6.

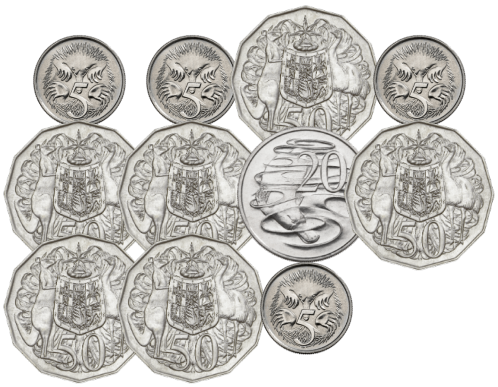

$3.40

Permission to use Australian currency coin designs was obtained from the Royal Australian Mint