Counting Australian Coins (I)

What is the value of each set of coins?

1.

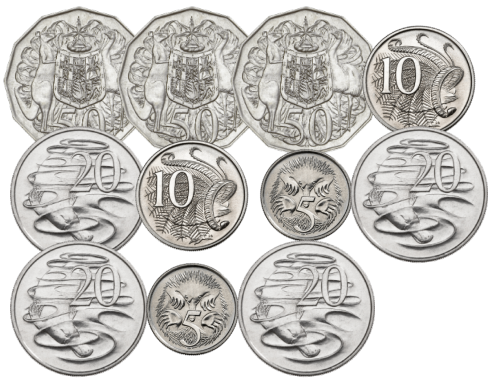

$ _____

2.

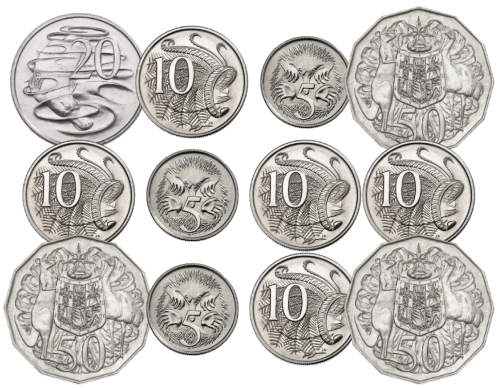

$ _____

3.

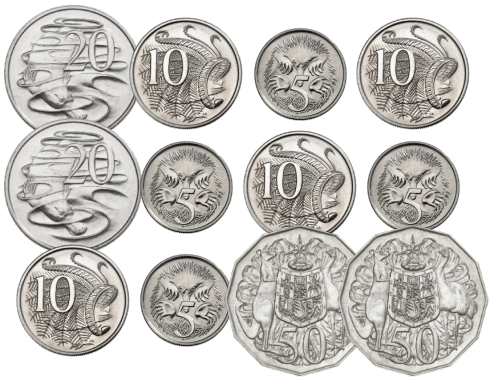

$ _____

4.

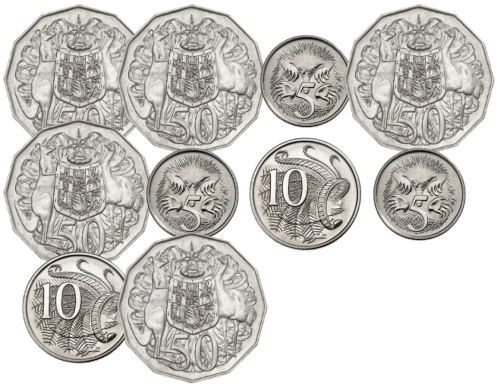

$ _____

5.

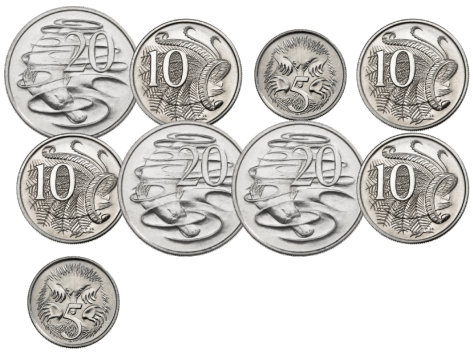

$ _____

6.

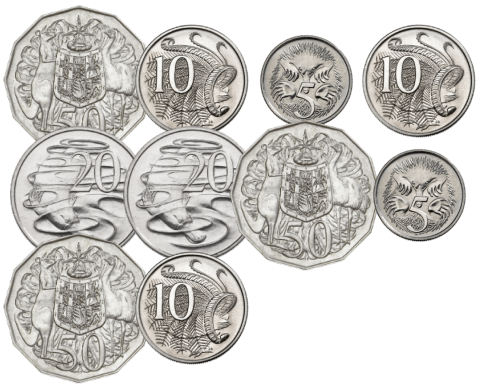

$ _____

Permission to use Australian currency coin designs was obtained from the Royal Australian Mint

Counting Australian Coins (I) Answers

What is the value of each set of coins?

1.

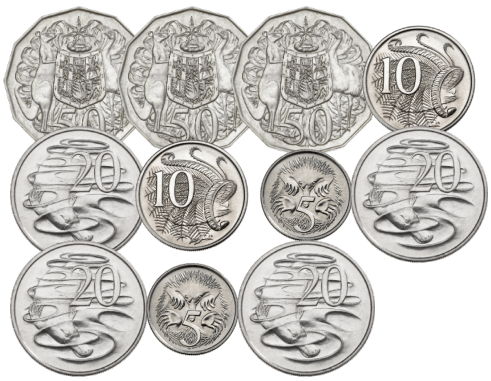

$2.60

2.

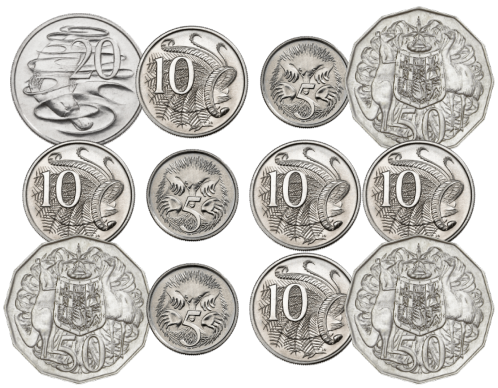

$2.35

3.

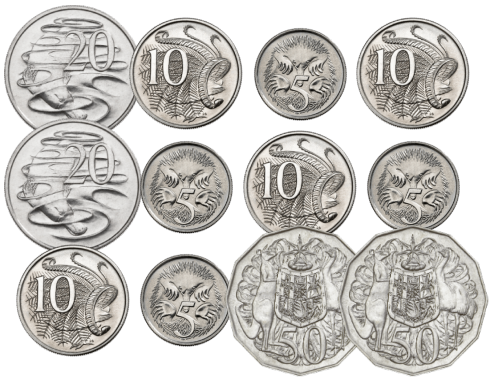

$2.00

4.

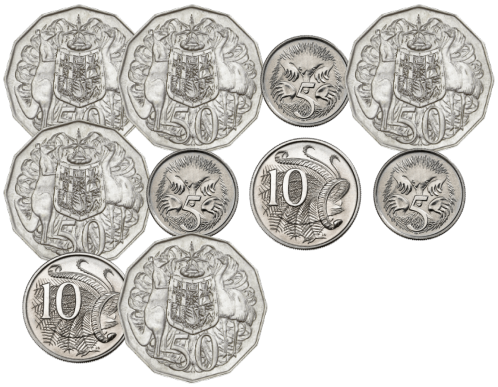

$2.85

5.

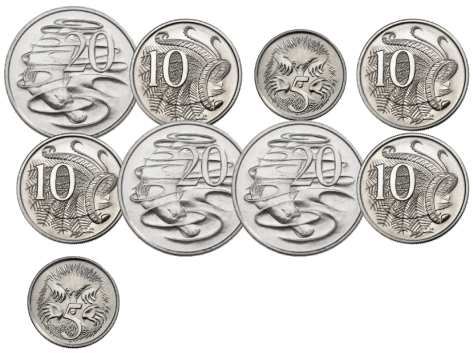

$1.10

6.

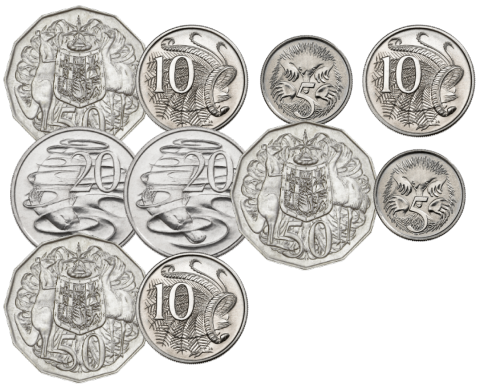

$2.30

Permission to use Australian currency coin designs was obtained from the Royal Australian Mint