Counting Canadian Coins (C)

What is the value of each set of coins?

1.

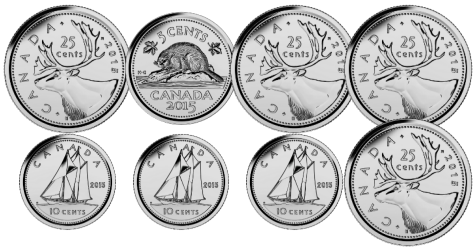

$ _____

2.

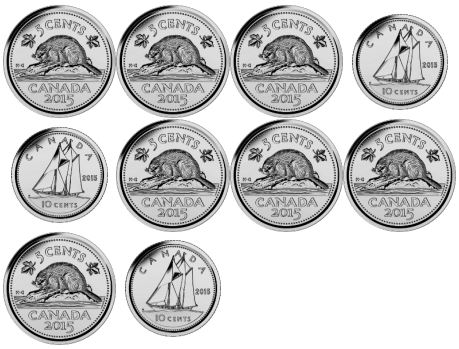

$ _____

3.

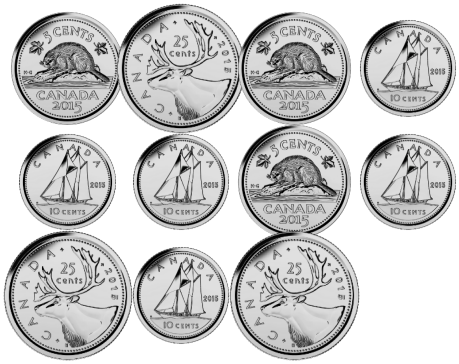

$ _____

4.

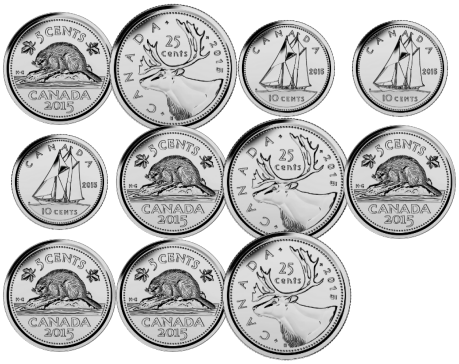

$ _____

5.

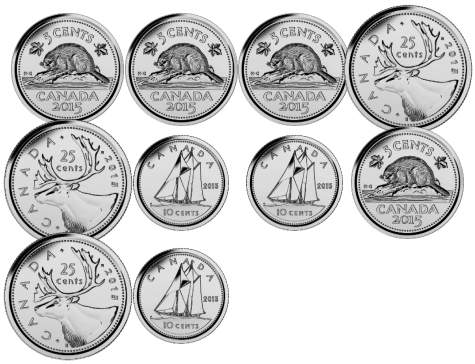

$ _____

6.

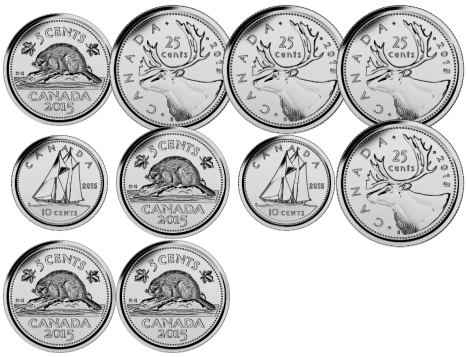

$ _____

Coin Images ©2015 Royal Canadian Mint -- All Rights Reserved

Counting Canadian Coins (C) Answers

What is the value of each set of coins?

1.

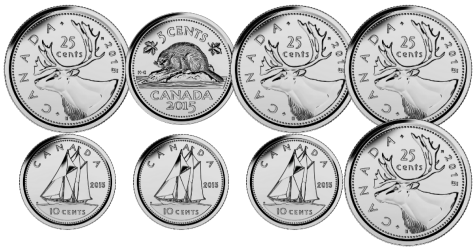

$1.35

2.

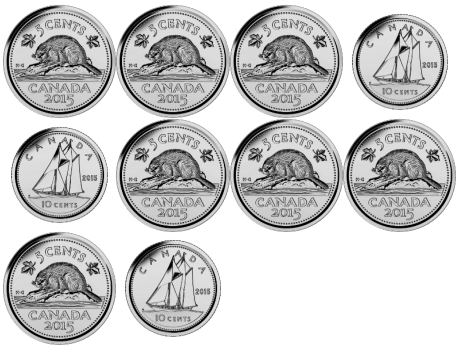

$0.65

3.

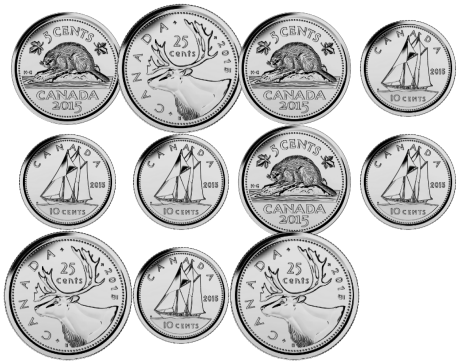

$1.40

4.

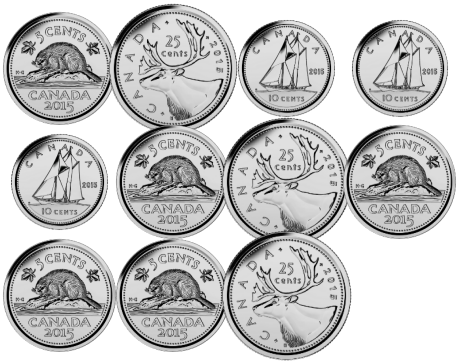

$1.30

5.

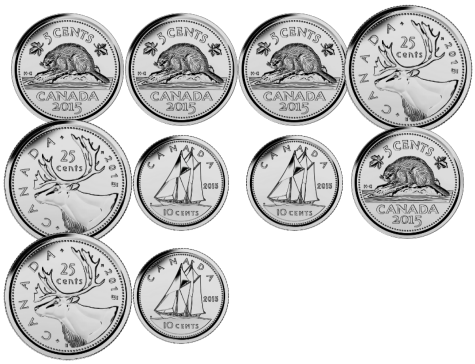

$1.25

6.

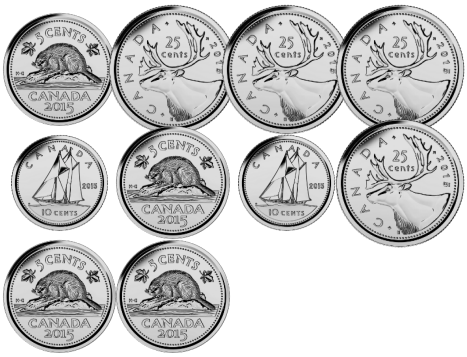

$1.40

Coin Images ©2015 Royal Canadian Mint -- All Rights Reserved