Counting Canadian Coins (F)

What is the value of each set of coins?

1.

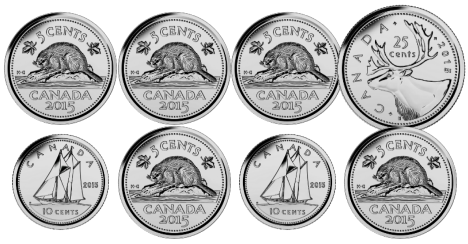

$ _____

2.

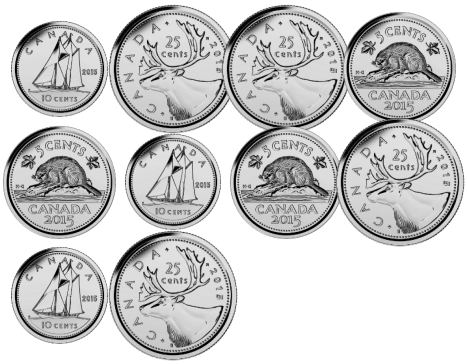

$ _____

3.

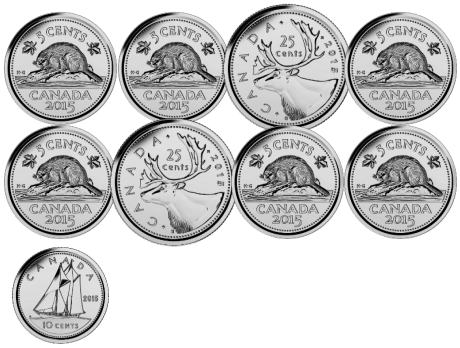

$ _____

4.

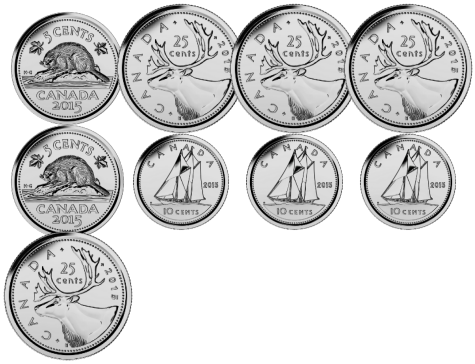

$ _____

5.

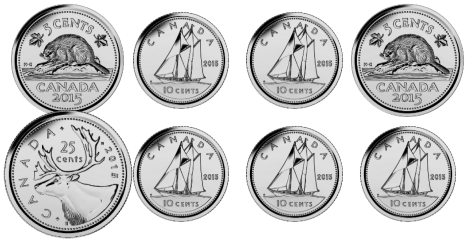

$ _____

6.

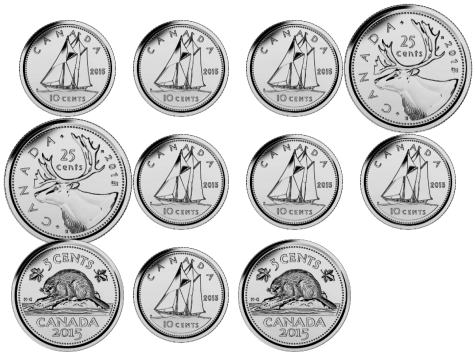

$ _____

Coin Images ©2015 Royal Canadian Mint -- All Rights Reserved

Counting Canadian Coins (F) Answers

What is the value of each set of coins?

1.

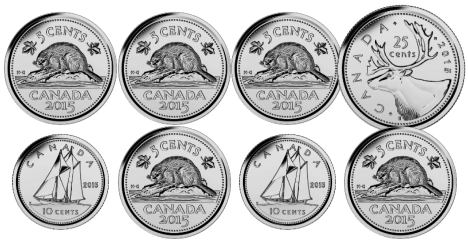

$0.70

2.

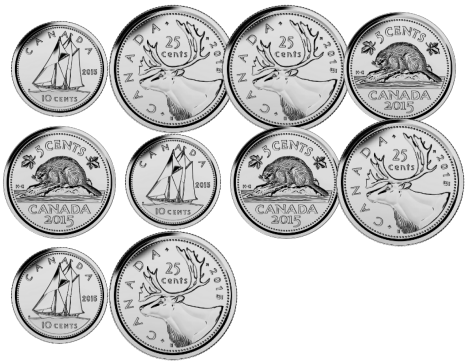

$1.45

3.

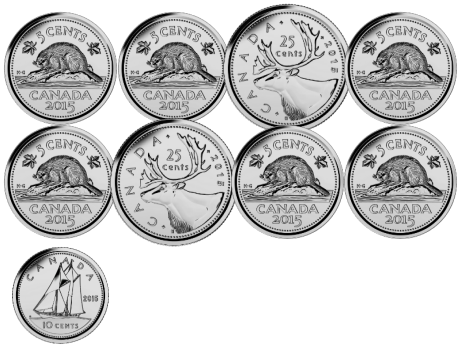

$0.90

4.

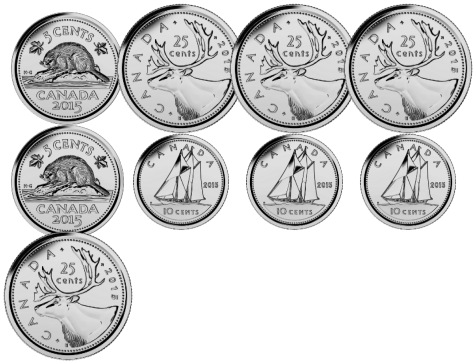

$1.40

5.

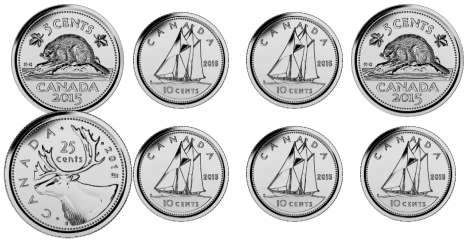

$0.85

6.

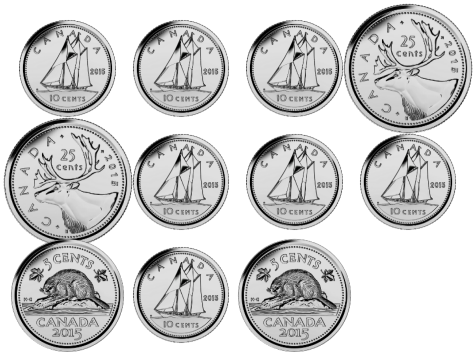

$1.30

Coin Images ©2015 Royal Canadian Mint -- All Rights Reserved