Counting New Zealand Coins (C)

What is the value of each set of coins?

1.

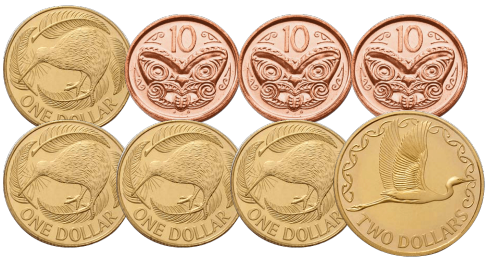

$ _____

2.

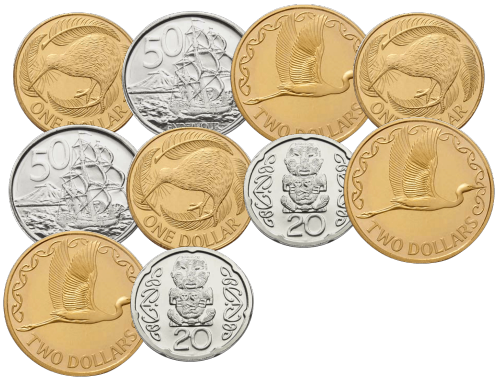

$ _____

3.

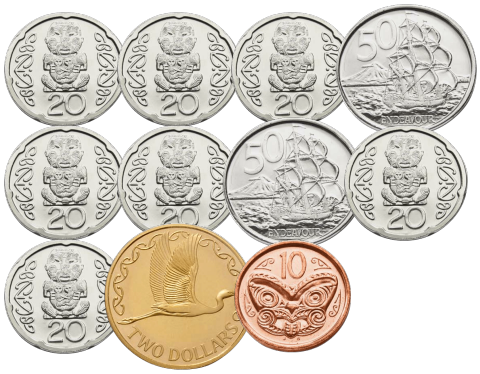

$ _____

4.

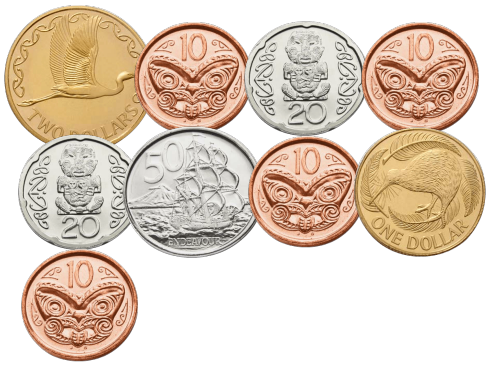

$ _____

5.

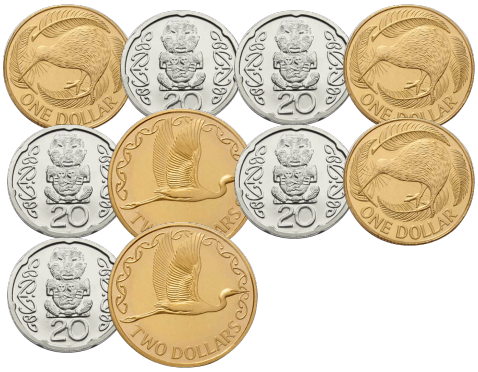

$ _____

6.

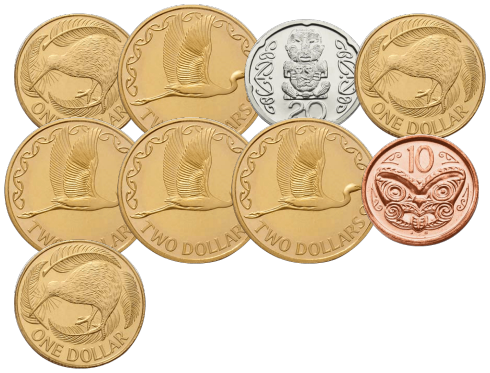

$ _____

New Zealand Coin images from the Reserve Bank of New Zealand

Counting New Zealand Coins (C) Answers

What is the value of each set of coins?

1.

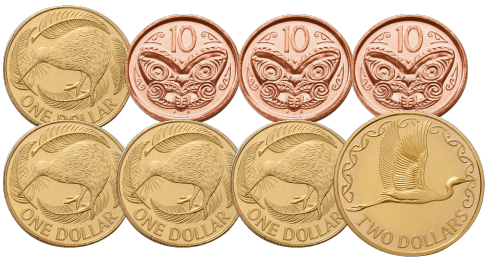

$ 6.30

2.

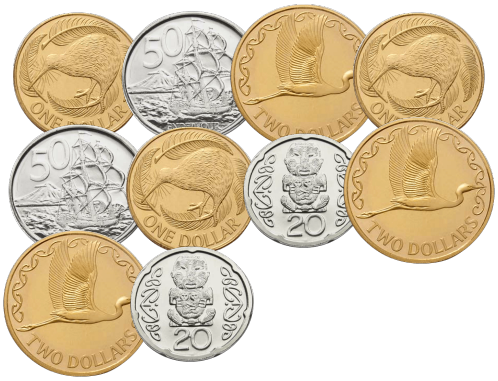

$ 10.40

3.

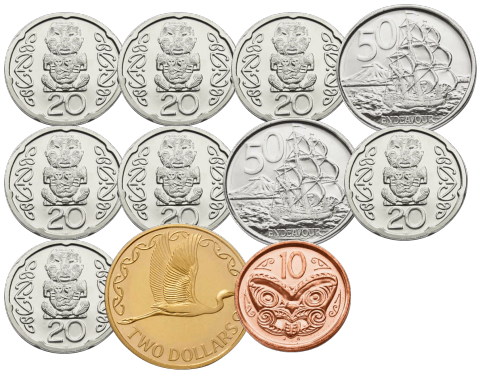

$ 4.50

4.

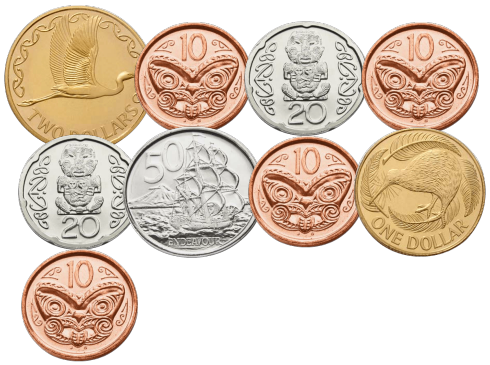

$ 4.30

5.

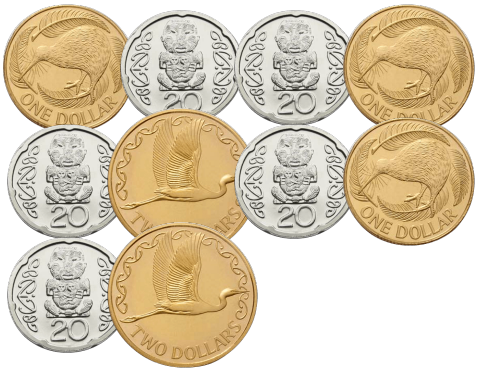

$ 8.00

6.

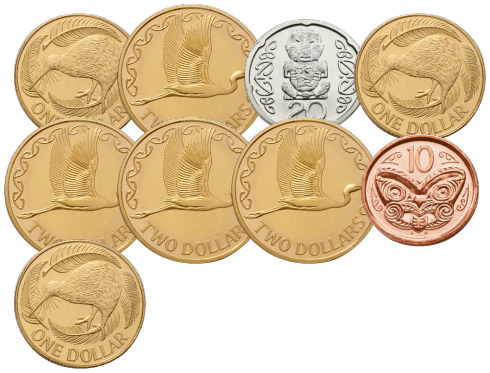

$ 11.30

New Zealand Coin images from the Reserve Bank of New Zealand