Counting New Zealand Coins (D)

What is the value of each set of coins?

1.

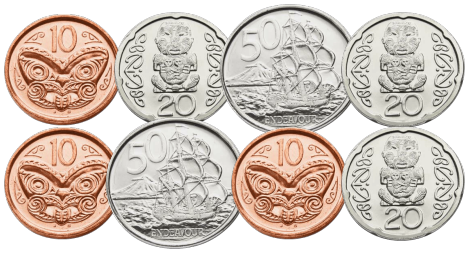

$ _____

2.

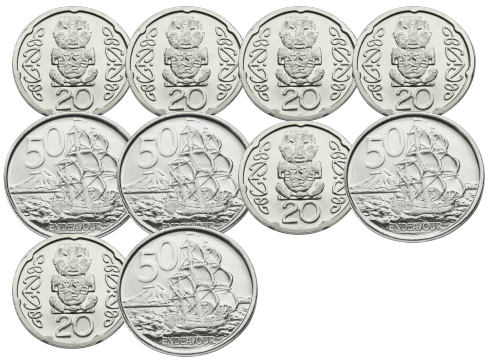

$ _____

3.

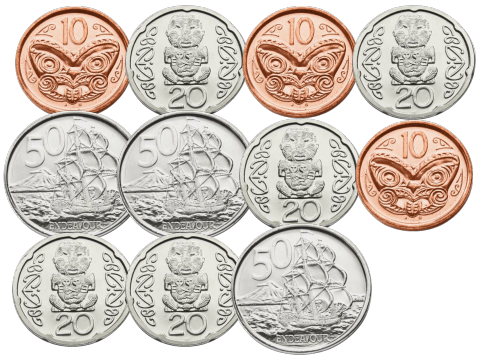

$ _____

4.

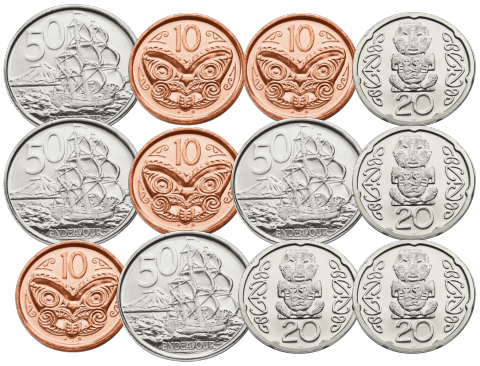

$ _____

5.

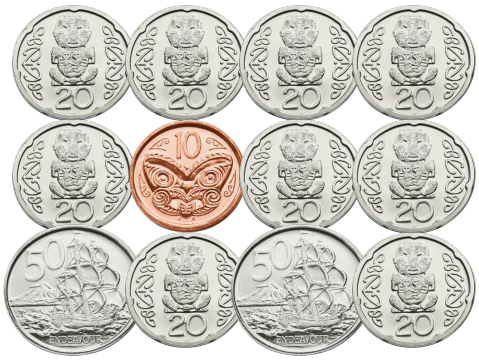

$ _____

6.

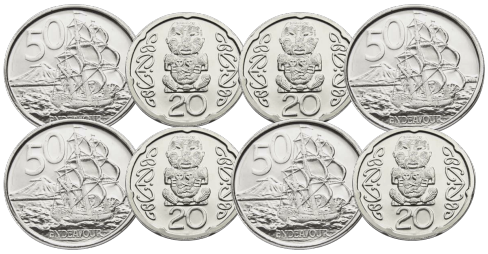

$ _____

New Zealand Coin images from the Reserve Bank of New Zealand

Counting New Zealand Coins (D) Answers

What is the value of each set of coins?

1.

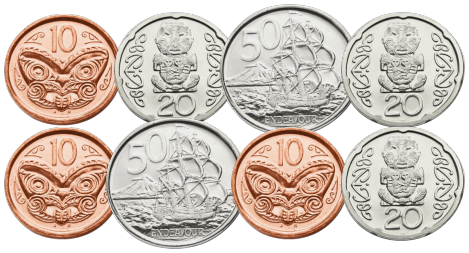

$ 1.90

2.

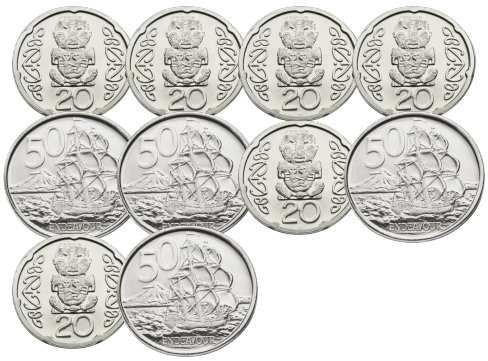

$ 3.20

3.

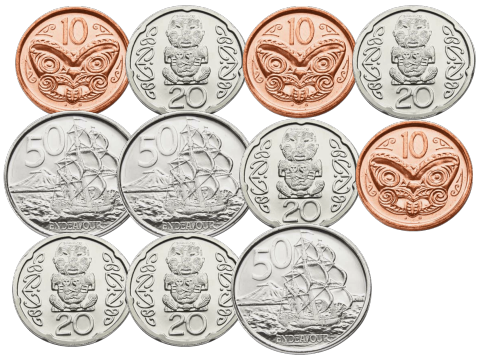

$ 2.80

4.

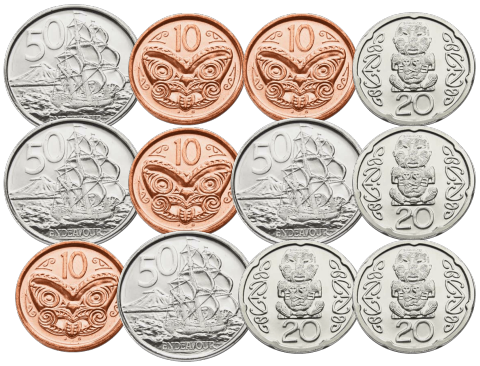

$ 3.20

5.

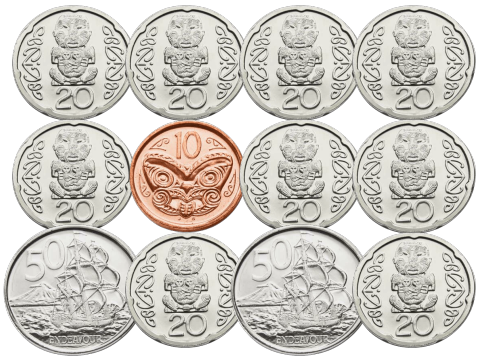

$ 2.90

6.

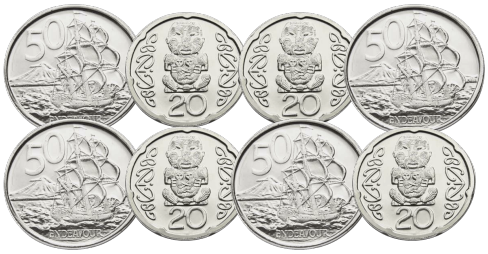

$ 2.80

New Zealand Coin images from the Reserve Bank of New Zealand