Counting New Zealand Coins (F)

What is the value of each set of coins?

1.

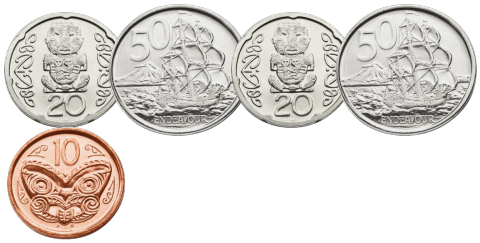

$ _____

2.

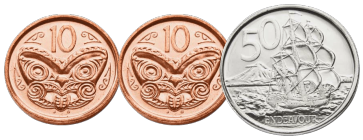

$ _____

3.

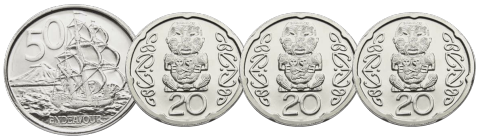

$ _____

4.

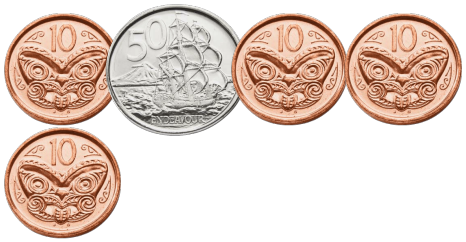

$ _____

5.

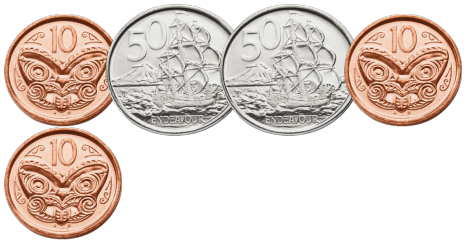

$ _____

6.

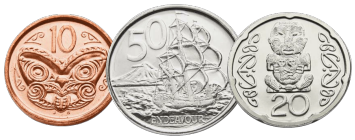

$ _____

New Zealand Coin images from the Reserve Bank of New Zealand

Counting New Zealand Coins (F) Answers

What is the value of each set of coins?

1.

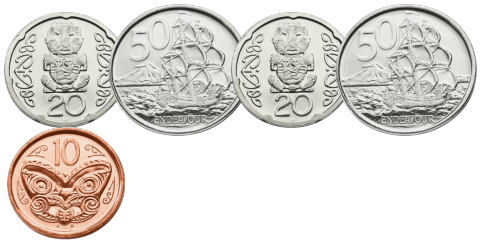

$ 1.50

2.

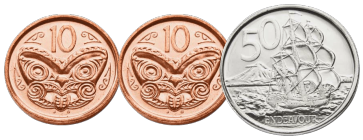

$ 0.70

3.

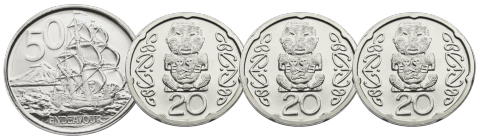

$ 1.10

4.

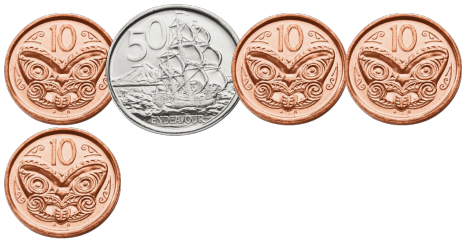

$ 0.90

5.

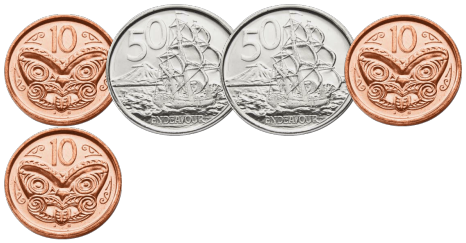

$ 1.30

6.

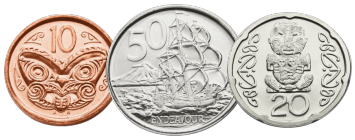

$ 0.80

New Zealand Coin images from the Reserve Bank of New Zealand