Counting Australian Coins (F)

What is the value of each set of coins?

1.

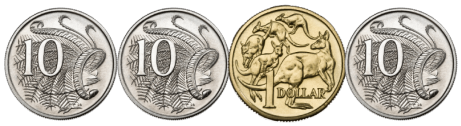

$ _____

2.

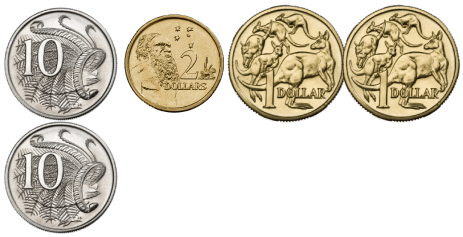

$ _____

3.

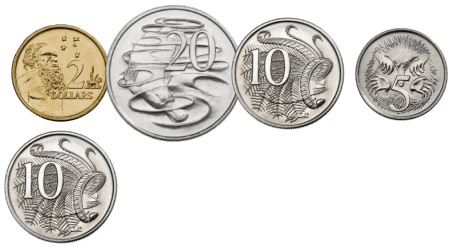

$ _____

4.

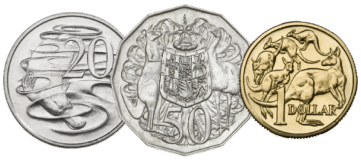

$ _____

5.

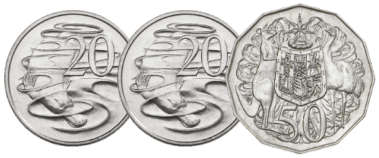

$ _____

6.

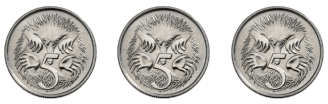

$ _____

Permission to use Australian currency coin designs was obtained from the Royal Australian Mint

Counting Australian Coins (F) Answers

What is the value of each set of coins?

1.

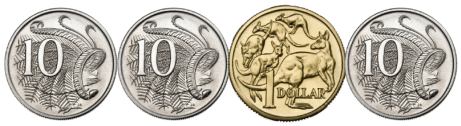

$1.30

2.

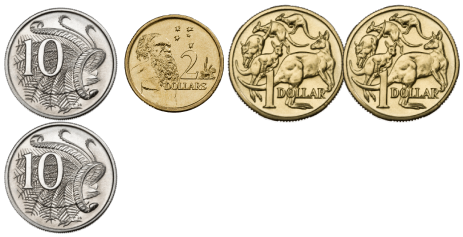

$4.20

3.

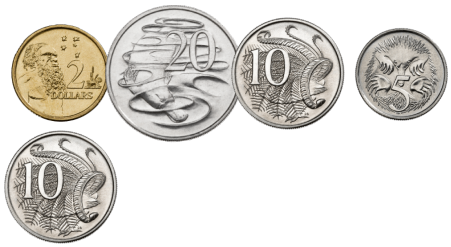

$2.45

4.

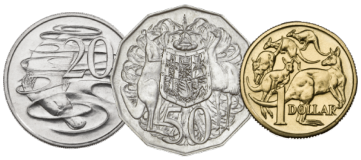

$1.70

5.

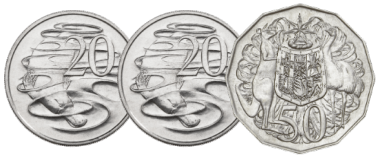

$0.90

6.

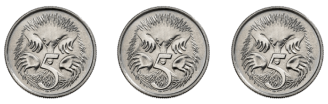

$0.15

Permission to use Australian currency coin designs was obtained from the Royal Australian Mint