Counting Australian Coins (A)

What is the value of each set of coins?

1.

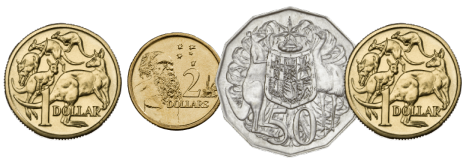

$ _____

2.

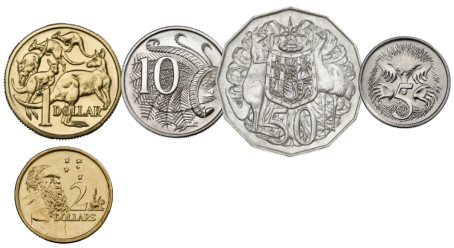

$ _____

3.

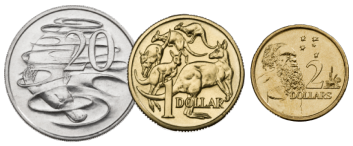

$ _____

4.

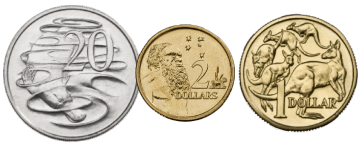

$ _____

5.

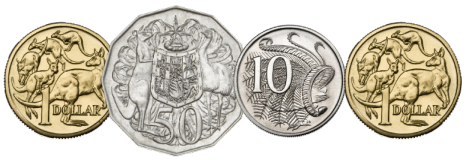

$ _____

6.

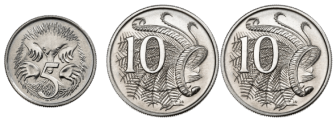

$ _____

Permission to use Australian currency coin designs was obtained from the Royal Australian Mint

Counting Australian Coins (A) Answers

What is the value of each set of coins?

1.

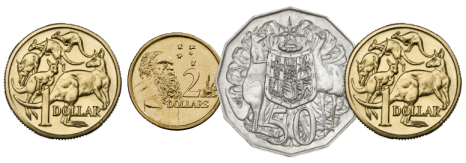

$4.50

2.

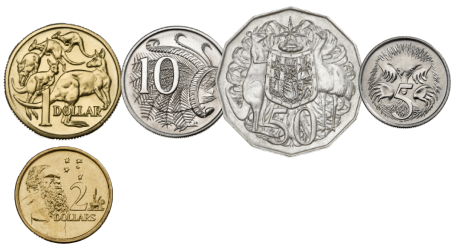

$3.65

3.

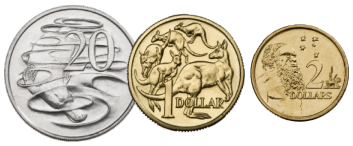

$3.20

4.

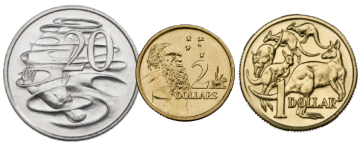

$3.20

5.

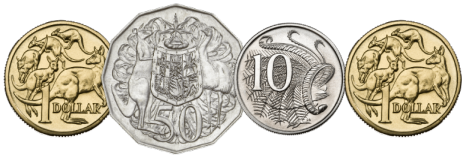

$2.60

6.

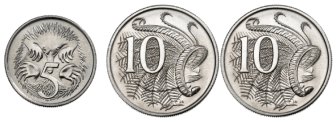

$0.25

Permission to use Australian currency coin designs was obtained from the Royal Australian Mint

Counting Australian Coins (B)

What is the value of each set of coins?

1.

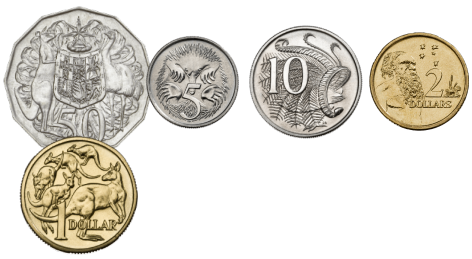

$ _____

2.

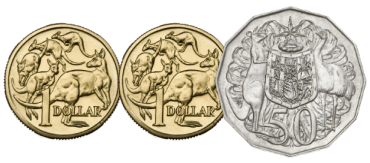

$ _____

3.

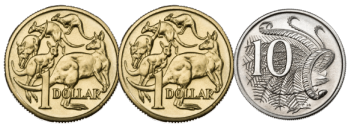

$ _____

4.

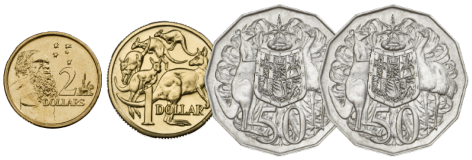

$ _____

5.

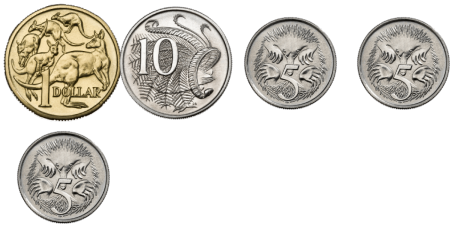

$ _____

6.

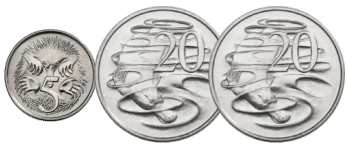

$ _____

Permission to use Australian currency coin designs was obtained from the Royal Australian Mint

Counting Australian Coins (B) Answers

What is the value of each set of coins?

1.

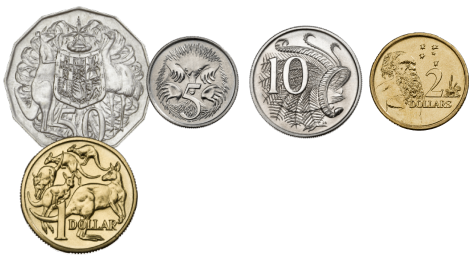

$3.65

2.

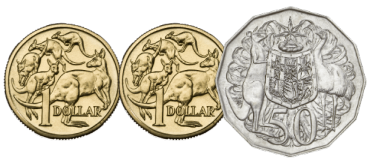

$2.50

3.

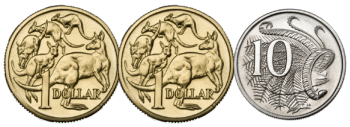

$2.10

4.

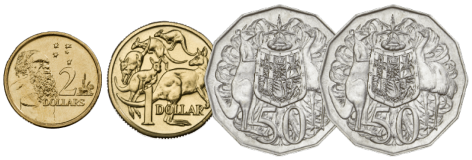

$4.00

5.

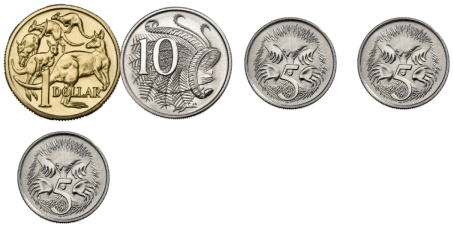

$1.25

6.

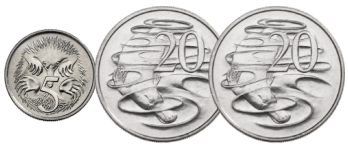

$0.45

Permission to use Australian currency coin designs was obtained from the Royal Australian Mint

Counting Australian Coins (C)

What is the value of each set of coins?

1.

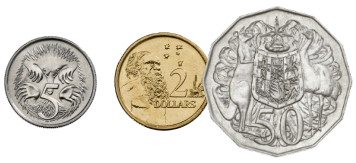

$ _____

2.

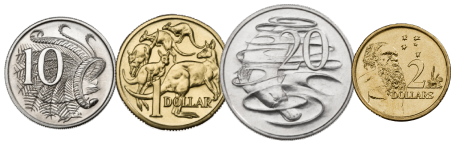

$ _____

3.

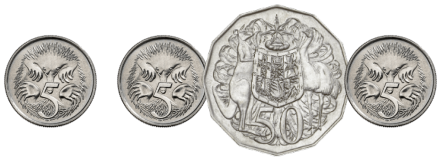

$ _____

4.

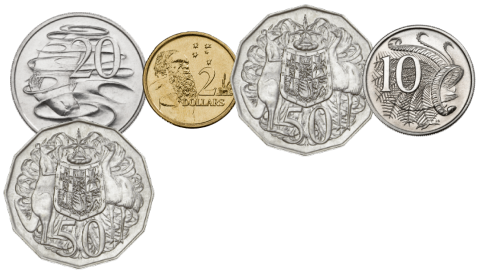

$ _____

5.

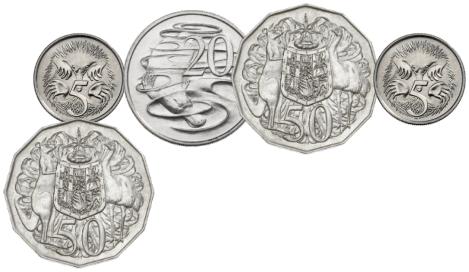

$ _____

6.

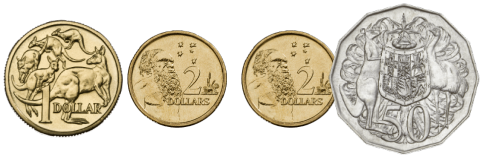

$ _____

Permission to use Australian currency coin designs was obtained from the Royal Australian Mint

Counting Australian Coins (C) Answers

What is the value of each set of coins?

1.

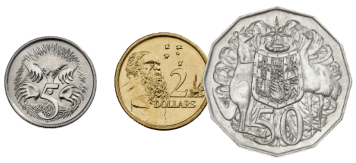

$2.55

2.

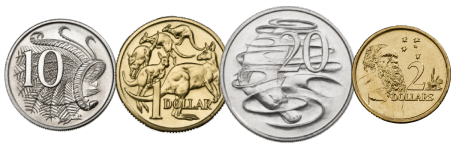

$3.30

3.

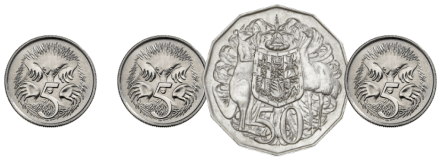

$0.65

4.

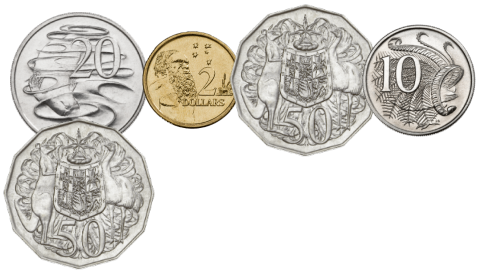

$3.30

5.

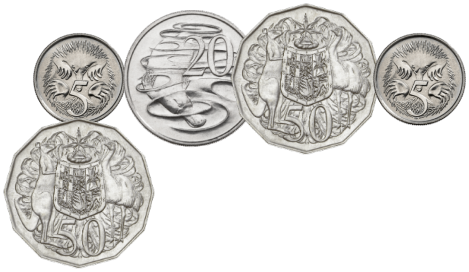

$1.30

6.

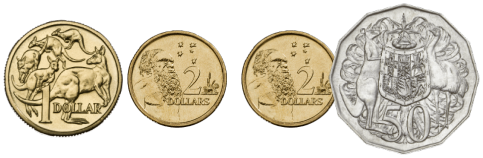

$5.50

Permission to use Australian currency coin designs was obtained from the Royal Australian Mint

Counting Australian Coins (D)

What is the value of each set of coins?

1.

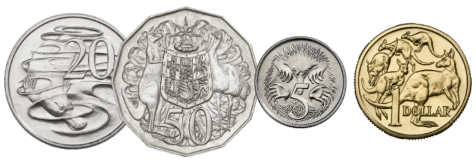

$ _____

2.

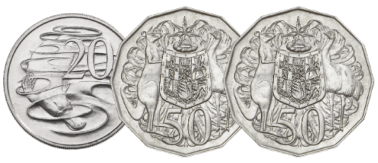

$ _____

3.

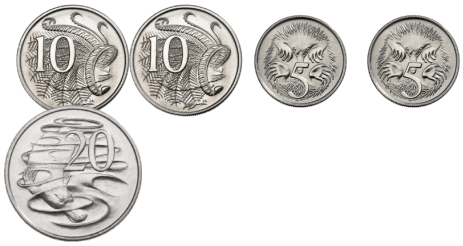

$ _____

4.

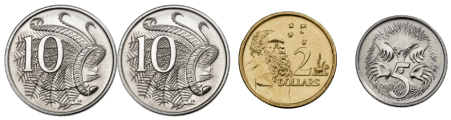

$ _____

5.

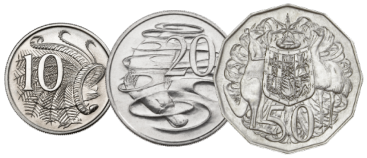

$ _____

6.

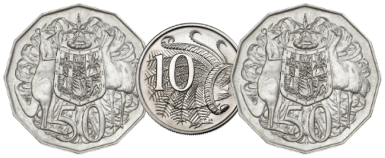

$ _____

Permission to use Australian currency coin designs was obtained from the Royal Australian Mint

Counting Australian Coins (D) Answers

What is the value of each set of coins?

1.

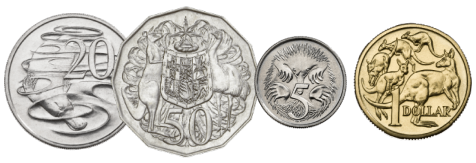

$1.75

2.

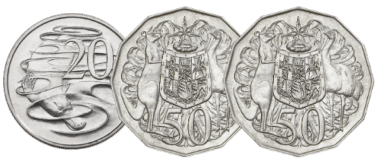

$1.20

3.

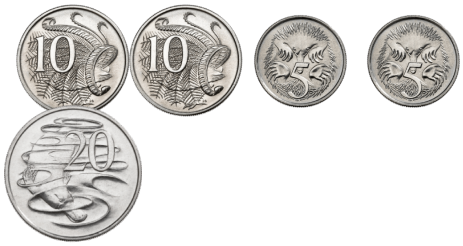

$0.50

4.

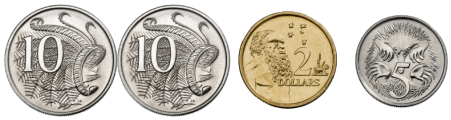

$2.25

5.

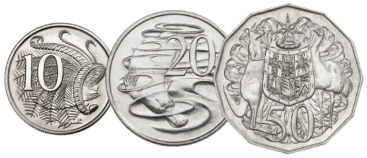

$0.80

6.

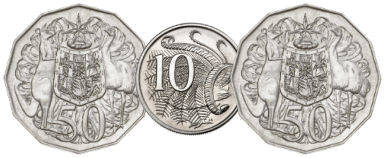

$1.10

Permission to use Australian currency coin designs was obtained from the Royal Australian Mint

Counting Australian Coins (E)

What is the value of each set of coins?

1.

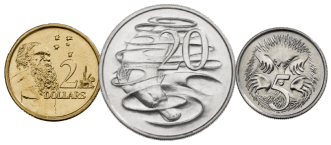

$ _____

2.

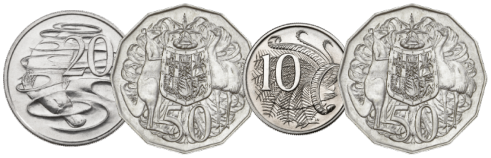

$ _____

3.

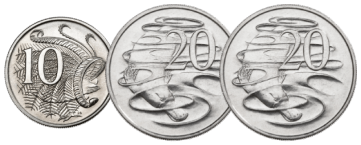

$ _____

4.

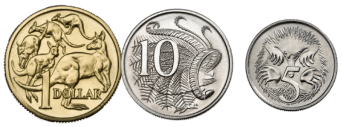

$ _____

5.

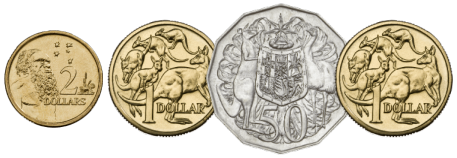

$ _____

6.

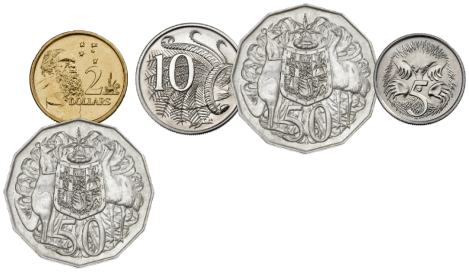

$ _____

Permission to use Australian currency coin designs was obtained from the Royal Australian Mint

Counting Australian Coins (E) Answers

What is the value of each set of coins?

1.

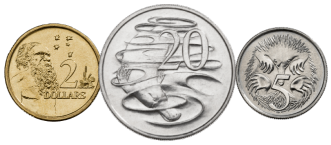

$2.25

2.

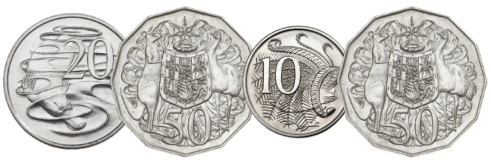

$1.30

3.

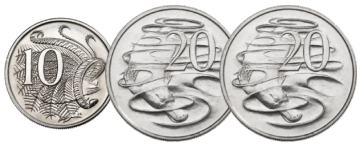

$0.50

4.

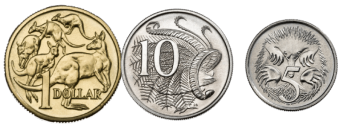

$1.15

5.

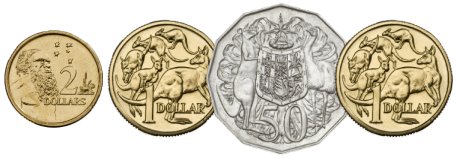

$4.50

6.

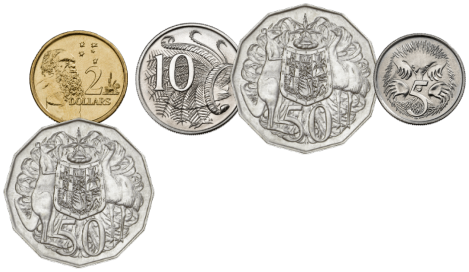

$3.15

Permission to use Australian currency coin designs was obtained from the Royal Australian Mint

Counting Australian Coins (F)

What is the value of each set of coins?

1.

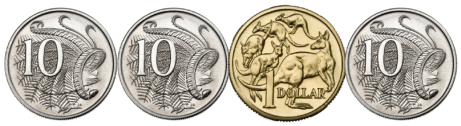

$ _____

2.

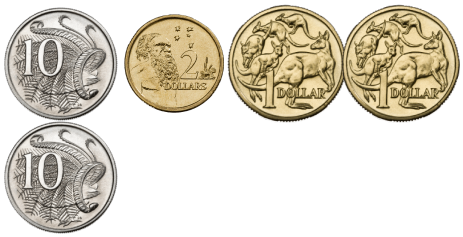

$ _____

3.

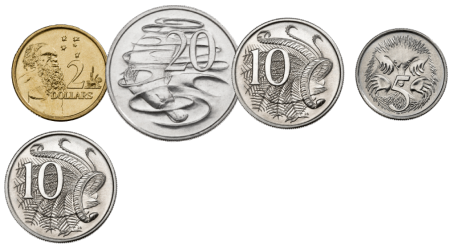

$ _____

4.

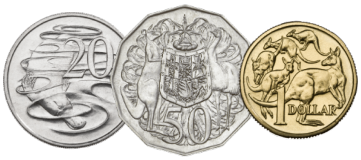

$ _____

5.

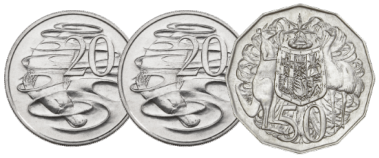

$ _____

6.

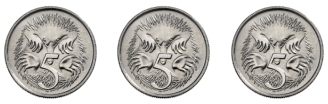

$ _____

Permission to use Australian currency coin designs was obtained from the Royal Australian Mint

Counting Australian Coins (F) Answers

What is the value of each set of coins?

1.

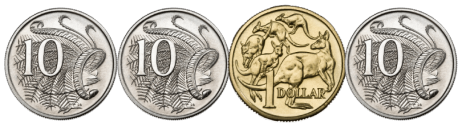

$1.30

2.

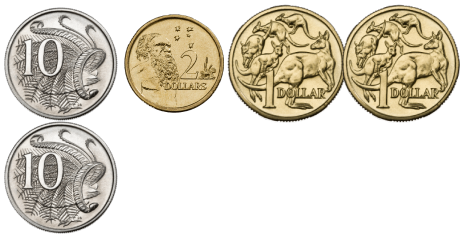

$4.20

3.

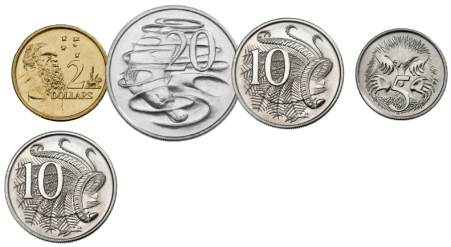

$2.45

4.

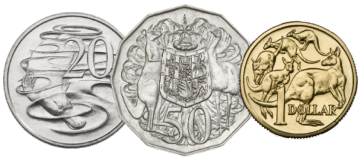

$1.70

5.

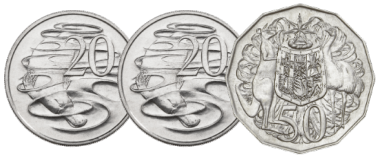

$0.90

6.

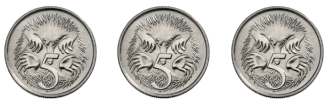

$0.15

Permission to use Australian currency coin designs was obtained from the Royal Australian Mint

Counting Australian Coins (G)

What is the value of each set of coins?

1.

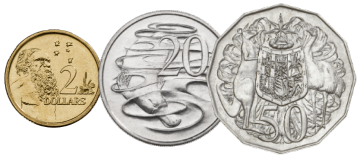

$ _____

2.

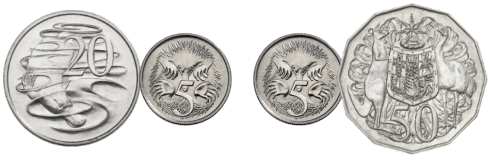

$ _____

3.

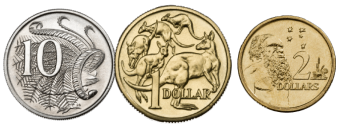

$ _____

4.

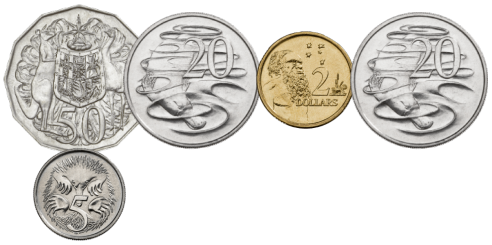

$ _____

5.

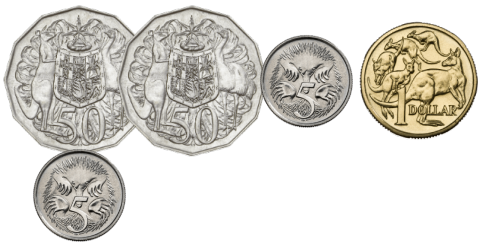

$ _____

6.

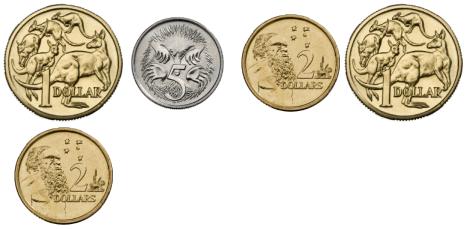

$ _____

Permission to use Australian currency coin designs was obtained from the Royal Australian Mint

Counting Australian Coins (G) Answers

What is the value of each set of coins?

1.

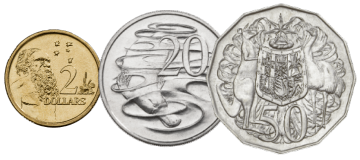

$2.70

2.

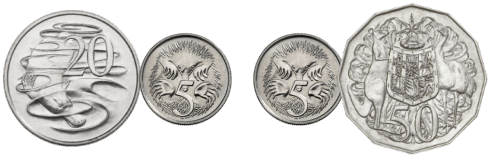

$0.80

3.

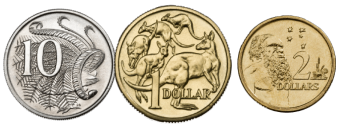

$3.10

4.

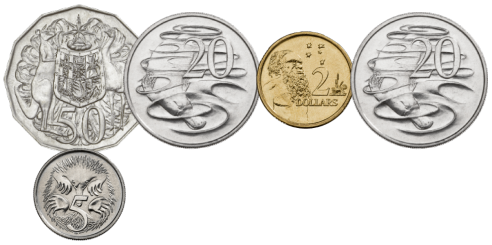

$2.95

5.

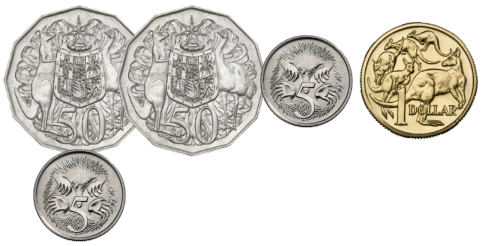

$2.10

6.

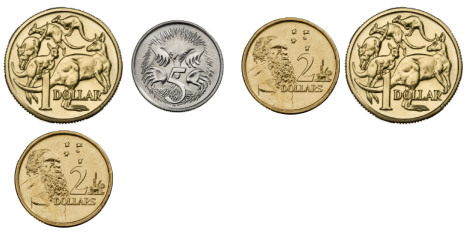

$6.05

Permission to use Australian currency coin designs was obtained from the Royal Australian Mint

Counting Australian Coins (H)

What is the value of each set of coins?

1.

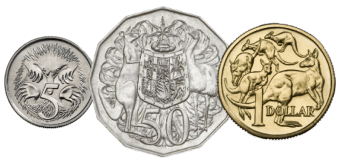

$ _____

2.

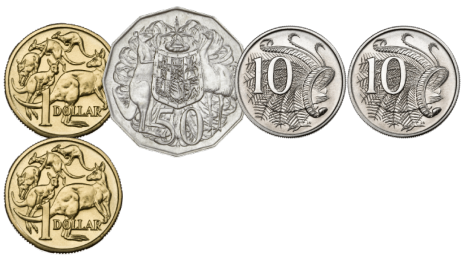

$ _____

3.

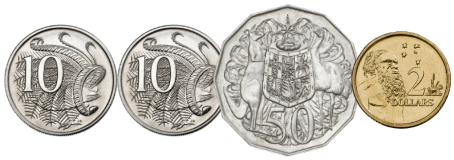

$ _____

4.

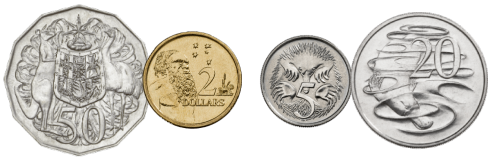

$ _____

5.

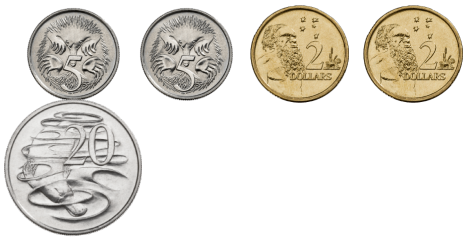

$ _____

6.

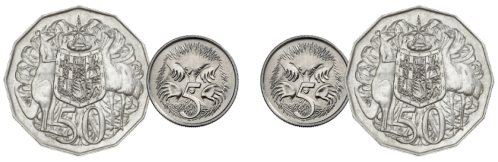

$ _____

Permission to use Australian currency coin designs was obtained from the Royal Australian Mint

Counting Australian Coins (H) Answers

What is the value of each set of coins?

1.

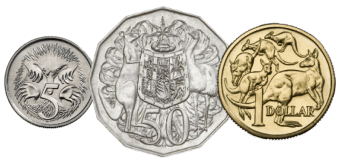

$1.55

2.

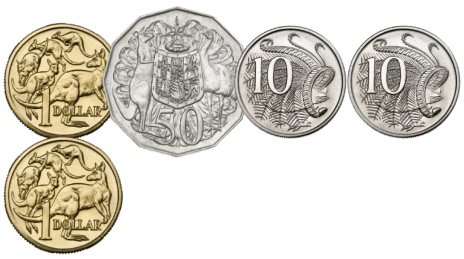

$2.70

3.

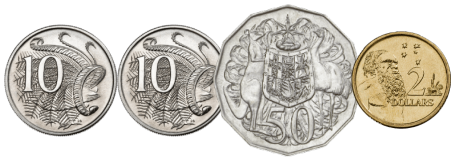

$2.70

4.

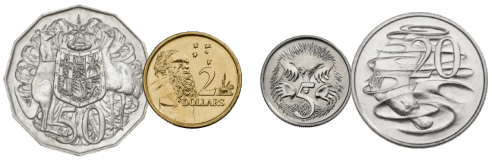

$2.75

5.

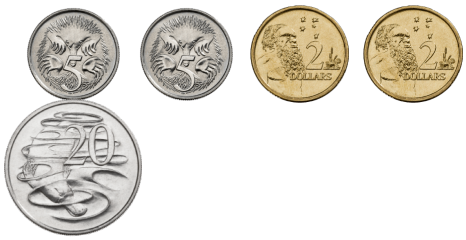

$4.30

6.

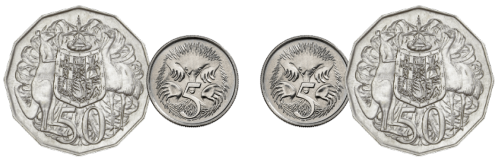

$1.10

Permission to use Australian currency coin designs was obtained from the Royal Australian Mint

Counting Australian Coins (I)

What is the value of each set of coins?

1.

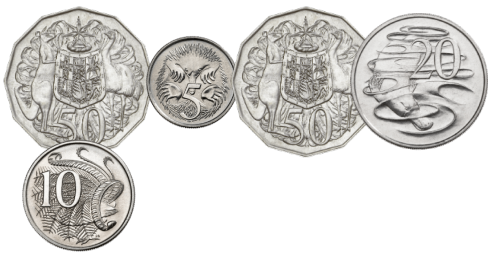

$ _____

2.

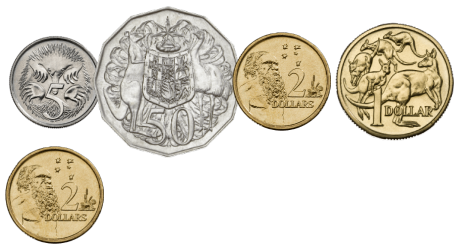

$ _____

3.

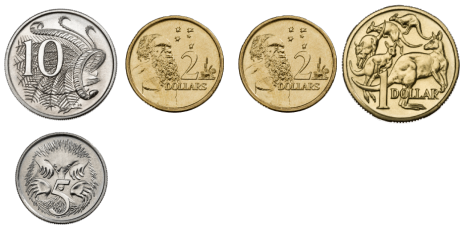

$ _____

4.

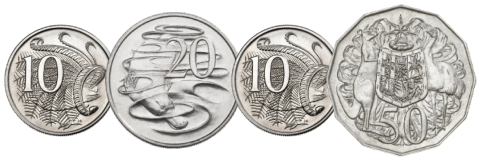

$ _____

5.

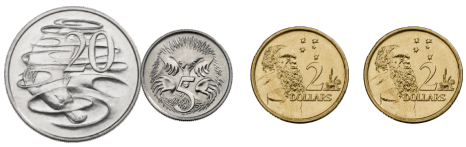

$ _____

6.

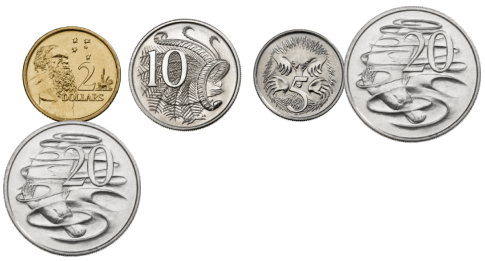

$ _____

Permission to use Australian currency coin designs was obtained from the Royal Australian Mint

Counting Australian Coins (I) Answers

What is the value of each set of coins?

1.

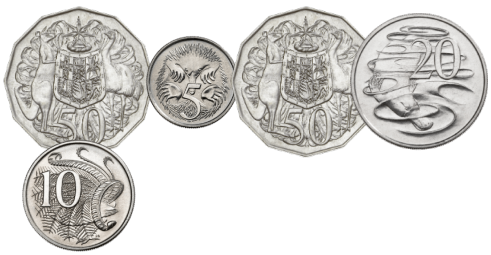

$1.35

2.

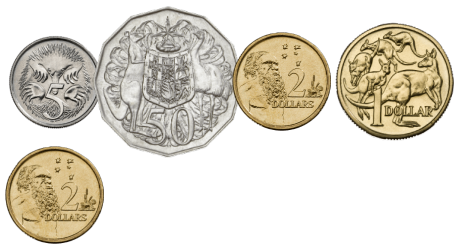

$5.55

3.

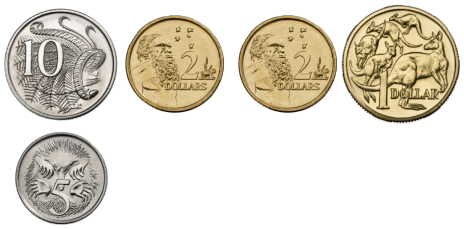

$5.15

4.

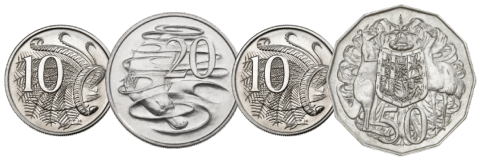

$0.90

5.

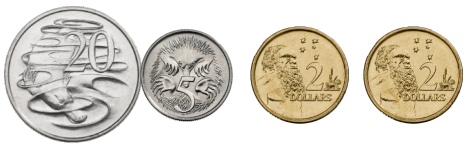

$4.25

6.

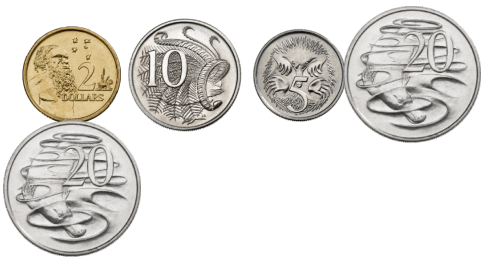

$2.55

Permission to use Australian currency coin designs was obtained from the Royal Australian Mint

Counting Australian Coins (J)

What is the value of each set of coins?

1.

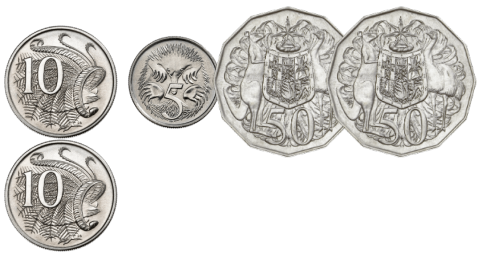

$ _____

2.

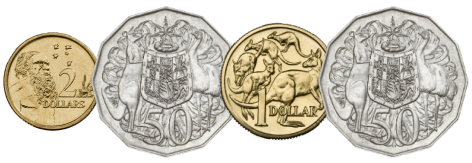

$ _____

3.

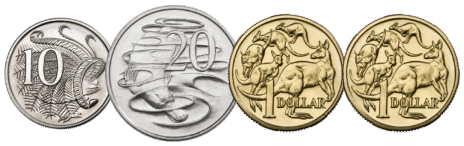

$ _____

4.

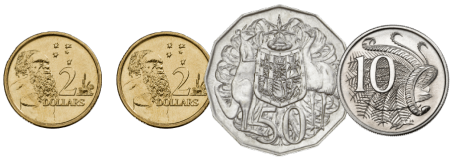

$ _____

5.

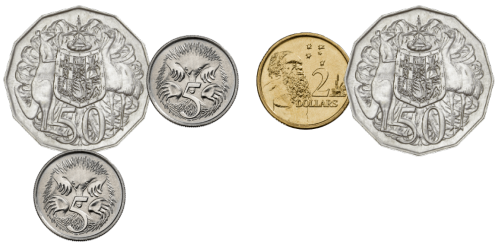

$ _____

6.

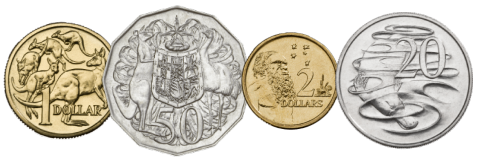

$ _____

Permission to use Australian currency coin designs was obtained from the Royal Australian Mint

Counting Australian Coins (J) Answers

What is the value of each set of coins?

1.

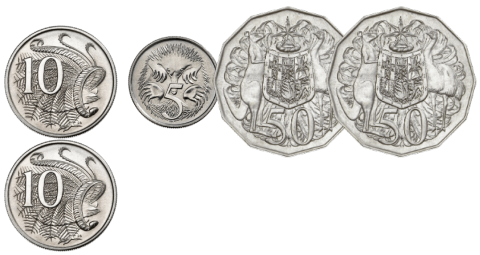

$1.25

2.

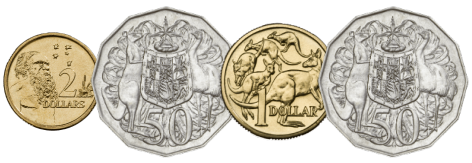

$4.00

3.

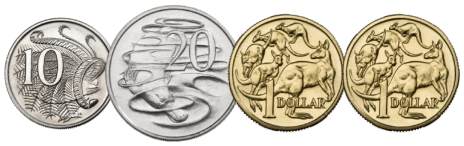

$2.30

4.

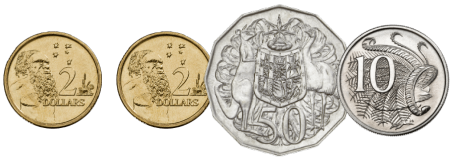

$4.60

5.

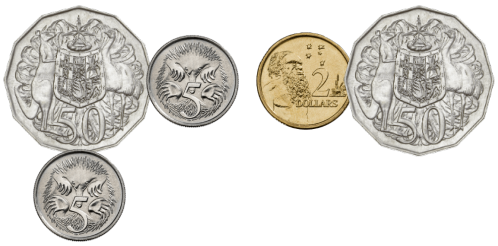

$3.10

6.

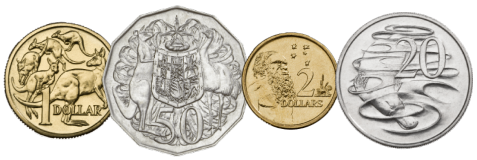

$3.70

Permission to use Australian currency coin designs was obtained from the Royal Australian Mint