Counting Coins (A)

What is the value of each set of coins?

1.

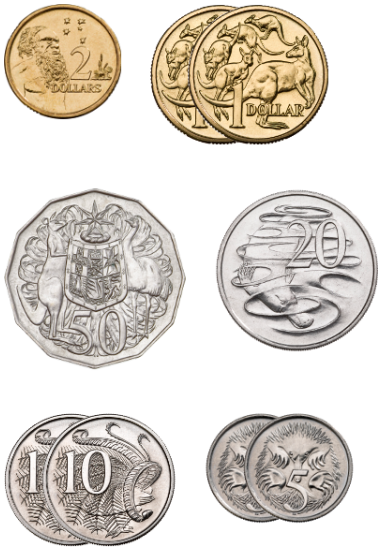

= ?

2.

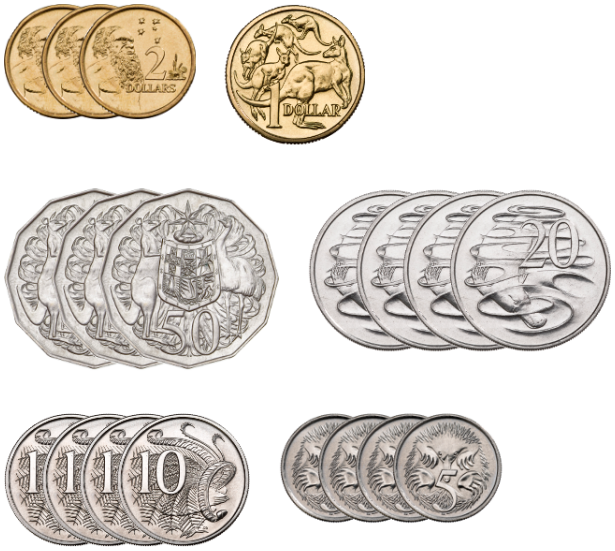

= ?

3.

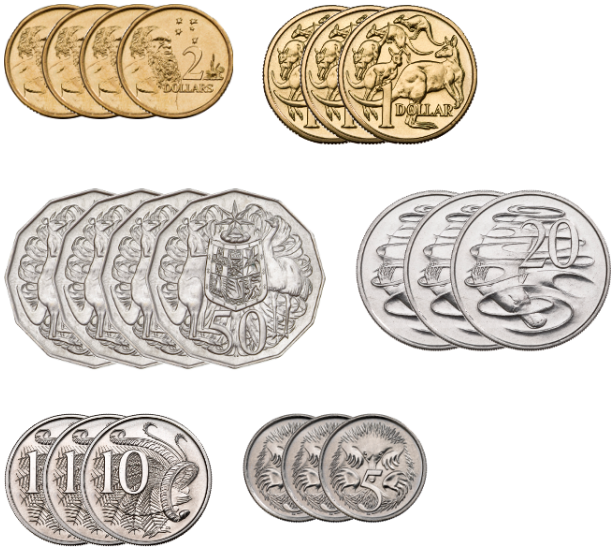

= ?

4.

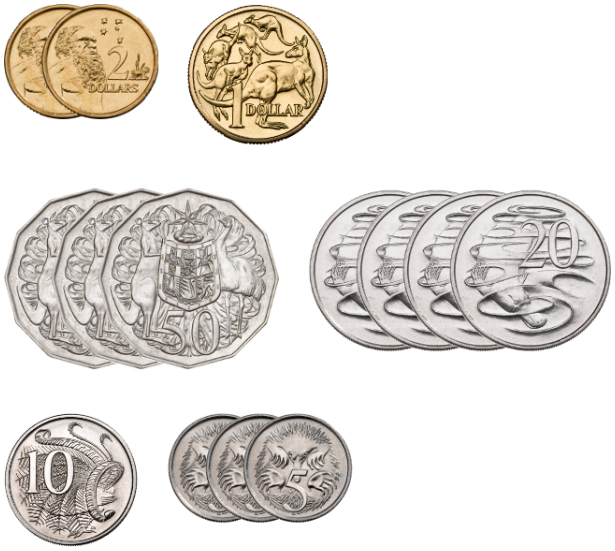

= ?

Permission to use Australian currency coin designs was obtained from the Royal Australian Mint.

Counting Coins (A) Answers

What is the value of each set of coins?

1.

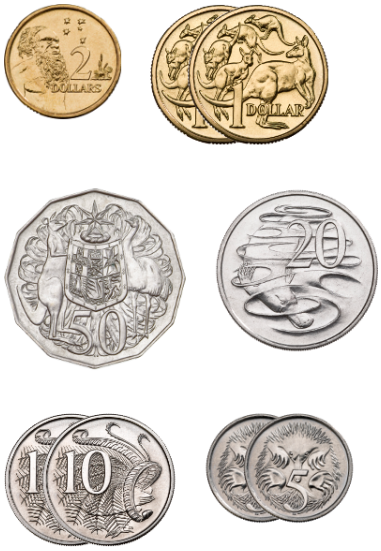

= $5.00

2.

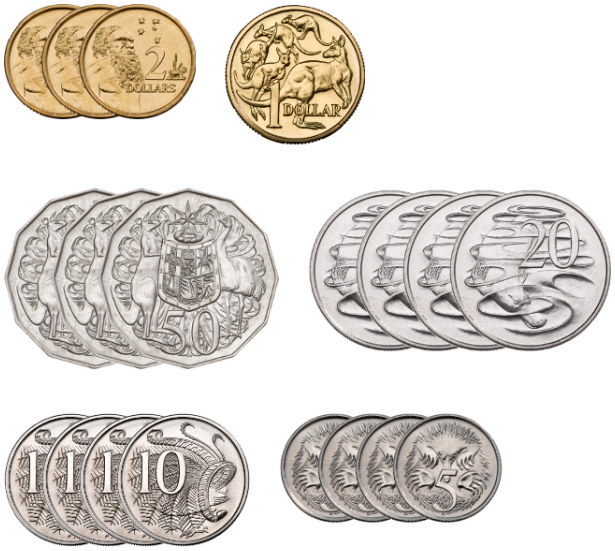

= $9.90

3.

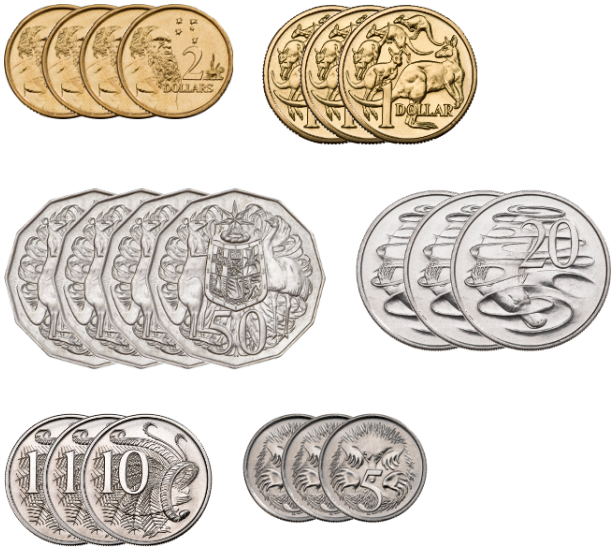

= $14.05

4.

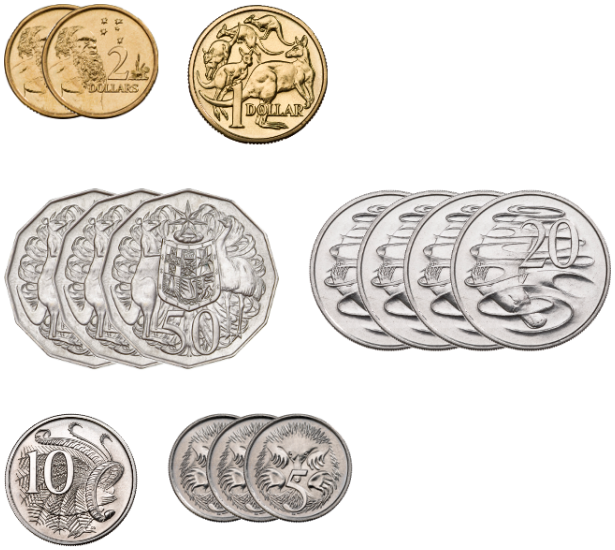

= $7.55

Permission to use Australian currency coin designs was obtained from the Royal Australian Mint.

Counting Coins (B)

What is the value of each set of coins?

1.

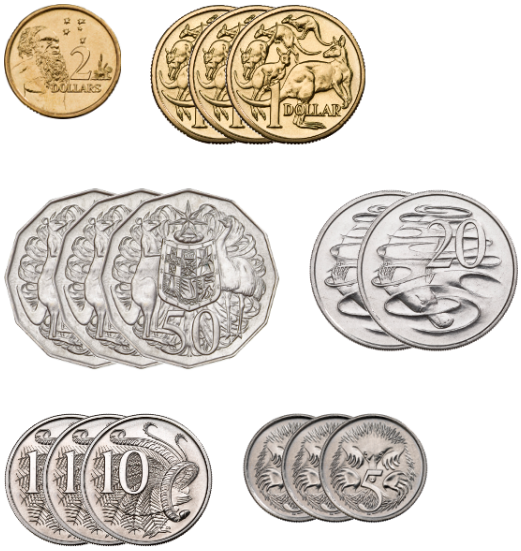

= ?

2.

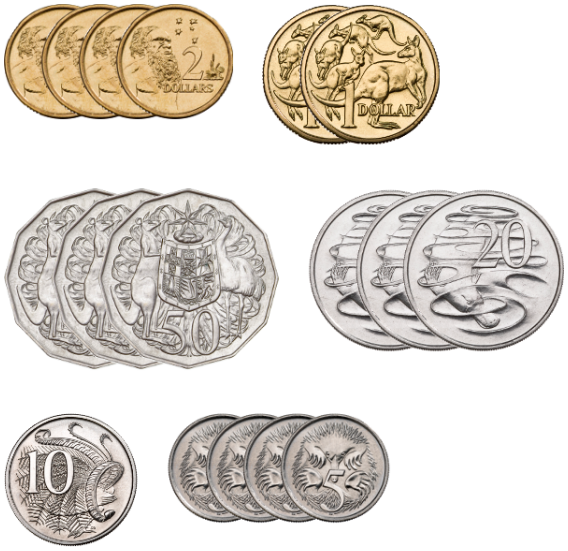

= ?

3.

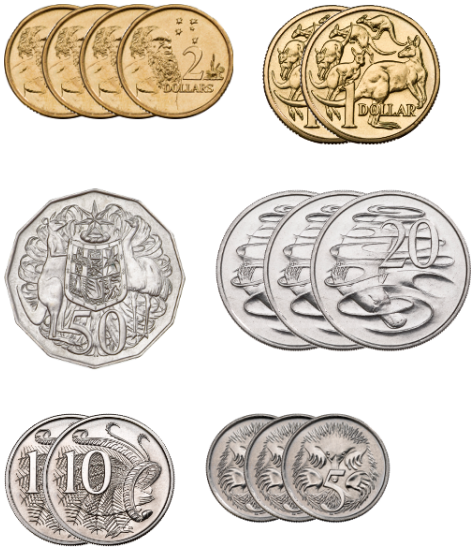

= ?

4.

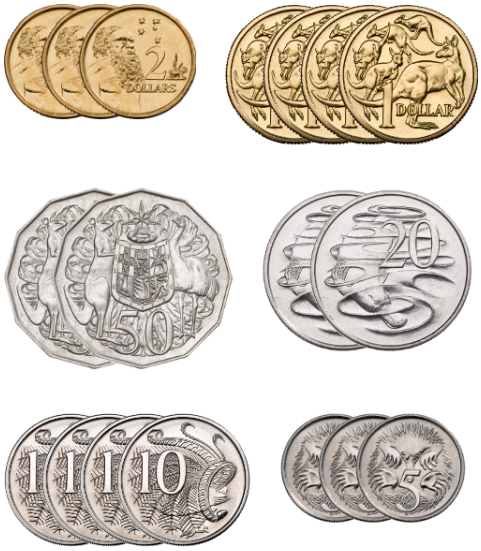

= ?

Permission to use Australian currency coin designs was obtained from the Royal Australian Mint.

Counting Coins (B) Answers

What is the value of each set of coins?

1.

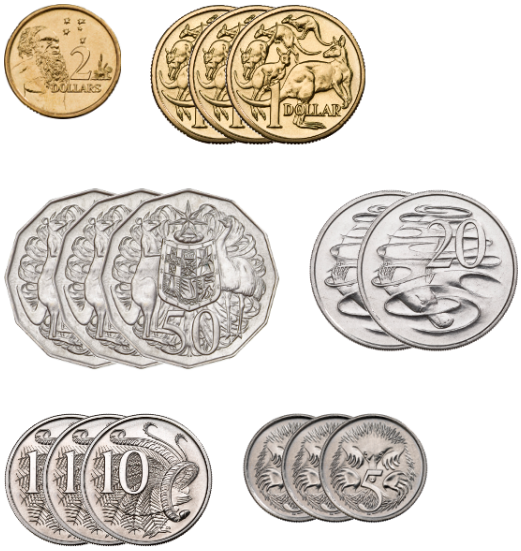

= $7.35

2.

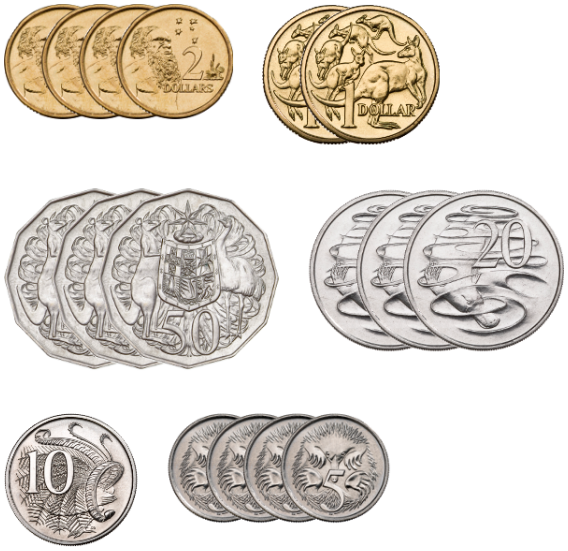

= $12.40

3.

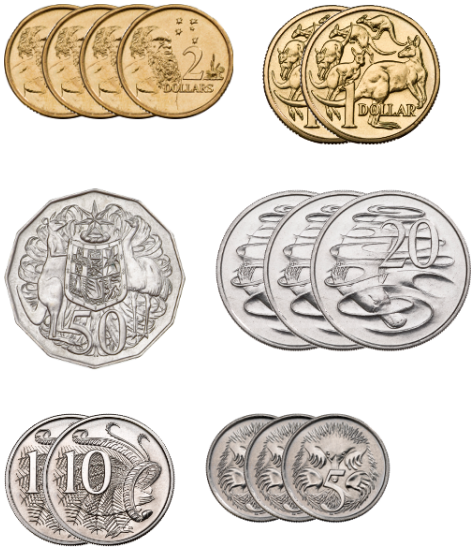

= $11.45

4.

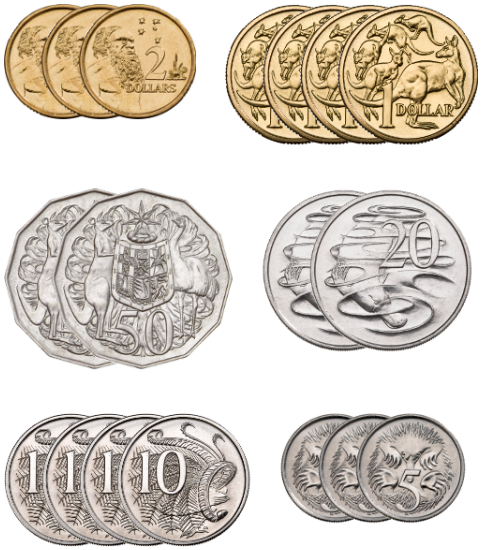

= $11.95

Permission to use Australian currency coin designs was obtained from the Royal Australian Mint.

Counting Coins (C)

What is the value of each set of coins?

1.

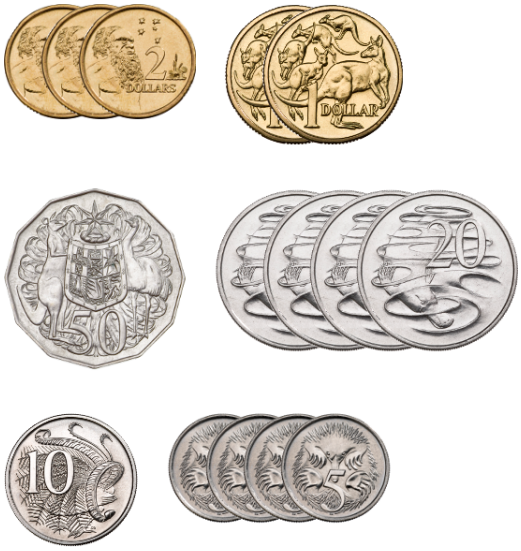

= ?

2.

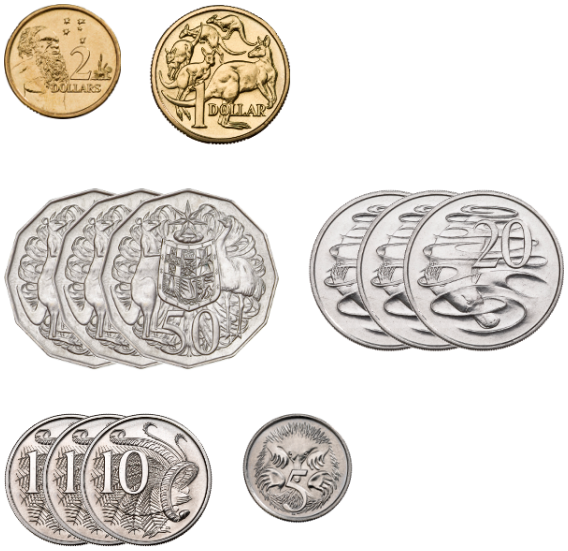

= ?

3.

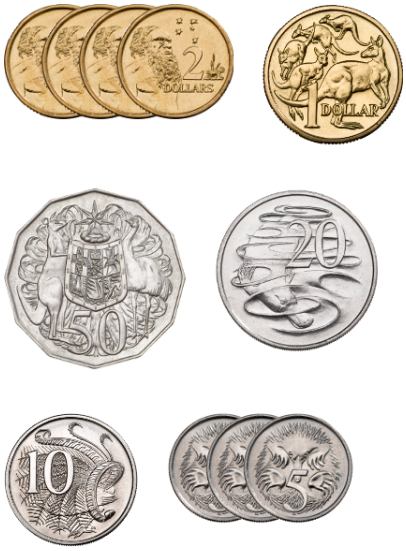

= ?

4.

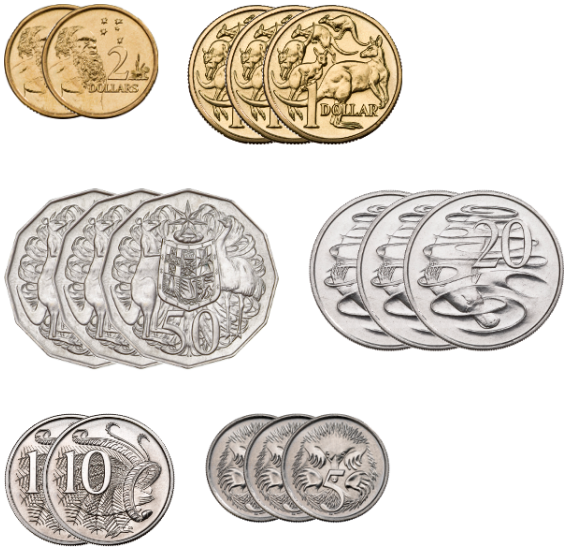

= ?

Permission to use Australian currency coin designs was obtained from the Royal Australian Mint.

Counting Coins (C) Answers

What is the value of each set of coins?

1.

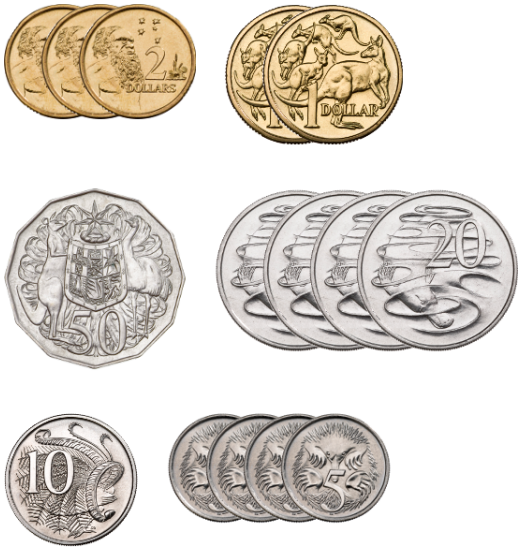

= $9.60

2.

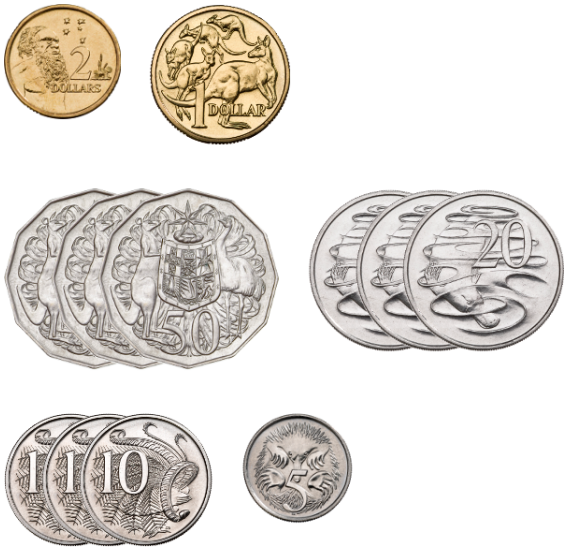

= $5.45

3.

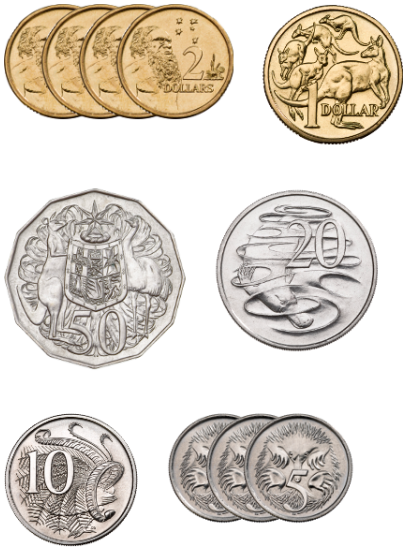

= $9.95

4.

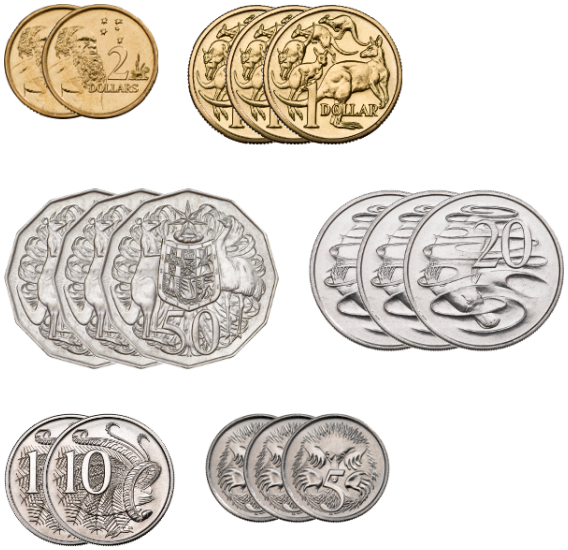

= $9.45

Permission to use Australian currency coin designs was obtained from the Royal Australian Mint.

Counting Coins (D)

What is the value of each set of coins?

1.

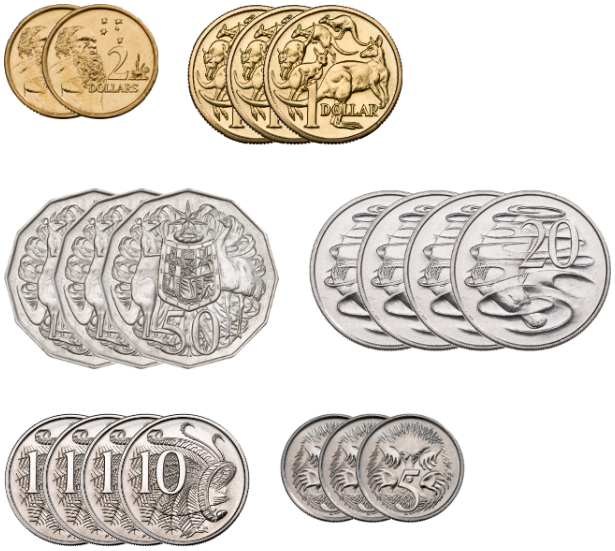

= ?

2.

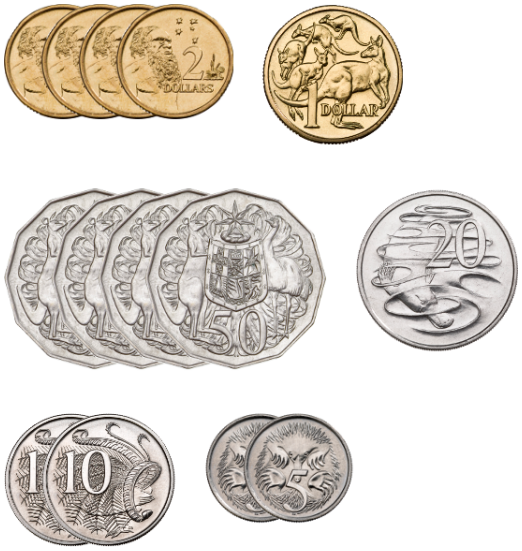

= ?

3.

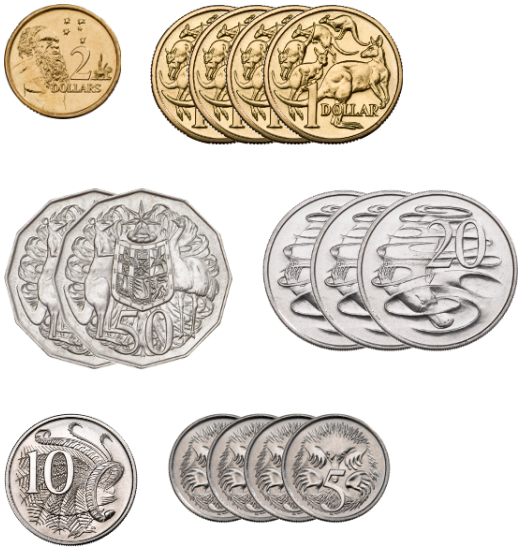

= ?

4.

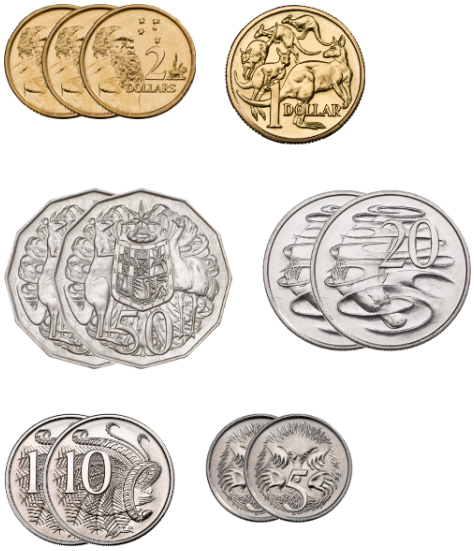

= ?

Permission to use Australian currency coin designs was obtained from the Royal Australian Mint.

Counting Coins (D) Answers

What is the value of each set of coins?

1.

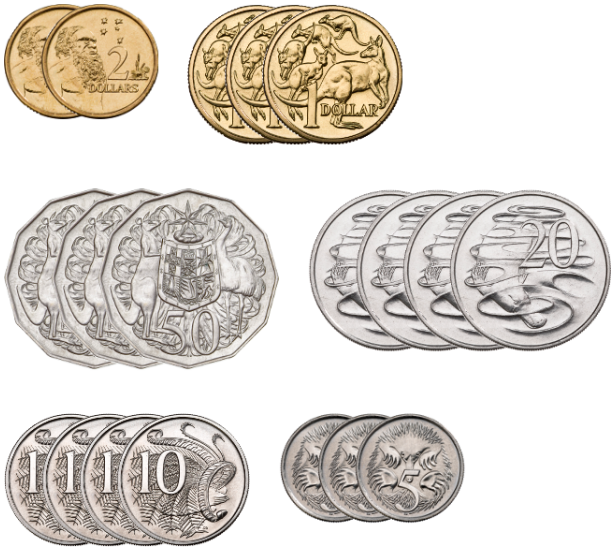

= $9.85

2.

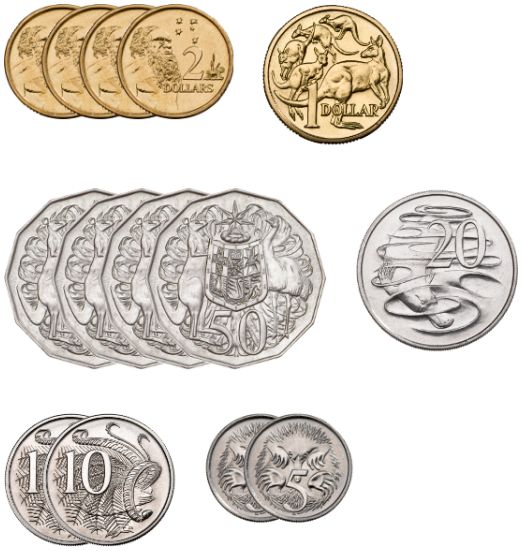

= $11.50

3.

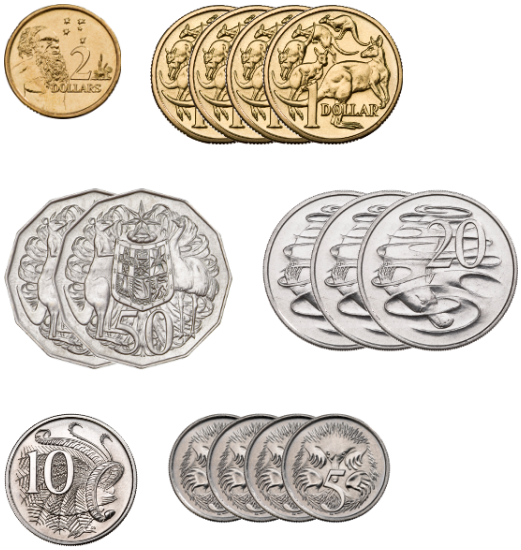

= $7.90

4.

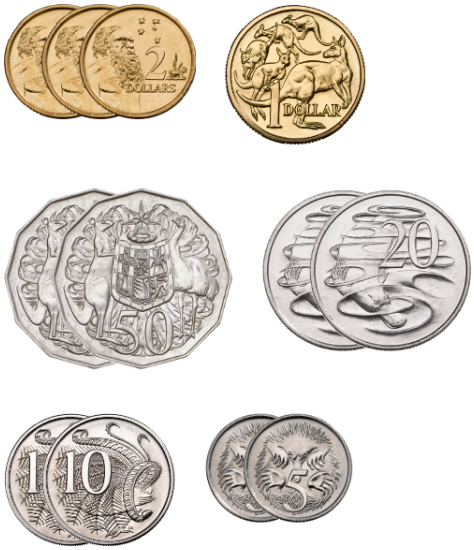

= $8.70

Permission to use Australian currency coin designs was obtained from the Royal Australian Mint.

Counting Coins (E)

What is the value of each set of coins?

1.

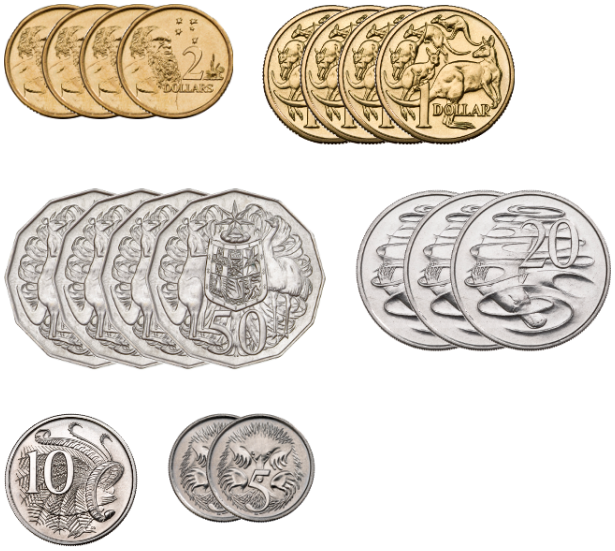

= ?

2.

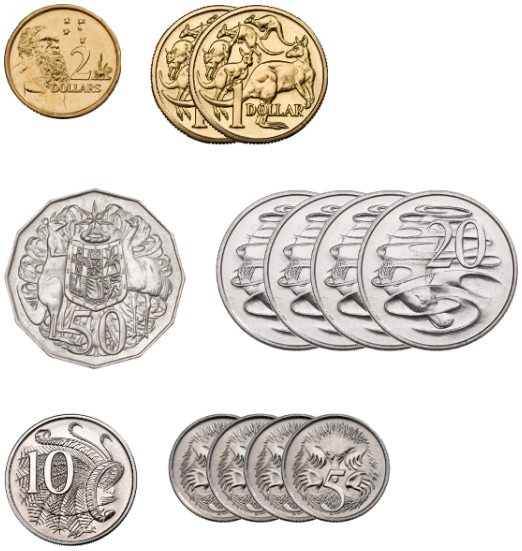

= ?

3.

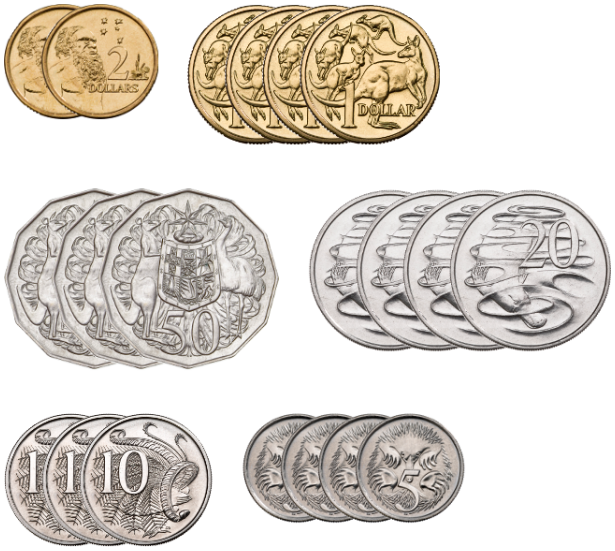

= ?

4.

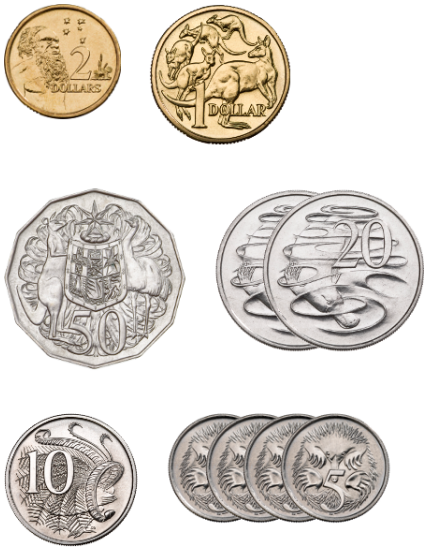

= ?

Permission to use Australian currency coin designs was obtained from the Royal Australian Mint.

Counting Coins (E) Answers

What is the value of each set of coins?

1.

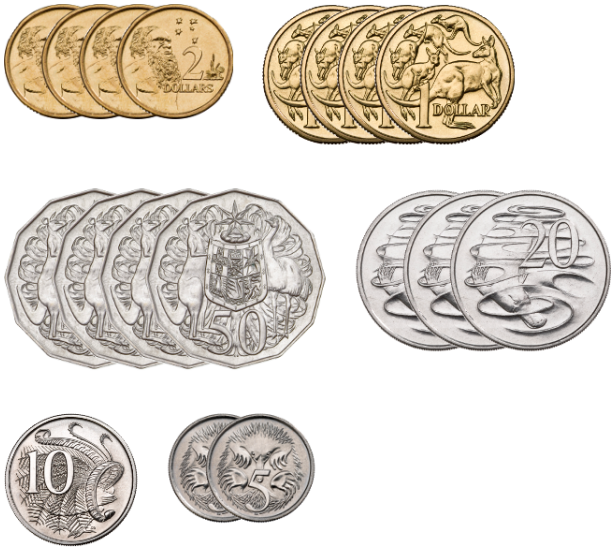

= $14.80

2.

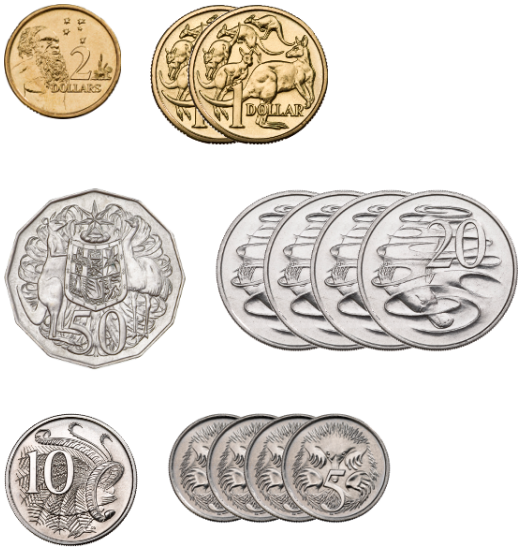

= $5.60

3.

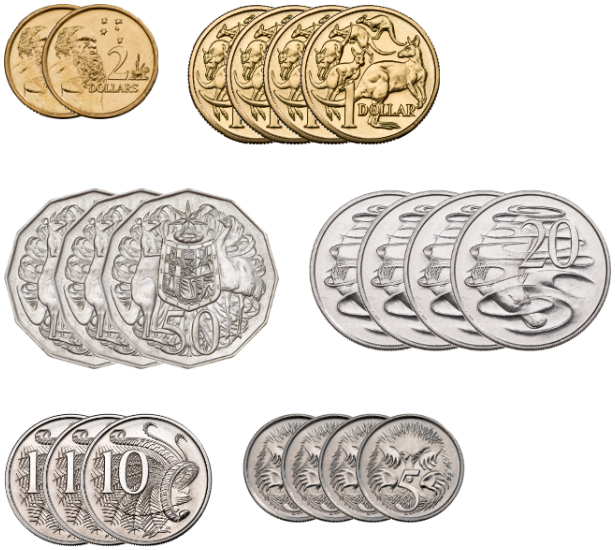

= $10.80

4.

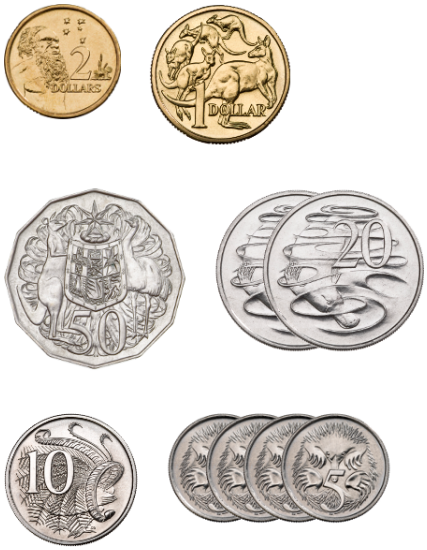

= $4.20

Permission to use Australian currency coin designs was obtained from the Royal Australian Mint.

Counting Coins (F)

What is the value of each set of coins?

1.

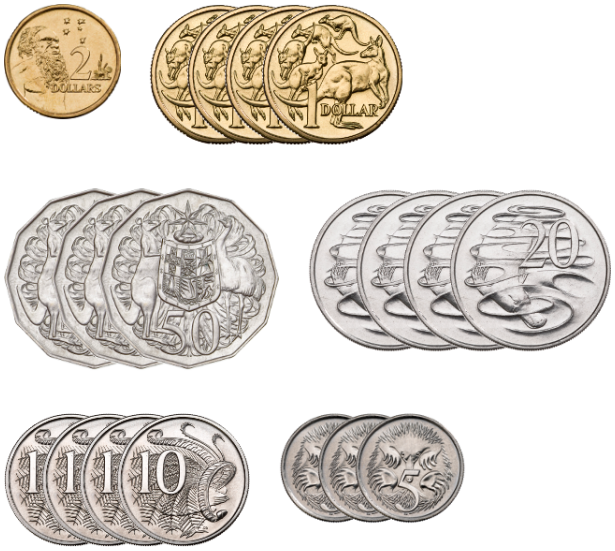

= ?

2.

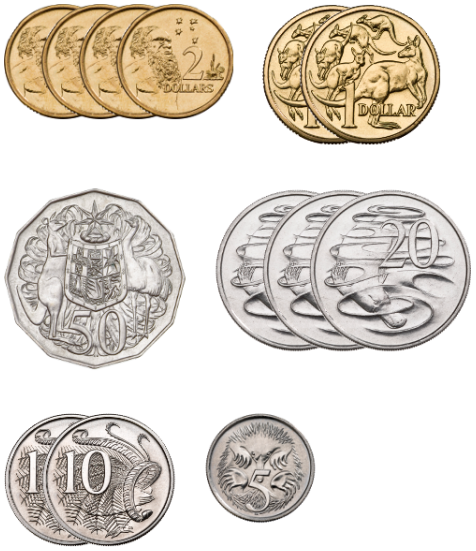

= ?

3.

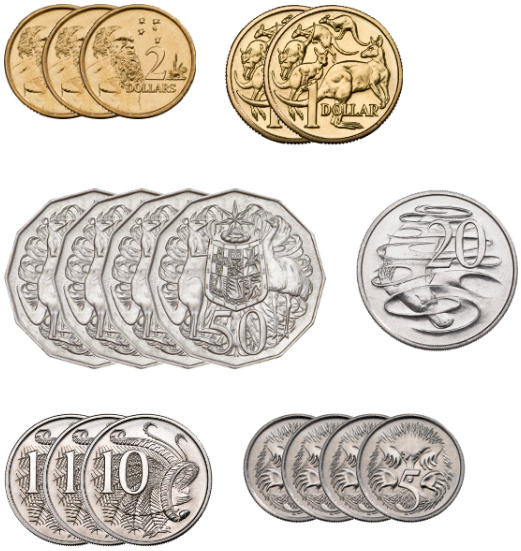

= ?

4.

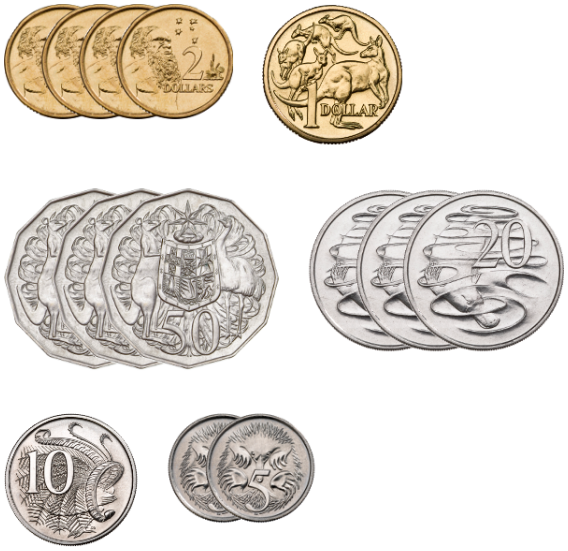

= ?

Permission to use Australian currency coin designs was obtained from the Royal Australian Mint.

Counting Coins (F) Answers

What is the value of each set of coins?

1.

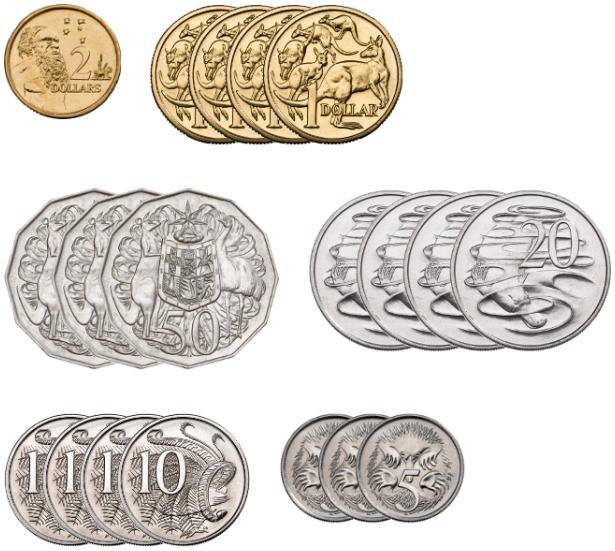

= $8.85

2.

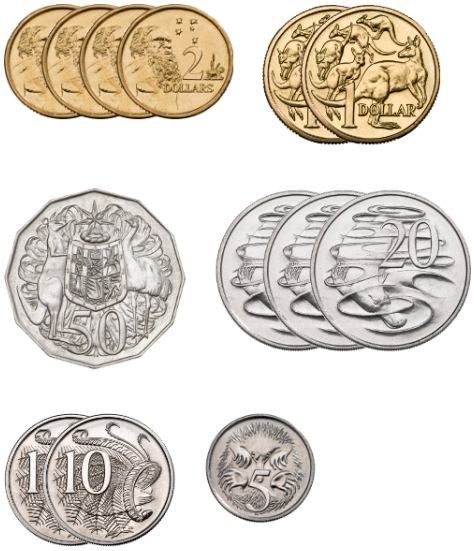

= $11.35

3.

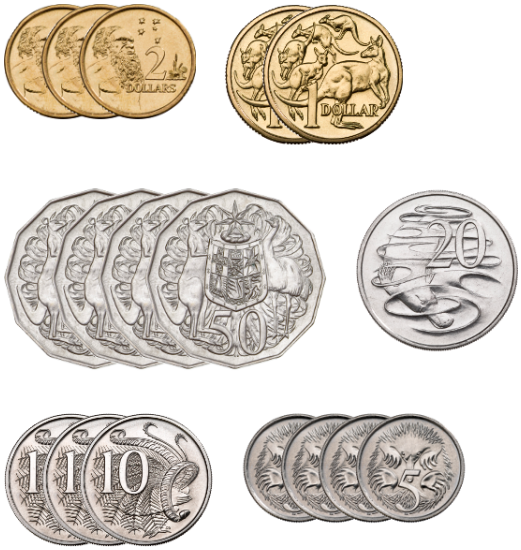

= $10.70

4.

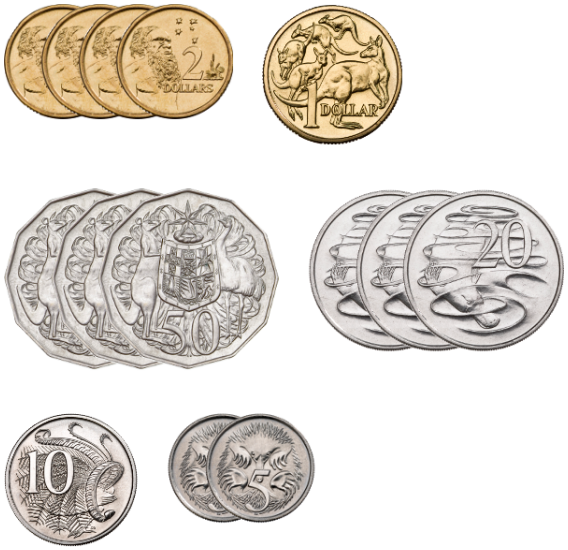

= $11.30

Permission to use Australian currency coin designs was obtained from the Royal Australian Mint.

Counting Coins (G)

What is the value of each set of coins?

1.

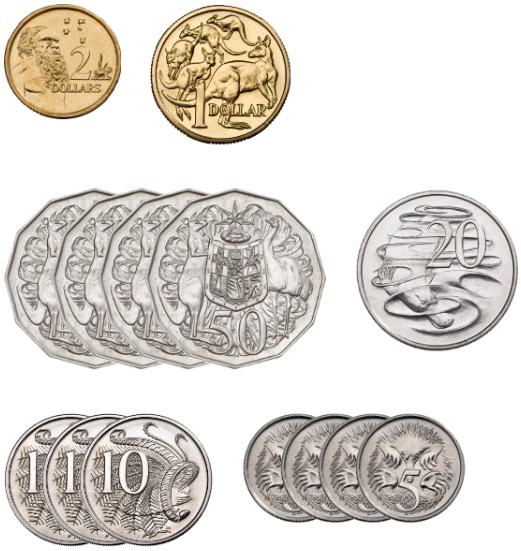

= ?

2.

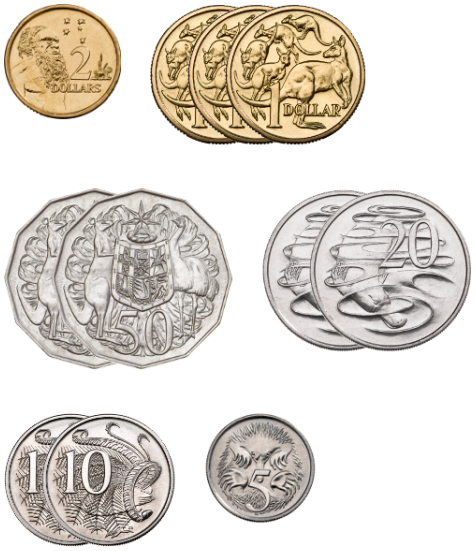

= ?

3.

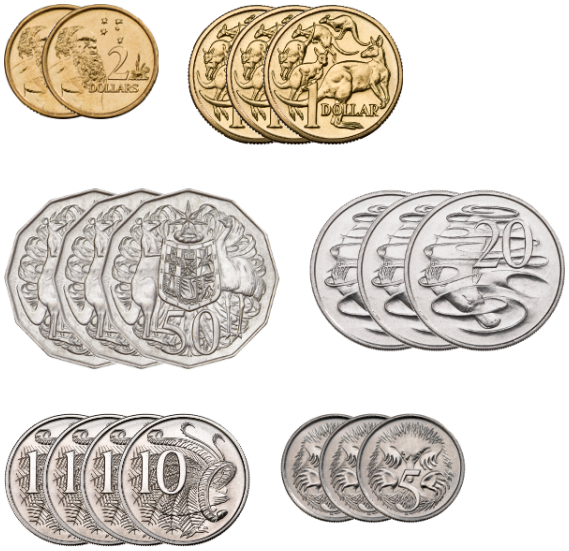

= ?

4.

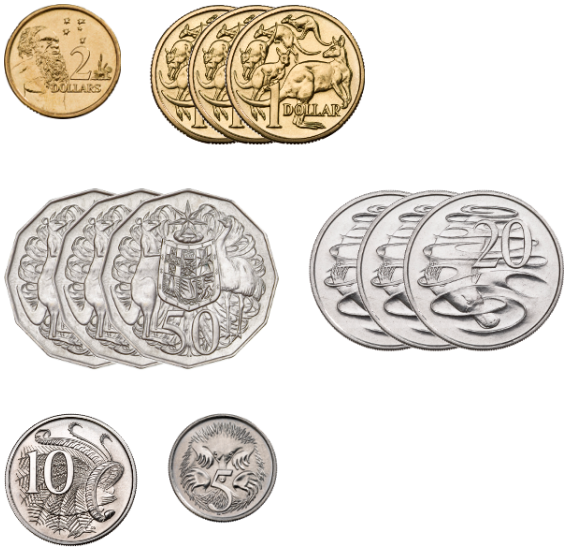

= ?

Permission to use Australian currency coin designs was obtained from the Royal Australian Mint.

Counting Coins (G) Answers

What is the value of each set of coins?

1.

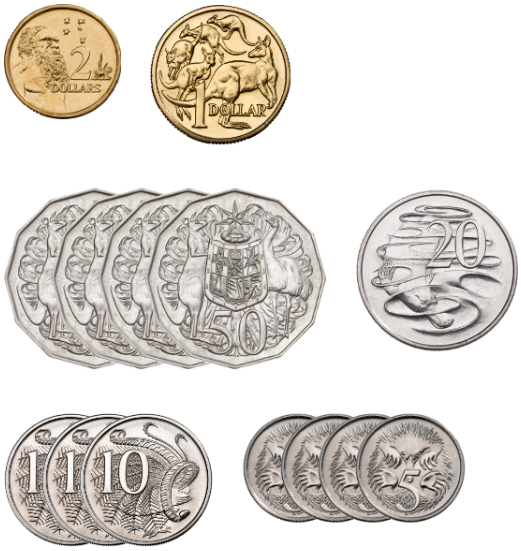

= $5.70

2.

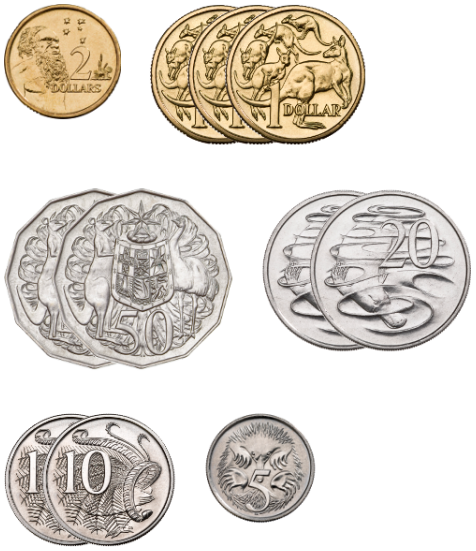

= $6.65

3.

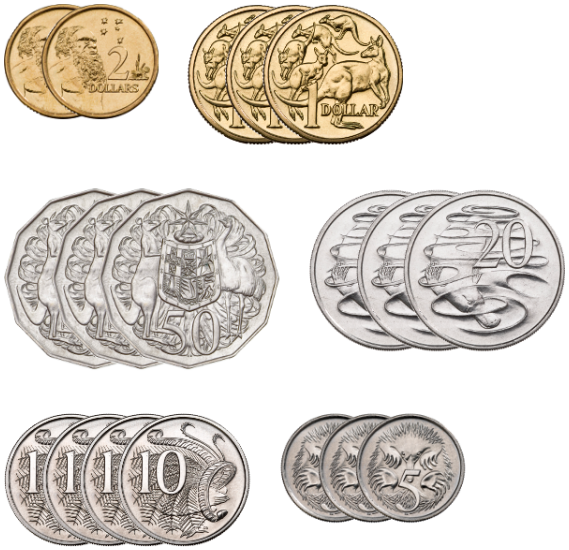

= $9.65

4.

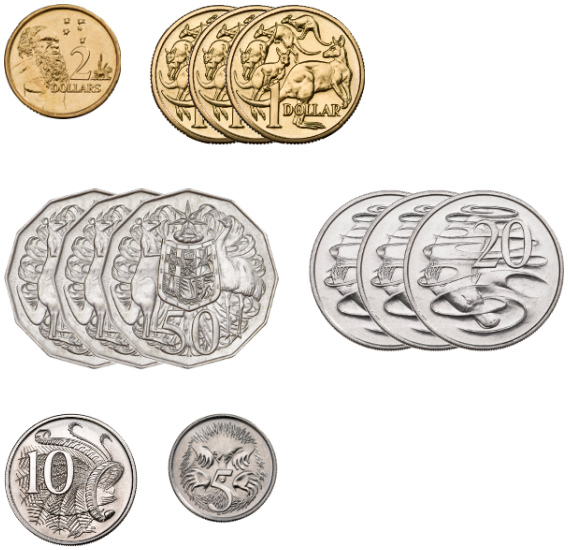

= $7.25

Permission to use Australian currency coin designs was obtained from the Royal Australian Mint.

Counting Coins (H)

What is the value of each set of coins?

1.

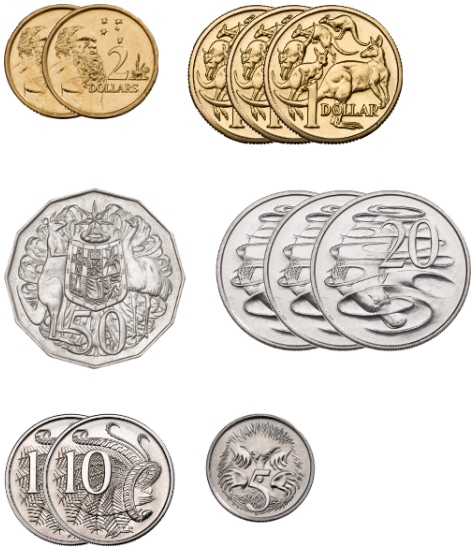

= ?

2.

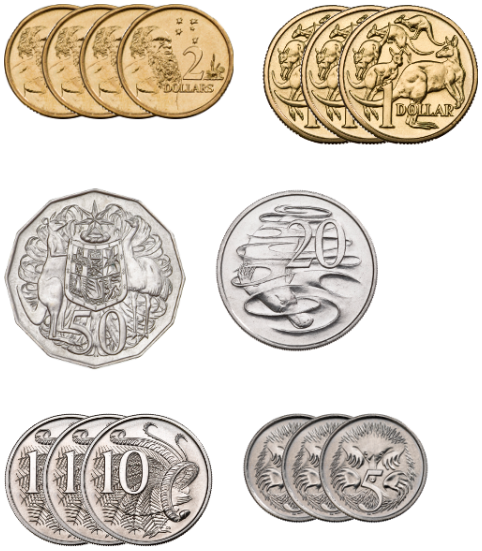

= ?

3.

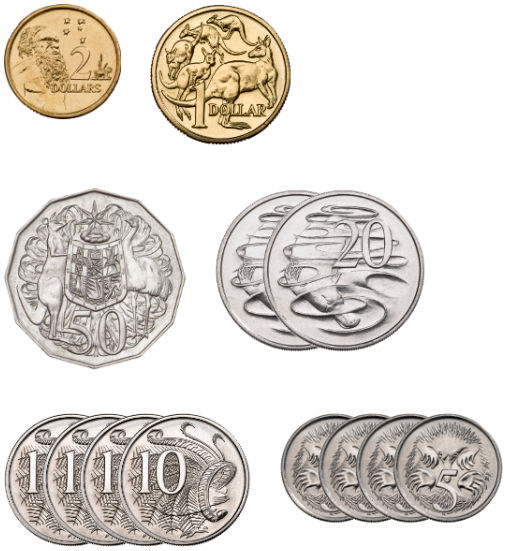

= ?

4.

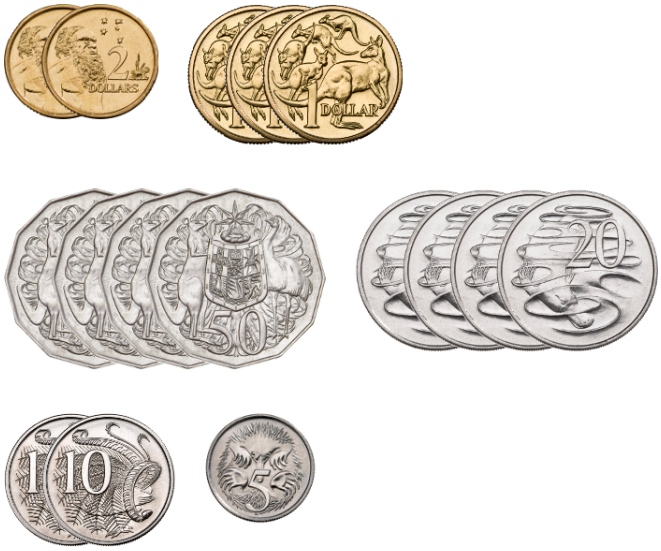

= ?

Permission to use Australian currency coin designs was obtained from the Royal Australian Mint.

Counting Coins (H) Answers

What is the value of each set of coins?

1.

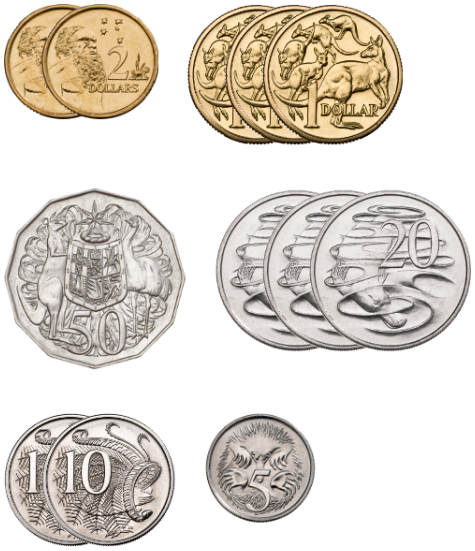

= $8.35

2.

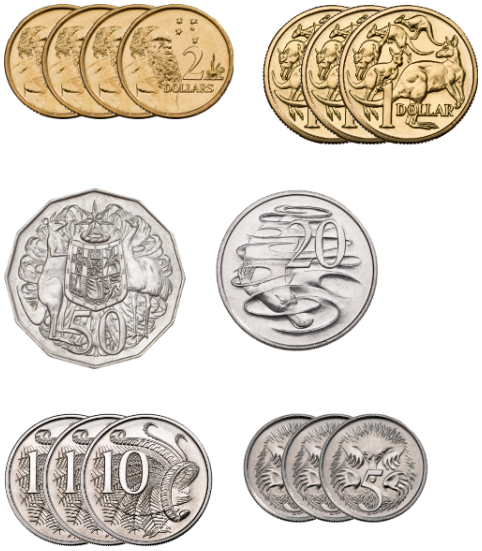

= $12.15

3.

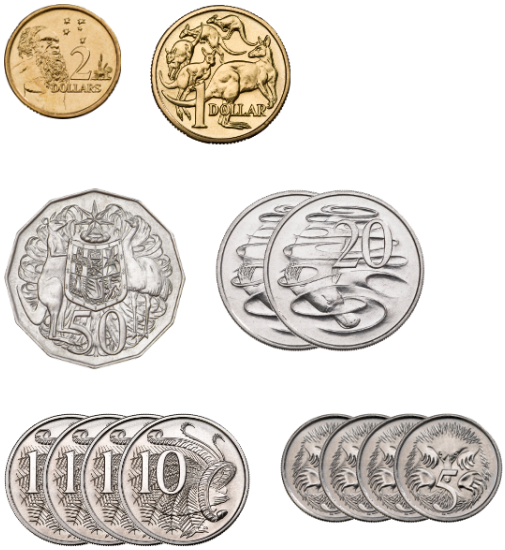

= $4.50

4.

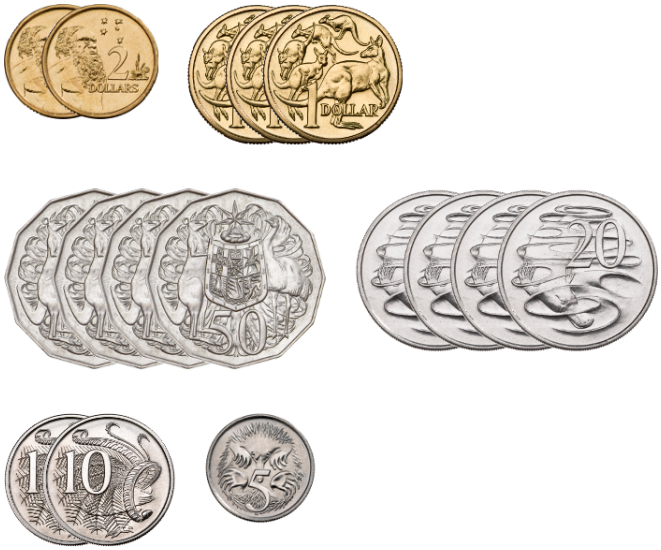

= $10.05

Permission to use Australian currency coin designs was obtained from the Royal Australian Mint.

Counting Coins (I)

What is the value of each set of coins?

1.

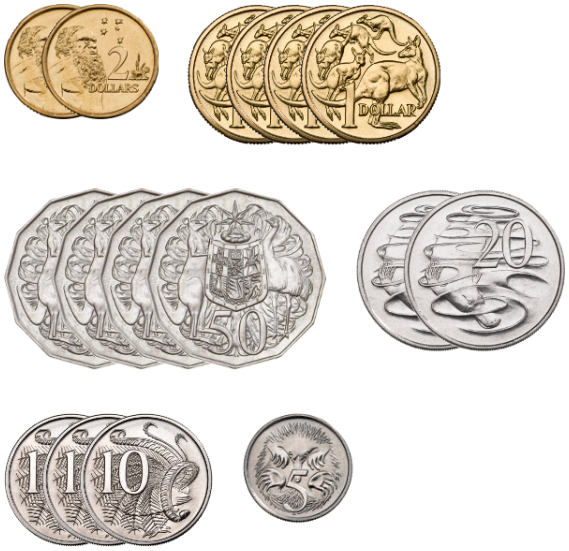

= ?

2.

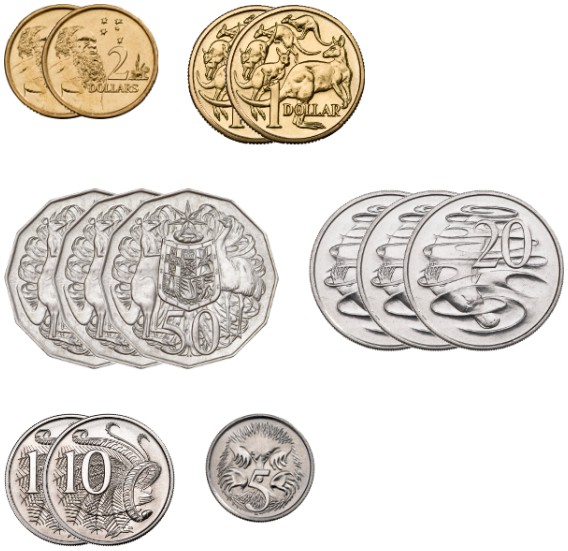

= ?

3.

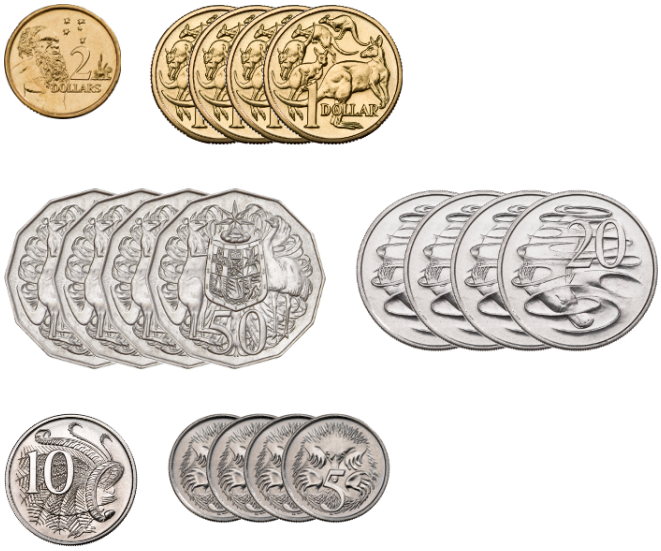

= ?

4.

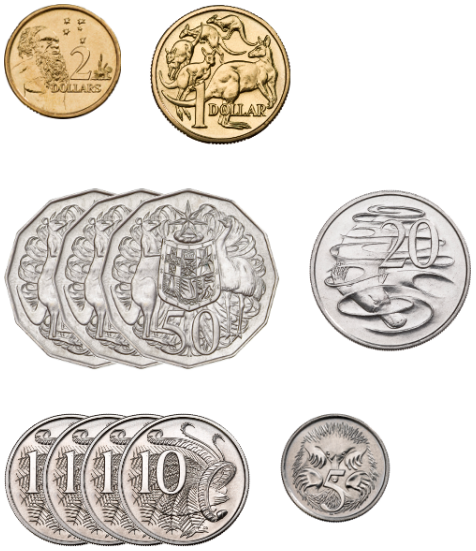

= ?

Permission to use Australian currency coin designs was obtained from the Royal Australian Mint.

Counting Coins (I) Answers

What is the value of each set of coins?

1.

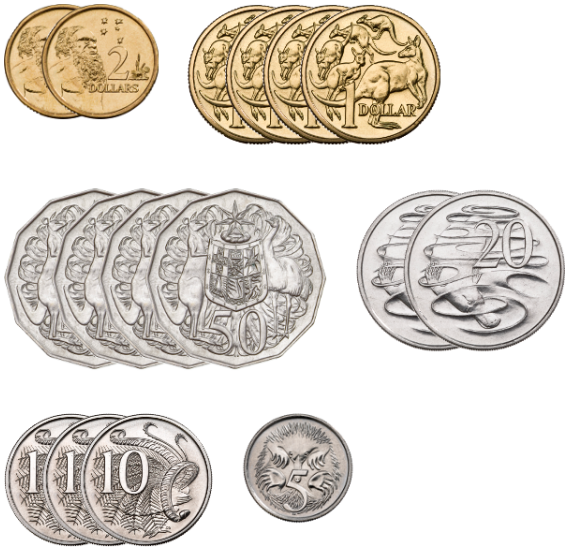

= $10.75

2.

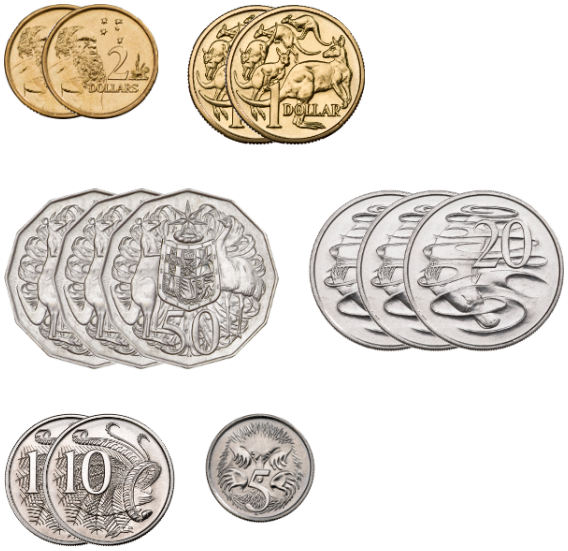

= $8.35

3.

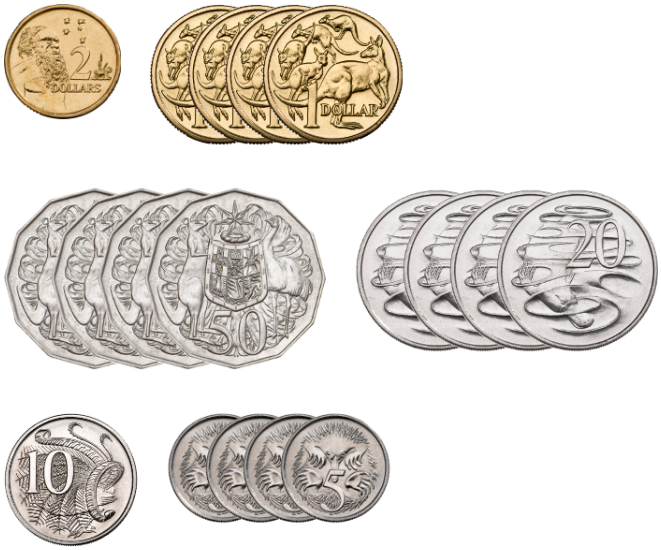

= $9.10

4.

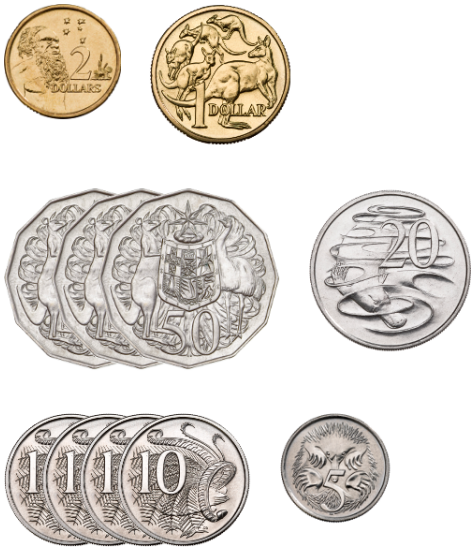

= $5.15

Permission to use Australian currency coin designs was obtained from the Royal Australian Mint.

Counting Coins (J)

What is the value of each set of coins?

1.

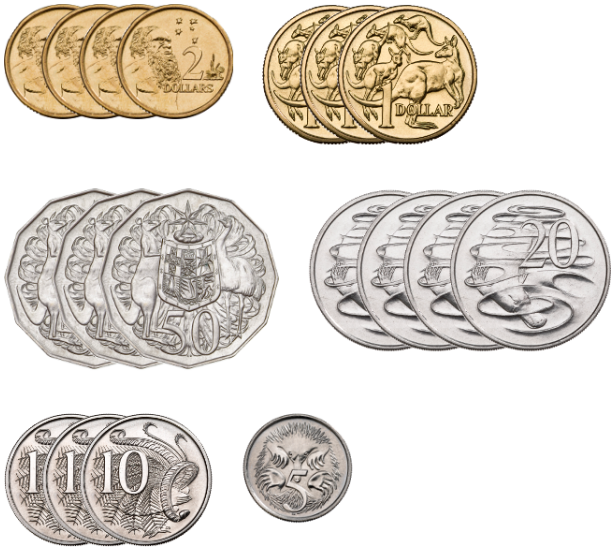

= ?

2.

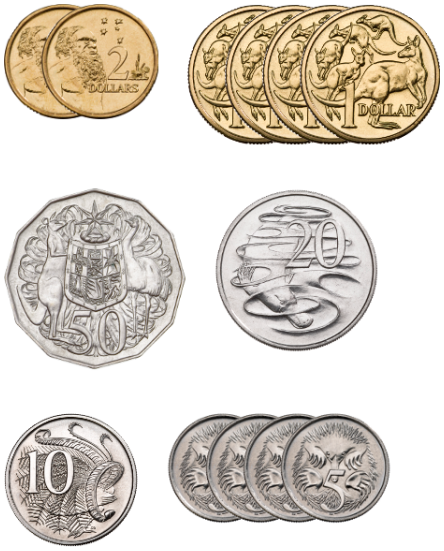

= ?

3.

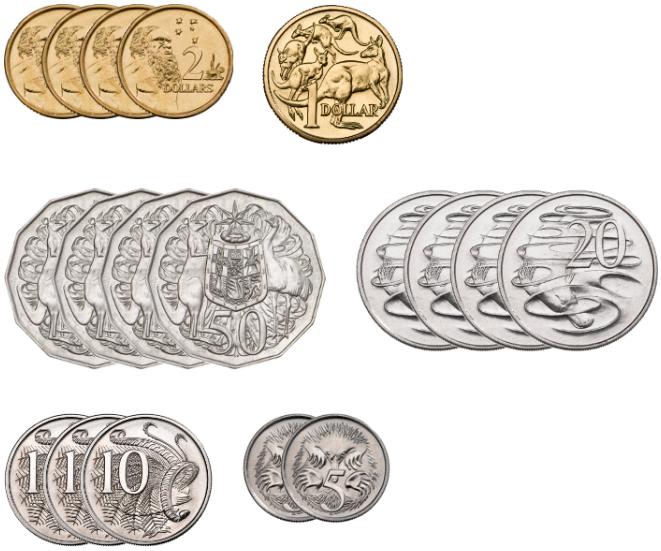

= ?

4.

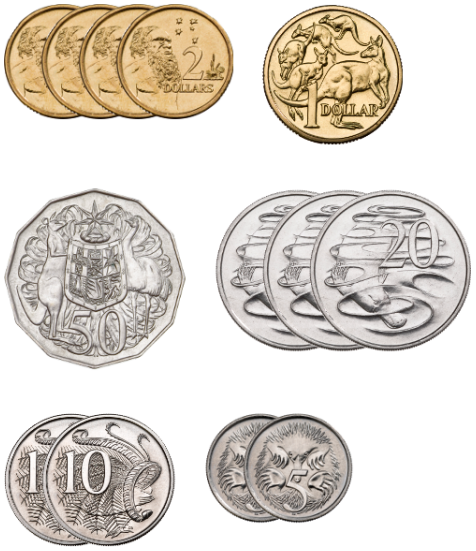

= ?

Permission to use Australian currency coin designs was obtained from the Royal Australian Mint.

Counting Coins (J) Answers

What is the value of each set of coins?

1.

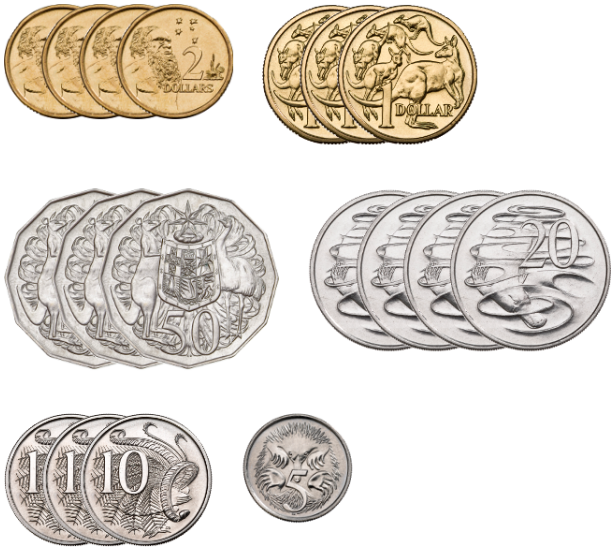

= $13.65

2.

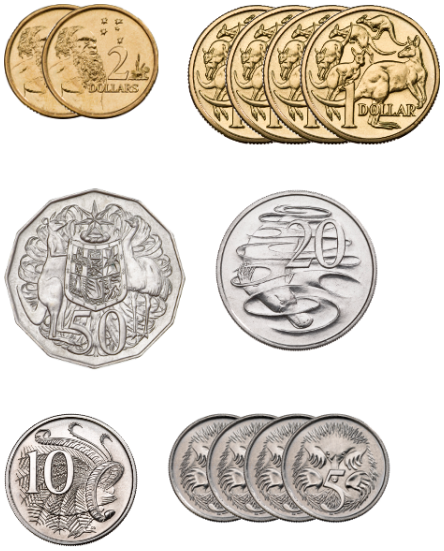

= $9.00

3.

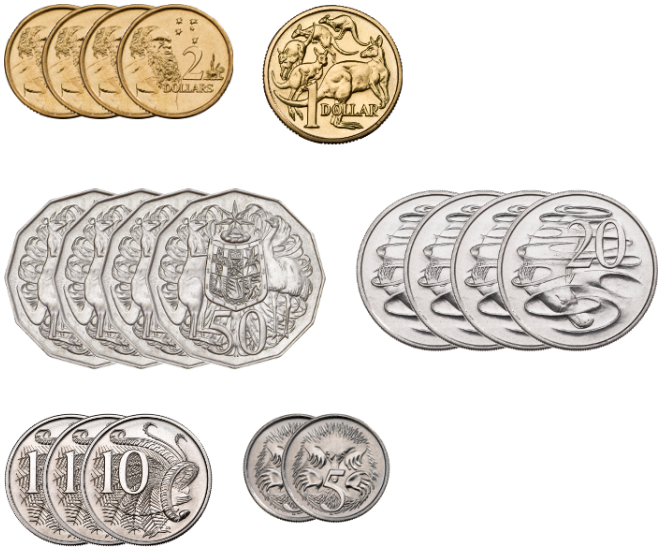

= $12.20

4.

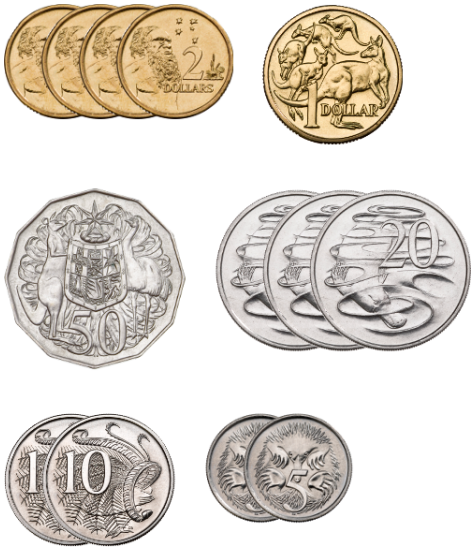

= $10.40

Permission to use Australian currency coin designs was obtained from the Royal Australian Mint.