Counting Canadian Coins (B)

What is the value of each set of coins?

1.

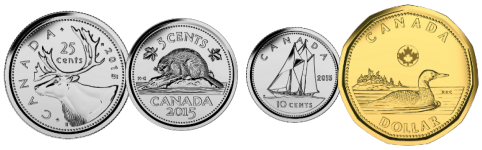

$ _____

2.

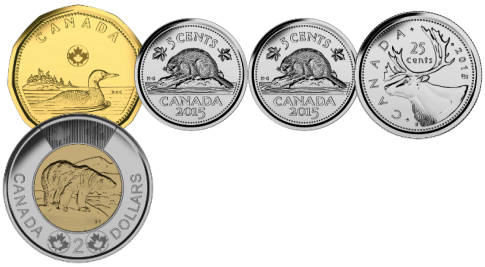

$ _____

3.

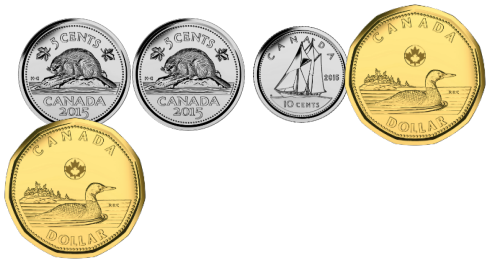

$ _____

4.

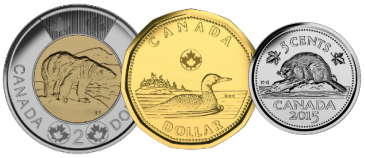

$ _____

5.

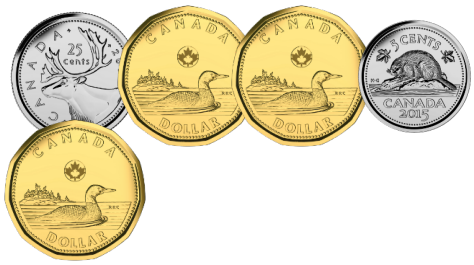

$ _____

6.

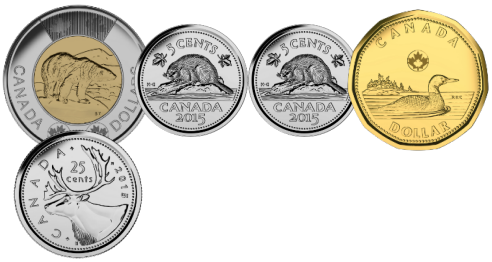

$ _____

Coin Images ©2015 Royal Canadian Mint -- All Rights Reserved

Counting Canadian Coins (B) Answers

What is the value of each set of coins?

1.

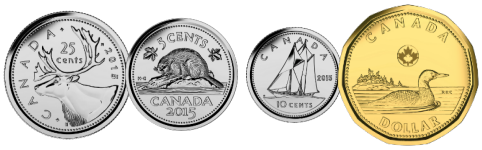

$1.40

2.

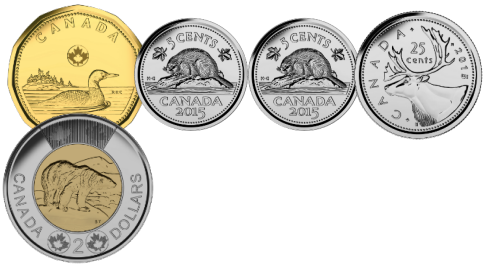

$3.35

3.

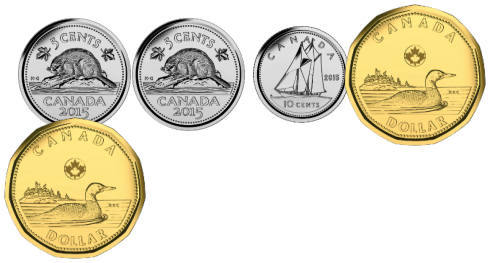

$2.20

4.

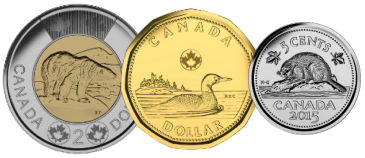

$3.05

5.

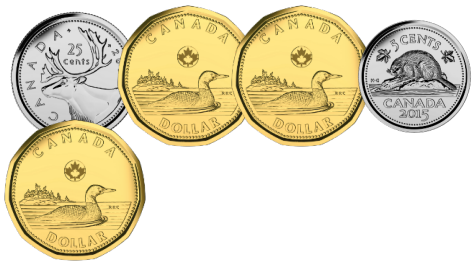

$3.30

6.

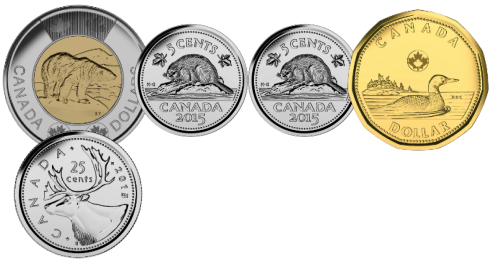

$3.35

Coin Images ©2015 Royal Canadian Mint -- All Rights Reserved