Counting Canadian Coins (E)

What is the value of each set of coins?

1.

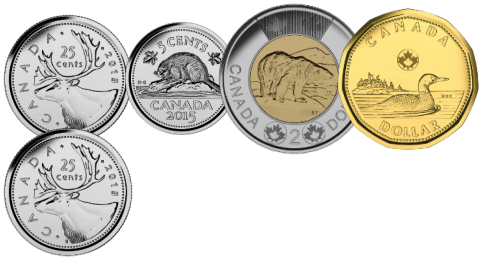

$ _____

2.

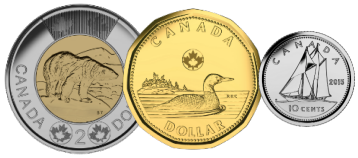

$ _____

3.

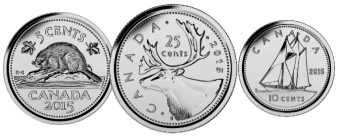

$ _____

4.

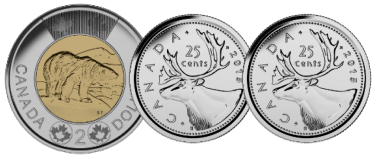

$ _____

5.

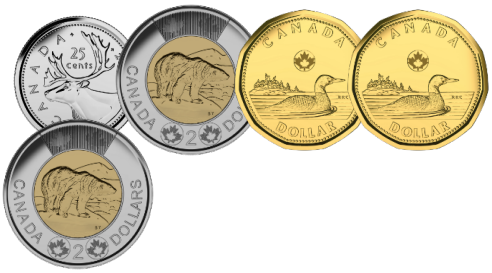

$ _____

6.

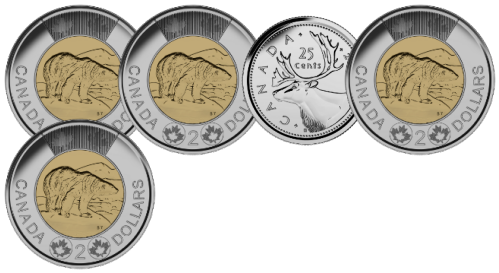

$ _____

Coin Images ©2015 Royal Canadian Mint -- All Rights Reserved

Counting Canadian Coins (E) Answers

What is the value of each set of coins?

1.

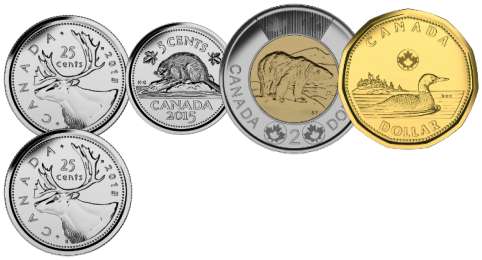

$3.55

2.

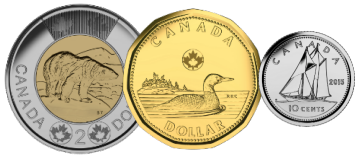

$3.10

3.

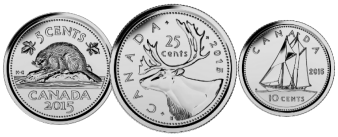

$0.40

4.

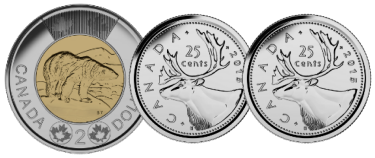

$2.50

5.

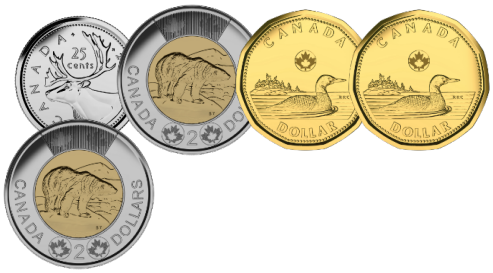

$6.25

6.

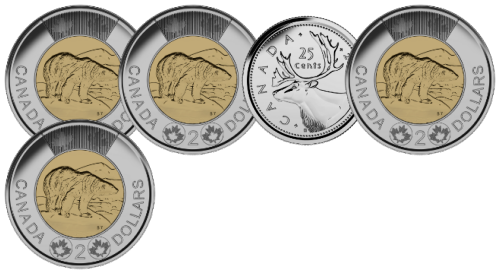

$8.25

Coin Images ©2015 Royal Canadian Mint -- All Rights Reserved