Counting Canadian Coins (G)

What is the value of each set of coins?

1.

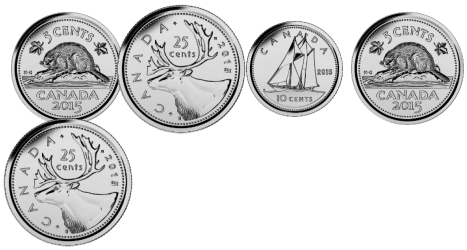

$ _____

2.

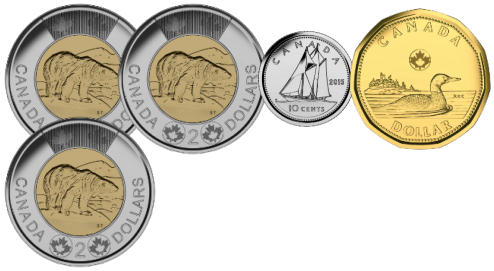

$ _____

3.

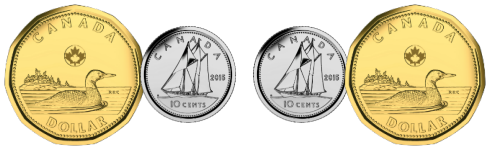

$ _____

4.

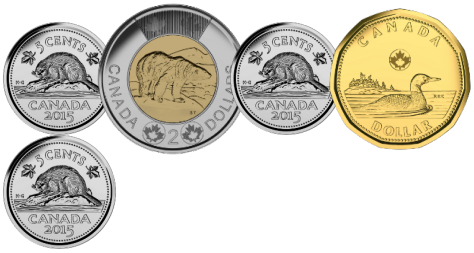

$ _____

5.

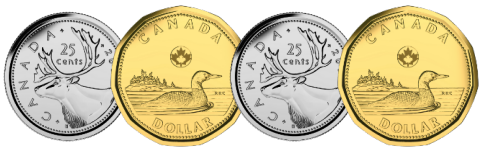

$ _____

6.

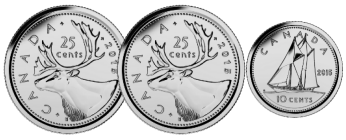

$ _____

Coin Images ©2015 Royal Canadian Mint -- All Rights Reserved

Counting Canadian Coins (G) Answers

What is the value of each set of coins?

1.

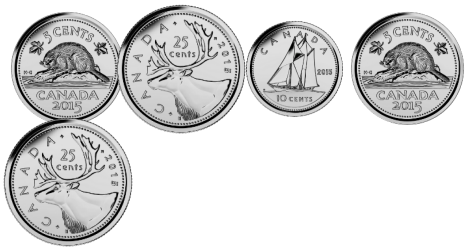

$0.70

2.

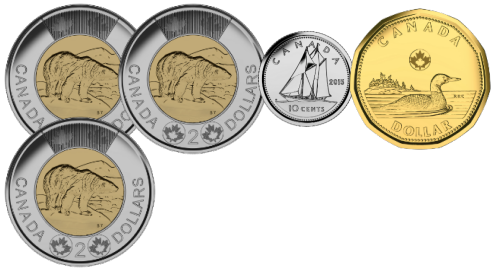

$7.10

3.

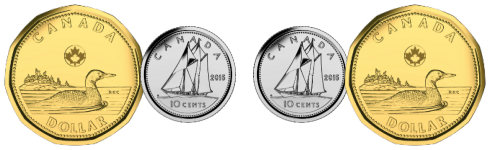

$2.20

4.

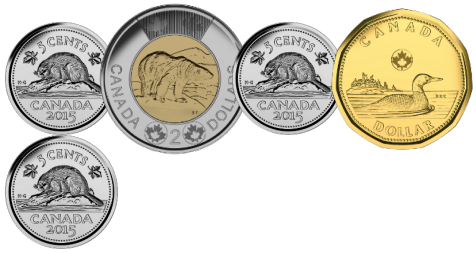

$3.15

5.

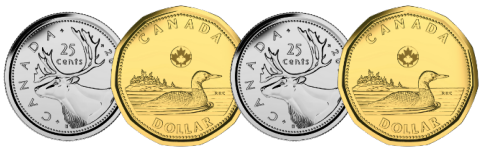

$2.50

6.

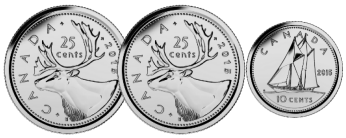

$0.60

Coin Images ©2015 Royal Canadian Mint -- All Rights Reserved