Counting Canadian Coins (H)

What is the value of each set of coins?

1.

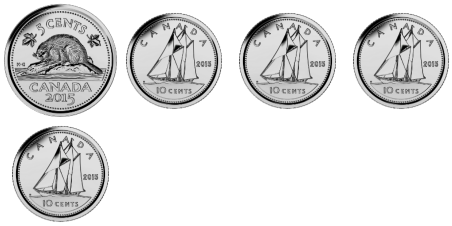

$ _____

2.

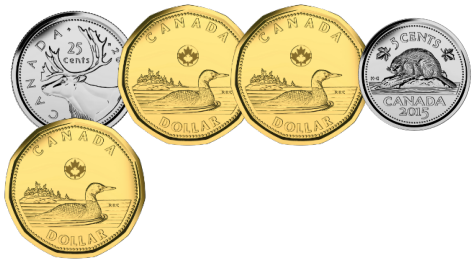

$ _____

3.

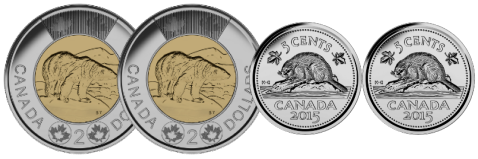

$ _____

4.

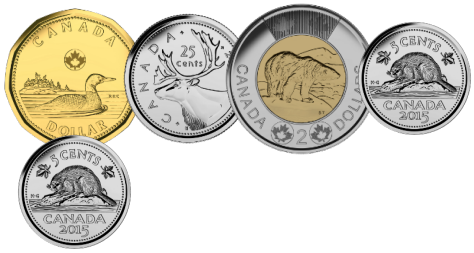

$ _____

5.

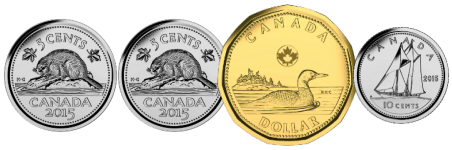

$ _____

6.

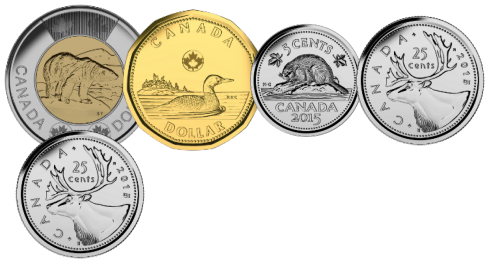

$ _____

Coin Images ©2015 Royal Canadian Mint -- All Rights Reserved

Counting Canadian Coins (H) Answers

What is the value of each set of coins?

1.

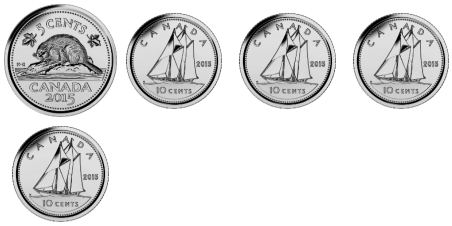

$0.45

2.

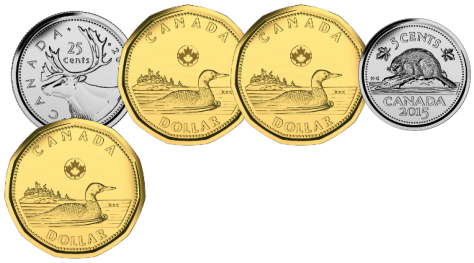

$3.30

3.

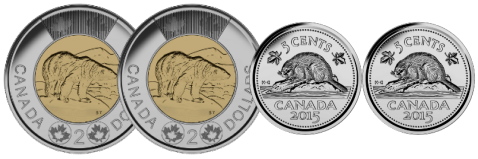

$4.10

4.

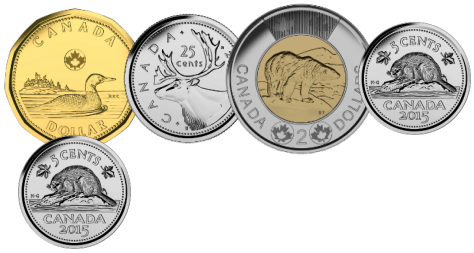

$3.35

5.

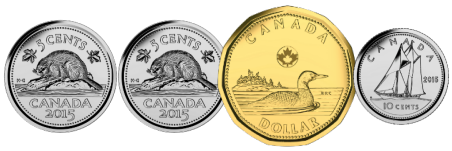

$1.20

6.

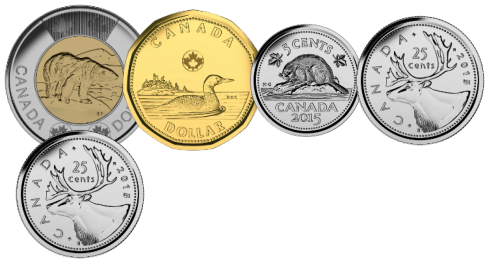

$3.55

Coin Images ©2015 Royal Canadian Mint -- All Rights Reserved