Counting Canadian Coins (I)

What is the value of each set of coins?

1.

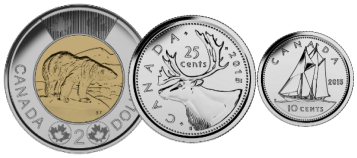

$ _____

2.

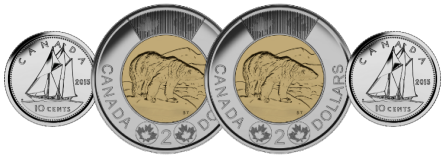

$ _____

3.

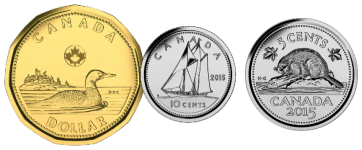

$ _____

4.

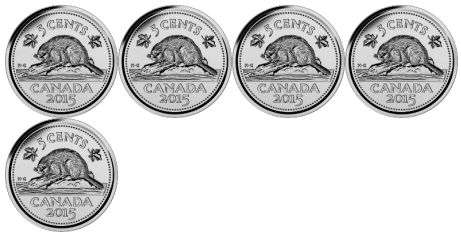

$ _____

5.

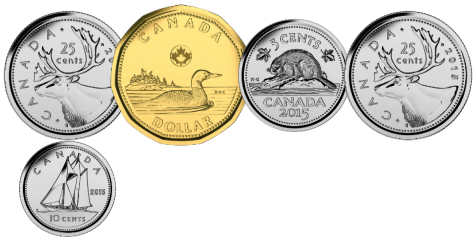

$ _____

6.

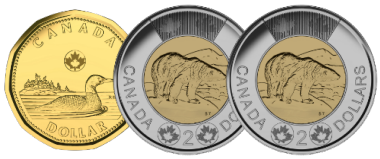

$ _____

Coin Images ©2015 Royal Canadian Mint -- All Rights Reserved

Counting Canadian Coins (I) Answers

What is the value of each set of coins?

1.

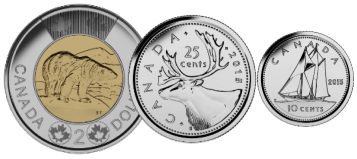

$2.35

2.

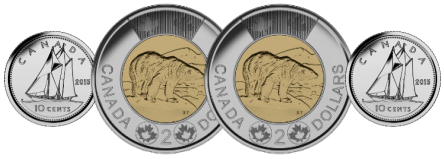

$4.20

3.

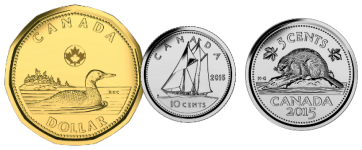

$1.15

4.

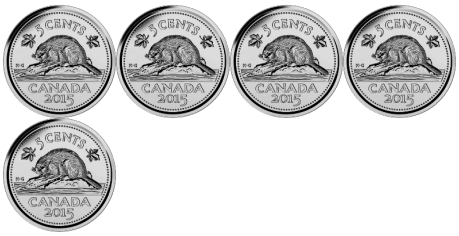

$0.25

5.

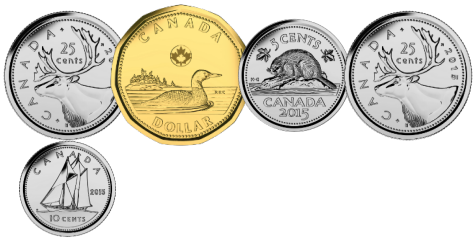

$1.65

6.

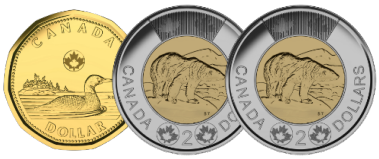

$5.00

Coin Images ©2015 Royal Canadian Mint -- All Rights Reserved