Counting Australian Coins (A)

What is the value of each set of coins?

1.

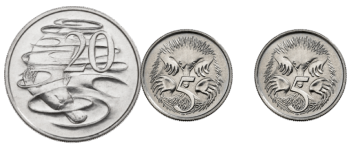

$ _____

2.

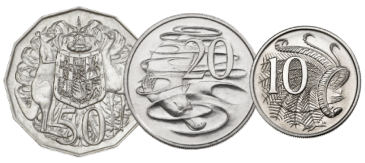

$ _____

3.

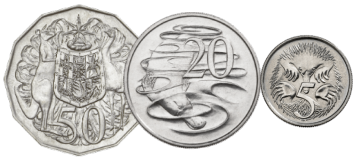

$ _____

4.

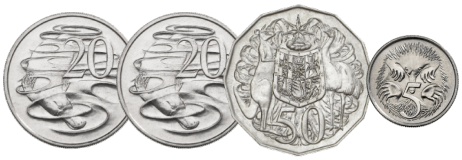

$ _____

5.

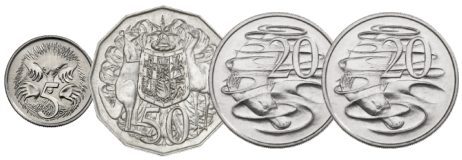

$ _____

6.

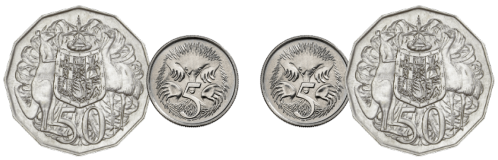

$ _____

Permission to use Australian currency coin designs was obtained from the Royal Australian Mint