Counting Australian Coins (B)

What is the value of each set of coins?

1.

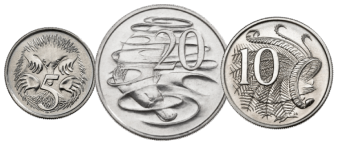

$ _____

2.

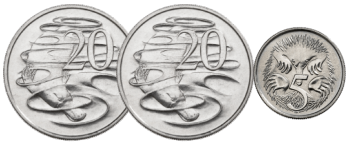

$ _____

3.

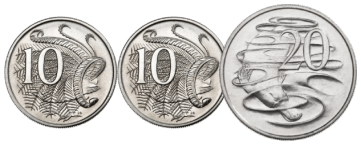

$ _____

4.

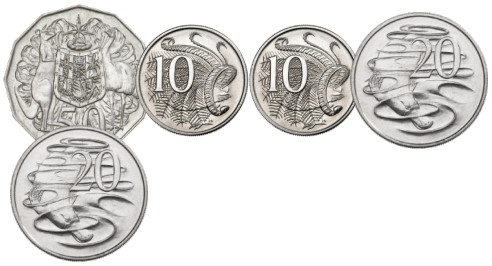

$ _____

5.

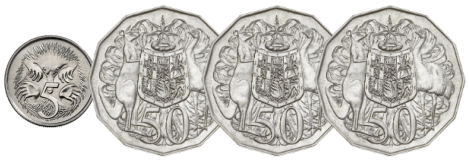

$ _____

6.

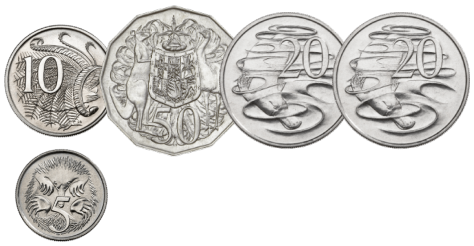

$ _____

Permission to use Australian currency coin designs was obtained from the Royal Australian Mint

Counting Australian Coins (B) Answers

What is the value of each set of coins?

1.

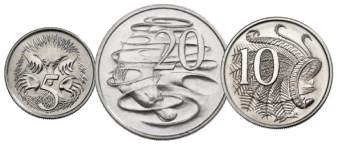

$0.35

2.

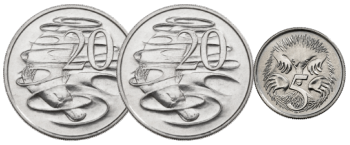

$0.45

3.

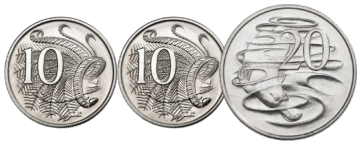

$0.40

4.

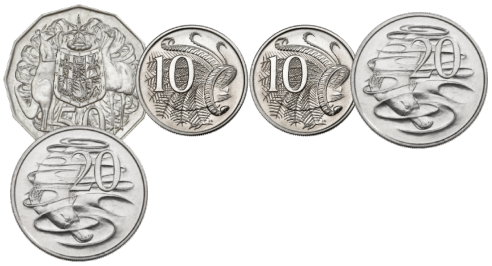

$1.10

5.

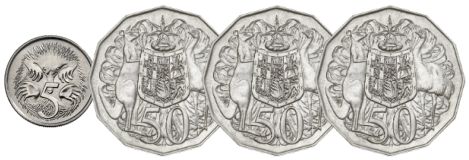

$1.55

6.

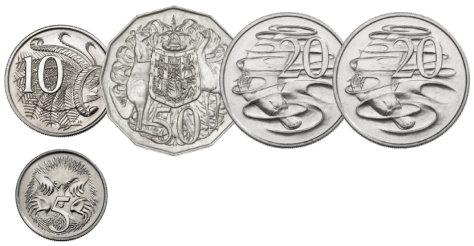

$1.05

Permission to use Australian currency coin designs was obtained from the Royal Australian Mint