Counting Australian Coins (A)

What is the value of each set of coins?

1.

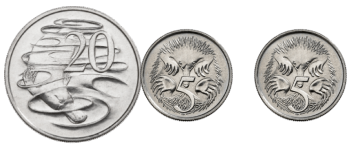

$ _____

2.

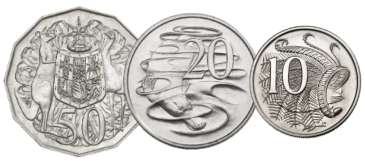

$ _____

3.

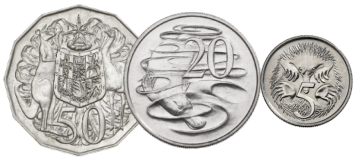

$ _____

4.

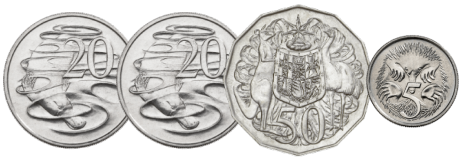

$ _____

5.

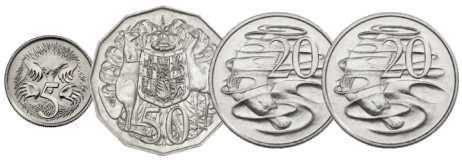

$ _____

6.

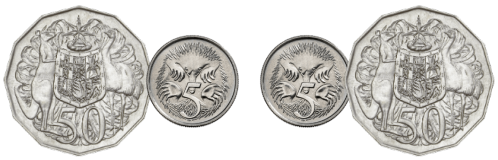

$ _____

Permission to use Australian currency coin designs was obtained from the Royal Australian Mint

Counting Australian Coins (A) Answers

What is the value of each set of coins?

1.

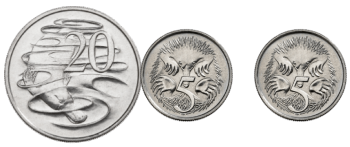

$0.30

2.

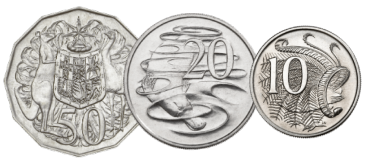

$0.80

3.

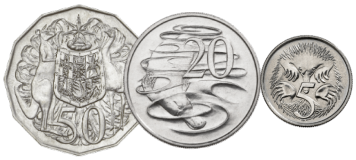

$0.75

4.

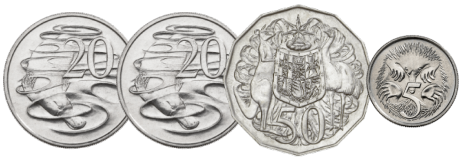

$0.95

5.

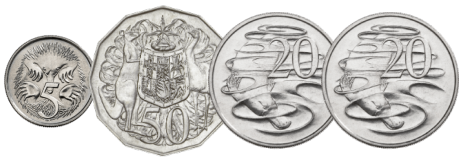

$0.95

6.

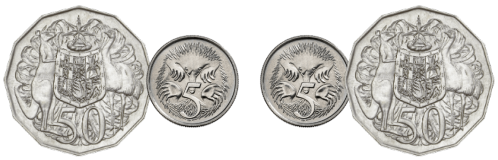

$1.10

Permission to use Australian currency coin designs was obtained from the Royal Australian Mint

Counting Australian Coins (B)

What is the value of each set of coins?

1.

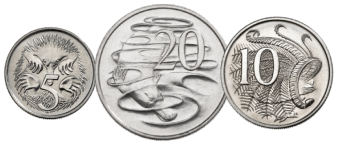

$ _____

2.

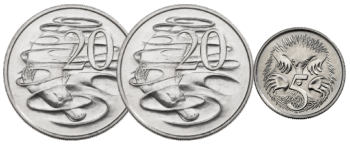

$ _____

3.

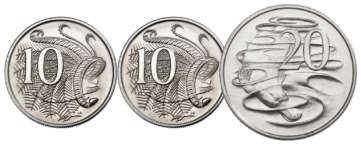

$ _____

4.

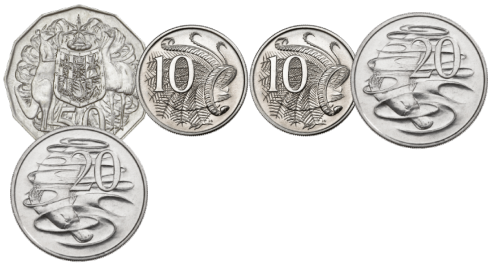

$ _____

5.

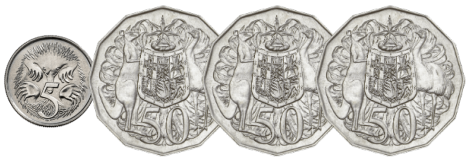

$ _____

6.

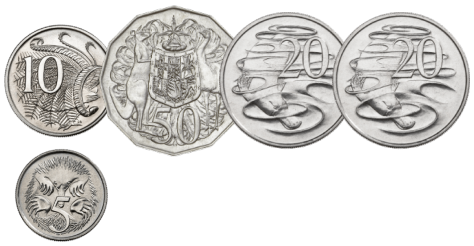

$ _____

Permission to use Australian currency coin designs was obtained from the Royal Australian Mint

Counting Australian Coins (B) Answers

What is the value of each set of coins?

1.

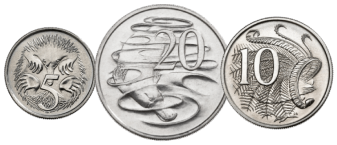

$0.35

2.

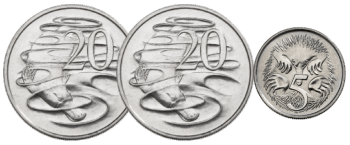

$0.45

3.

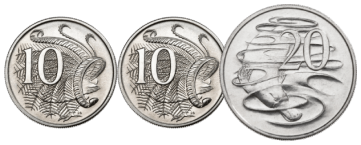

$0.40

4.

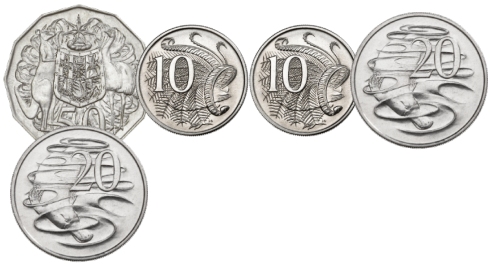

$1.10

5.

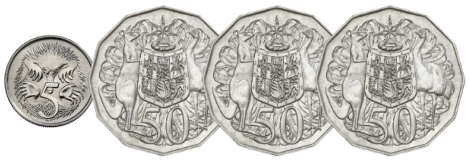

$1.55

6.

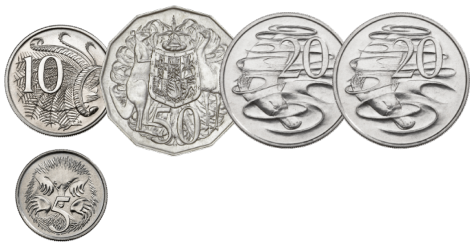

$1.05

Permission to use Australian currency coin designs was obtained from the Royal Australian Mint

Counting Australian Coins (C)

What is the value of each set of coins?

1.

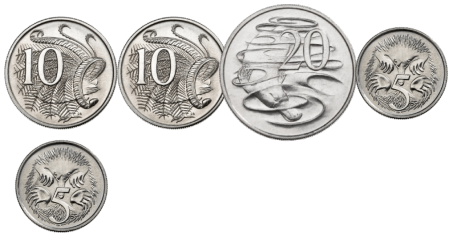

$ _____

2.

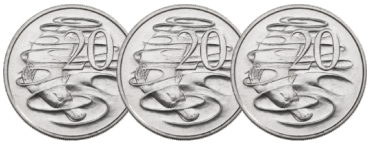

$ _____

3.

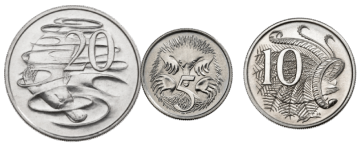

$ _____

4.

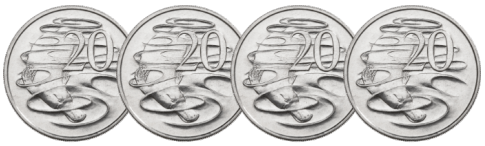

$ _____

5.

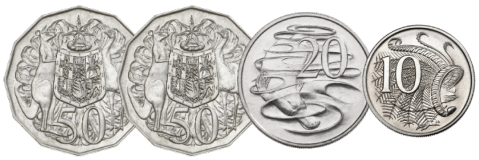

$ _____

6.

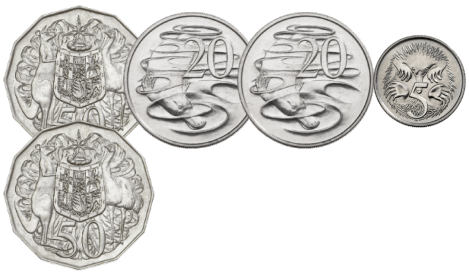

$ _____

Permission to use Australian currency coin designs was obtained from the Royal Australian Mint

Counting Australian Coins (C) Answers

What is the value of each set of coins?

1.

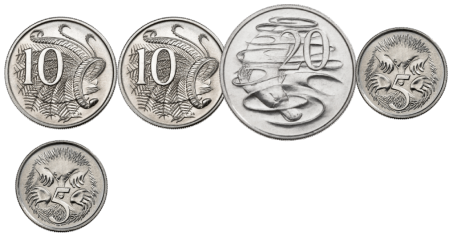

$0.50

2.

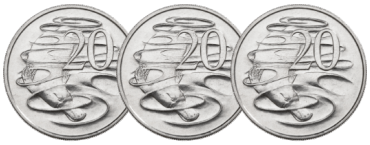

$0.60

3.

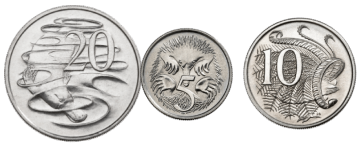

$0.35

4.

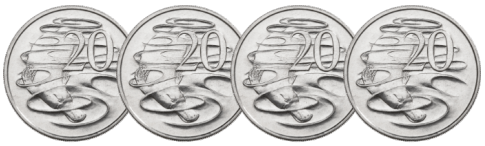

$0.80

5.

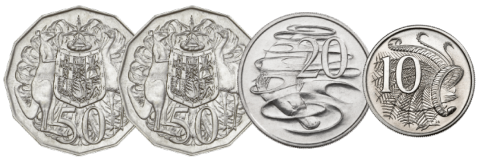

$1.30

6.

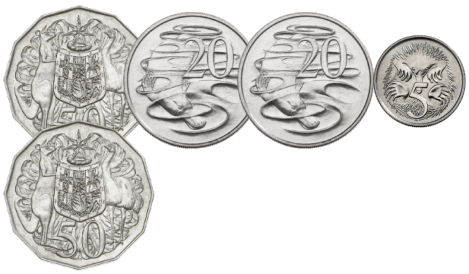

$1.45

Permission to use Australian currency coin designs was obtained from the Royal Australian Mint

Counting Australian Coins (D)

What is the value of each set of coins?

1.

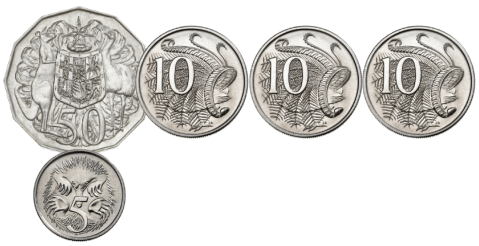

$ _____

2.

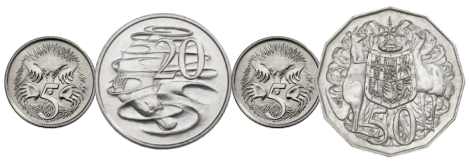

$ _____

3.

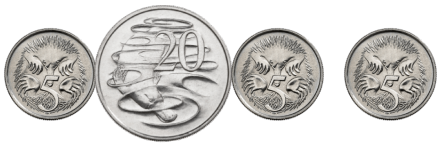

$ _____

4.

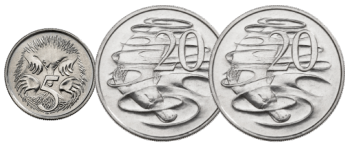

$ _____

5.

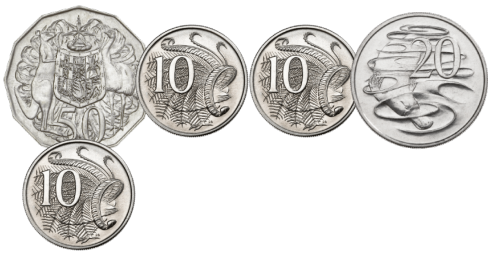

$ _____

6.

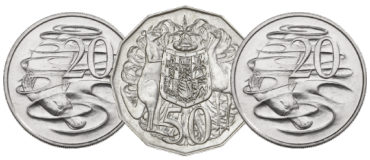

$ _____

Permission to use Australian currency coin designs was obtained from the Royal Australian Mint

Counting Australian Coins (D) Answers

What is the value of each set of coins?

1.

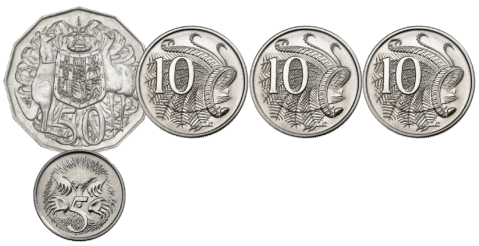

$0.85

2.

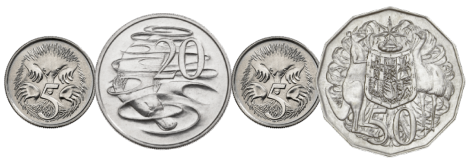

$0.80

3.

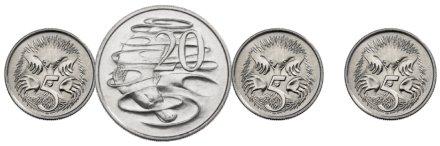

$0.35

4.

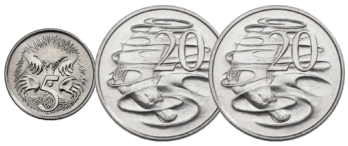

$0.45

5.

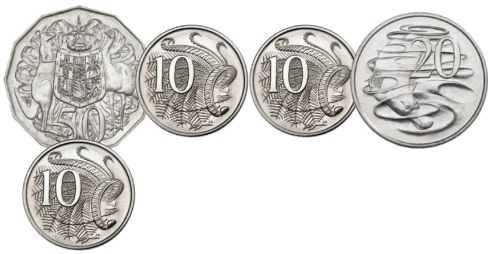

$1.00

6.

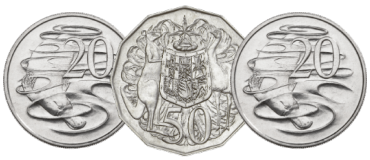

$0.90

Permission to use Australian currency coin designs was obtained from the Royal Australian Mint

Counting Australian Coins (E)

What is the value of each set of coins?

1.

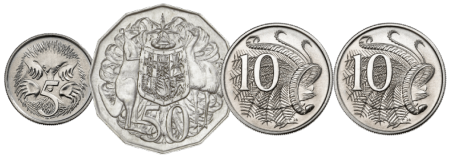

$ _____

2.

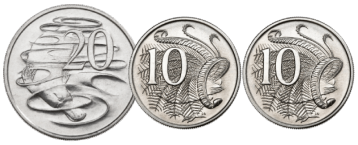

$ _____

3.

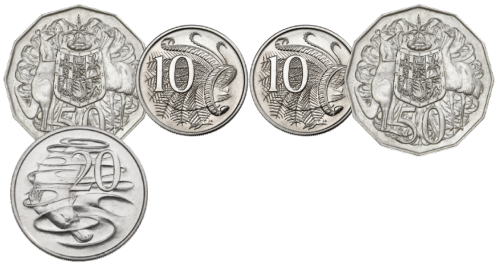

$ _____

4.

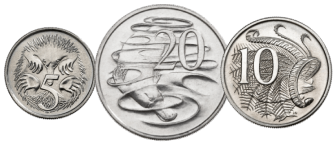

$ _____

5.

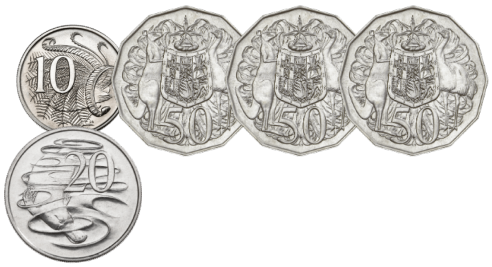

$ _____

6.

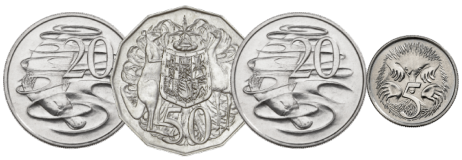

$ _____

Permission to use Australian currency coin designs was obtained from the Royal Australian Mint

Counting Australian Coins (E) Answers

What is the value of each set of coins?

1.

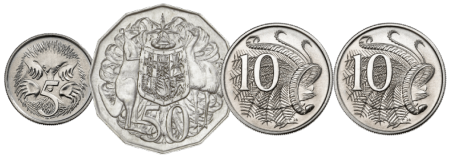

$0.75

2.

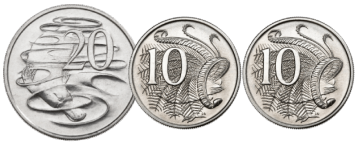

$0.40

3.

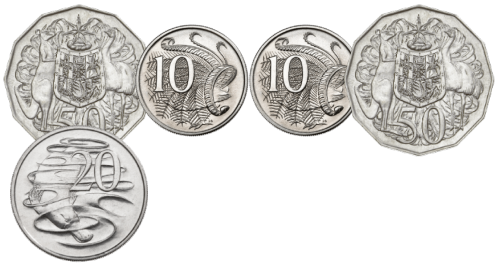

$1.40

4.

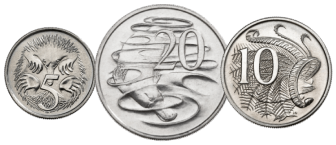

$0.35

5.

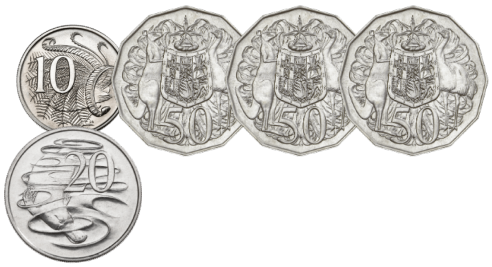

$1.80

6.

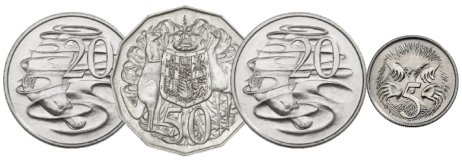

$0.95

Permission to use Australian currency coin designs was obtained from the Royal Australian Mint

Counting Australian Coins (F)

What is the value of each set of coins?

1.

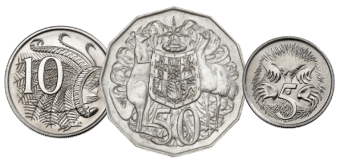

$ _____

2.

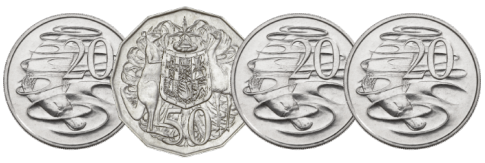

$ _____

3.

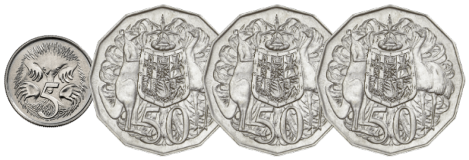

$ _____

4.

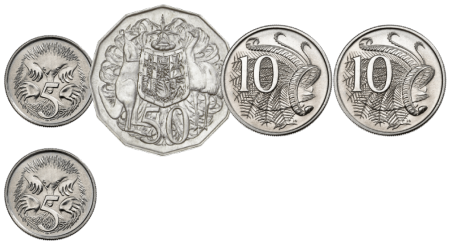

$ _____

5.

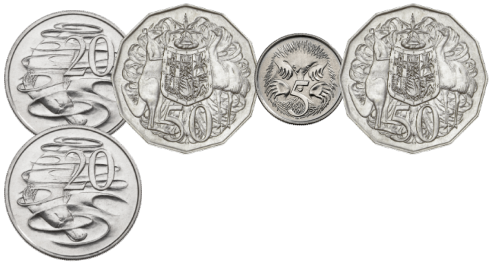

$ _____

6.

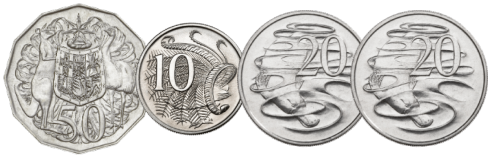

$ _____

Permission to use Australian currency coin designs was obtained from the Royal Australian Mint

Counting Australian Coins (F) Answers

What is the value of each set of coins?

1.

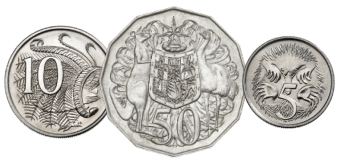

$0.65

2.

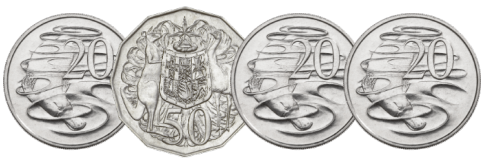

$1.10

3.

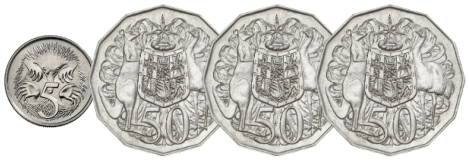

$1.55

4.

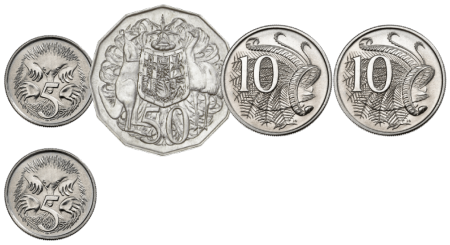

$0.80

5.

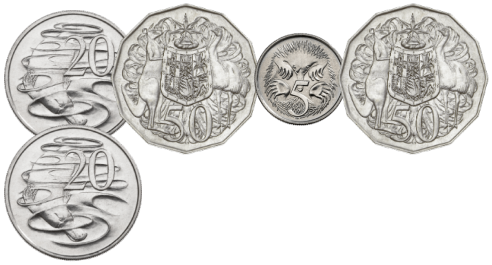

$1.45

6.

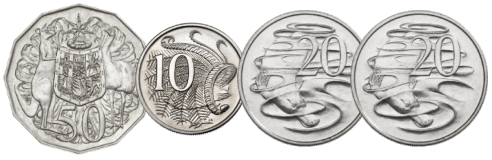

$1.00

Permission to use Australian currency coin designs was obtained from the Royal Australian Mint

Counting Australian Coins (G)

What is the value of each set of coins?

1.

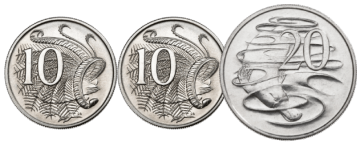

$ _____

2.

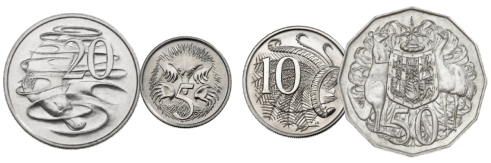

$ _____

3.

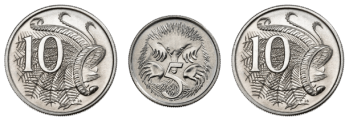

$ _____

4.

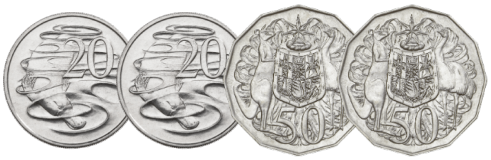

$ _____

5.

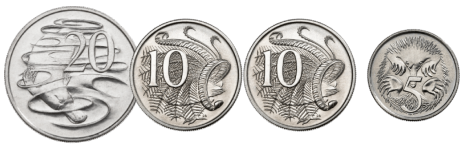

$ _____

6.

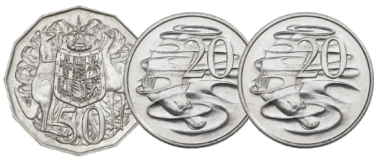

$ _____

Permission to use Australian currency coin designs was obtained from the Royal Australian Mint

Counting Australian Coins (G) Answers

What is the value of each set of coins?

1.

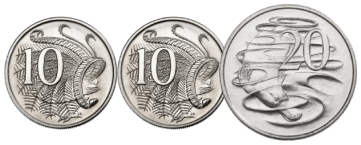

$0.40

2.

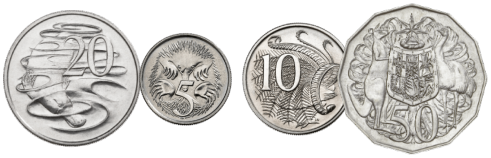

$0.85

3.

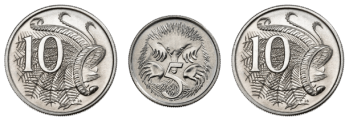

$0.25

4.

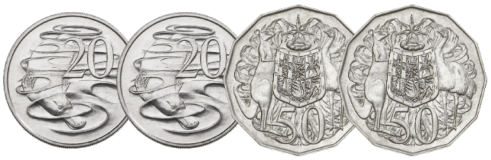

$1.40

5.

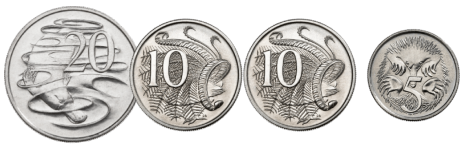

$0.45

6.

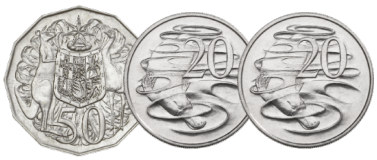

$0.90

Permission to use Australian currency coin designs was obtained from the Royal Australian Mint

Counting Australian Coins (H)

What is the value of each set of coins?

1.

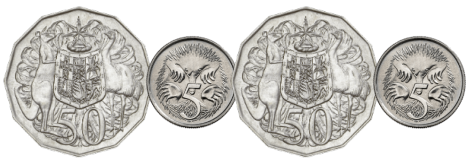

$ _____

2.

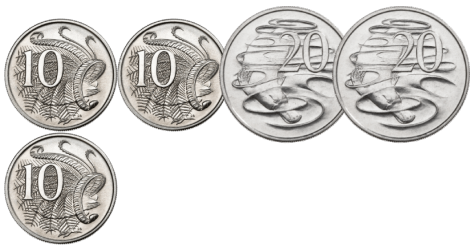

$ _____

3.

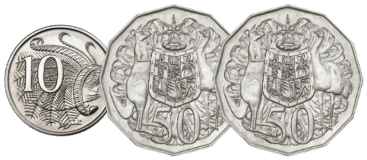

$ _____

4.

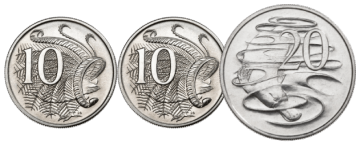

$ _____

5.

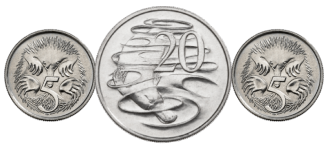

$ _____

6.

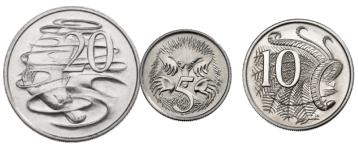

$ _____

Permission to use Australian currency coin designs was obtained from the Royal Australian Mint

Counting Australian Coins (H) Answers

What is the value of each set of coins?

1.

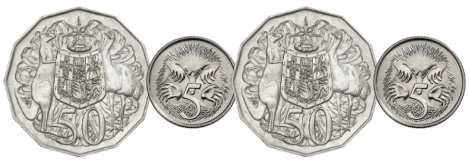

$1.10

2.

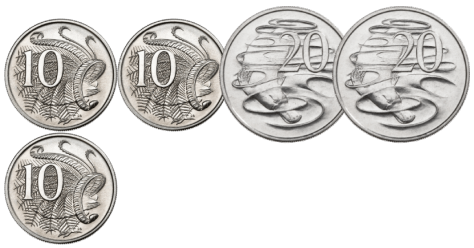

$0.70

3.

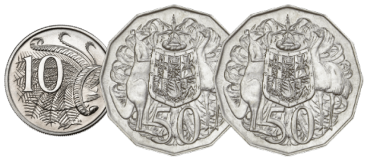

$1.10

4.

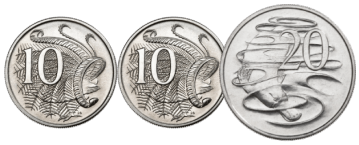

$0.40

5.

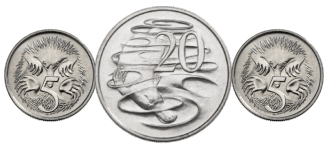

$0.30

6.

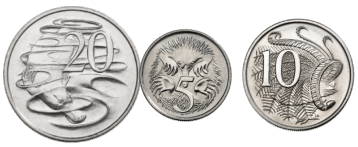

$0.35

Permission to use Australian currency coin designs was obtained from the Royal Australian Mint

Counting Australian Coins (I)

What is the value of each set of coins?

1.

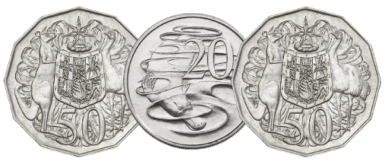

$ _____

2.

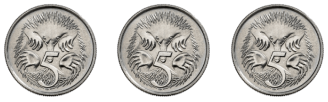

$ _____

3.

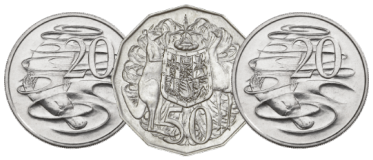

$ _____

4.

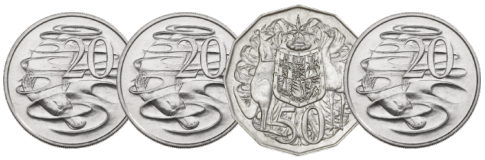

$ _____

5.

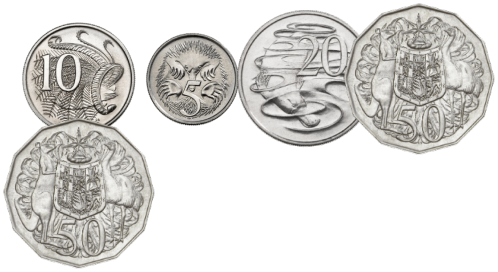

$ _____

6.

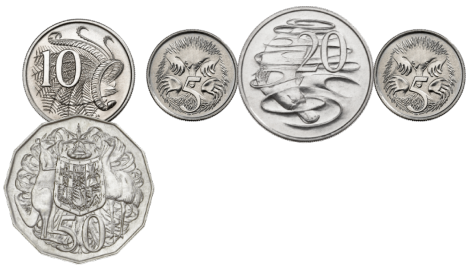

$ _____

Permission to use Australian currency coin designs was obtained from the Royal Australian Mint

Counting Australian Coins (I) Answers

What is the value of each set of coins?

1.

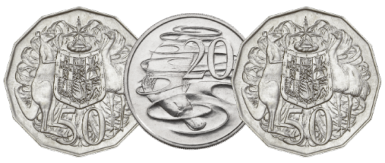

$1.20

2.

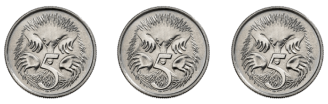

$0.15

3.

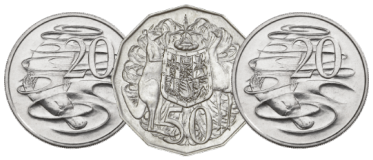

$0.90

4.

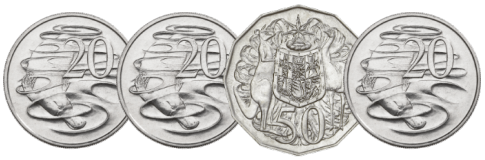

$1.10

5.

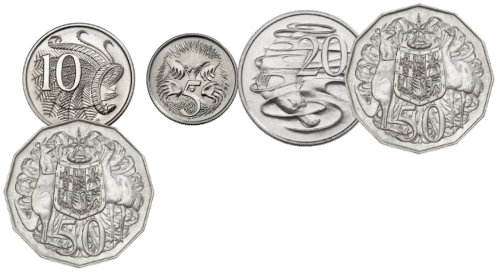

$1.35

6.

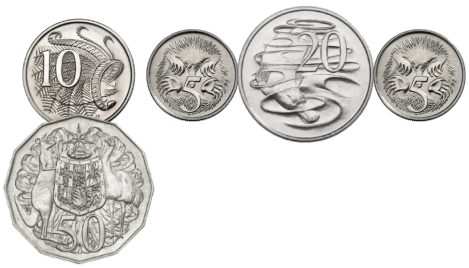

$0.90

Permission to use Australian currency coin designs was obtained from the Royal Australian Mint

Counting Australian Coins (J)

What is the value of each set of coins?

1.

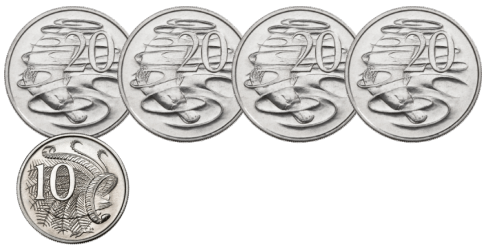

$ _____

2.

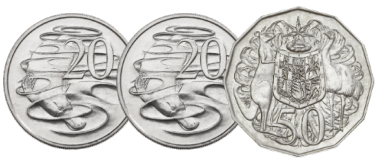

$ _____

3.

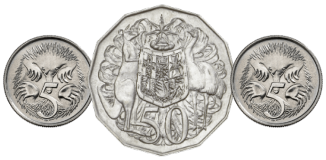

$ _____

4.

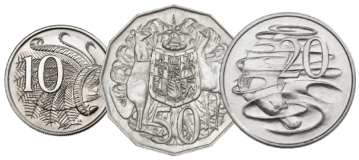

$ _____

5.

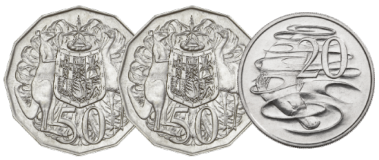

$ _____

6.

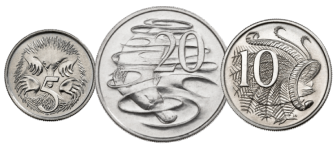

$ _____

Permission to use Australian currency coin designs was obtained from the Royal Australian Mint

Counting Australian Coins (J) Answers

What is the value of each set of coins?

1.

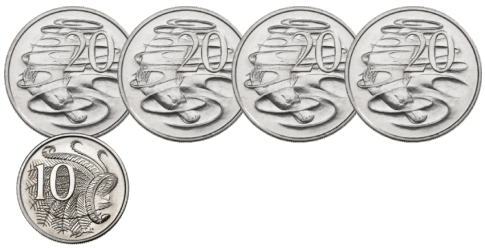

$0.90

2.

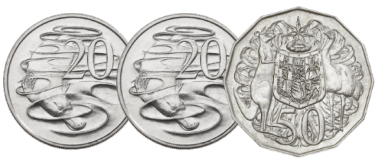

$0.90

3.

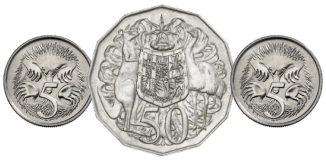

$0.60

4.

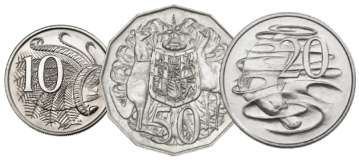

$0.80

5.

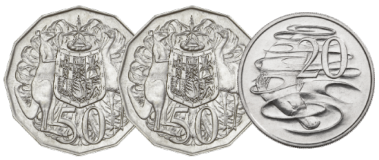

$1.20

6.

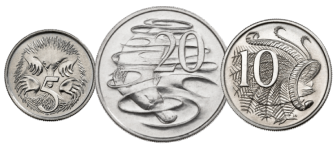

$0.35

Permission to use Australian currency coin designs was obtained from the Royal Australian Mint