Counting Canadian Coins (E)

What is the value of each set of coins?

1.

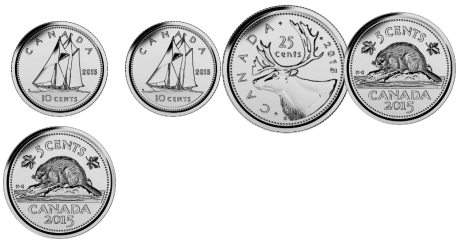

$ _____

2.

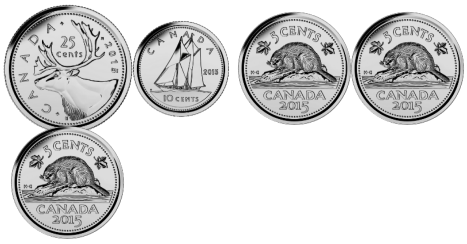

$ _____

3.

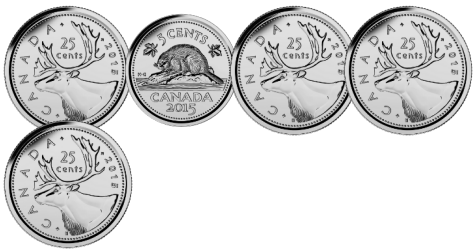

$ _____

4.

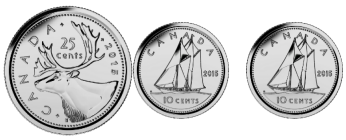

$ _____

5.

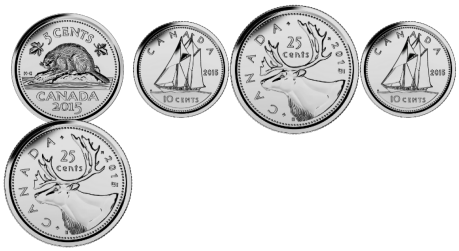

$ _____

6.

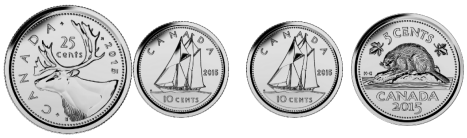

$ _____

Coin Images ©2015 Royal Canadian Mint -- All Rights Reserved

Counting Canadian Coins (E) Answers

What is the value of each set of coins?

1.

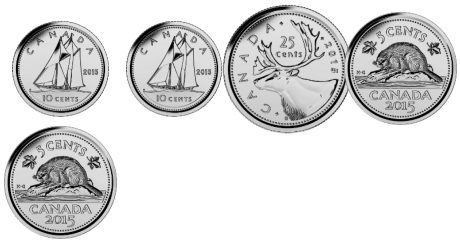

$0.55

2.

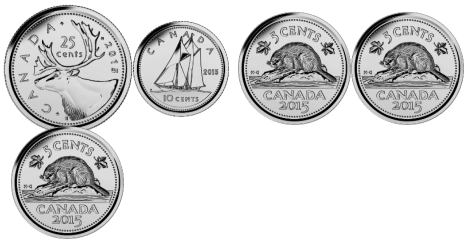

$0.50

3.

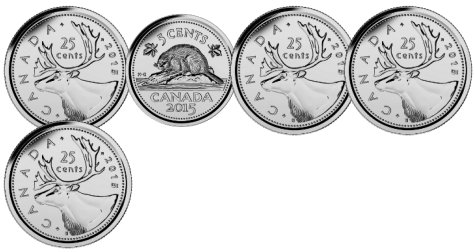

$1.05

4.

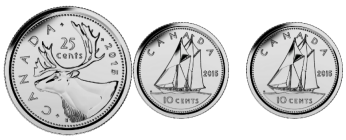

$0.45

5.

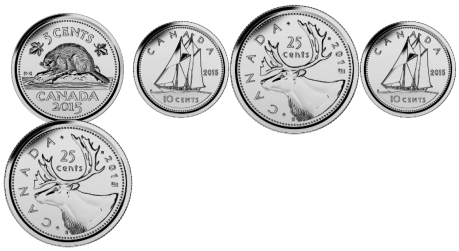

$0.75

6.

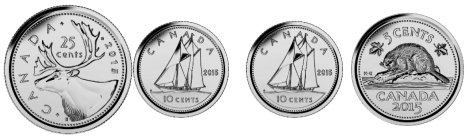

$0.50

Coin Images ©2015 Royal Canadian Mint -- All Rights Reserved