Counting Canadian Coins (I)

What is the value of each set of coins?

1.

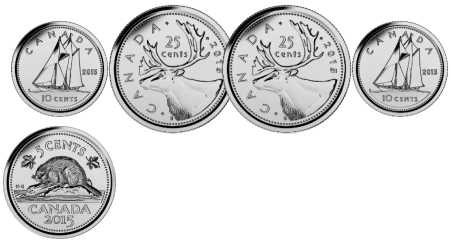

$ _____

2.

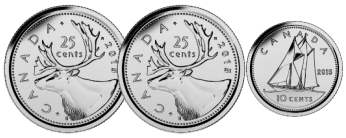

$ _____

3.

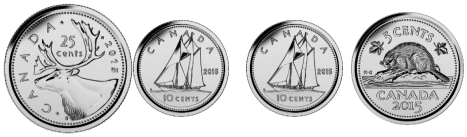

$ _____

4.

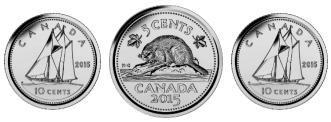

$ _____

5.

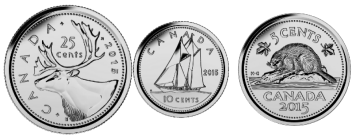

$ _____

6.

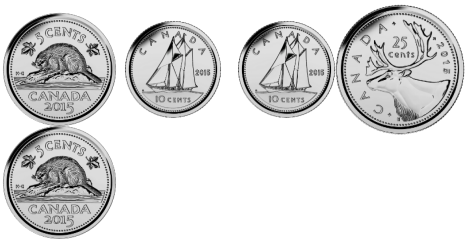

$ _____

Coin Images ©2015 Royal Canadian Mint -- All Rights Reserved

Counting Canadian Coins (I) Answers

What is the value of each set of coins?

1.

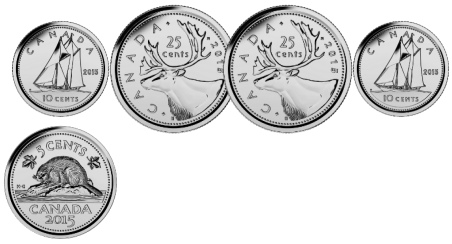

$0.75

2.

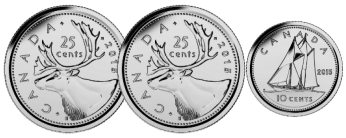

$0.60

3.

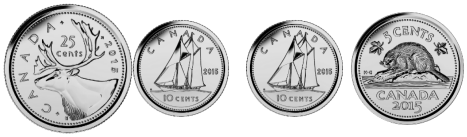

$0.50

4.

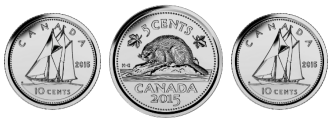

$0.25

5.

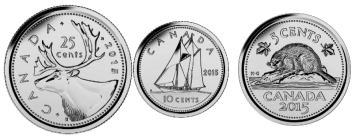

$0.40

6.

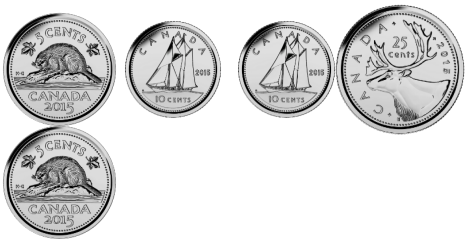

$0.55

Coin Images ©2015 Royal Canadian Mint -- All Rights Reserved