Counting Canadian Coins (A)

What is the value of each set of coins?

1.

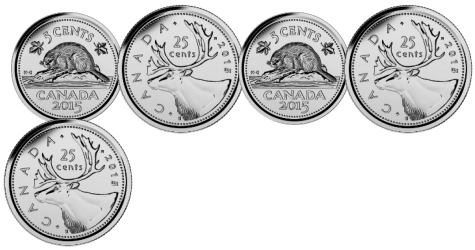

$ _____

2.

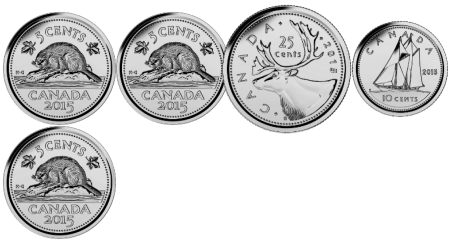

$ _____

3.

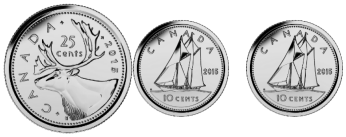

$ _____

4.

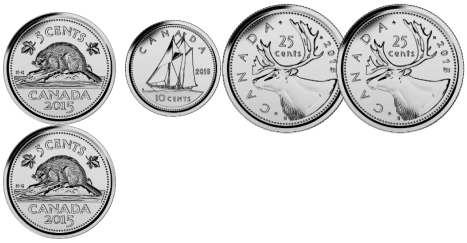

$ _____

5.

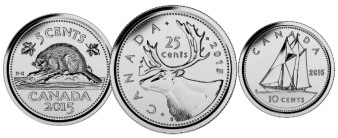

$ _____

6.

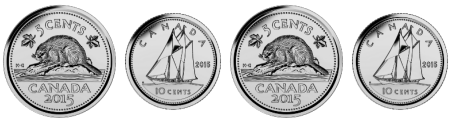

$ _____

Coin Images ©2015 Royal Canadian Mint -- All Rights Reserved

Counting Canadian Coins (A) Answers

What is the value of each set of coins?

1.

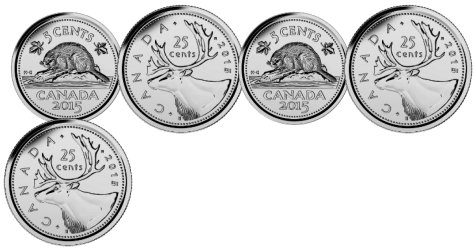

$0.85

2.

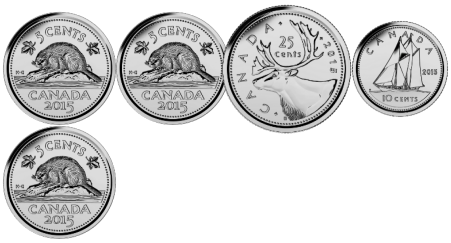

$0.50

3.

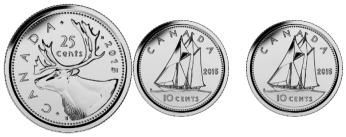

$0.45

4.

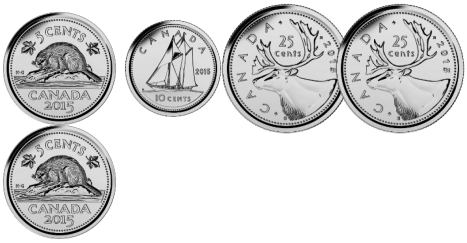

$0.70

5.

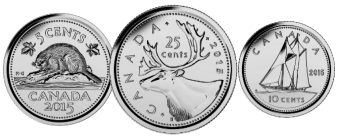

$0.40

6.

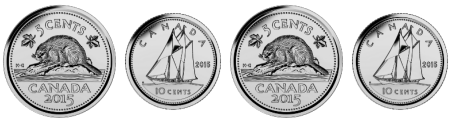

$0.30

Coin Images ©2015 Royal Canadian Mint -- All Rights Reserved

Counting Canadian Coins (B)

What is the value of each set of coins?

1.

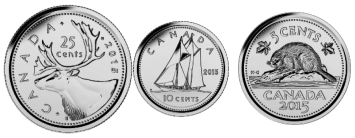

$ _____

2.

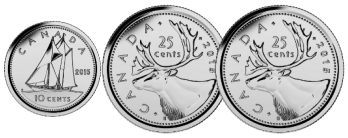

$ _____

3.

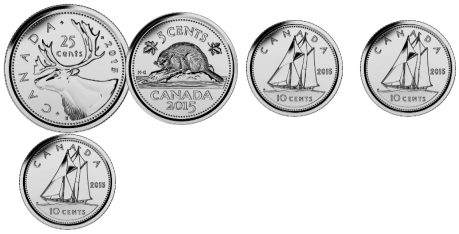

$ _____

4.

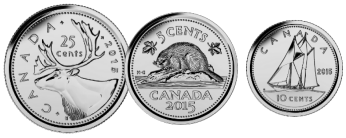

$ _____

5.

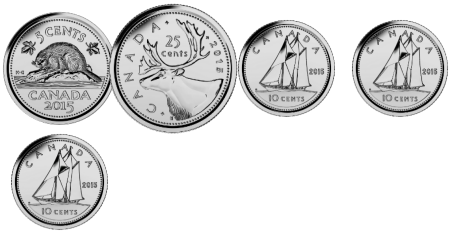

$ _____

6.

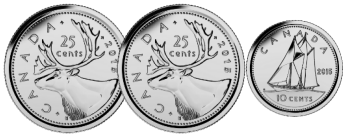

$ _____

Coin Images ©2015 Royal Canadian Mint -- All Rights Reserved

Counting Canadian Coins (B) Answers

What is the value of each set of coins?

1.

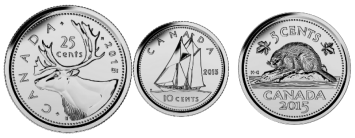

$0.40

2.

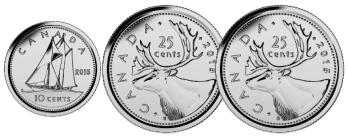

$0.60

3.

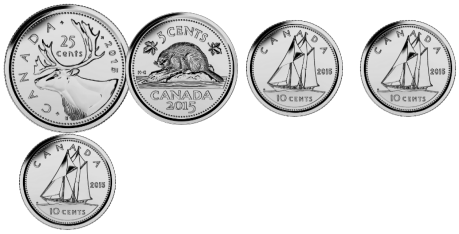

$0.60

4.

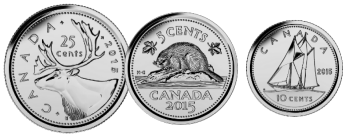

$0.40

5.

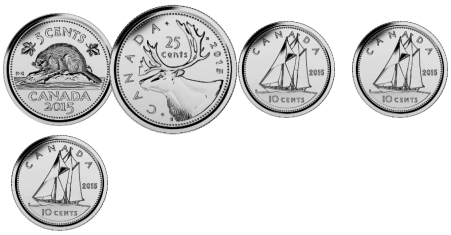

$0.60

6.

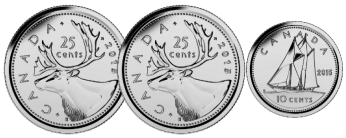

$0.60

Coin Images ©2015 Royal Canadian Mint -- All Rights Reserved

Counting Canadian Coins (C)

What is the value of each set of coins?

1.

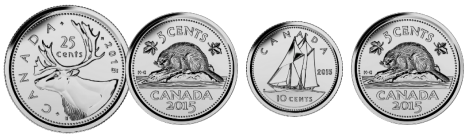

$ _____

2.

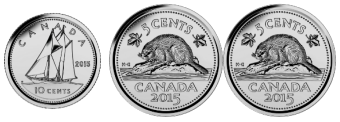

$ _____

3.

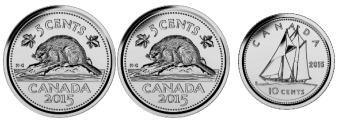

$ _____

4.

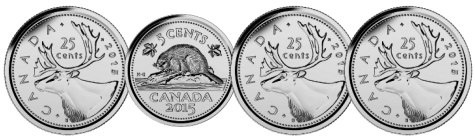

$ _____

5.

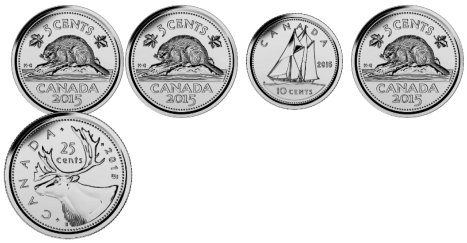

$ _____

6.

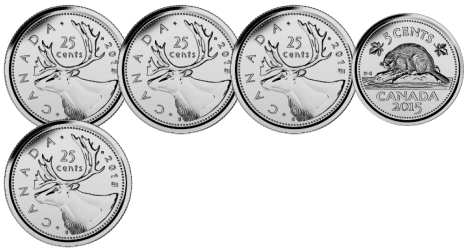

$ _____

Coin Images ©2015 Royal Canadian Mint -- All Rights Reserved

Counting Canadian Coins (C) Answers

What is the value of each set of coins?

1.

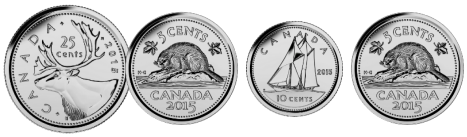

$0.45

2.

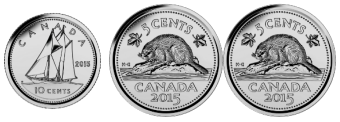

$0.20

3.

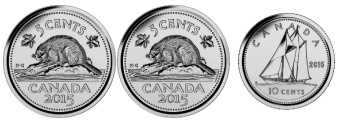

$0.20

4.

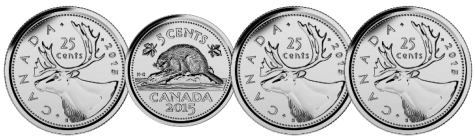

$0.80

5.

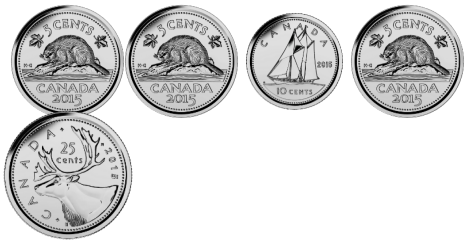

$0.50

6.

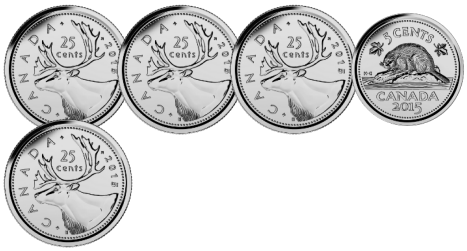

$1.05

Coin Images ©2015 Royal Canadian Mint -- All Rights Reserved

Counting Canadian Coins (D)

What is the value of each set of coins?

1.

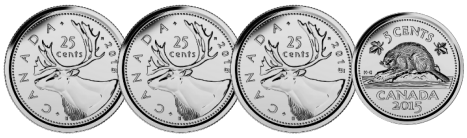

$ _____

2.

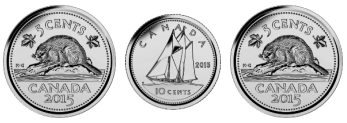

$ _____

3.

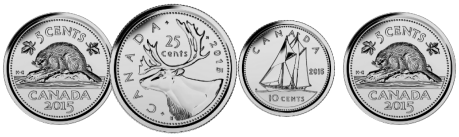

$ _____

4.

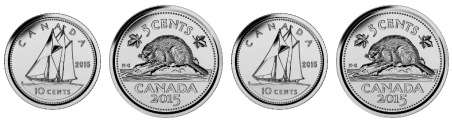

$ _____

5.

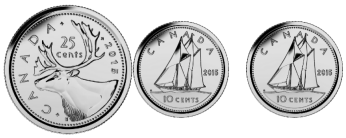

$ _____

6.

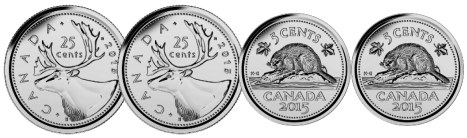

$ _____

Coin Images ©2015 Royal Canadian Mint -- All Rights Reserved

Counting Canadian Coins (D) Answers

What is the value of each set of coins?

1.

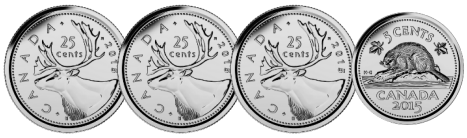

$0.80

2.

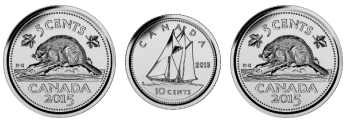

$0.20

3.

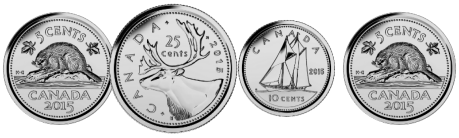

$0.45

4.

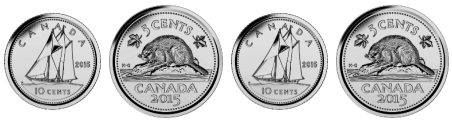

$0.30

5.

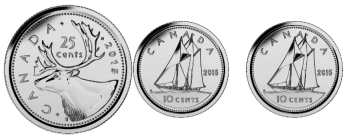

$0.45

6.

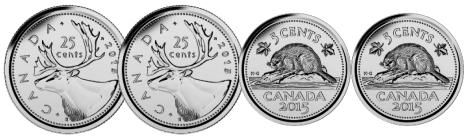

$0.60

Coin Images ©2015 Royal Canadian Mint -- All Rights Reserved

Counting Canadian Coins (E)

What is the value of each set of coins?

1.

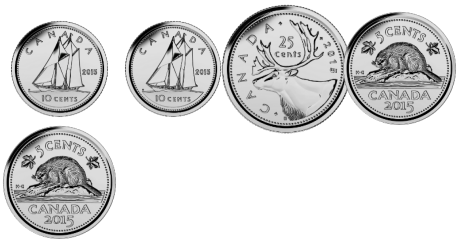

$ _____

2.

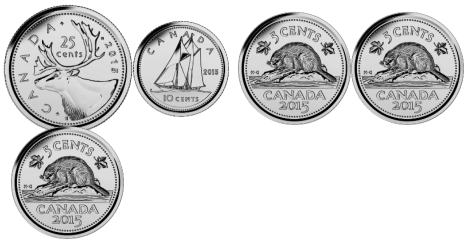

$ _____

3.

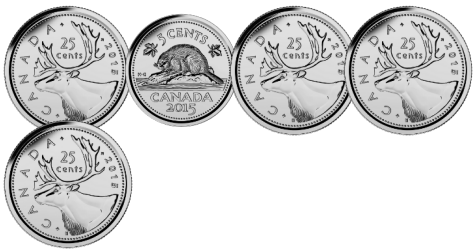

$ _____

4.

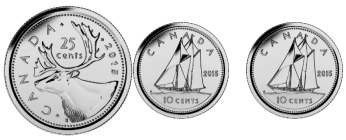

$ _____

5.

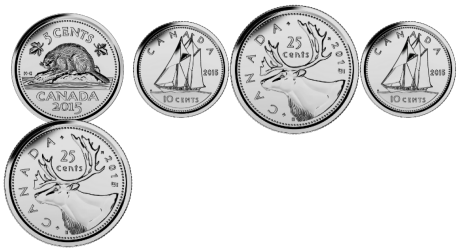

$ _____

6.

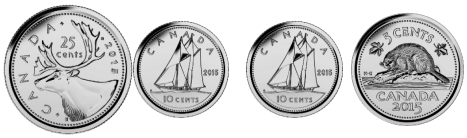

$ _____

Coin Images ©2015 Royal Canadian Mint -- All Rights Reserved

Counting Canadian Coins (E) Answers

What is the value of each set of coins?

1.

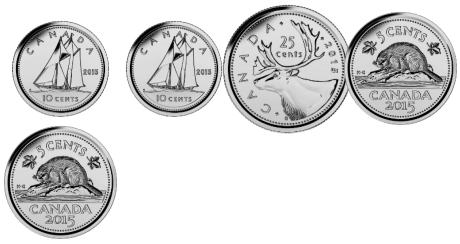

$0.55

2.

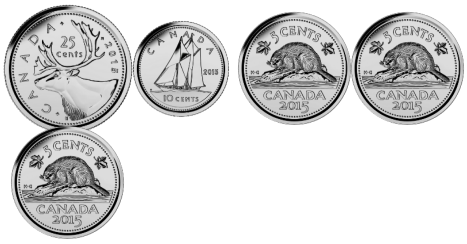

$0.50

3.

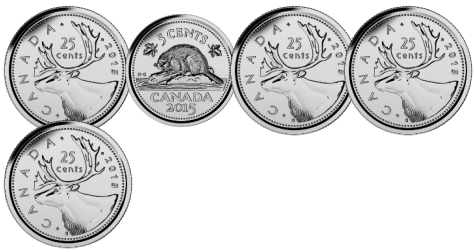

$1.05

4.

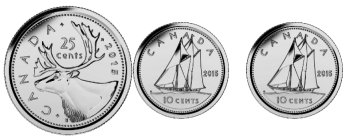

$0.45

5.

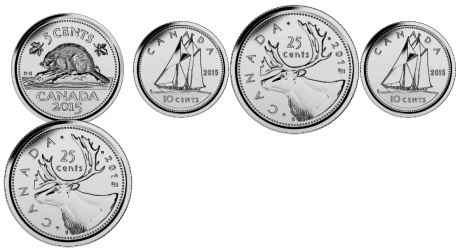

$0.75

6.

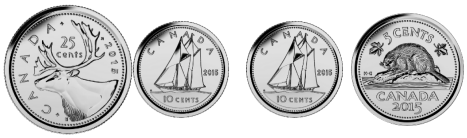

$0.50

Coin Images ©2015 Royal Canadian Mint -- All Rights Reserved

Counting Canadian Coins (F)

What is the value of each set of coins?

1.

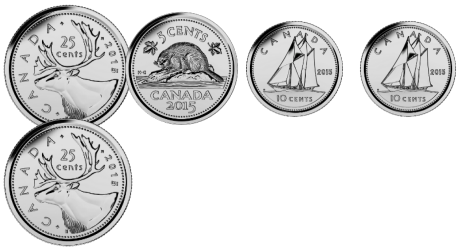

$ _____

2.

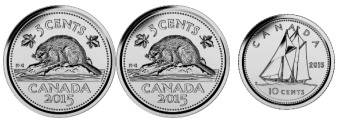

$ _____

3.

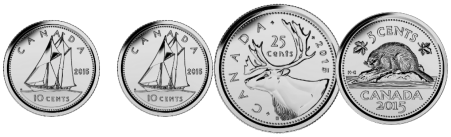

$ _____

4.

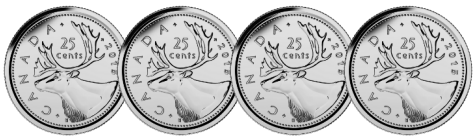

$ _____

5.

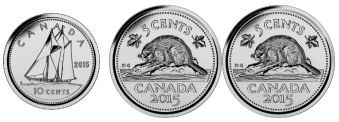

$ _____

6.

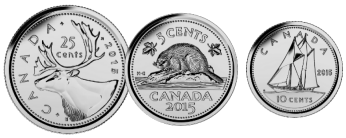

$ _____

Coin Images ©2015 Royal Canadian Mint -- All Rights Reserved

Counting Canadian Coins (F) Answers

What is the value of each set of coins?

1.

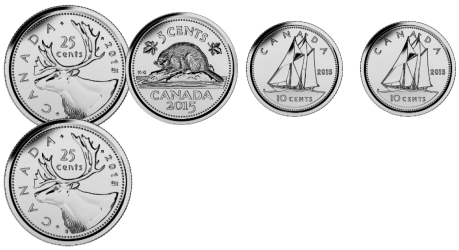

$0.75

2.

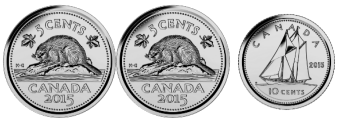

$0.20

3.

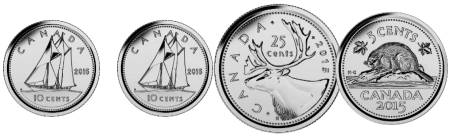

$0.50

4.

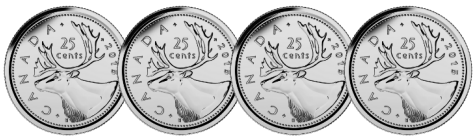

$1.00

5.

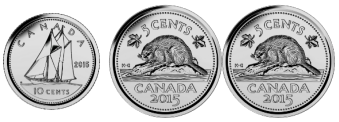

$0.20

6.

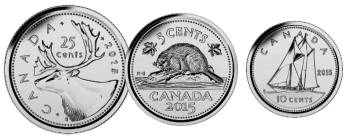

$0.40

Coin Images ©2015 Royal Canadian Mint -- All Rights Reserved

Counting Canadian Coins (G)

What is the value of each set of coins?

1.

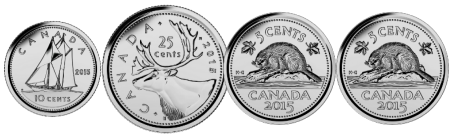

$ _____

2.

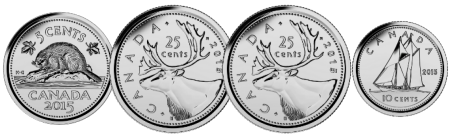

$ _____

3.

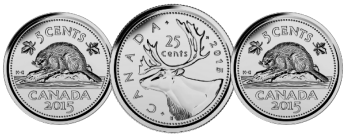

$ _____

4.

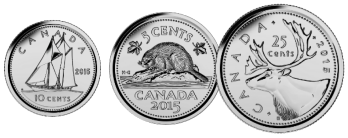

$ _____

5.

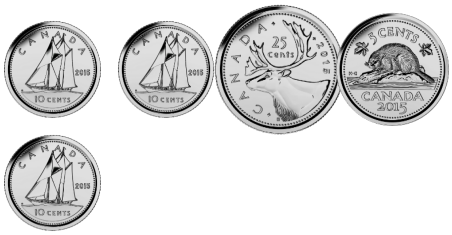

$ _____

6.

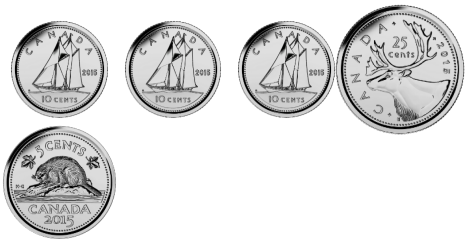

$ _____

Coin Images ©2015 Royal Canadian Mint -- All Rights Reserved

Counting Canadian Coins (G) Answers

What is the value of each set of coins?

1.

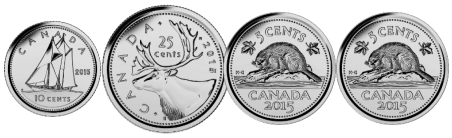

$0.45

2.

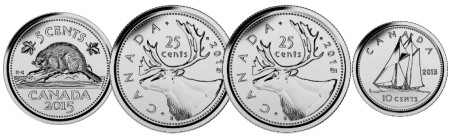

$0.65

3.

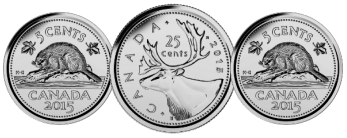

$0.35

4.

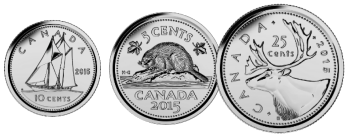

$0.40

5.

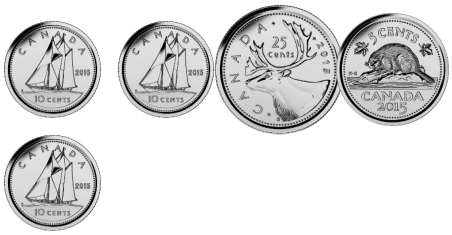

$0.60

6.

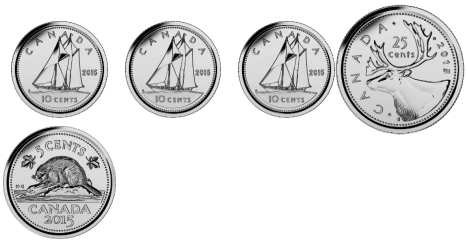

$0.60

Coin Images ©2015 Royal Canadian Mint -- All Rights Reserved

Counting Canadian Coins (H)

What is the value of each set of coins?

1.

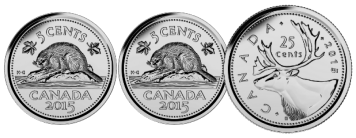

$ _____

2.

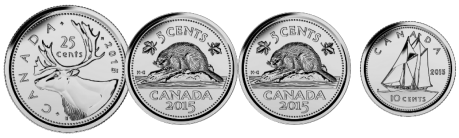

$ _____

3.

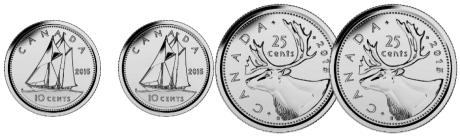

$ _____

4.

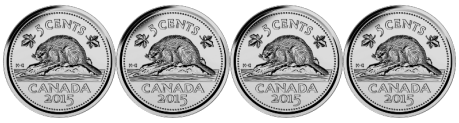

$ _____

5.

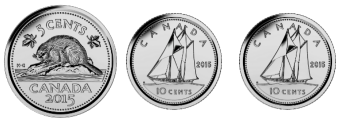

$ _____

6.

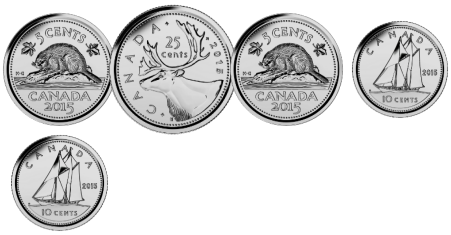

$ _____

Coin Images ©2015 Royal Canadian Mint -- All Rights Reserved

Counting Canadian Coins (H) Answers

What is the value of each set of coins?

1.

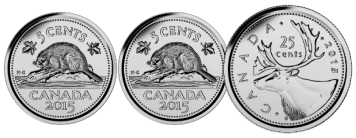

$0.35

2.

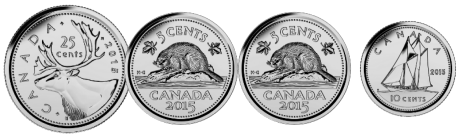

$0.45

3.

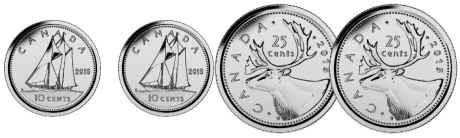

$0.70

4.

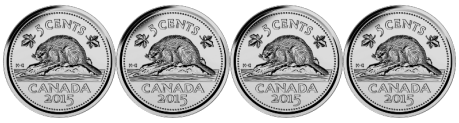

$0.20

5.

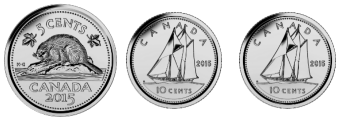

$0.25

6.

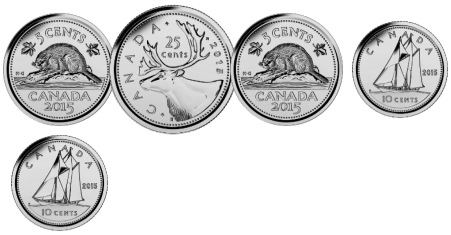

$0.55

Coin Images ©2015 Royal Canadian Mint -- All Rights Reserved

Counting Canadian Coins (I)

What is the value of each set of coins?

1.

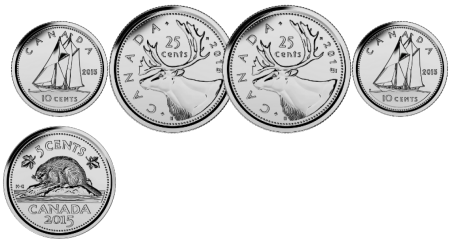

$ _____

2.

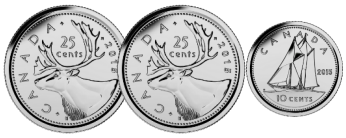

$ _____

3.

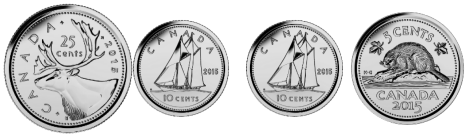

$ _____

4.

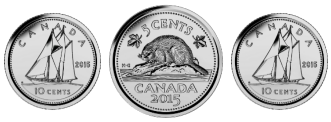

$ _____

5.

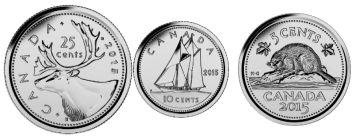

$ _____

6.

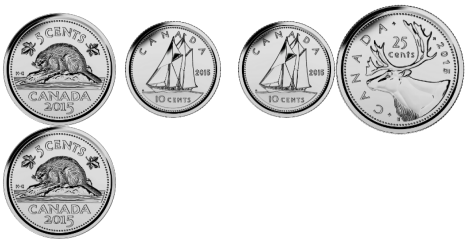

$ _____

Coin Images ©2015 Royal Canadian Mint -- All Rights Reserved

Counting Canadian Coins (I) Answers

What is the value of each set of coins?

1.

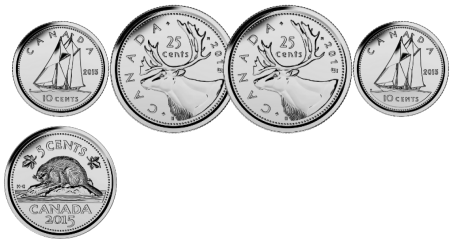

$0.75

2.

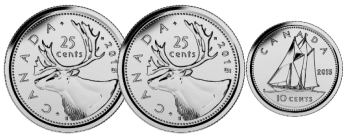

$0.60

3.

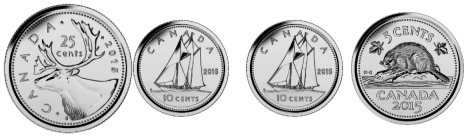

$0.50

4.

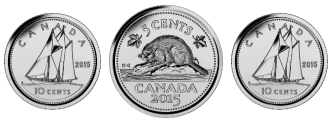

$0.25

5.

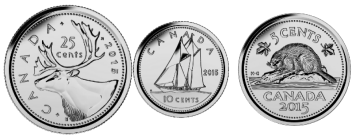

$0.40

6.

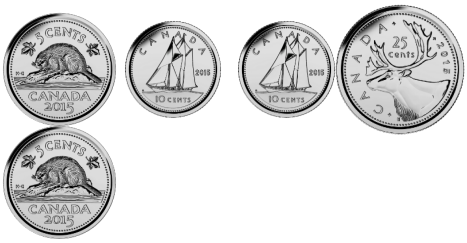

$0.55

Coin Images ©2015 Royal Canadian Mint -- All Rights Reserved

Counting Canadian Coins (J)

What is the value of each set of coins?

1.

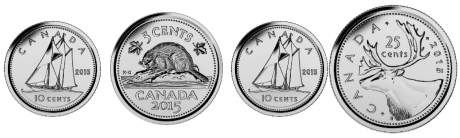

$ _____

2.

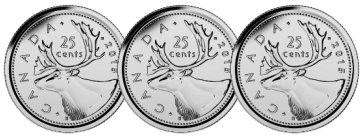

$ _____

3.

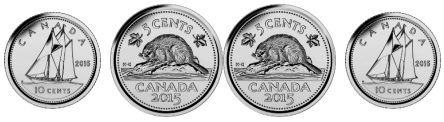

$ _____

4.

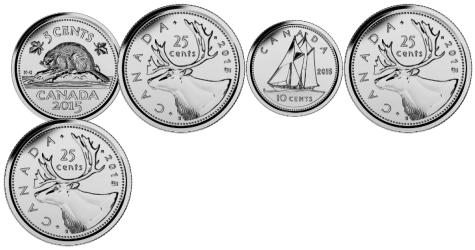

$ _____

5.

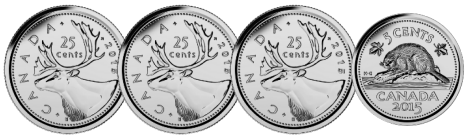

$ _____

6.

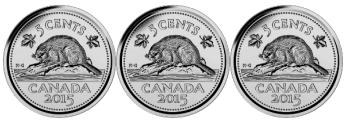

$ _____

Coin Images ©2015 Royal Canadian Mint -- All Rights Reserved

Counting Canadian Coins (J) Answers

What is the value of each set of coins?

1.

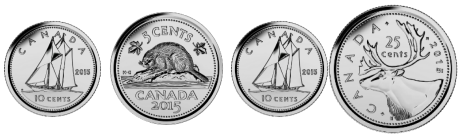

$0.50

2.

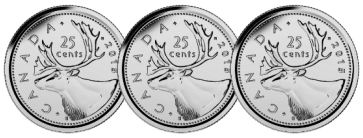

$0.75

3.

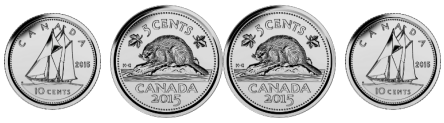

$0.30

4.

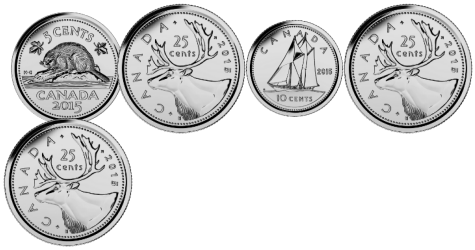

$0.90

5.

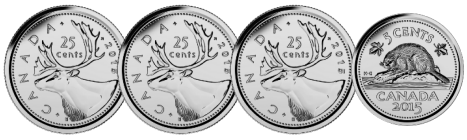

$0.80

6.

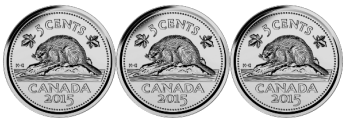

$0.15

Coin Images ©2015 Royal Canadian Mint -- All Rights Reserved