Counting U.S. Coins (C)

What is the value of each set of coins?

1.

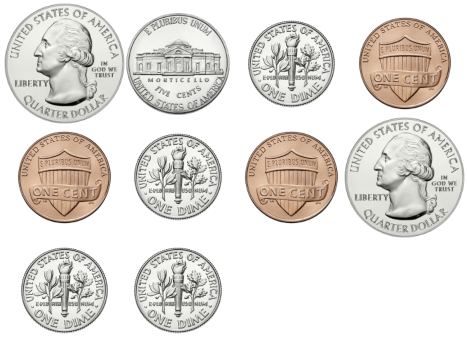

$ _____

2.

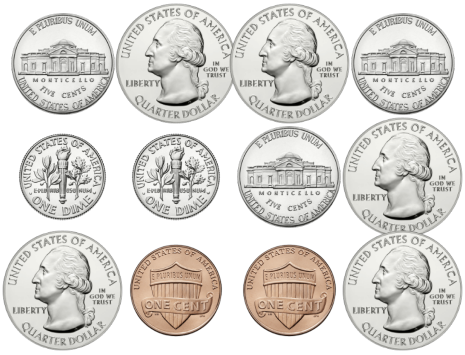

$ _____

3.

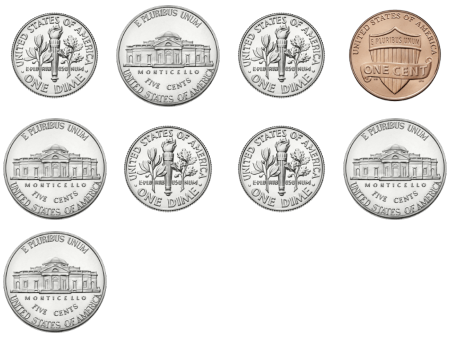

$ _____

4.

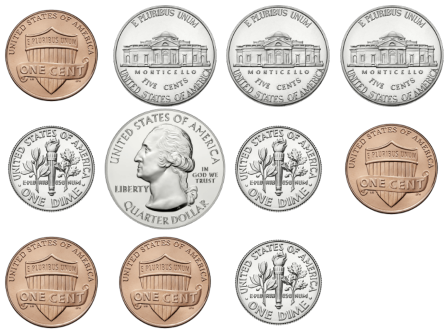

$ _____

5.

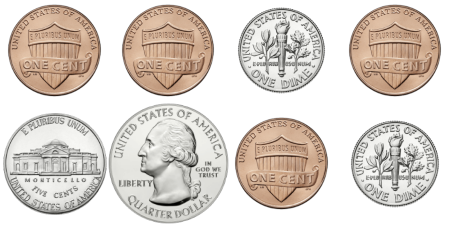

$ _____

6.

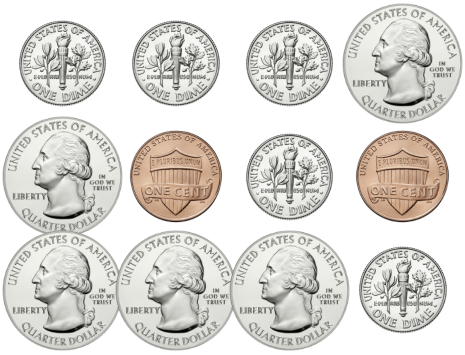

$ _____

United States coin images from the United States Mint

Counting U.S. Coins (C) Answers

What is the value of each set of coins?

1.

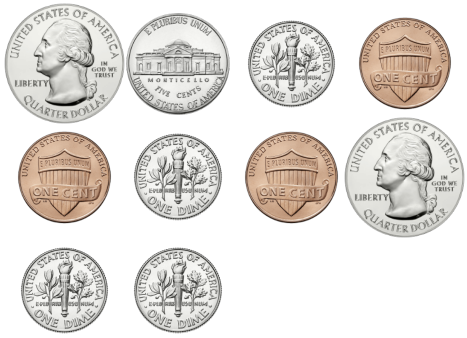

$ 0.98

2.

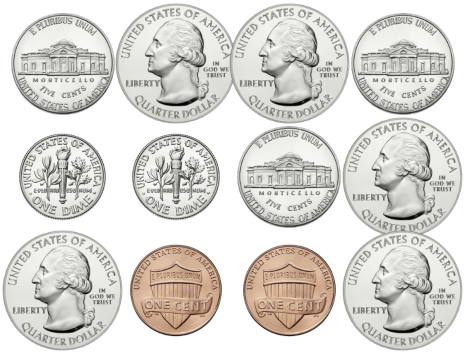

$ 1.62

3.

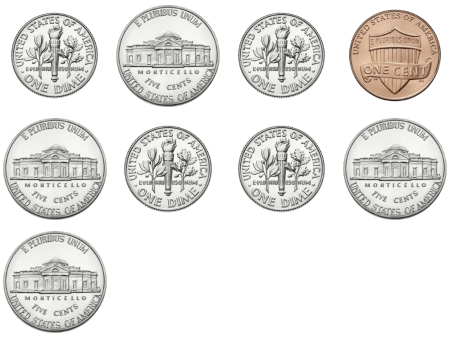

$ 0.61

4.

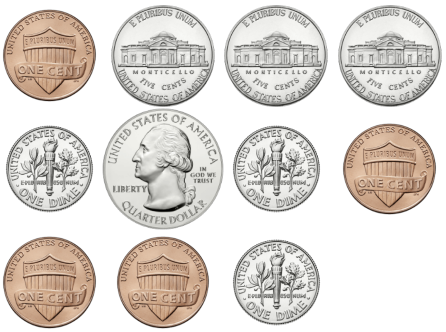

$ 0.74

5.

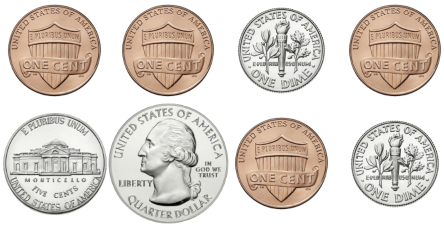

$ 0.54

6.

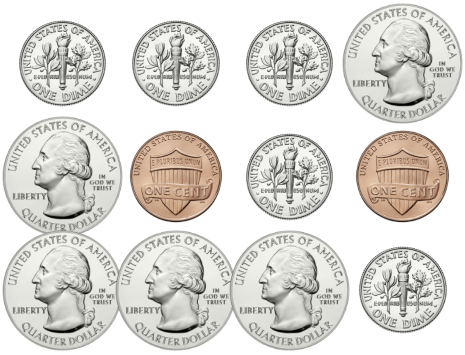

$ 1.77

United States coin images from the United States Mint