Making Change (F)

Calculate how much change is required for each transaction.

Cost of Items	Amount Paid	Change Required
1. €0.59	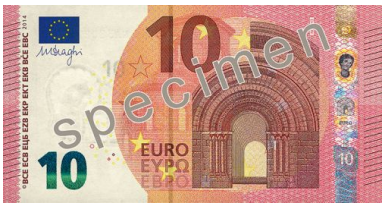 €10.00	
2. €1.63	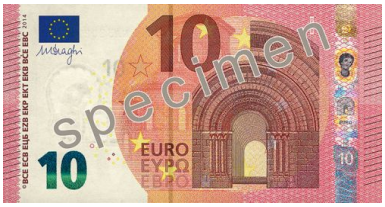 €10.00	
3. €0.27	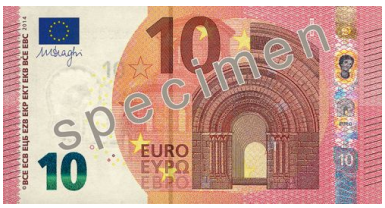 €10.00	
4. €2.13	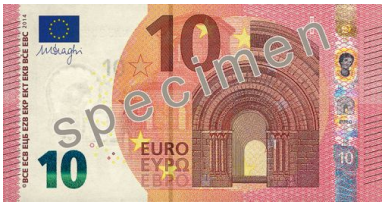 €10.00	
5. €7.08	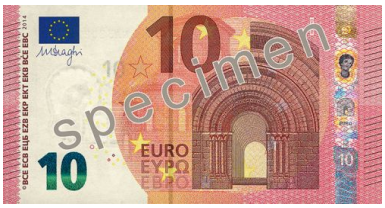 €10.00	

Images from the European Central Bank and used under their reproduction rules.

Making Change (F) Answers

Calculate how much change is required for each transaction.

Cost of Items	Amount Paid	Change Required
1. €0.59	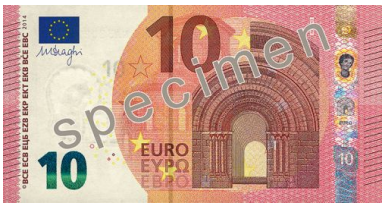 €10.00	€9.41
2. €1.63	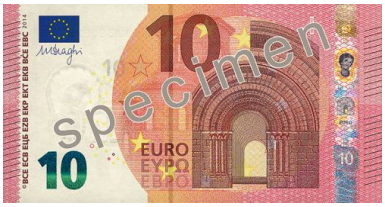 €10.00	€8.37
3. €0.27	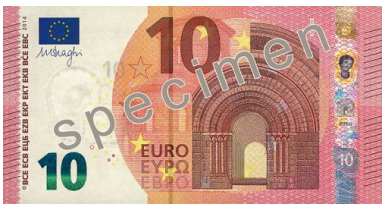 €10.00	€9.73
4. €2.13	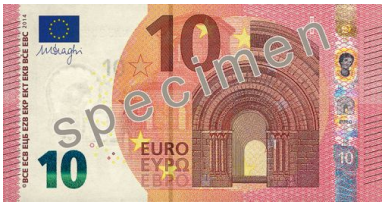 €10.00	€7.87
5. €7.08	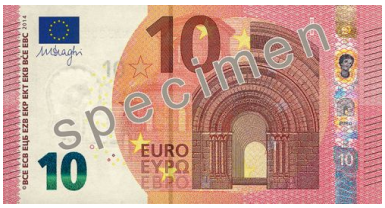 €10.00	€2.92

Images from the European Central Bank and used under their reproduction rules.