Making Change (B)

Calculate how much change is required for each transaction.

Cost of Items	Amount Paid	Change Required
1. $1.99	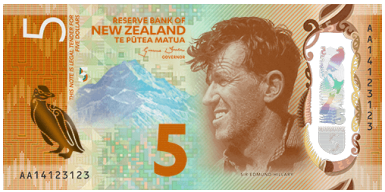 $5.00	
2. $1.63	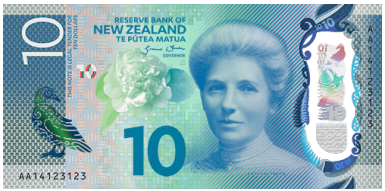 $10.00	
3. $2.93	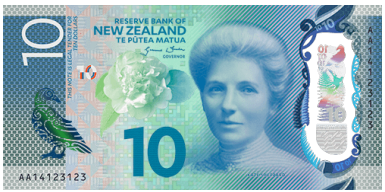 $10.00	
4. $0.27	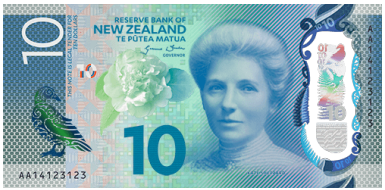 $10.00	
5. $2.13	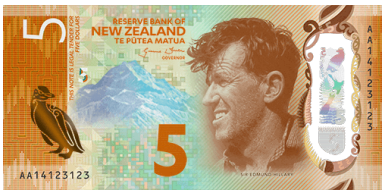 $5.00	

Images from and copyright Reserve Bank of New Zealand.