Making Change (A)

Calculate how much change is required for each transaction.

Cost of Items	Amount Paid	Change Required
1. $4.48	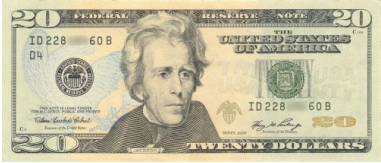 $20.00	
2. $13.86	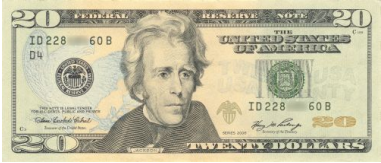 $20.00	
3. $4.71	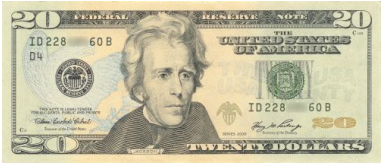 $20.00	
4. $0.52	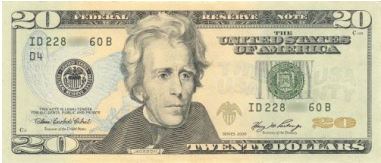 $20.00	
5. $0.51	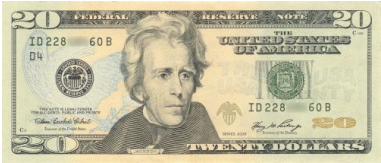 $20.00	

Public Domain Images from Wikipedia.

Making Change (A) Answers

Calculate how much change is required for each transaction.

	Cost of Items	Amount Paid	Change Required
1.	$4.48	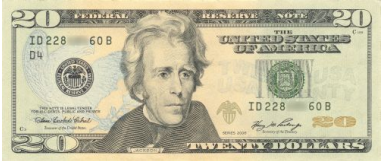 $20.00	$15.52
2.	$13.86	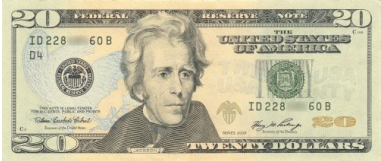 $20.00	$6.14
3.	$4.71	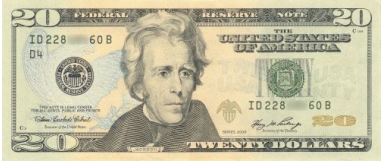 $20.00	$15.29
4.	$0.52	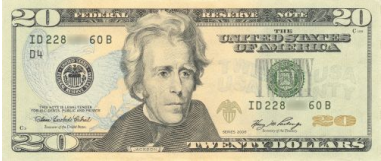 $20.00	$19.48
5.	$0.51	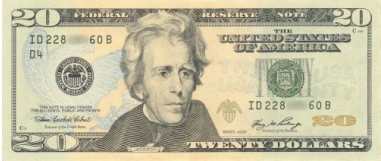 $20.00	$19.49

Public Domain Images from Wikipedia.

Making Change (B)

Calculate how much change is required for each transaction.

Cost of Items	Amount Paid	Change Required
1. $12.64	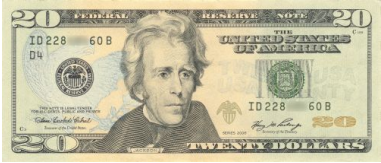 $20.00	
2. $18.47	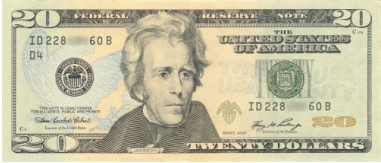 $20.00	
3. $13.60	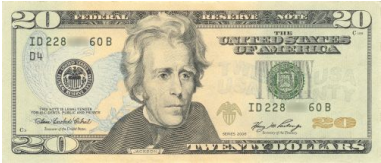 $20.00	
4. $9.04	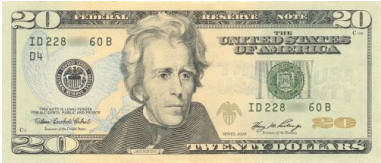 $20.00	
5. $18.57	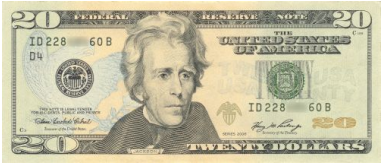 $20.00	

Public Domain Images from Wikipedia.

Making Change (B) Answers

Calculate how much change is required for each transaction.

	Cost of Items	Amount Paid	Change Required
1.	$12.64	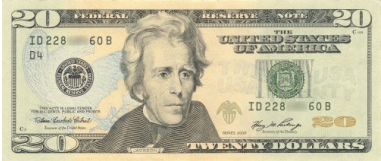 $20.00	$7.36
2.	$18.47	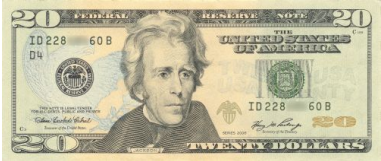 $20.00	$1.53
3.	$13.60	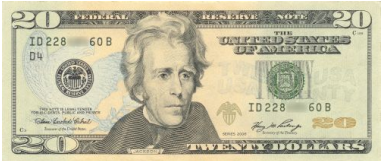 $20.00	$6.40
4.	$9.04	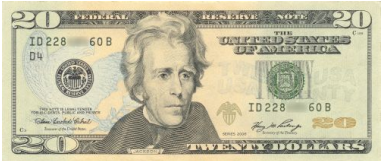 $20.00	$10.96
5.	$18.57	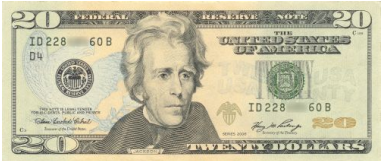 $20.00	$1.43

Public Domain Images from Wikipedia.

Making Change (C)

Calculate how much change is required for each transaction.

Cost of Items	Amount Paid	Change Required
1. $0.65	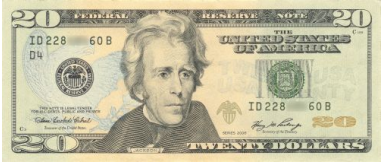 $20.00	
2. $6.44	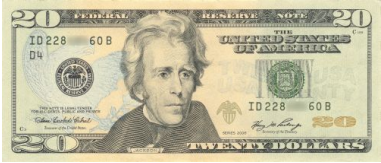 $20.00	
3. $8.32	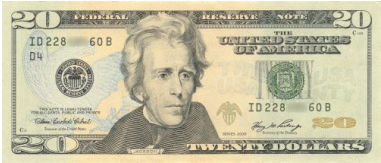 $20.00	
4. $8.54	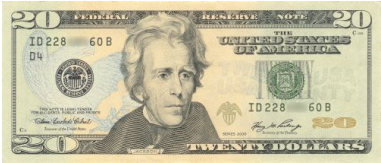 $20.00	
5. $9.45	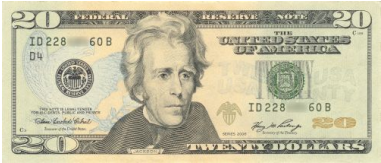 $20.00	

Public Domain Images from Wikipedia.

Making Change (C) Answers

Calculate how much change is required for each transaction.

	Cost of Items	Amount Paid	Change Required
1.	$0.65	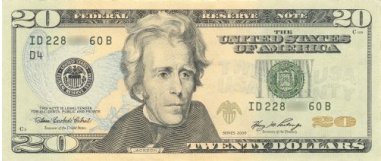 $20.00	$19.35
2.	$6.44	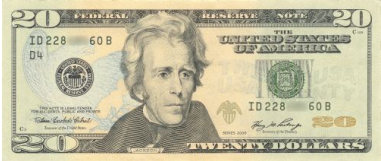 $20.00	$13.56
3.	$8.32	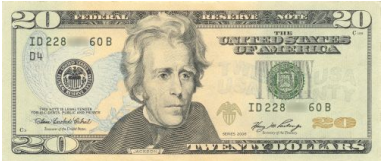 $20.00	$11.68
4.	$8.54	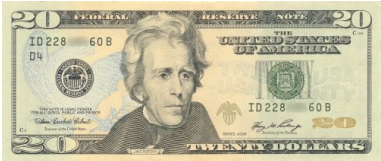 $20.00	$11.46
5.	$9.45	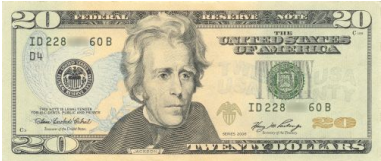 $20.00	$10.55

Public Domain Images from Wikipedia.

Making Change (D)

Calculate how much change is required for each transaction.

Cost of Items	Amount Paid	Change Required
1. $19.38	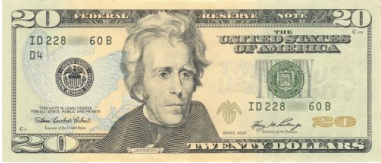 $20.00	
2. $6.25	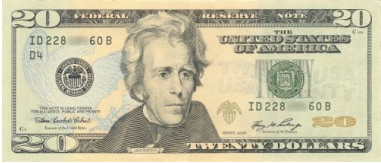 $20.00	
3. $2.24	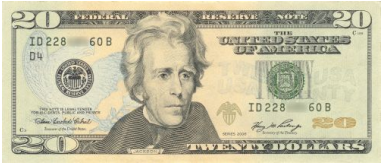 $20.00	
4. $3.37	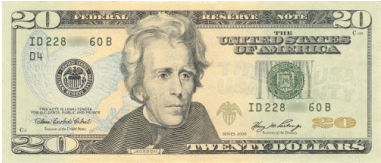 $20.00	
5. $15.43	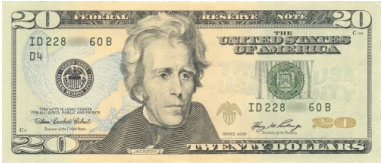 $20.00	

Public Domain Images from Wikipedia.

Making Change (D) Answers

Calculate how much change is required for each transaction.

	Cost of Items	Amount Paid	Change Required
1.	$19.38	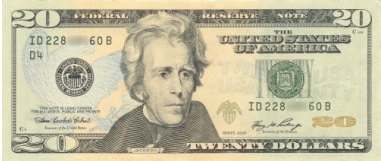 $20.00	$0.62
2.	$6.25	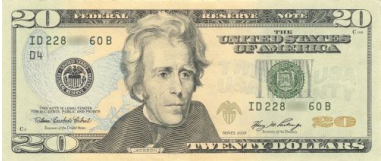 $20.00	$13.75
3.	$2.24	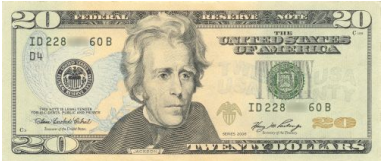 $20.00	$17.76
4.	$3.37	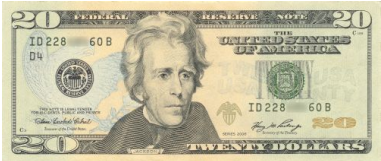 $20.00	$16.63
5.	$15.43	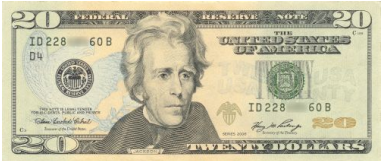 $20.00	$4.57

Public Domain Images from Wikipedia.

Making Change (E)

Calculate how much change is required for each transaction.

Cost of Items	Amount Paid	Change Required
1. $13.63	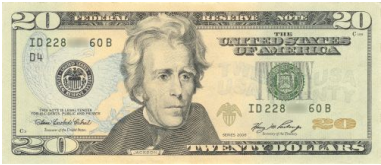 $20.00	
2. $5.30	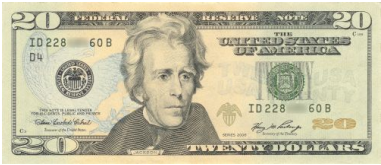 $20.00	
3. $12.90	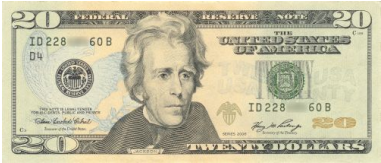 $20.00	
4. $1.42	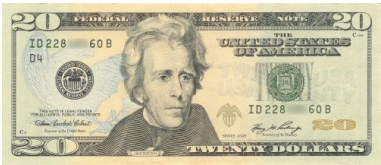 $20.00	
5. $7.78	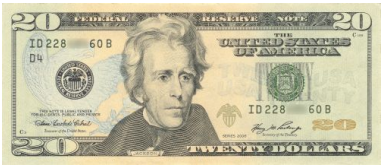 $20.00	

Public Domain Images from Wikipedia.

Making Change (E) Answers

Calculate how much change is required for each transaction.

	Cost of Items	Amount Paid	Change Required
1.	$13.63	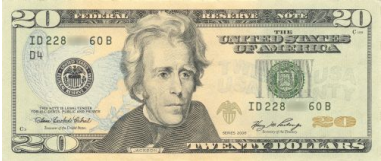 $20.00	$6.37
2.	$5.30	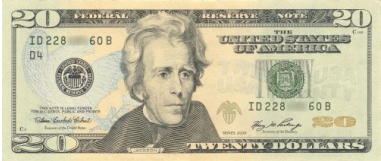 $20.00	$14.70
3.	$12.90	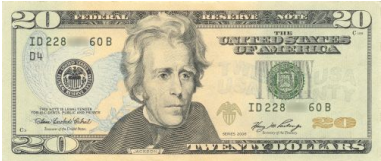 $20.00	$7.10
4.	$1.42	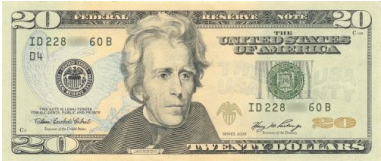 $20.00	$18.58
5.	$7.78	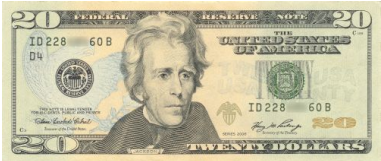 $20.00	$12.22

Public Domain Images from Wikipedia.

Making Change (F)

Calculate how much change is required for each transaction.

Cost of Items	Amount Paid	Change Required
1. $2.15	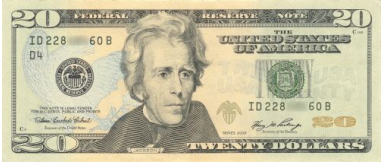 $20.00	
2. $17.84	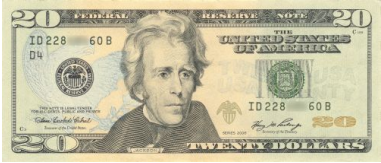 $20.00	
3. $3.62	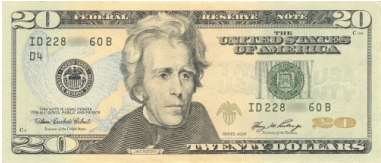 $20.00	
4. $16.64	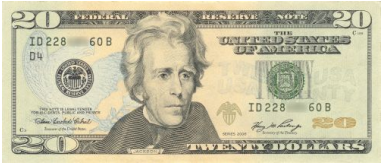 $20.00	
5. $12.10	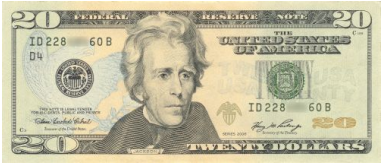 $20.00	

Public Domain Images from Wikipedia.

Making Change (F) Answers

Calculate how much change is required for each transaction.

	Cost of Items	Amount Paid	Change Required
1.	$2.15	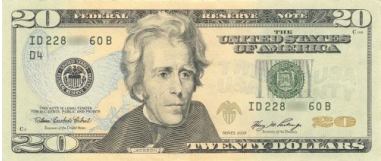 $20.00	$17.85
2.	$17.84	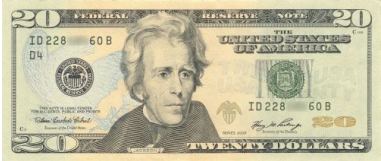 $20.00	$2.16
3.	$3.62	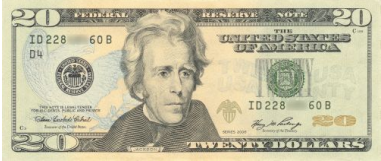 $20.00	$16.38
4.	$16.64	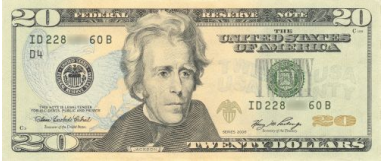 $20.00	$3.36
5.	$12.10	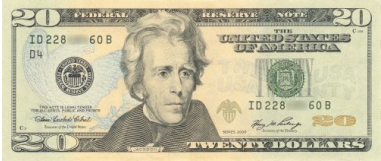 $20.00	$7.90

Public Domain Images from Wikipedia.

Making Change (G)

Calculate how much change is required for each transaction.

Cost of Items	Amount Paid	Change Required
1. $18.32	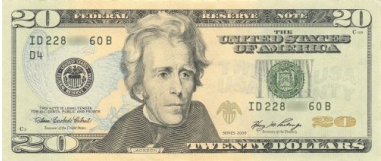 $20.00	
2. $9.95	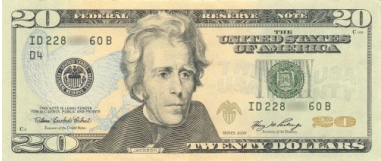 $20.00	
3. $13.94	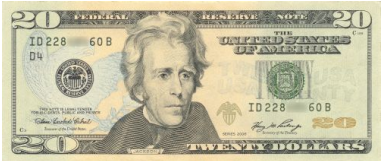 $20.00	
4. $9.05	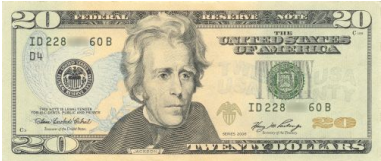 $20.00	
5. $19.37	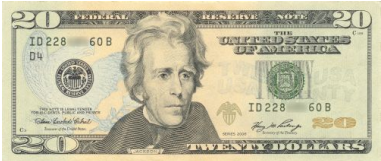 $20.00	

Public Domain Images from Wikipedia.

Making Change (G) Answers

Calculate how much change is required for each transaction.

	Cost of Items	Amount Paid	Change Required
1.	$18.32	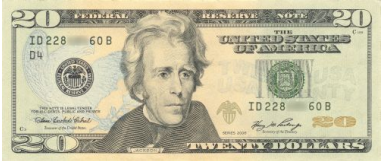 $20.00	$1.68
2.	$9.95	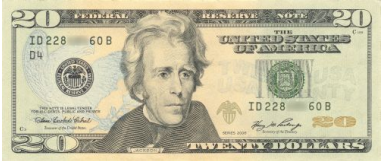 $20.00	$10.05
3.	$13.94	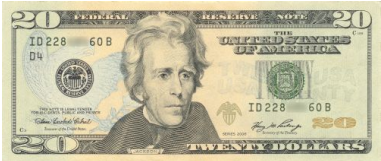 $20.00	$6.06
4.	$9.05	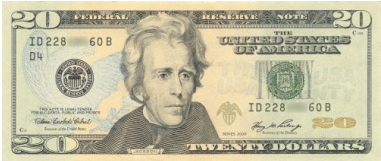 $20.00	$10.95
5.	$19.37	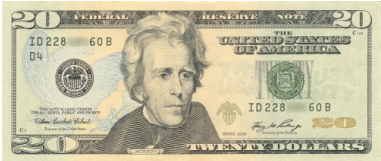 $20.00	$0.63

Public Domain Images from Wikipedia.

Making Change (H)

Calculate how much change is required for each transaction.

Cost of Items	Amount Paid	Change Required
1. $1.05	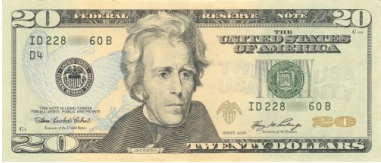 $20.00	
2. $6.17	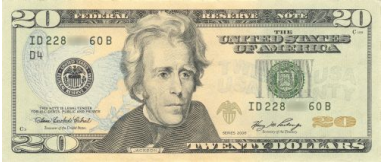 $20.00	
3. $11.20	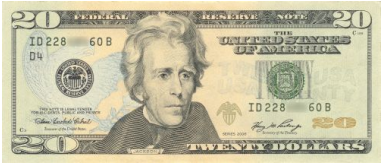 $20.00	
4. $19.74	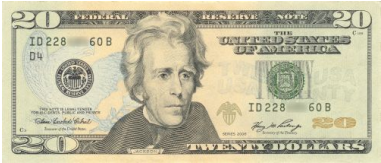 $20.00	
5. $7.25	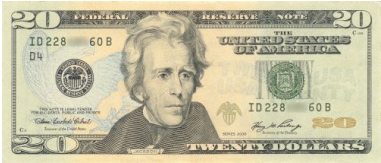 $20.00	

Public Domain Images from Wikipedia.

Making Change (H) Answers

Calculate how much change is required for each transaction.

	Cost of Items	Amount Paid	Change Required
1.	$1.05	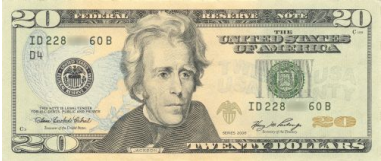 $20.00	$18.95
2.	$6.17	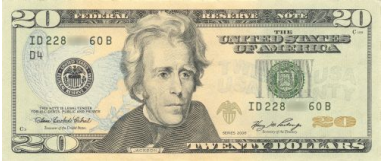 $20.00	$13.83
3.	$11.20	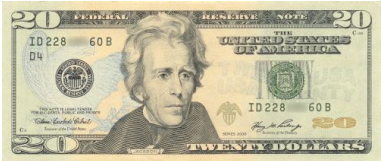 $20.00	$8.80
4.	$19.74	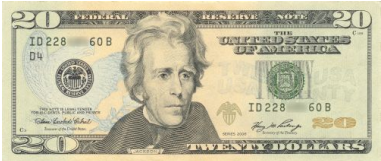 $20.00	$0.26
5.	$7.25	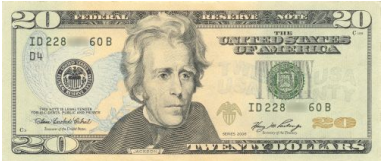 $20.00	$12.75

Public Domain Images from Wikipedia.

Making Change (I)

Calculate how much change is required for each transaction.

Cost of Items	Amount Paid	Change Required
1. $19.93	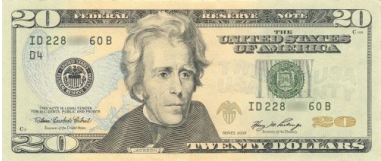 $20.00	
2. $17.59	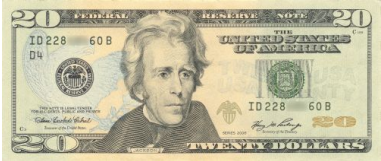 $20.00	
3. $16.05	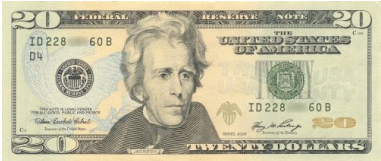 $20.00	
4. $14.44	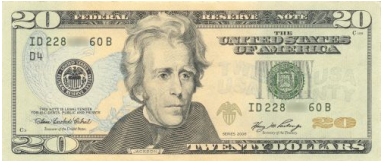 $20.00	
5. $12.47	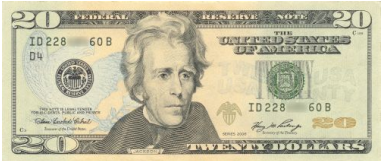 $20.00	

Public Domain Images from Wikipedia.

Making Change (I) Answers

Calculate how much change is required for each transaction.

Cost of Items	Amount Paid	Change Required
1. $19.93	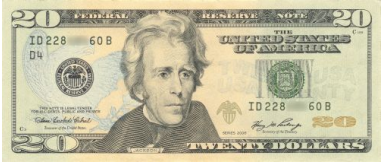 $20.00	$0.07
2. $17.59	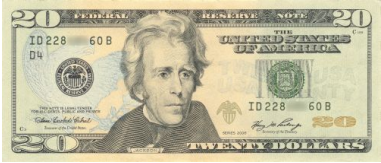 $20.00	$2.41
3. $16.05	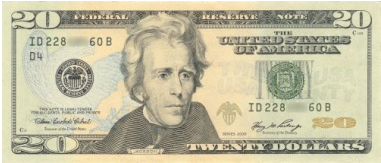 $20.00	$3.95
4. $14.44	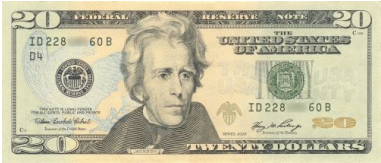 $20.00	$5.56
5. $12.47	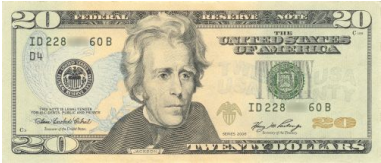 $20.00	$7.53

Public Domain Images from Wikipedia.

Making Change (J)

Calculate how much change is required for each transaction.

Cost of Items	Amount Paid	Change Required
1. $3.49	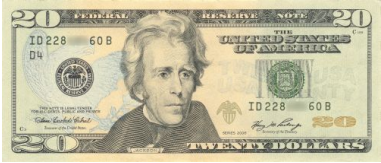 $20.00	
2. $9.55	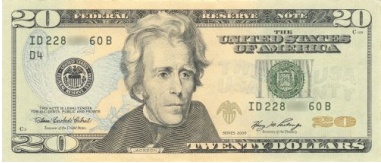 $20.00	
3. $19.18	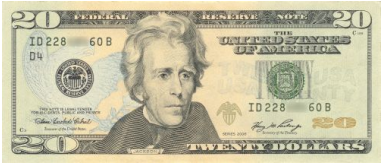 $20.00	
4. $18.51	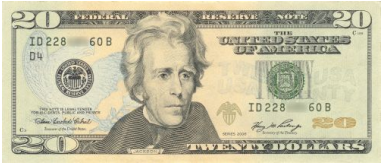 $20.00	
5. $12.21	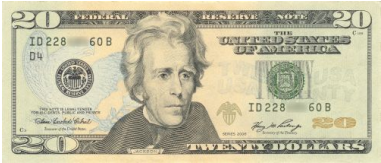 $20.00	

Public Domain Images from Wikipedia.

Making Change (J) Answers

Calculate how much change is required for each transaction.

	Cost of Items	Amount Paid	Change Required
1.	$3.49	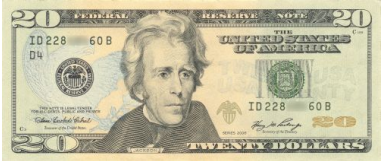 $20.00	$16.51
2.	$9.55	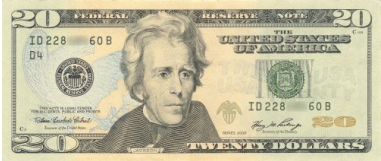 $20.00	$10.45
3.	$19.18	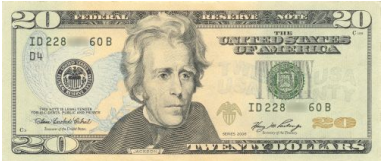 $20.00	$0.82
4.	$18.51	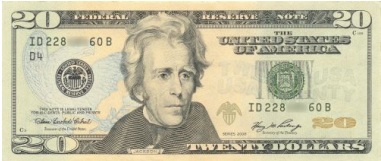 $20.00	$1.49
5.	$12.21	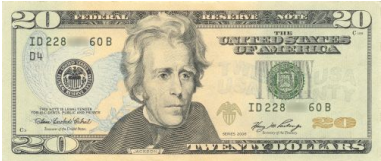 $20.00	$7.79

Public Domain Images from Wikipedia.