Lattice Multiplication (A)

Use lattice multiplication to find each product.

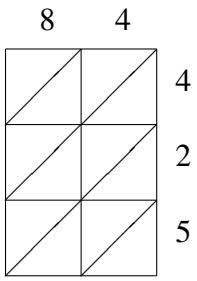

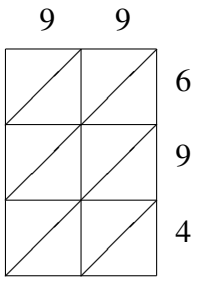

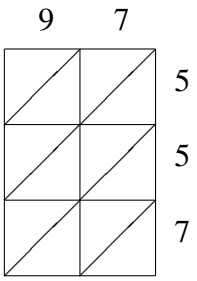

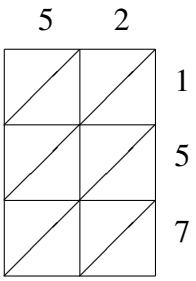

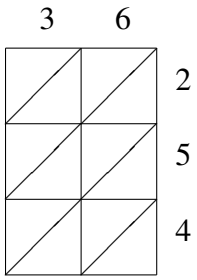

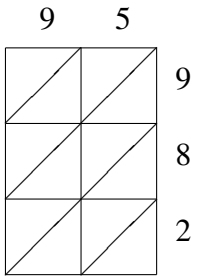

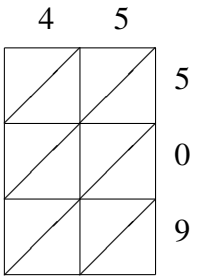

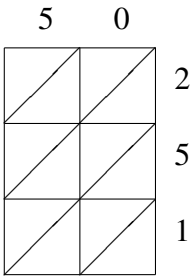

$84 \times 425 =$ _____ $99 \times 694 =$ _____ $97 \times 557 =$ _____ $52 \times 157 =$ _____

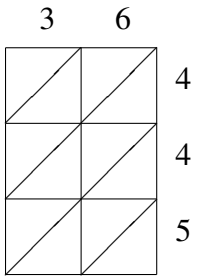

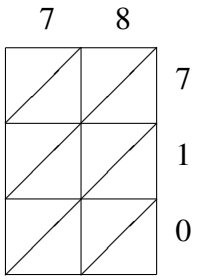

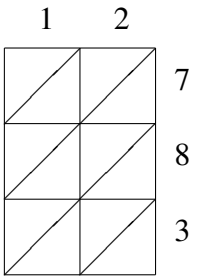

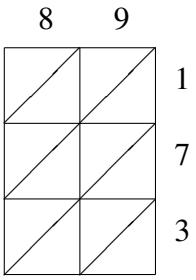

$36 \times 254 =$ _____ $95 \times 982 =$ _____ $45 \times 509 =$ _____ $50 \times 251 =$ _____

$36 \times 445 =$ _____ $78 \times 710 =$ _____ $12 \times 783 =$ _____ $89 \times 173 =$ _____