Lattice Multiplication (D)

Use lattice multiplication to find each product.

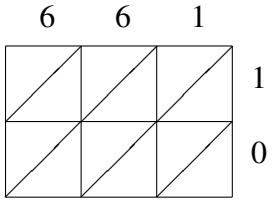

$661 \times 10 =$ _____

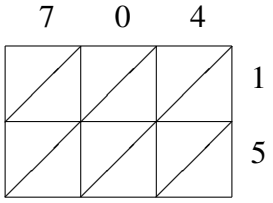

$704 \times 15 =$ _____

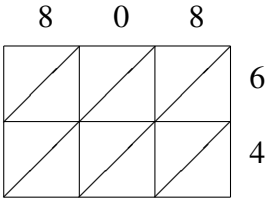

$808 \times 64 =$ _____

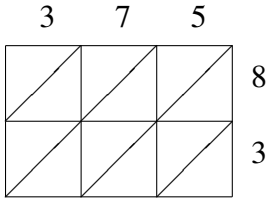

$375 \times 83 =$ _____

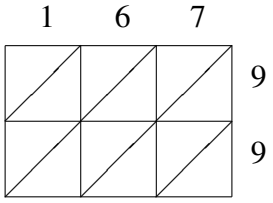

$167 \times 99 =$ _____

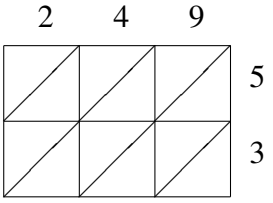

$249 \times 53 =$ _____

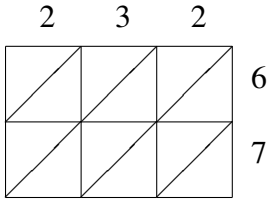

$232 \times 67 =$ _____

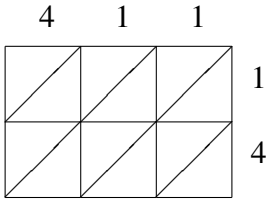

$411 \times 14 =$ _____

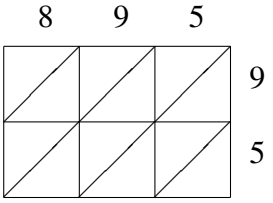

$895 \times 95 =$ _____

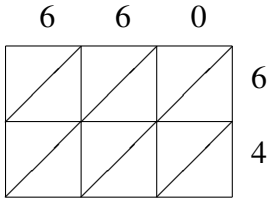

$660 \times 64 =$ _____

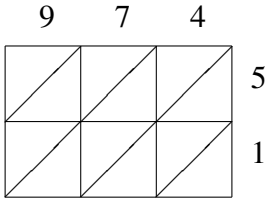

$974 \times 51 =$ _____

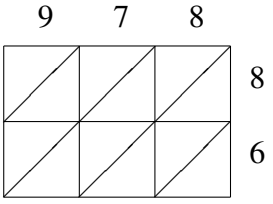

$978 \times 86 =$ _____