Lattice Multiplication (I)

Use lattice multiplication to find each product.

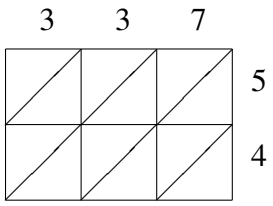

$337 \times 54 =$ _____

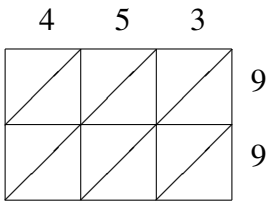

$453 \times 99 =$ _____

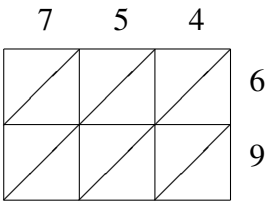

$754 \times 69 =$ _____

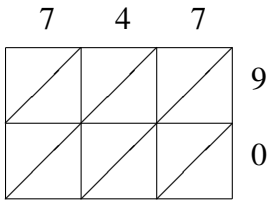

$747 \times 90 =$ _____

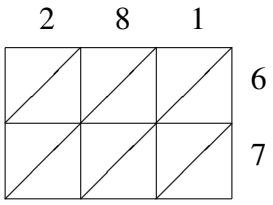

$281 \times 67 =$ _____

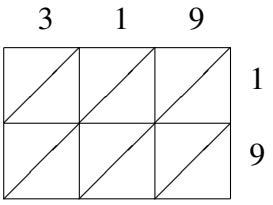

$319 \times 19 =$ _____

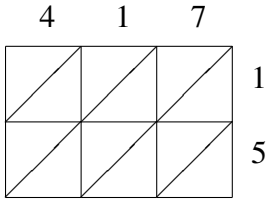

$417 \times 15 =$ _____

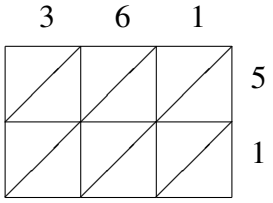

$361 \times 51 =$ _____

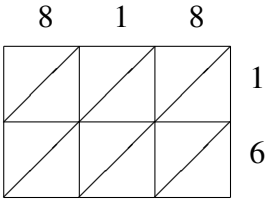

$818 \times 16 =$ _____

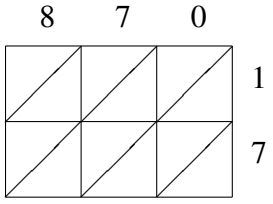

$870 \times 17 =$ _____

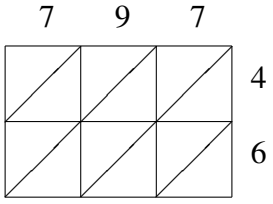

$797 \times 46 =$ _____

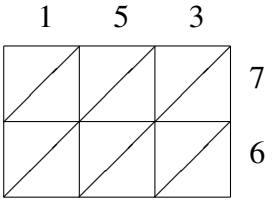

$153 \times 76 =$ _____