Lattice Multiplication (E)

Use lattice multiplication to find each product.

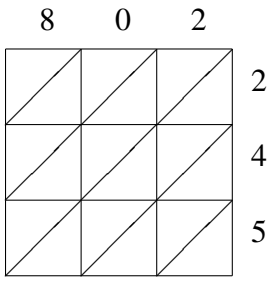

$802 \times 245 =$ _____

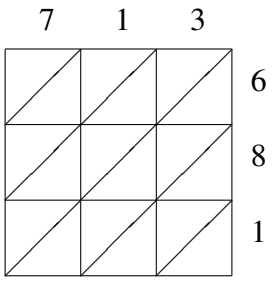

$713 \times 681 =$ _____

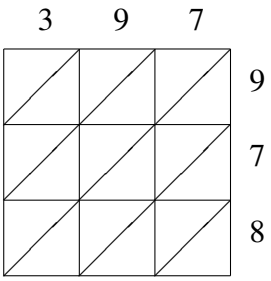

$397 \times 978 =$ _____

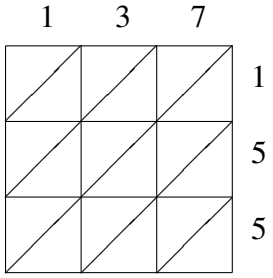

$137 \times 155 =$ _____

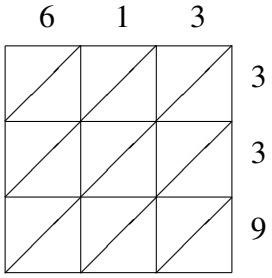

$613 \times 339 =$ _____

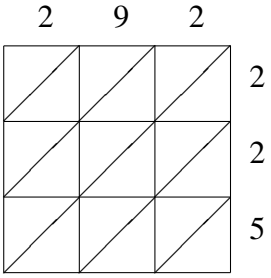

$292 \times 225 =$ _____

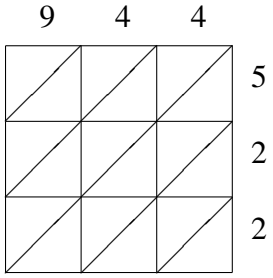

$944 \times 522 =$ _____

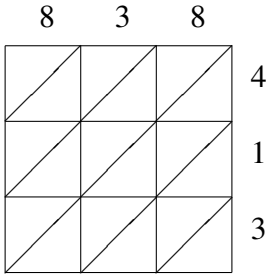

$838 \times 413 =$ _____

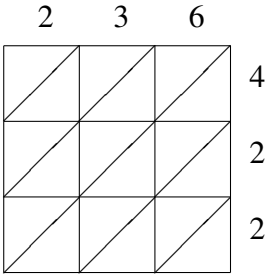

$236 \times 422 =$ _____

Lattice Multiplication (E) Answers

Use lattice multiplication to find each product.

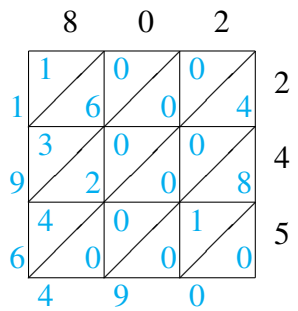

$802 \times 245 = 196,490$

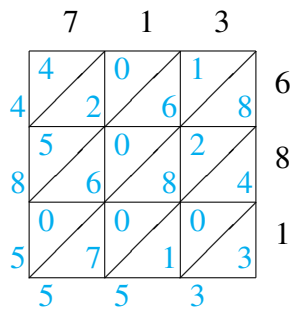

$713 \times 681 = 485,553$

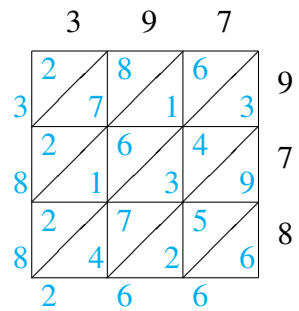

$397 \times 978 = 388,266$

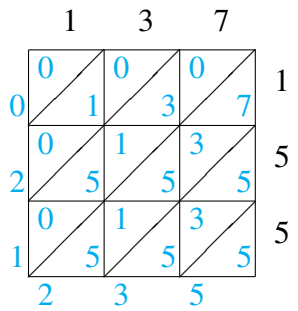

$137 \times 155 = 21,235$

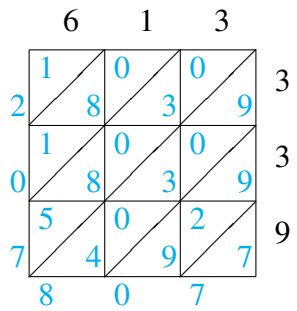

$613 \times 339 = 207,807$

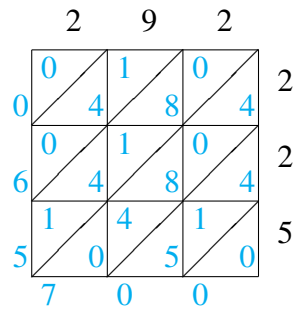

$292 \times 225 = 65,700$

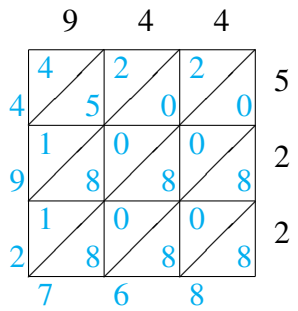

$944 \times 522 = 492,768$

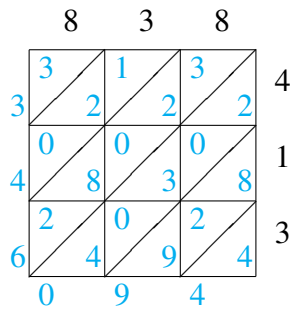

$838 \times 413 = 346,094$

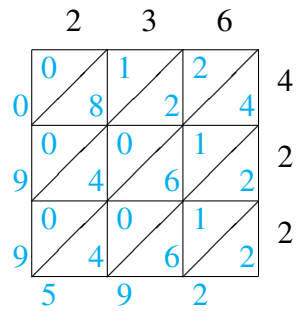

$236 \times 422 = 99,592$