Lattice Multiplication (F)

Use lattice multiplication to find each product.

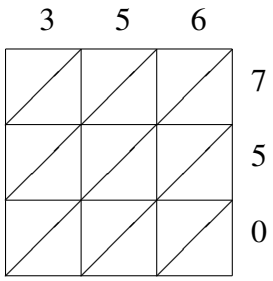

$356 \times 750 =$ _____

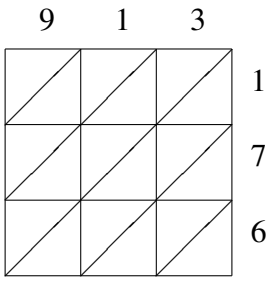

$913 \times 176 =$ _____

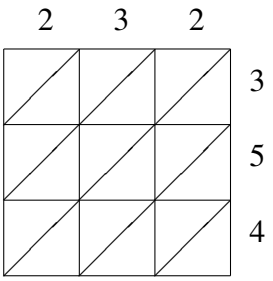

$232 \times 354 =$ _____

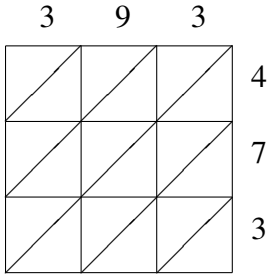

$393 \times 473 =$ _____

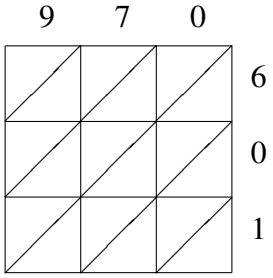

$970 \times 601 =$ _____

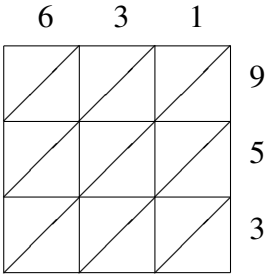

$631 \times 953 =$ _____

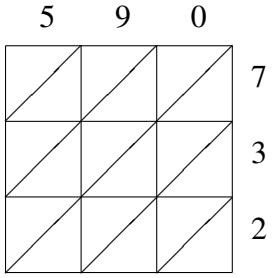

$590 \times 732 =$ _____

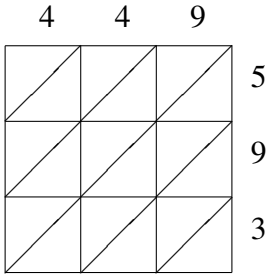

$449 \times 593 =$ _____

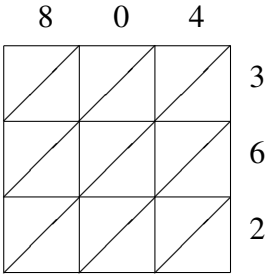

$804 \times 362 =$ _____