Lattice Multiplication (G)

Use lattice multiplication to find each product.

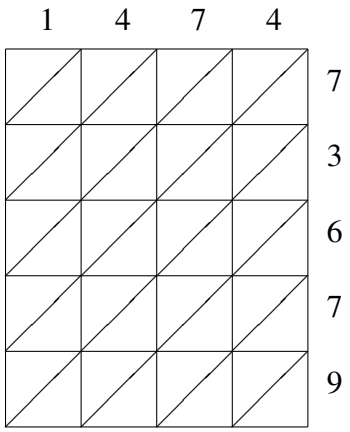

$1474 \times 73679 =$ _____

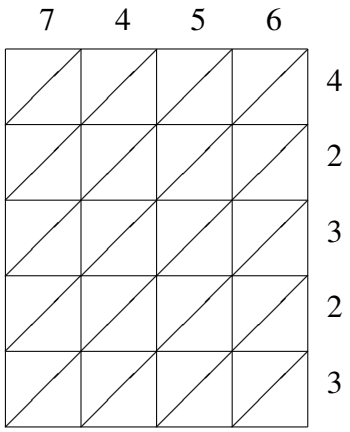

$7456 \times 42323 =$ _____

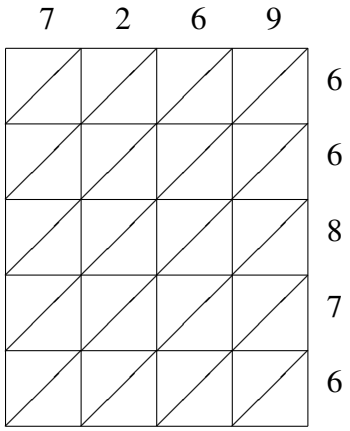

$7269 \times 66876 =$ _____

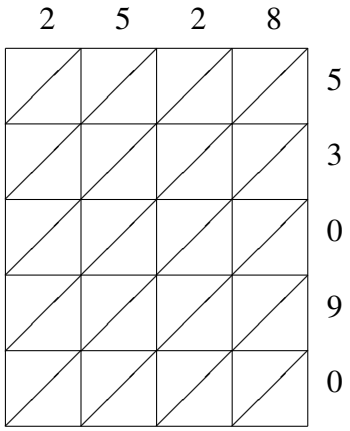

$2528 \times 53090 =$ _____

Lattice Multiplication (G) Answers

Use lattice multiplication to find each product.

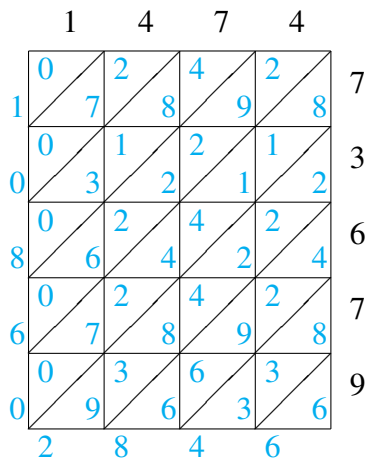

$1474 \times 73679 = 108,602,846$

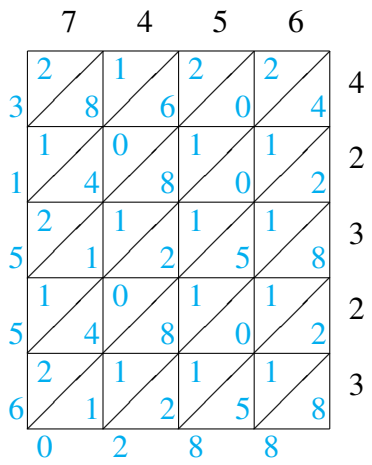

$7456 \times 42323 = 315,560,288$

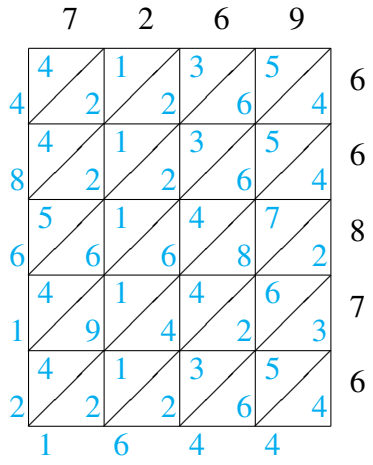

$7269 \times 66876 = 486,121,644$

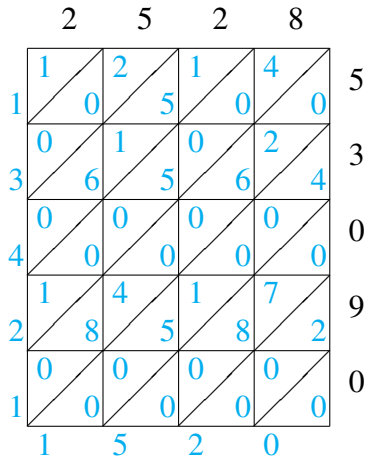

$2528 \times 53090 = 134,211,520$