Number Line Sequences (A)

Fill in the missing numbers on each number line.

1.

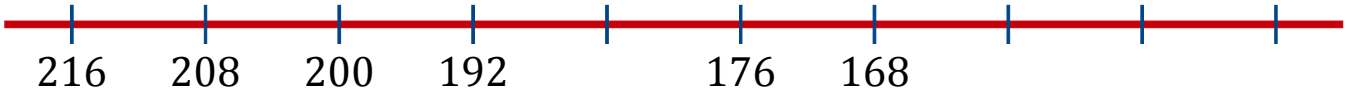

Common difference: _____

2.

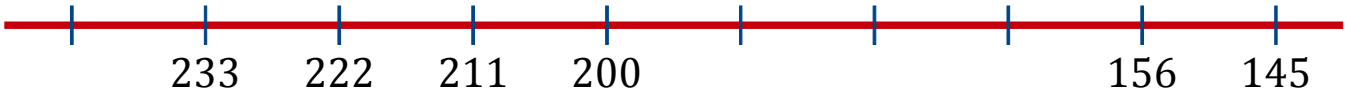

Common difference: _____

3.

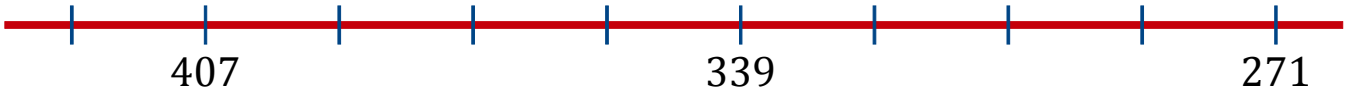

Common difference: _____

4.

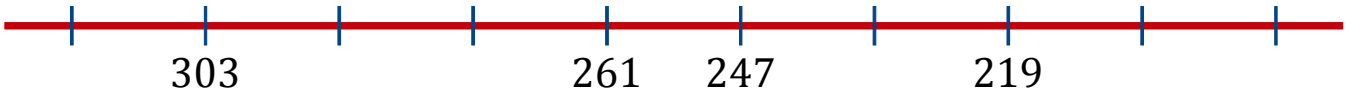

Common difference: _____

5.

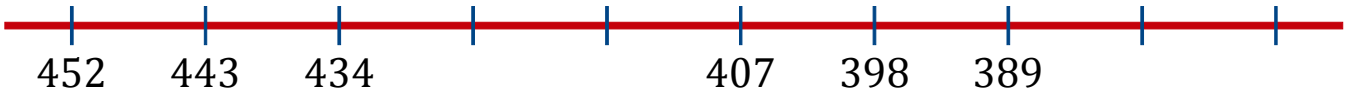

Common difference: _____

6.

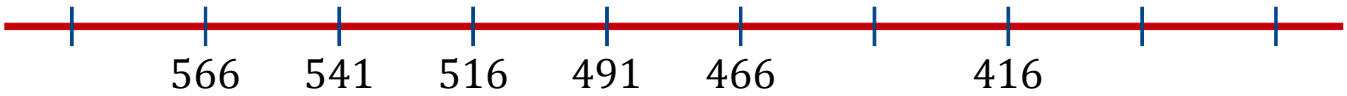

Common difference: _____

7.

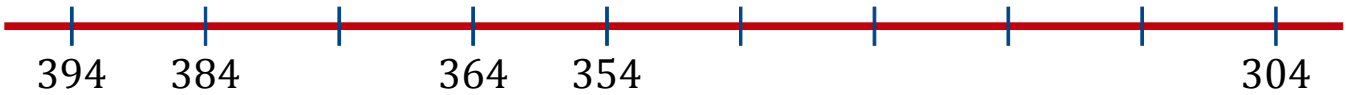

Common difference: _____

8.

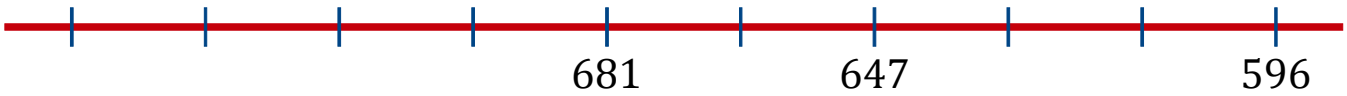

Common difference: _____

Number Line Sequences (A) Answers

Fill in the missing numbers on each number line.

1. 216 208 200 192 184 176 168 160 152 144

Common difference: -8

2. 244 233 222 211 200 189 178 167 156 145

Common difference: -11

3. 424 407 390 373 356 339 322 305 288 271

Common difference: -17

4. 317 303 289 275 261 247 233 219 205 191

Common difference: -14

5. 452 443 434 425 416 407 398 389 380 371

Common difference: -9

6. 591 566 541 516 491 466 441 416 391 366

Common difference: -25

7. 394 384 374 364 354 344 334 324 314 304

Common difference: -10

8. 749 732 715 698 681 664 647 630 613 596

Common difference: -17