Number Line Sequences (D)

Fill in the missing numbers on each number line.

1.

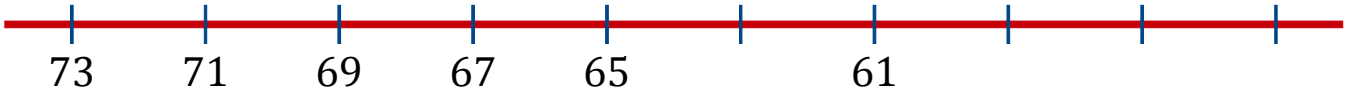

Common difference: _____

2.

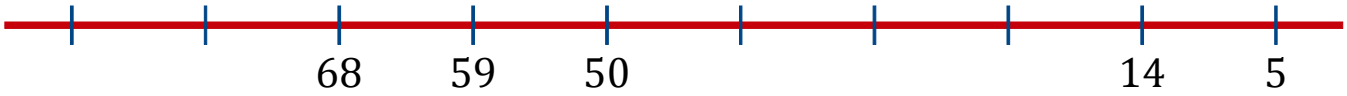

Common difference: _____

3.

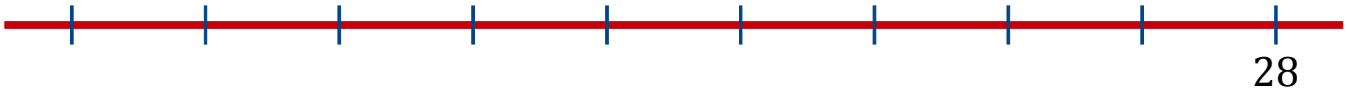

Common difference: _____

4.

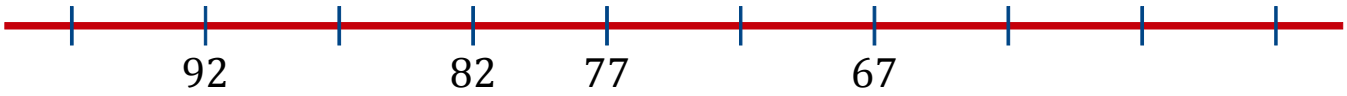

Common difference: _____

5.

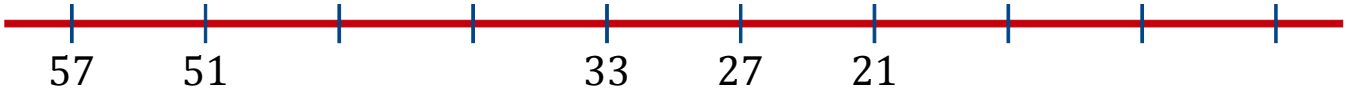

Common difference: _____

6.

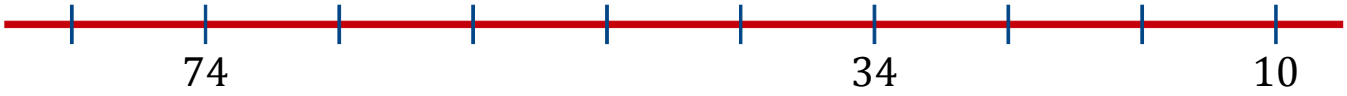

Common difference: _____

7.

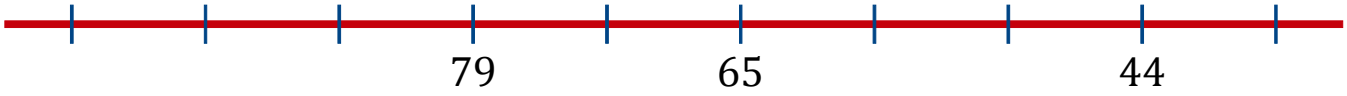

Common difference: _____

8.

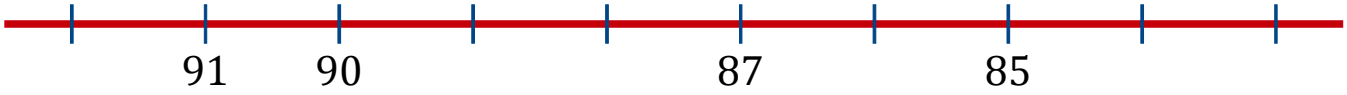

Common difference: _____