Number Line Sequences (A)

Fill in the missing numbers on each number line.

1.

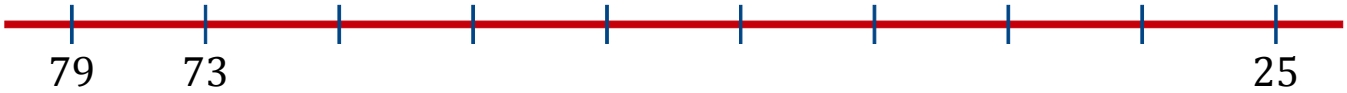

Common difference: _____

2.

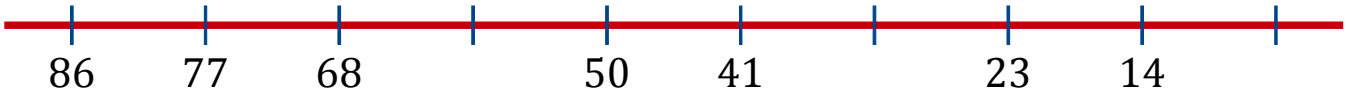

Common difference: _____

3.

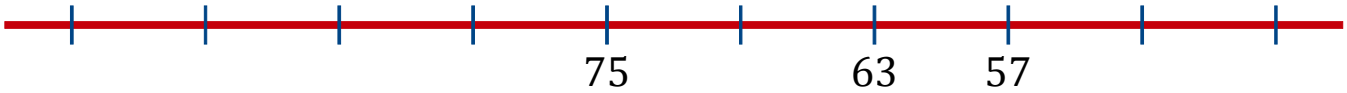

Common difference: _____

4.

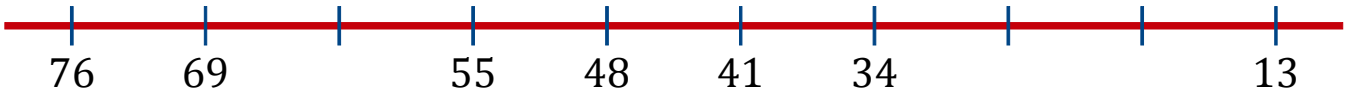

Common difference: _____

5.

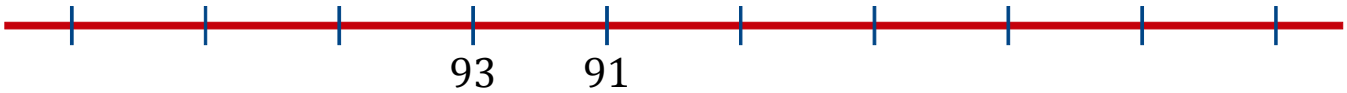

Common difference: _____

6.

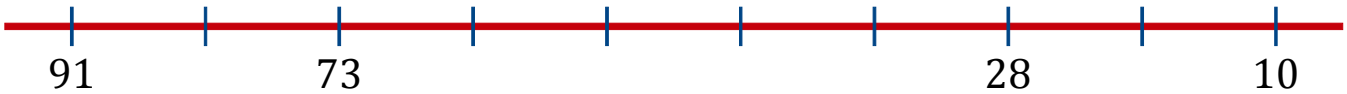

Common difference: _____

7.

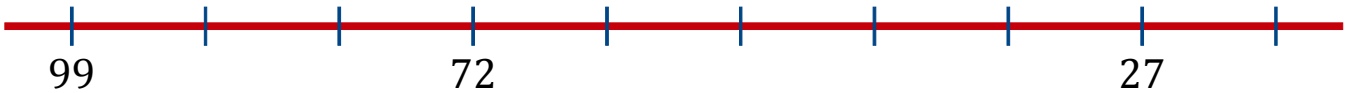

Common difference: _____

8.

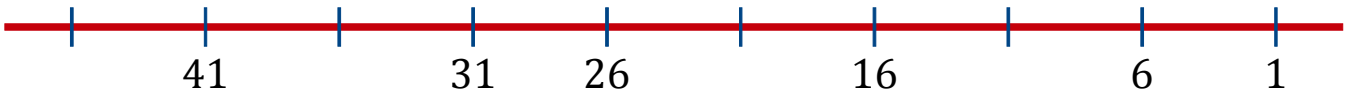

Common difference: _____

Number Line Sequences (A) Answers

Fill in the missing numbers on each number line.

1. 79 73 67 61 55 49 43 37 31 25

Common difference: -6

2. 86 77 68 59 50 41 32 23 14 5

Common difference: -9

3. 99 93 87 81 75 69 63 57 51 45

Common difference: -6

4. 76 69 62 55 48 41 34 27 20 13

Common difference: -7

5. 99 97 95 93 91 89 87 85 83 81

Common difference: -2

6. 91 82 73 64 55 46 37 28 19 10

Common difference: -9

7. 99 90 81 72 63 54 45 36 27 18

Common difference: -9

8. 46 41 36 31 26 21 16 11 6 1

Common difference: -5

Number Line Sequences (B)

Fill in the missing numbers on each number line.

1. 46 44 42 40 36 32

Common difference: _____

2. 56 49 42 35

Common difference: _____

3. 47 43 27 23 19 15 11

Common difference: _____

4. 47 29 17

Common difference: _____

5. 56 44 38 26 20

Common difference: _____

6. 59 49 29

Common difference: _____

7. 68 61 26

Common difference: _____

8. 70 64 62 60 58 54

Common difference: _____

Number Line Sequences (B) Answers

Fill in the missing numbers on each number line.

1. 48 46 44 42 40 38 36 34 32 30

Common difference: -2

2. 84 77 70 63 56 49 42 35 28 21

Common difference: -7

3. 47 43 39 35 31 27 23 19 15 11

Common difference: -4

4. 59 53 47 41 35 29 23 17 11 5

Common difference: -6

5. 68 62 56 50 44 38 32 26 20 14

Common difference: -6

6. 69 64 59 54 49 44 39 34 29 24

Common difference: -5

7. 75 68 61 54 47 40 33 26 19 12

Common difference: -7

8. 70 68 66 64 62 60 58 56 54 52

Common difference: -2

Number Line Sequences (C)

Fill in the missing numbers on each number line.

1.

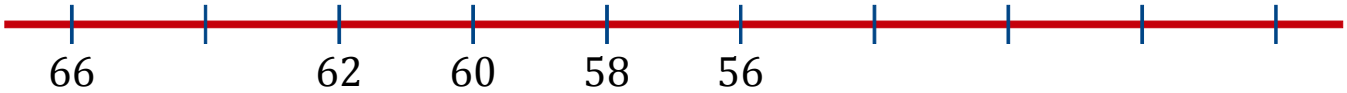

Common difference: _____

2.

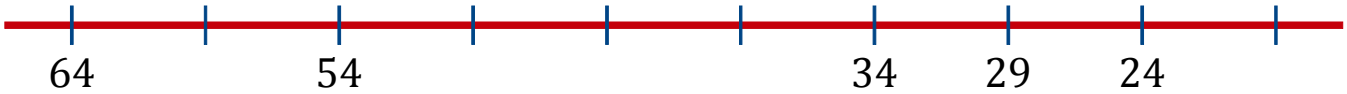

Common difference: _____

3.

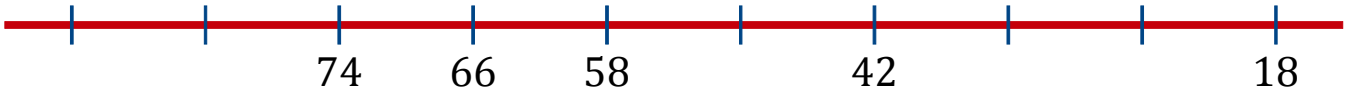

Common difference: _____

4.

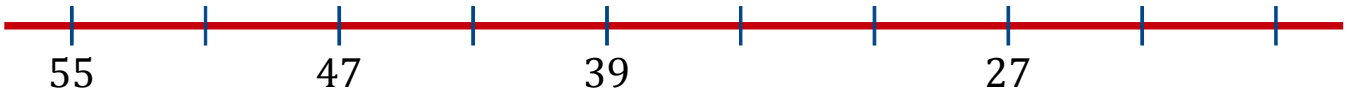

Common difference: _____

5.

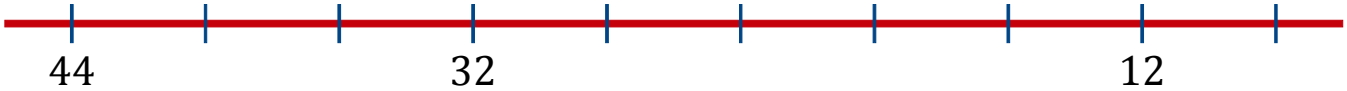

Common difference: _____

6.

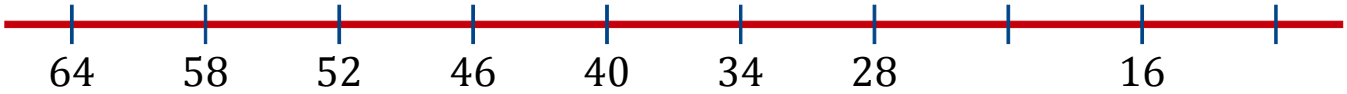

Common difference: _____

7.

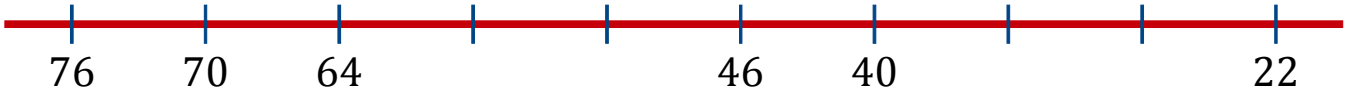

Common difference: _____

8.

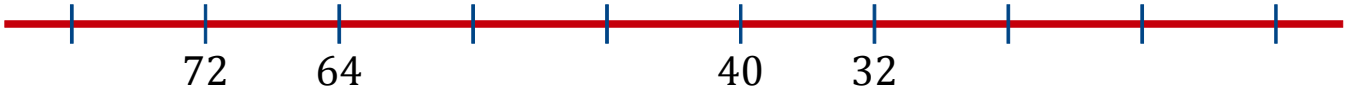

Common difference: _____

Number Line Sequences (C) Answers

Fill in the missing numbers on each number line.

1. 66 64 62 60 58 56 54 52 50 48

Common difference: -2

2. 64 59 54 49 44 39 34 29 24 19

Common difference: -5

3. 90 82 74 66 58 50 42 34 26 18

Common difference: -8

4. 55 51 47 43 39 35 31 27 23 19

Common difference: -4

5. 44 40 36 32 28 24 20 16 12 8

Common difference: -4

6. 64 58 52 46 40 34 28 22 16 10

Common difference: -6

7. 76 70 64 58 52 46 40 34 28 22

Common difference: -6

8. 80 72 64 56 48 40 32 24 16 8

Common difference: -8

Number Line Sequences (D)

Fill in the missing numbers on each number line.

1.

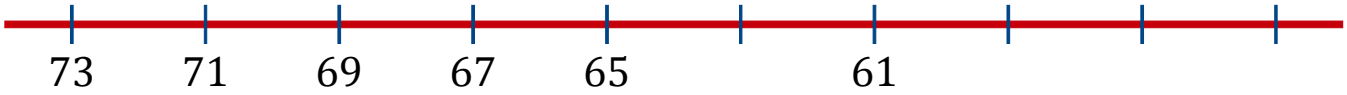

Common difference: _____

2.

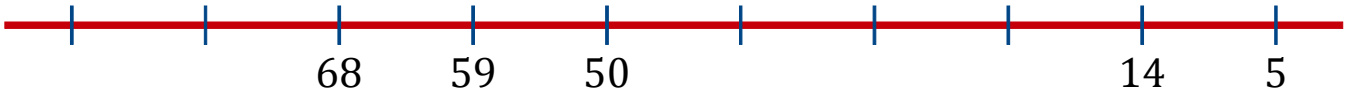

Common difference: _____

3.

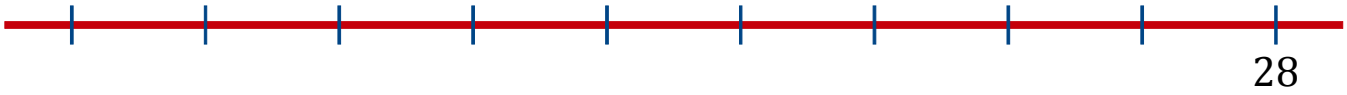

Common difference: _____

4.

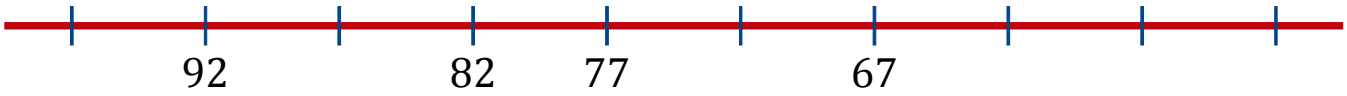

Common difference: _____

5.

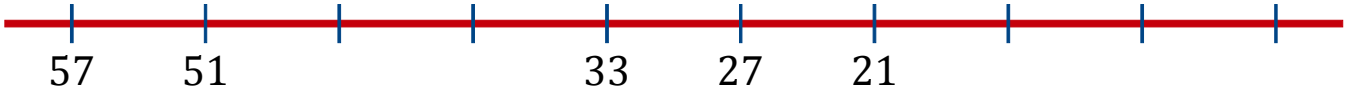

Common difference: _____

6.

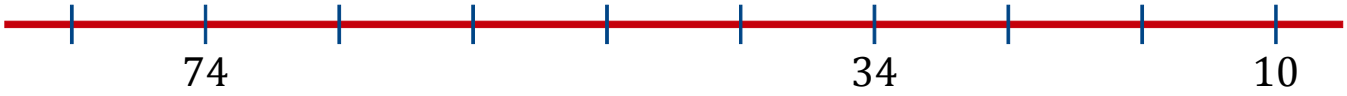

Common difference: _____

7.

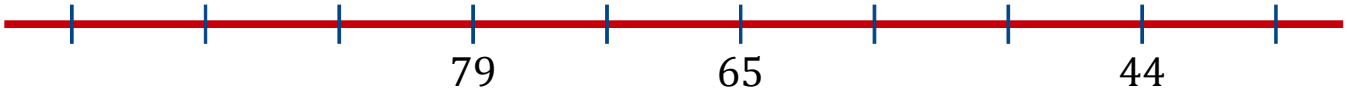

Common difference: _____

8.

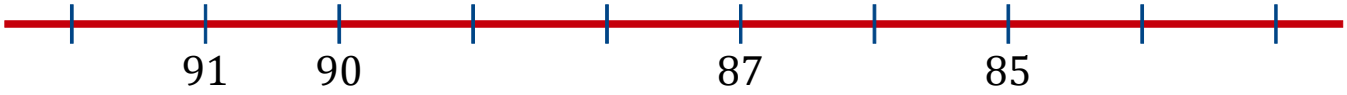

Common difference: _____

Number Line Sequences (D) Answers

Fill in the missing numbers on each number line.

1. 73 71 69 67 65 63 61 59 57 55

Common difference: -2

2. 86 77 68 59 50 41 32 23 14 5

Common difference: -9

3. 91 84 77 70 63 56 49 42 35 28

Common difference: -7

4. 97 92 87 82 77 72 67 62 57 52

Common difference: -5

5. 57 51 45 39 33 27 21 15 9 3

Common difference: -6

6. 82 74 66 58 50 42 34 26 18 10

Common difference: -8

7. 100 93 86 79 72 65 58 51 44 37

Common difference: -7

8. 92 91 90 89 88 87 86 85 84 83

Common difference: -1

Number Line Sequences (E)

Fill in the missing numbers on each number line.

1. 75 59 43 19 11

Common difference: _____

2. 87 81 69 57

Common difference: _____

3. 87 52

Common difference: _____

4. 71 53 44 35 26 8

Common difference: _____

5. 89 71 44 35 26

Common difference: _____

6. 85 77 69 61 53 13

Common difference: _____

7. 43 41 39 37 35 25

Common difference: _____

8. 76 60 44 36 4

Common difference: _____

Number Line Sequences (E) Answers

Fill in the missing numbers on each number line.

1. 75 67 59 51 43 35 27 19 11 3

Common difference: -8

2. 93 87 81 75 69 63 57 51 45 39

Common difference: -6

3. 87 80 73 66 59 52 45 38 31 24

Common difference: -7

4. 89 80 71 62 53 44 35 26 17 8

Common difference: -9

5. 98 89 80 71 62 53 44 35 26 17

Common difference: -9

6. 85 77 69 61 53 45 37 29 21 13

Common difference: -8

7. 43 41 39 37 35 33 31 29 27 25

Common difference: -2

8. 76 68 60 52 44 36 28 20 12 4

Common difference: -8

Number Line Sequences (F)

Fill in the missing numbers on each number line.

1. 56 52 48 44 40 36 32 24

Common difference: _____

2. 74 50 42 26 10

Common difference: _____

3. 79 69 59 54

Common difference: _____

4. 92 84 64

Common difference: _____

5. 85 61 53 37

Common difference: _____

6. 71 63 55 47 39 23

Common difference: _____

7. 73 70 67 58 52

Common difference: _____

8. 33 9 1

Common difference: _____

Number Line Sequences (F) Answers

Fill in the missing numbers on each number line.

1. 60 56 52 48 44 40 36 32 28 24

Common difference: -4

2. 82 74 66 58 50 42 34 26 18 10

Common difference: -8

3. 84 79 74 69 64 59 54 49 44 39

Common difference: -5

4. 96 92 88 84 80 76 72 68 64 60

Common difference: -4

5. 85 77 69 61 53 45 37 29 21 13

Common difference: -8

6. 79 71 63 55 47 39 31 23 15 7

Common difference: -8

7. 76 73 70 67 64 61 58 55 52 49

Common difference: -3

8. 73 65 57 49 41 33 25 17 9 1

Common difference: -8

Number Line Sequences (G)

Fill in the missing numbers on each number line.

1. 91 89 85 81

Common difference: _____

2. 76 55 48 41 20 13

Common difference: _____

3. 48 28 23 18

Common difference: _____

4. 58 46 43 40

Common difference: _____

5. 100 95 90 85 75 65 55

Common difference: _____

6. 32 28 26 22 18

Common difference: _____

7. 57 45 42 39

Common difference: _____

8. 74 71 65 56 50 47

Common difference: _____

Number Line Sequences (G) Answers

Fill in the missing numbers on each number line.

1. 99 97 95 93 91 89 87 85 83 81

Common difference: -2

2. 76 69 62 55 48 41 34 27 20 13

Common difference: -7

3. 63 58 53 48 43 38 33 28 23 18

Common difference: -5

4. 61 58 55 52 49 46 43 40 37 34

Common difference: -3

5. 100 95 90 85 80 75 70 65 60 55

Common difference: -5

6. 32 30 28 26 24 22 20 18 16 14

Common difference: -2

7. 57 54 51 48 45 42 39 36 33 30

Common difference: -3

8. 74 71 68 65 62 59 56 53 50 47

Common difference: -3

Number Line Sequences (H)

Fill in the missing numbers on each number line.

1. 80 76 74 72 70 68 66

Common difference: _____

2. 78 76 68 66 64 62 60

Common difference: _____

3. 55 51 43 35 27 23

Common difference: _____

4. 78 73 68 63 58 43

Common difference: _____

5. 55 51 43

Common difference: _____

6. 87 81 78 75

Common difference: _____

7. 64 60 52 44 36

Common difference: _____

8. 75 67 59 43 27

Common difference: _____

Number Line Sequences (H) Answers

Fill in the missing numbers on each number line.

1. 82 80 78 76 74 72 70 68 66 64

Common difference: -2

2. 78 76 74 72 70 68 66 64 62 60

Common difference: -2

3. 59 55 51 47 43 39 35 31 27 23

Common difference: -4

4. 83 78 73 68 63 58 53 48 43 38

Common difference: -5

5. 57 55 53 51 49 47 45 43 41 39

Common difference: -2

6. 93 90 87 84 81 78 75 72 69 66

Common difference: -3

7. 64 60 56 52 48 44 40 36 32 28

Common difference: -4

8. 91 83 75 67 59 51 43 35 27 19

Common difference: -8

Number Line Sequences (I)

Fill in the missing numbers on each number line.

1.

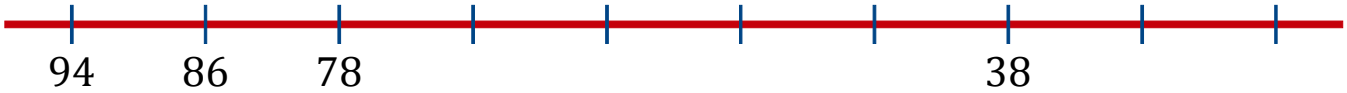

Common difference: _____

2.

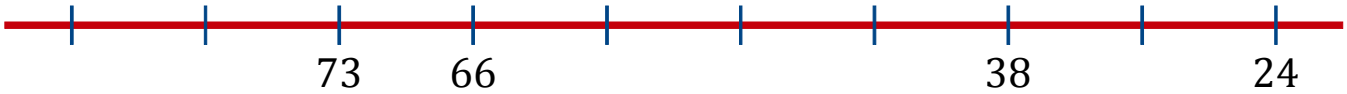

Common difference: _____

3.

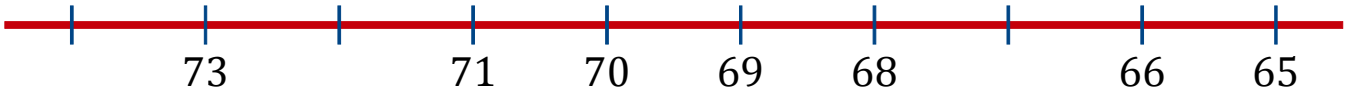

Common difference: _____

4.

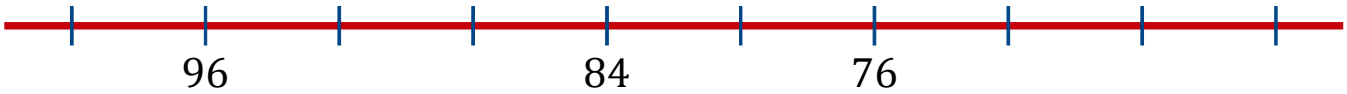

Common difference: _____

5.

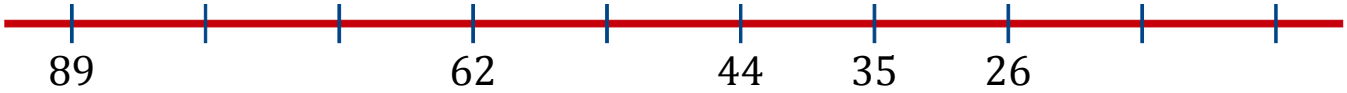

Common difference: _____

6.

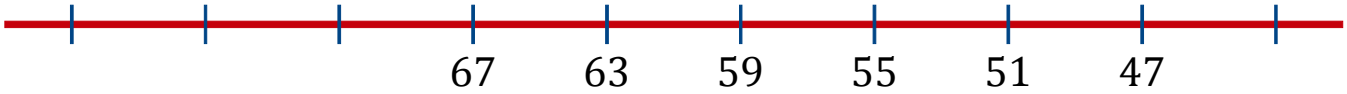

Common difference: _____

7.

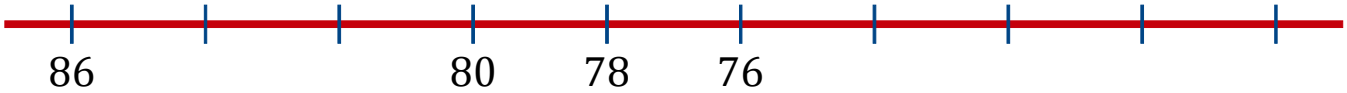

Common difference: _____

8.

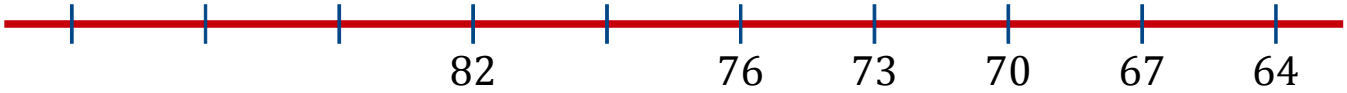

Common difference: _____

Number Line Sequences (I) Answers

Fill in the missing numbers on each number line.

1. 94 86 78 **70** **62** **54** **46** 38 **30** **22**

   Common difference: **-8**

2. **87** **80** 73 66 **59** **52** **45** 38 **31** 24

   Common difference: **-7**

3. **74** 73 **72** 71 70 69 68 **67** 66 65

   Common difference: **-1**

4. **100** 96 **92** **88** 84 **80** 76 **72** **68** **64**

   Common difference: **-4**

5. 89 **80** **71** 62 **53** 44 35 26 **17** **8**

   Common difference: **-9**

6. **79** **75** **71** 67 63 59 55 51 47 **43**

   Common difference: **-4**

7. 86 **84** **82** 80 78 76 **74** **72** **70** **68**

   Common difference: **-2**

8. **91** **88** **85** 82 **79** 76 73 70 67 64

   Common difference: **-3**

Number Line Sequences (J)

Fill in the missing numbers on each number line.

1.

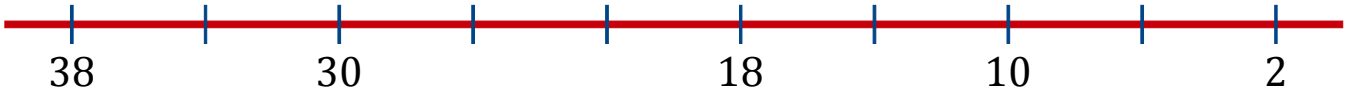

Common difference: _____

2.

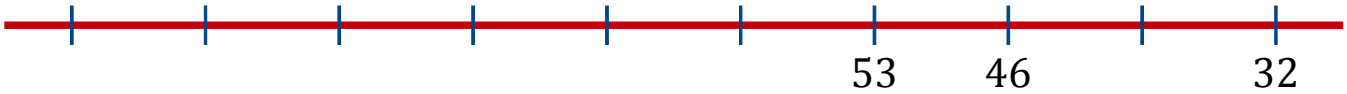

Common difference: _____

3.

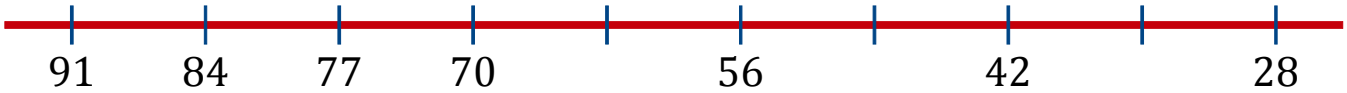

Common difference: _____

4.

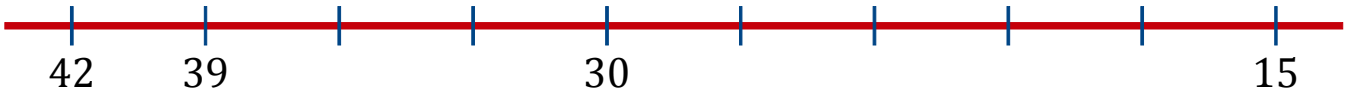

Common difference: _____

5.

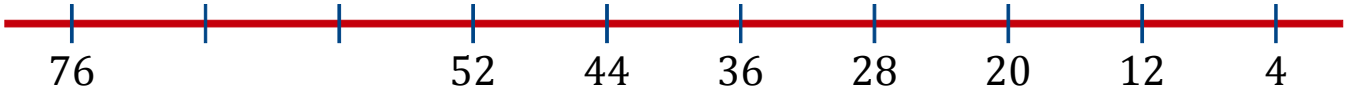

Common difference: _____

6.

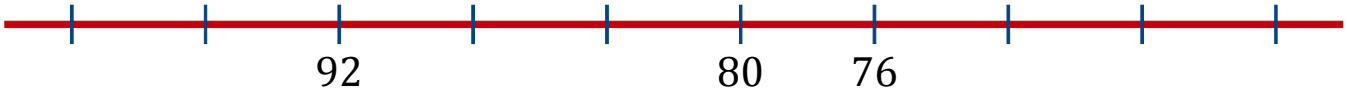

Common difference: _____

7.

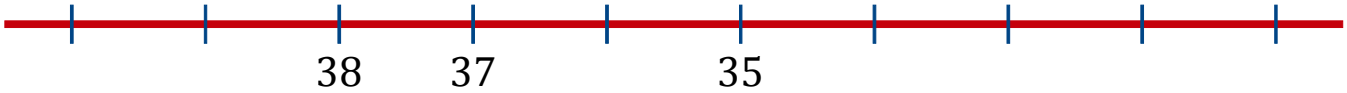

Common difference: _____

8.

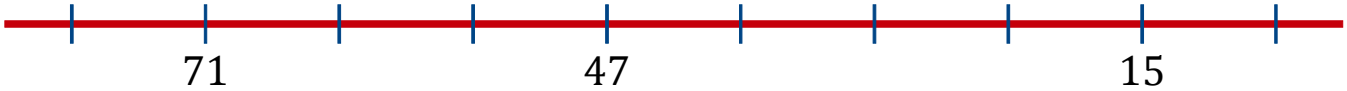

Common difference: _____

Number Line Sequences (J) Answers

Fill in the missing numbers on each number line.

1. 38 34 30 26 22 18 14 10 6 2

Common difference: -4

2. 95 88 81 74 67 60 53 46 39 32

Common difference: -7

3. 91 84 77 70 63 56 49 42 35 28

Common difference: -7

4. 42 39 36 33 30 27 24 21 18 15

Common difference: -3

5. 76 68 60 52 44 36 28 20 12 4

Common difference: -8

6. 100 96 92 88 84 80 76 72 68 64

Common difference: -4

7. 40 39 38 37 36 35 34 33 32 31

Common difference: -1

8. 79 71 63 55 47 39 31 23 15 7

Common difference: -8