Number Line Sequences (C)

Fill in the missing numbers on each number line.

1. 23 29 32 35 38 41 50

Common difference: _____

2. 9 25 41 57 65 73 81

Common difference: _____

3. 6 15 21

Common difference: _____

4. 22 28 31 37 40 43

Common difference: _____

5. 19 25 27 29 35 37

Common difference: _____

6. 14 54 78 86

Common difference: _____

7. 44 54 64 74 84

Common difference: _____

8. 51 53 57 61 63 65

Common difference: _____

Number Line Sequences (C) Answers

Fill in the missing numbers on each number line.

1. 23 26 29 32 35 38 41 44 47 50

Common difference: 3

2. 9 17 25 33 41 49 57 65 73 81

Common difference: 8

3. 6 9 12 15 18 21 24 27 30 33

Common difference: 3

4. 19 22 25 28 31 34 37 40 43 46

Common difference: 3

5. 19 21 23 25 27 29 31 33 35 37

Common difference: 2

6. 14 22 30 38 46 54 62 70 78 86

Common difference: 8

7. 39 44 49 54 59 64 69 74 79 84

Common difference: 5

8. 47 49 51 53 55 57 59 61 63 65

Common difference: 2