Number Line Sequences (H)

Fill in the missing numbers on each number line.

1. 18 36 45 54 72 99

Common difference: _____

2. 13 22 25

Common difference: _____

3. 12 26 40 47 54 68

Common difference: _____

4. 9 16 72

Common difference: _____

5. 25 29 33 37 41 49 57

Common difference: _____

6. 30 32 34 42 44 46

Common difference: _____

7. 12 26 33 68

Common difference: _____

8. 57 60 66 78 81

Common difference: _____

Number Line Sequences (H) Answers

Fill in the missing numbers on each number line.

1. 18 27 36 45 54 63 72 81 90 99

Common difference: 9

2. 1 4 7 10 13 16 19 22 25 28

Common difference: 3

3. 12 19 26 33 40 47 54 61 68 75

Common difference: 7

4. 9 16 23 30 37 44 51 58 65 72

Common difference: 7

5. 25 29 33 37 41 45 49 53 57 61

Common difference: 4

6. 28 30 32 34 36 38 40 42 44 46

Common difference: 2

7. 5 12 19 26 33 40 47 54 61 68

Common difference: 7

8. 57 60 63 66 69 72 75 78 81 84

Common difference: 3